Learning Resources®

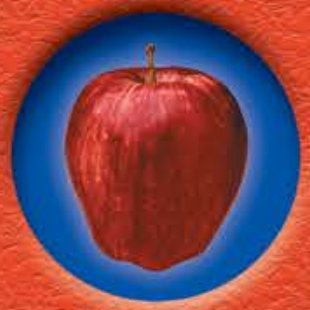

Daily Core Curriculum

Grade 5

- Language
- Math
- Geography
- Science

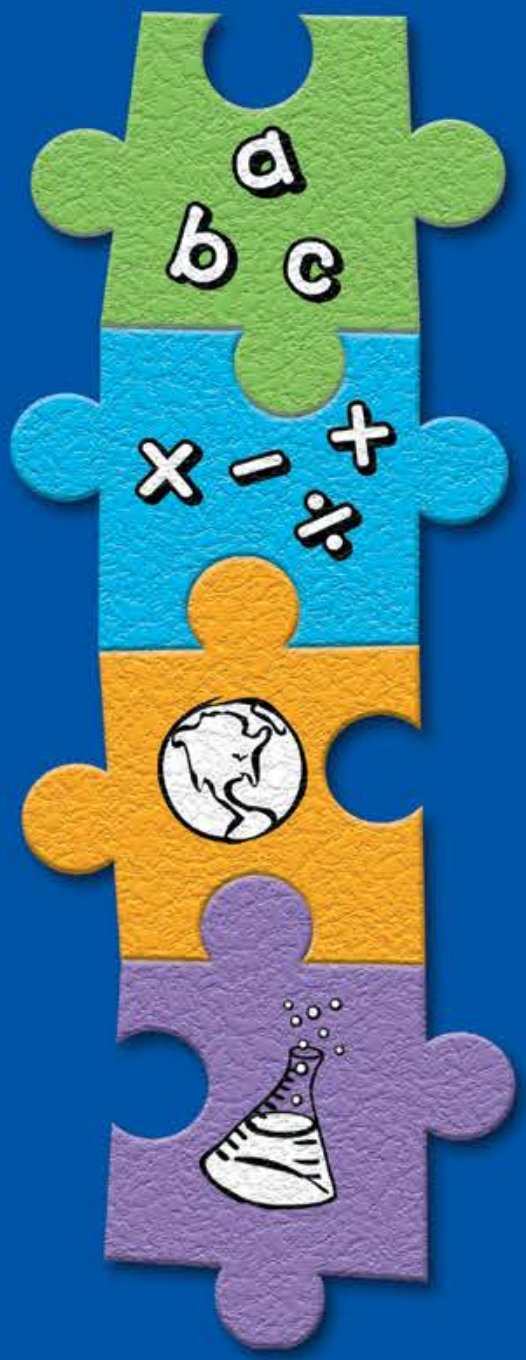

Daily Activities to Reinforce Key Concepts

LER 3169

TABLE OF CONTENTS

Introduction 2-3

Daily Warm-Up Lessons 4-123
Five questions for every day

Quizzes 124-135
One quiz for every 10 Warm-Up Lessons

Answer Key 136

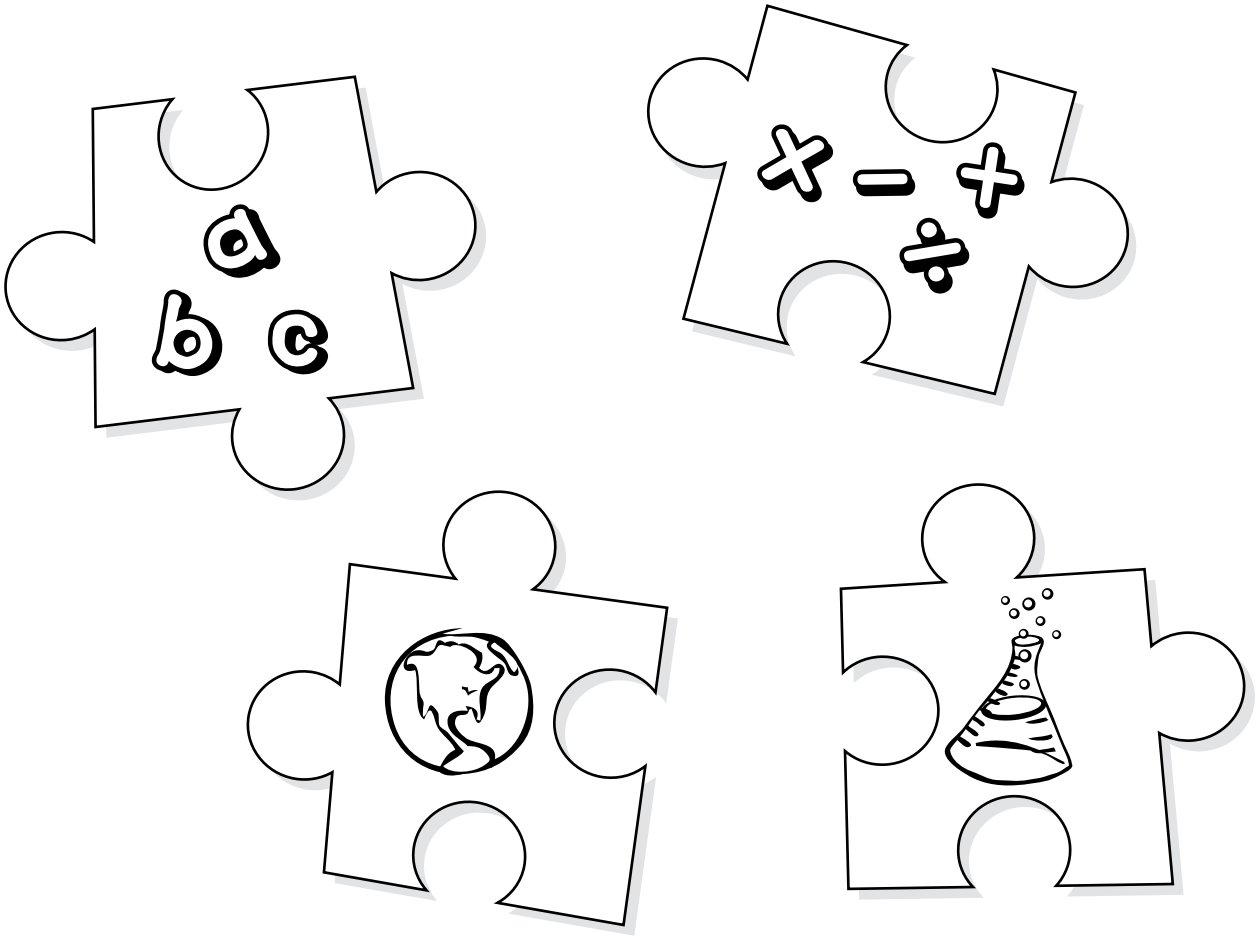

INTRODUCTION

Daily Core Curriculum provides your students with five starter activities to capture interest at the beginning of the classroom day or start of a new subject. Each daily activity includes key concepts in the following five core subject areas:

Language & Grammar
Geography
Math
Science
Writing

Daily Core Curriculum has been designed for any elementary classroom, regardless of the textbooks or other supplementary programs being used. Implementation of the Daily Core Curriculum program is easy. Place the five exercises for the day on the chalkboard, duplicate the questions for students, and/or project them on an overhead projector by photocopying the student pages as transparencies. Another option is to create a flip chart by binding each day's activities at the top. String or a dowel rod can be placed through the binding. Then, the pages can just be flipped each day. You might want to bind the activities one month at a time. Additionally, you can use the appropriate starter in the content area of your classroom's schedule.

There are many other uses for this book. It can be used for those students who finish early or as part of a center. If you are interested in creating more interest, correct answers can be acknowledged each week. Put all the papers in a box or bag, and choose one at random. If the one you have chosen has the correct answer, that student can receive an award or prize.

PROGRAM DESIGN

This book contains daily activities with a starter for both the language and math subject areas. There are 120 lessons, and a quiz is located at the end of the book for every 10 lessons (12 quizzes in all). The quizzes include the questions covered in the lessons in standardized test format. Consider using the quizzes in place of the daily activity.

As a whole, this book contains enough material for you to use for each morning of your school year. The left-hand page is the student page. This page includes two day's worth of lessons, of which you can photocopy, cut in half, and hand out. The right-hand page includes the answers to each question. Here is an explanation of each part of the daily lessons:

Did You Know?

This includes an important fact in one of the following areas: history, geography, science, critters, human body, animals, and feelings. A thought-provoking journal prompt is given that is based on the fact. The journal prompt provides a good starter for transition times — before/after recess, before/after lunchtime, or as a starter to writing time on your schedule. Textbooks and research materials (encyclopedias, almanacs, and even Internet access) may be helpful with some journal prompts.

© Learning Resources, Inc.

Language

Daily practice is given in the areas of capitalization, punctuation, spelling, and grammar. This is a good starter for language arts and/or reading time on your schedule.

Math

Students are challenged with daily problems that are aligned with the NCTM Standards. This is a good starter for math time on your schedule.

Science

All areas of the science curriculum are covered. This is a good starter for science time on the schedule. Textbooks and research materials (encyclopedias, almanacs, and Internet access) may be helpful with these questions.

Geography

United States and world geography are reviewed as well as map skills and key terms by grade level. This is a good starter for history or social studies time on your schedule. Textbooks and research materials (encyclopedias, almanacs, and Internet access) may be helpful with these questions.

TIME MANAGEMENT

Students quickly become focused as they copy the starters and begin answering them. For some questions, students may need to use textbooks and reference materials to search for answers. Each problem usually takes no more than five to seven minutes to complete. It is recommended (for consistency) that the exercises be used on a daily basis versus once a week.

Enjoy Daily Core Curriculum each day of the school year!

© Learning Resources, Inc.

Lesson 1

Name: _____

LANGUAGE (correct this sentence)

has you ever been to the circus _____

MATH

If 8 ounces (227 g) of maple syrup cost $2.27, how much would 1 quart (.9 l) cost? Hint: There are 32 ounces in 1 quart.

_____

SCIENCE

An amoeba has how many cells?

_____

GEOGRAPHY

On average, which ocean is the deepest?

_____

DID YOU KNOW?

It is against the law to smoke in public places in California. Write a letter to your Senator with the benefits of this ruling.

Lesson 2

Name: _____

LANGUAGE (correct this sentence)

im sorry to see billy is not in hour class this year _____

MATH

The Xtra Cheesy Pizza Co. has 540 employees. There are 60 more men who work there than women. How many men and how many women work for the company?

_____

SCIENCE

What is the natural phenomenon that keeps us on Earth's surface?

_____

GEOGRAPHY

What is the largest desert in the world?

_____

DID YOU KNOW?

You can find canyons, mountains, plains, and hills at the bottom of the ocean. Describe what you would see if you were swimming by one of the ocean's mountains.

© Learning Resources, Inc.

ANSWER KEY

Lesson 1

LANGUAGE (correct this sentence)

has you ever been to the circus **Have you ever been to the circus?**

MATH

If 8 ounces (227 g) of maple syrup cost $2.27, how much would 1 quart (.9 l) cost?
Hint: There are 32 ounces in 1 quart.

$9.08

SCIENCE

An amoeba has how many cells?

1

GEOGRAPHY

On average, which ocean is the deepest?

Pacific

DID YOU KNOW?

It is against the law to smoke in public places in California. Write a letter to your Senator with the benefits of this ruling.

ANSWER KEY

Lesson 2

LANGUAGE (correct this sentence)

im sorry to see billy is not in hour class this year

I'm sorry to see Billy is not in our class this year.

MATH

The Xtra Cheesy Pizza Co. has 540 employees. There are 60 more men who work there than women. How many men and how many women work for the company?

300 men, 240 women

SCIENCE

What is the natural phenomenon that keeps us on Earth's surface?

Gravity

GEOGRAPHY

What is the largest desert in the world?

Sahara Desert

DID YOU KNOW?

You can find canyons, mountains, plains, and hills at the bottom of the ocean. Describe what you would see if you were swimming by one of the ocean's mountains.

© Learning Resources, Inc.

Lesson 3

Name: _____

LANGUAGE (correct this sentence)

my Uncle went too the Washington redskins game to. _____

MATH

How many different three-digit numbers can you write using the digits 0, 3, 5, or 7 once in each number?

_____

SCIENCE

Which kind of star is older a Red Giant or a White Dwarf?

_____

GEOGRAPHY

How many continents are there? Name them.

_____

DID YOU KNOW?

Insects go through life stages called metamorphosis. Tell about a time, a movie, or a book that changed your life. How did it change your life?

Lesson 4

Name: _____

LANGUAGE (correct this sentence)

sam go to work from 900 to 500 every day _____

MATH

The distance from Point A to Point B is 3 times as far as the distance from Point C to Point D. If it is 66 feet (20 m) from A to B, how far is it from C to D?

_____

SCIENCE

What is the only mammal that can fly?

_____

GEOGRAPHY

What is the highest mountain in the world?

_____

DID YOU KNOW?

Mercury, Venus, Earth, and Mars are similar because they are all rocky planets. Describe someone you are like. What makes you similar to them?

© Learning Resources, Inc.

ANSWER KEY

Lesson 3

LANGUAGE (correct this sentence)

my Uncle went too the Washington redskins game to.

My uncle went to the Washington Redskins game, too.

MATH

How many different three-digit numbers can you write using the digits 0, 3, 5, or 7 once in each number?

18

SCIENCE

Which kind of star is older a Red Giant or a White Dwarf?

A White Dwarf

GEOGRAPHY

How many continents are there? Name them.

7: Asia, Australia, Antarctica, Africa, Europe, North America, and South America

DID YOU KNOW?

Insects go through life stages called metamorphosis. Tell about a time, a movie, or a book that changed your life. How did it change your life?

ANSWER KEY

Lesson 4

LANGUAGE (correct this sentence)

sam go to work from 900 to 500 every day **Sam goes to work from 9:00 to 5:00 every day.**

MATH

The distance from Point A to Point B is 3 times as far as the distance from Point C to Point D. If it is 66 feet (20 m) from A to B, how far is it from C to D?

22 feet (6.7 m)

SCIENCE

What is the only mammal that can fly?

Bat

GEOGRAPHY

What is the highest mountain in the world?

Mount Everest

DID YOU KNOW?

Mercury, Venus, Earth, and Mars are similar because they are all rocky planets. Describe someone you are like. What makes you similar to them?

© Learning Resources, Inc.

Lesson 5

Name: _____

LANGUAGE (correct this sentence)

we have knowed each other since Kindergarten _____

MATH

The sum of Fred's age and his father's age is 42. Fred's father is 5 times older than Fred. How old is each person?

_____

SCIENCE

This ancient astronomer was able to discover the moons of Jupiter due to his improvements on the telescope. Was he Copernicus, Ptolemy, Galileo, or Newton?

_____

GEOGRAPHY

What do you call a piece of land completely surrounded by water?

_____

DID YOU KNOW?

The Mayans lived in Central America and believed first class citizens came from the gods. What is your family's history? Write about it.

Lesson 6

Name: _____

LANGUAGE (correct this sentence)

them girls takes the train two dance every day _____

MATH

How much money would Mona have left if she went to the store with $30 and then bought a CD for $11.99 and a shirt for $9.98?

_____

SCIENCE

A carnivore is an animal that eats mostly plants. True or False?

_____

GEOGRAPHY

What is the longest river in the world?

_____

DID YOU KNOW?

Some animals are herbivores (plant-eaters), some are carnivores (meat-eaters), and others are omnivores (plant- and meat-eaters). List one animal that falls into each group. What are you? Why?

© Learning Resources, Inc.

ANSWER KEY

Lesson 5

LANGUAGE (correct this sentence)

we have knowed each other since Kindergarten **We have known each other since kindergarten.**

MATH

The sum of Fred's age and his father's age is 42. Fred's father is 5 times older than Fred. How old is each person?

Fred is 7; Fred's father is 35

GEOGRAPHY

What do you call a piece of land completely surrounded by water?

An island

SCIENCE

This ancient astronomer was able to discover the moons of Jupiter due to his improvements on the telescope. Was he Copernicus, Ptolemy, Galileo, or Newton?

Galileo

DID YOU KNOW?

The Mayans lived in Central America and believed first class citizens came from the gods. What is your family's history? Write about it.

ANSWER KEY

Lesson 6

LANGUAGE (correct this sentence)

them girls takes the train two dance every day **The girls take the train to dance every day.**

MATH

How much money would Mona have left if she went to the store with $30 and then bought a CD for $11.99 and a shirt for $9.98?

$8.03

GEOGRAPHY

What is the longest river in the world?

Nile River

SCIENCE

A carnivore is an animal that eats mostly plants. True or False?

False, a carnivore eats meat.

DID YOU KNOW?

Some animals are herbivores (plant-eaters), some are carnivores (meat-eaters), and others are omnivores (plant- and meat-eaters). List one animal that falls into each group. What are you? Why?

© Learning Resources, Inc.

Lesson 7

Name: _____

LANGUAGE (correct this sentence)

Their is copies of ramona the pest and charlotte's web at the Library.

_____

MATH

At Burger Barn, a customer gets 1 free lunch after paying for 5 lunches. Jeff ate lunch at Burger Barn 35 times. How many of his lunches were free?

_____

SCIENCE

Think about the following members of the bird family: eagle, falcon, and wren. Which bird is not like the others? Why?

_____

GEOGRAPHY

What is the largest country in South America?

_____

DID YOU KNOW?

The phrase "Every cloud has a silver lining" means that you can find good things in something bad. Describe a time when something bad happened to you. What were some things you learned from it?

Lesson 8

Name: _____

LANGUAGE (correct this sentence)

wasn't they're no seats left in the theater _____

MATH

Mark's car can hold 3 passengers. How many trips will he have to make to take his 15 friends to the movie theater?

_____

SCIENCE

What is the most abundant element in Earth's atmosphere: nitrogen, carbon, or oxygen?

_____

GEOGRAPHY

The Sahara Desert is about the size of the continental United States. True or False?

_____

DID YOU KNOW?

The measurement of feet used to be a person's foot. Write why you think this was a good or bad idea.

© Learning Resources, Inc.

ANSWER KEY

Lesson 7

LANGUAGE (correct this sentence)

Their is copies of ramona the pest and charlotte's web at the Library.

There are copies of Ramona the Pest and Charlotte's Web at the library.

MATH

At Burger Barn, a customer gets 1 free lunch after paying for 5 lunches. Jeff ate lunch at Burger Barn 35 times. How many of his lunches were free?

5 lunches were free

SCIENCE

Think about the following members of the bird family: eagle, falcon, and wren. Which bird is not like the others? Why?

The wren, because it is not a bird of prey.

GEOGRAPHY

What is the largest country in South America?

Brazil

DID YOU KNOW?

The phrase "Every cloud has a silver lining" means that you can find good things in something bad. Describe a time when something bad happened to you. What were some things you learned from it?

ANSWER KEY

Lesson 8

LANGUAGE (correct this sentence)

wasn't they're no seats left in the theater **Weren't there any seats left in the theater?**

MATH

Mark's car can hold 3 passengers. How many trips will he have to make to take his 15 friends to the movie theater?

5 trips

SCIENCE

What is the most abundant element in Earth's atmosphere: nitrogen, carbon, or oxygen?

Nitrogen

GEOGRAPHY

The Sahara Desert is about the size of the continental United States. True or False?

True

DID YOU KNOW?

The measurement of feet used to be a person's foot. Write why you think this was a good or bad idea.

© Learning Resources, Inc.

Lesson 9

Name: _____

LANGUAGE (correct this sentence)

has ricky hitted the baseball yet. _____

MATH

Jane took six spelling tests. Her scores were 100%, 92%, 72%, 80%, 96%, and 76%. What was her average?

_____

SCIENCE

Which animal does not belong: salamander, crab, lobster, or shrimp?

_____

GEOGRAPHY

What language is spoken in Mexico?

_____

DID YOU KNOW?

The largest wave ever recorded was a splash caused by an avalanche in Alaska. Tell a story about a surfer riding a big wave.

Lesson 10

Name: _____

LANGUAGE (correct this sentence)

why doesn't alyssa never get here early _____

MATH

One hundred fifty people attended a wedding reception in which they chose from a dinner of chicken or beef. 68% chose chicken. How many people had chicken? How many had beef?

_____

SCIENCE

Water freezes at 32 degrees Fahrenheit. This is ___ degrees Celsius.

_____

GEOGRAPHY

What is the smallest U.S. state in terms of land area?

_____

DID YOU KNOW?

Butterflies have mouths that suck up juice like a straw. Write a letter to a butterfly listing five foods humans eat that it could eat with its mouth.

© Learning Resources, Inc.

ANSWER KEY

Lesson 9

LANGUAGE (correct this sentence)

has ricky hitted the baseball yet. **Has Ricky hit the baseball yet?**

MATH

Jane took six spelling tests. Her scores were 100%, 92%, 72%, 80%, 96%, and 76%. What was her average?

86%

SCIENCE

Which animal does not belong: salamander, crab, lobster, or shrimp?

Salamander, because it is an amphibian. All the others are crustaceans.

GEOGRAPHY

What language is spoken in Mexico?

Spanish

DID YOU KNOW?

The largest wave ever recorded was a splash caused by an avalanche in Alaska. Tell a story about a surfer riding a big wave.

ANSWER KEY

Lesson 10

LANGUAGE (correct this sentence)

why doesn't alyssa never get here early **Why doesn't Alyssa ever get here early?**

MATH

One hundred fifty people attended a wedding reception in which they chose from a dinner of chicken or beef. 68% chose chicken. How many people had chicken? How many had beef?

102 people had chicken, 48 people had beef

SCIENCE

Water freezes at 32 degrees Fahrenheit. This is ___ degrees Celsius.

0 degrees Celsius

GEOGRAPHY

What is the smallest U.S. state in terms of land area?

Rhode Island

DID YOU KNOW?

Butterflies have mouths that suck up juice like a straw. Write a letter to a butterfly listing five foods humans eat that it could eat with its mouth.

© Learning Resources, Inc.

Lesson 11

Name: _____

LANGUAGE (correct this sentence)

we don't got cousins in hour family _____

MATH

The total snowfall for the last 3 years was 104 inches (264 cm). Twice as much snow fell the 1st year compared to the 2nd year. If 56 inches (142 cm) fell the 3rd year, how much fell the 1st year? How much fell the 2nd year?

_____

SCIENCE

A zoologist is a person who studies _____.

_____

GEOGRAPHY

What is the longest river in the United States?

_____

DID YOU KNOW?

Precipitation can be snow, hail, and rain. Pick one of these types of precipitation, and write what you know and what you want to know about it.

Lesson 12

Name: _____

LANGUAGE (correct this sentence)

ashley said I want to go to uncle bobbys for thanksgiving _____

MATH

Tommy bought 8 yards (7 m) of fence to make a cage for his new puppy. He only used 20 feet (6 m). How many feet did he have left? Hint: There are 3 feet in 1 yard.

_____

SCIENCE

Which of the following is an element: water, sugar, carbon, or salt?

_____

GEOGRAPHY

The Statue of Liberty is located in which city?

_____

DID YOU KNOW?

The Aztecs built their homes in modern-day Mexico City because they took an eagle holding a snake in its mouth as a sign. Do you believe in signs? Write about a sign or lucky charm that is important to you.

© Learning Resources, Inc.

ANSWER KEY

Lesson 11

LANGUAGE (correct this sentence)

we don't got cousins in hour family **We don't have cousins in our family.**

MATH

The total snowfall for the last 3 years was 104 inches (264 cm). Twice as much snow fell the 1st year compared to the 2nd year. If 56 inches (142 cm) fell the 3rd year, how much fell the 1st year? How much fell the 2nd year?

First Year: 32 inches (81 cm),
Second Year: 16 inches (41 cm)

GEOGRAPHY

What is the longest river in the United States?

The Mississippi River

SCIENCE

A zoologist is a person who studies _____.

Animals

DID YOU KNOW?

Precipitation can be snow, hail, and rain. Pick one of these types of precipitation, and write what you know and what you want to know about it.

ANSWER KEY

Lesson 12

LANGUAGE (correct this sentence)

ashley said I want to go to uncle bobbys for thanksgiving

Ashley said, "I want to go to Uncle Bobby's for Thanksgiving."

MATH

Tommy bought 8 yards (7 m) of fence to make a cage for his new puppy. He only used 20 feet (6 m). How many feet did he have left? Hint: There are 3 feet in 1 yard.

4 feet (1.2 m)

GEOGRAPHY

The Statue of Liberty is located in which city?

New York City

SCIENCE

Which of the following is an element: water, sugar, carbon, or salt?

carbon

DID YOU KNOW?

The Aztecs built their homes in modern-day Mexico City because they took an eagle holding a snake in its mouth as a sign. Do you believe in signs? Write about a sign or lucky charm that is important to you.

© Learning Resources, Inc.

Lesson 13

Name: _____

LANGUAGE (correct this sentence)

I havent never been to an iceskating rink before _____

MATH

There are 7 children and 4 dogs playing in a yard. What is the total number of heads and legs in that yard?

_____

SCIENCE

What's the name for the process that plants use to turn the Sun's light into energy to grow?

_____

GEOGRAPHY

What body of water does the tunnel connecting England and France cross?

_____

DID YOU KNOW?

One community can have many habitats, or places that animals live. List all of the habitats around the school (trees, ponds, the ground, etc.). What do you think lives in each?

Lesson 14

Name: _____

LANGUAGE (correct this sentence)

I wont eat no onions and pickles on my hamburger shouted samantha _____

MATH

Patti's mom made a cake and cut it into 8 pieces. Patti ate 2 pieces and Jeff ate 4 pieces. What percent of the cake did Patti eat? What percentage did Jeff eat? What percentage did they eat together?

_____

SCIENCE

What is the name of the planet that is closest to the Sun?

_____

GEOGRAPHY

What is the largest continent?

_____

DID YOU KNOW?

Thanksgiving is a time for giving thanks. Write about three things or people for which you are thankful.

© Learning Resources, Inc.

ANSWER KEY

Lesson 13

LANGUAGE (correct this sentence)

I havent never been to an iceskating rink before

I have never been to an ice-skating rink before.

MATH

There are 7 children and 4 dogs playing in a yard. What is the total number of heads and legs in that yard?

There are 11 heads and 30 legs

SCIENCE

What's the name for the process that plants use to turn the Sun's light into energy to grow?

Photosynthesis

GEOGRAPHY

What body of water does the tunnel connecting England and France cross?

The English Channel

DID YOU KNOW?

One community can have many habitats, or places that animals live. List all of the habitats around the school (trees, ponds, the ground, etc.). What do you think lives in each?

ANSWER KEY

Lesson 14

LANGUAGE (correct this sentence)

I wont eat no onions and pickles on my hamburger shouted samantha

"I won't eat any onions and pickles on my hamburger!" shouted Samantha.

MATH

Patti's mom made a cake and cut it into 8 pieces. Patti ate 2 pieces and Jeff ate 4 pieces. What percent of the cake did Patti eat? What percentage did Jeff eat? What percentage did they eat together?

Patti ate 25%, Jeff ate 50%, and they ate 75% of the pie together.

SCIENCE

What is the name of the planet that is closest to the Sun?

Mercury

GEOGRAPHY

What is the largest continent?

Asia

DID YOU KNOW?

Thanksgiving is a time for giving thanks. Write about three things or people for which you are thankful.

© Learning Resources, Inc.

Lesson 15

Name: _____

LANGUAGE (correct this sentence)

please don't eat the cookies in you're lunch first _____

MATH

Anne Marie went to the store with a $20 bill to buy some shoes. On the way, she bought a soda for $1.49, gum for $.85, and a notebook for $2.09. Did she have enough to buy shoes that cost $17.99?

_____

SCIENCE

What natural masses can be classified as sedimentary, igneous, or metamorphic?

_____

GEOGRAPHY

What is the only U.S. state that is made up of islands?

_____

DID YOU KNOW?

The circulatory system carries blood all around your body. Write a story about a drop of blood's adventure through the body.

Lesson 16

Name: _____

LANGUAGE (correct this sentence)

dr amis asked whose my first patient today _____

MATH

A one 1-pound (.5-kg) bag of rice costs $2.37 while another 1-pound (.5-kg) bag costs $3.67. What would be the least expensive price for 7 pounds (3.2 kg) of rice?

_____

SCIENCE

What is the term for living things?

_____

GEOGRAPHY

In what European country is Berlin the capital?

_____

DID YOU KNOW?

The Prime Meridian divides the world into eastern and western hemispheres and runs through England. Write about what you would find if you went to England.

© Learning Resources, Inc.

ANSWER KEY

Lesson 15

LANGUAGE (correct this sentence)

please don't eat the cookies in you're lunch first

Please don't eat the cookies in your lunch first.

MATH

Anne Marie went to the store with a $20 bill to buy some shoes. On the way, she bought a soda for $1.49, gum for $.85, and a notebook for $2.09. Did she have enough to buy shoes that cost $17.99?

No, she only had $15.57 left.

GEOGRAPHY

What is the only U.S. state that is made up of islands?

Hawaii

SCIENCE

What natural masses can be classified as sedimentary, igneous, or metamorphic?

Rocks

DID YOU KNOW?

The circulatory system carries blood all around your body. Write a story about a drop of blood's adventure through the body.

ANSWER KEY

Lesson 16

LANGUAGE (correct this sentence)

dr amis asked whose my first patient today **Dr. Amis asked, "Who's my first patient today?"**

MATH

A one 1-pound (.5-kg) bag of rice costs $2.37 while another 1-pound (.5-kg) bag costs $3.67. What would be the least expensive price for 7 pounds (3.2 kg) of rice?

$16.59

GEOGRAPHY

In what European country is Berlin the capital?

Germany

SCIENCE

What is the term for living things?

Organisms

DID YOU KNOW?

The Prime Meridian divides the world into eastern and western hemispheres and runs through England. Write about what you would find if you went to England.

© Learning Resources, Inc.

Lesson 17

Name: _____

LANGUAGE (correct this sentence)

is my appointment at 300 or 330 inquired ms smith _____

MATH

Karen's company transferred her to England for 3 1/2 years. How many days was she in England?

_____

SCIENCE

How many main colors are there in the spectrum?

_____

GEOGRAPHY

In what city, country, and continent is the Eiffel Tower located?

_____

DID YOU KNOW?

Mosquitoes pierce skin to suck up blood. Create a commercial for a product that helps prevent mosquito bites. Include the scene for the commercial and the dialogue for the actors.

Lesson 18

Name: _____

LANGUAGE (correct this sentence)

are you going buy youself to by that book. _____

MATH

What three consecutive odd numbers have the sum of 339?

_____

SCIENCE

Stick a thumbtack into a pencil eraser. Rub the thumbtack very quickly against the surface of your desk. Touch it to your skin. What do you feel? Why?

_____

GEOGRAPHY

Which two continents are entirely in the Southern Hemisphere?

_____

DID YOU KNOW?

Amphibians and reptiles are cold-blooded animals. Their temperature changes with the temperature of their environment. Imagine you are a cold-blooded animal. Describe yourself and what life is like being cold-blooded in your area.

© Learning Resources, Inc.

ANSWER KEY

Lesson 17

LANGUAGE (correct this sentence)

is my appointment at 300 or 330 inquired ms smith

"Is my appointment at 3:00 or 3:30?" inquired Ms. Smith.

MATH

Karen's company transferred her to England for 3 1/2 years. How many days was she in England?

1.277.5 or 1,278 days

SCIENCE

How many main colors are there in the spectrum?

7 colors

GEOGRAPHY

In what city, country, and continent is the Eiffel Tower located?

Paris, France, Europe

DID YOU KNOW?

Mosquitoes pierce skin to suck up blood. Create a commercial for a product that helps prevent mosquito bites. Include the scene for the commercial and the dialogue for the actors.

ANSWER KEY

Lesson 18

LANGUAGE (correct this sentence)

are you going buy youself to by that book. **Are you going by yourself to buy that book?**

MATH

What three consecutive odd numbers have the sum of 339?

111, 113, 115

SCIENCE

Stick a thumbtack into a pencil eraser. Rub the thumbtack very quickly against the surface of your desk. Touch it to your skin. What do you feel? Why?

The thumbtack should be warm because of friction.

GEOGRAPHY

Which two continents are entirely in the Southern Hemisphere?

Australia and Antarctica

DID YOU KNOW?

Amphibians and reptiles are cold-blooded animals. Their temperature changes with the temperature of their environment. Imagine you are a cold-blooded animal. Describe yourself and what life is like being cold-blooded in your area.

© Learning Resources, Inc.

Lesson 19

Name: _____

LANGUAGE (correct this sentence)

the teachers has taught for many years at elm street school _____

MATH

If the green bridge is 3.5 times as long as the red bridge, and the red bridge is 74 feet (22.6 m) long, how many feet longer is the green bridge than the red bridge?

_____

SCIENCE

Planets closer to the sun take longer to orbit the sun. True or False?

_____

GEOGRAPHY

What country is south of the United States but part of North America?

_____

DID YOU KNOW?

A civilization from the past lived in apartment-like structures in Colorado! Write about why living close to your friends is great if you do, or what you would do if you lived closer to your friends.

Lesson 20

Name: _____

LANGUAGE (correct this sentence)

This is the most happiest i've ever been _____

MATH

A class of 28 students has 16 girls and 12 boys. If 3/4 of the girls and all but 2 of the boys are in the school play, how many children are in the play?

_____

SCIENCE

In 1280, Roger Bacon invented spectacles. He also invented the magnifying glass and mirror. List two alternatives to wearing spectacles.

_____

GEOGRAPHY

What is the name of the canal in Central America that links the Atlantic and Pacific Oceans?

_____

DID YOU KNOW?

Invertebrates like worms and insects do not have a spinal column (no backbone). Write about the life of a worm without a backbone. How do you think it helps the worm?

© Learning Resources, Inc.

ANSWER KEY

Lesson 19

LANGUAGE (correct this sentence)

the teachers has taught for many years at elm street school

The teachers have taught for many years at Elm Street School.

MATH

If the green bridge is 3.5 times as long as the red bridge, and the red bridge is 74 feet (22.6 m) long, how many feet longer is the green bridge than the red bridge?

185 feet (56.4 m)

GEOGRAPHY

What country is south of the United States but part of North America?

Mexico

SCIENCE

Planets closer to the sun take longer to orbit the sun. True or False?

False, planets closer to the sun take less time to orbit it.

DID YOU KNOW?

A civilization from the past lived in apartment-like structures in Colorado! Write about why living close to your friends is great if you do, or what you would do if you lived closer to your friends.

ANSWER KEY

Lesson 20

LANGUAGE (correct this sentence)

This is the most happiest i've ever been **This is the happiest I've ever been!**

MATH

A class of 28 students has 16 girls and 12 boys. If 3/4 of the girls and all but 2 of the boys are in the school play, how many children are in the play?

22 children

GEOGRAPHY

What is the name of the canal in Central America that links the Atlantic and Pacific Oceans?

The Panama Canal

SCIENCE

In 1280, Roger Bacon invented spectacles. He also invented the magnifying glass and mirror. List two alternatives to wearing spectacles.

Sunglasses, bifocals, contact lenses, surgery

DID YOU KNOW?

Invertebrates like worms and insects do not have a spinal column (no backbone). Write about the life of a worm without a backbone. How do you think it helps the worm?

© Learning Resources, Inc.

Lesson 21

Name: _____

LANGUAGE (correct this sentence)

we throwed him an party for his graduation last june _____

MATH

Teresa ate a 1/4 pound (.2 kg) hamburger every day at lunch for 2 weeks. How many pounds of hamburger did she eat in that time?

_____

SCIENCE

Water boils at 100 degrees Celsius. This is ___ degrees Fahrenheit.

_____

GEOGRAPHY

Name the mountain range that separates France from Spain. Is it the Pyrenees or the Himalayas?

_____

DID YOU KNOW?

It can feel really good to earn money. Write about a time when you earned money and about something you bought with the money.

Lesson 22

Name: _____

LANGUAGE (correct this sentence)

jane growed three inches last Spring. _____

MATH

For dessert you may choose from chocolate chip, oatmeal, or peanut butter cookies and milk, orange juice, or lemonade to drink. How many different combinations of cookies and drinks may you choose from?

_____

SCIENCE

What microscopic creature can only reproduce in the living cells of another organism? Have you ever encountered one of these creatures?

_____

GEOGRAPHY

What are Minnesota's twin cities?

_____

DID YOU KNOW?

Some muscles are involuntary. You don't have to tell them what to do, like a heart. Write an infomercial by the heart, explaining how it does its job without your help.

© Learning Resources, Inc.

ANSWER KEY

Lesson 21

LANGUAGE (correct this sentence)

we throwed him an party for his graduation last june

We threw him a party for his graduation last June.

MATH

Teresa ate a 1/4 pound (.2 kg) hamburger every day at lunch for 2 weeks. How many pounds of hamburger did she eat in that time?

3½ pounds (1.5 kg)

SCIENCE

Water boils at 100 degrees Celsius. This is ___ degrees Fahrenheit.

212 degrees Fahrenheit

GEOGRAPHY

Name the mountain range that separates France from Spain. Is it the Pyrenees or the Himalayas?

The Pyrenees

DID YOU KNOW?

It can feel really good to earn money. Write about a time when you earned money and about something you bought with the money.

ANSWER KEY

Lesson 22

LANGUAGE (correct this sentence)

jane growed three inches last Spring. **Jane grew three inches last spring.**

MATH

For dessert you may choose from chocolate chip, oatmeal, or peanut butter cookies and milk, orange juice, or lemonade to drink. How many different combinations of cookies and drinks may you choose from?

9

SCIENCE

What microscopic creature can only reproduce in the living cells of another organism? Have you ever encountered one of these creatures?

Parasite

GEOGRAPHY

What are Minnesota's twin cities?

Minneapolis and St. Paul

DID YOU KNOW?

Some muscles are involuntary. You don't have to tell them what to do, like a heart. Write an infomercial by the heart, explaining how it does its job without your help.

© Learning Resources, Inc.

Lesson 23

Name: _____

LANGUAGE (correct this sentence)

watch out she yelled that truck is backing up _____

MATH

If you average 55 miles per hour (88.5 km/h) on a 9-hour trip, how many miles will you go? About how many miles per minute are you going?

_____

SCIENCE

Would an object on Venus or Saturn weigh about the same as an object on Earth? Why?

_____

GEOGRAPHY

Death Valley is located in which U.S. state?

_____

DID YOU KNOW?

The equator divides the world into Northern and Southern Hemispheres. Write a postcard to a friend describing your travels to a country in the Southern Hemisphere.

Lesson 24

Name: _____

LANGUAGE (correct this sentence)

cassidy saw an dog swimming in the pond last knight _____

MATH

Don is the running back on his school football team. He ran 124 yards (111.6 m) last Friday night but only carried the ball 4 times. His first carry was for 76 yards (68.4 m). What was his average for the last 3 carries?

_____

SCIENCE

What 4 things are needed for plants to make food?

_____

GEOGRAPHY

What is the only continent that is also a country?

_____

DID YOU KNOW?

When an insect grows out of its hard skin, the insect sheds its skin. Write about a grasshopper whose covering is too small and tight.

© Learning Resources, Inc.

ANSWER KEY

Lesson 23

LANGUAGE (correct this sentence)

watch out she yelled that truck is backing up **"Watch out!" she yelled. "That truck is backing up!"**

MATH

If you average 55 miles per hour (88.5 km/h) on a 9-hour trip, how many miles will you go? About how many miles per minute are you going?

495 miles (796.5 km), .916 or .92 miles per minute (1.475 or 1.5 km)

SCIENCE

Would an object on Venus or Saturn weigh about the same as an object on Earth? Why?

Venus because it is closer to the sun, as is Earth, than Saturn.

GEOGRAPHY

Death Valley is located in which U.S. state?

Arizona

DID YOU KNOW?

The equator divides the world into Northern and Southern Hemispheres. Write a postcard to a friend describing your travels to a country in the Southern Hemisphere.

ANSWER KEY

Lesson 24

LANGUAGE (correct this sentence)

cassidy saw an dog swimming in the pond last knight

Cassidy saw a dog swimming in the pond last night.

MATH

Don is the running back on his school football team. He ran 124 yards (111.6 m) last Friday night but only carried the ball 4 times. His first carry was for 76 yards (68.4 m). What was his average for the last 3 carries?

16 yards (14.4 m) per foot

SCIENCE

What 4 things are needed for plants to make food?

Water, light, carbon dioxide, chlorophyll

GEOGRAPHY

What is the only continent that is also a country?

Australia

DID YOU KNOW?

When an insect grows out of its hard skin, the insect sheds its skin. Write about a grasshopper whose covering is too small and tight.

© Learning Resources, Inc.

Lesson 25

Name: _____

LANGUAGE (correct this sentence)

We needs to be at the bus stop by 730 or well miss hour bus _____

MATH

Karen and her family went to the movies. Tickets cost $7.75 for adults and $4.50 for kids and senior citizens. What was the total cost for 2 adults, 3 kids, and 1 senior citizen?

_____

SCIENCE

Put the following terms in order to describe the life cycle of a butterfly: adult, egg, pupa, and larva.

_____

GEOGRAPHY

What river is the largest tributary, or branch, of the Mississippi River?

_____

DID YOU KNOW?

An anemometer measures the speed of wind. Write about a time when you were caught outside on a windy day. What did it feel like?

Lesson 26

Name: _____

LANGUAGE (correct this sentence)

jillian can swim fastest then anyone i know _____

MATH

The total weight of a family is 522 pounds (237 kg). The father, Glen, weighs 208 pounds (94 kg); the mother, Judy, weighs 50 pounds (23 kg) more than the daughter, Michelle, who weighs 76 pounds (35 kg). Her sister, Cathy, weighs 36 pounds (16 kg) more than Michelle. What is the total weight of the 3 women?

_____

SCIENCE

What is the average body temperature for a human in degrees Fahrenheit?

_____

GEOGRAPHY

The Golden Gate Bridge is located in what U.S. city?

_____

DID YOU KNOW?

Columbus died still thinking that he had reached Asia instead of traveling to the Americas. Write a letter to Christopher Columbus, letting him know that he saw America and what life is like today.

© Learning Resources, Inc.

ANSWER KEY

Lesson 25

LANGUAGE (correct this sentence)

We needs to be at the bus stop by 730 or well miss hour bus

We need to be at the bus stop by 7:30, or we'll miss our bus.

MATH

Karen and her family went to the movies. Tickets cost $7.75 for adults and $4.50 for kids and senior citizens. What was the total cost for 2 adults, 3 kids, and 1 senior citizen?

$33.50

SCIENCE

Put the following terms in order to describe the life cycle of a butterfly: adult, egg, pupa, and larva.

Egg, larva, pupa, adult

GEOGRAPHY

What river is the largest tributary, or branch, of the Mississippi River?

Missouri River

DID YOU KNOW?

An anemometer measures the speed of wind. Write about a time when you were caught outside on a windy day. What did it feel like?

ANSWER KEY

Lesson 26

LANGUAGE (correct this sentence)

jillian can swim fastest then anyone i know

Jillian can swim faster than anyone I know.

MATH

The total weight of a family is 522 pounds (237 kg). The father, Glen, weighs 208 pounds (94 kg); the mother, Judy, weighs 50 pounds (23 kg) more than the daughter, Michelle, who weighs 76 pounds (35 kg). Her sister, Cathy, weighs 36 pounds (16 kg) more than Michelle. What is the total weight of the 3 women?

314 pounds (142 kg)

SCIENCE

What is the average body temperature for a human in degrees Fahrenheit?

98.6 degrees Fahrenheit

GEOGRAPHY

The Golden Gate Bridge is located in what U.S. city?

San Francisco

DID YOU KNOW?

Columbus died still thinking that he had reached Asia instead of traveling to the Americas. Write a letter to Christopher Columbus, letting him know that he saw America and what life is like today.

© Learning Resources, Inc.

Lesson 27

Name: _____

LANGUAGE (correct this sentence)

are ate kittens is growing bigger each day said drew _____

MATH

Vegetable oil costs $.16 for 1 ounce. If Carl bought 2 1/2 quarts (2.8 l) of vegetable oil, how much did he pay? Hint: there are 32 ounces in 1 quart.

_____

SCIENCE

List the seven different colors that make up white light.

_____

GEOGRAPHY

The Ozark Mountains lie in the northern part of what state?

_____

DID YOU KNOW?

A predator hunts for animals to eat, and prey is a hunted animal. Write a story about an owl that is hunting through the woods for a mouse to eat.

Lesson 28

Name: _____

LANGUAGE (correct this sentence)

is miss smiths brownie troop gonna sing the national anthem at the ballgame

_____

MATH

Becky scored an average of 85% on 4 tests. She scored 96% on the first, 74% on the second, and 88% on the third. What did she score on the fourth test?

_____

SCIENCE

Which of the following cloud types would most likely cause rain: cumulonimbus, stratus, or cirrus?

_____

GEOGRAPHY

Which city in Pennsylvania is famous for making chocolate?

_____

DID YOU KNOW?

Stress can hurt your stomach. Write about a time when you had butterflies in your stomach or felt your stomach in your throat.

© Learning Resources, Inc.

ANSWER KEY

Lesson 27

LANGUAGE (correct this sentence)

are ate kittens is growing bigger each day said drew

"Our eight kittens are growing bigger each day," said Drew.

MATH

Vegetable oil costs $.16 for 1 ounce. If Carl bought 2 1/2 quarts (2.8 l) of vegetable oil, how much did he pay? Hint: there are 32 ounces in 1 quart.

$12.80

SCIENCE

List the seven different colors that make up white light.

Red, orange, yellow, green, blue, indigo, violet

GEOGRAPHY

The Ozark Mountains lie in the northern part of what state?

Arkansas

DID YOU KNOW?

A predator hunts for animals to eat, and prey is a hunted animal. Write a story about an owl that is hunting through the woods for a mouse to eat.

ANSWER KEY

Lesson 28

LANGUAGE (correct this sentence)

is miss smiths brownie troop gonna sing the national anthem at the ballgame

Is Ms. Smith's Brownie troop going to sing the "National Anthem" at the ball game?

MATH

Becky scored an average of 85% on 4 tests. She scored 96% on the first, 74% on the second, and 88% on the third. What did she score on the fourth test?

82%

SCIENCE

Which of the following cloud types would most likely cause rain: cumulonimbus, stratus, or cirrus?

cumulonimbus

GEOGRAPHY

Which city in Pennsylvania is famous for making chocolate?

Hershey

DID YOU KNOW?

Stress can hurt your stomach. Write about a time when you had butterflies in your stomach or felt your stomach in your throat.

© Learning Resources, Inc.

Lesson 29

Name: _____

LANGUAGE (correct this sentence)

dont sign your name on that paper said mr carter _____

MATH

The distance from Oakton to Platteville is 3.5 times farther than the distance from Oakton to Clinton. The distance from Oakton to Clinton is 1.5 miles (2.4 km). How many miles is it from Oakton to Platteville?

_____

SCIENCE

Which of the following continents has the most rainforests: Europe, South America, or Antarctica?

_____

GEOGRAPHY

What European country is well known for its windmills and tulips?

_____

DID YOU KNOW?

The food pyramid provides guidelines you should use to eat healthy everyday. Create a breakfast, lunch, and dinner menu that follows the guidelines of the food pyramid.

Lesson 30

Name: _____

LANGUAGE (correct this sentence)

abby asked why doesnt he never do his chores _____

MATH

What would be the next number in the following sequence? 1, 2, 4, 7, 11, 16, 22

_____

SCIENCE

Do molecules of water move faster if boiling or if frozen?

_____

GEOGRAPHY

In what country is the Leaning Tower of Pisa?

_____

DID YOU KNOW?

The scale on a map tells you how many miles are in each inch. Write about a state you would like to visit that is at least 200 miles away from you. What is it about that state you want to see?

© Learning Resources, Inc.

ANSWER KEY

Lesson 29

LANGUAGE (correct this sentence)

dont sign your name on that paper said mr carter

"Don't sign your name on that paper," said Mr. Carter.

MATH

The distance from Oakton to Platteville is 3.5 times farther than the distance from Oakton to Clinton. The distance from Oakton to Clinton is 1.5 miles (2.4 km). How many miles is it from Oakton to Platteville?

5.25 miles (8.4 m)

GEOGRAPHY

What European country is well known for its windmills and tulips?

Holland/Netherlands

SCIENCE

Which of the following continents has the most rainforests: Europe, South America, or Antarctica?

South America

DID YOU KNOW?

The food pyramid provides guidelines you should use to eat healthy everyday. Create a breakfast, lunch, and dinner menu that follows the guidelines of the food pyramid.

ANSWER KEY

Lesson 30

LANGUAGE (correct this sentence)

abby asked why doesnt he never do his chores

Abby asked, "Why doesn't he ever do his chores?"

MATH

What would be the next number in the following sequence? 1, 2, 4, 7, 11, 16, 22

29

GEOGRAPHY

In what country is the Leaning Tower of Pisa?

Italy

SCIENCE

Do molecules of water move faster if boiling or if frozen?

Boiling

DID YOU KNOW?

The scale on a map tells you how many miles are in each inch. Write about a state you would like to visit that is at least 200 miles away from you. What is it about that state you want to see?

© Learning Resources, Inc.

Lesson 31

Name: _____

LANGUAGE (correct this sentence)

that peace of cake is two big too eat said gloria _____

MATH

A car leaves Greenville at 10:00 a.m., traveling at an average of 60 miles per hour (97 km/h). Rockford is 180 miles (290 km) away. At what time will the car get to Rockford?

_____

SCIENCE

What is the purpose of the thorns on a rosebush?

_____

GEOGRAPHY

The London Bridge stretches across which lake in Arizona: Lake Michigan, Lake Havasu, or Brown Lake

_____

DID YOU KNOW?

Caterpillars do nothing but eat after they hatch. Write about a leaf-eating contest between a caterpillar, ant, and ladybug. Who would win?

Lesson 32

Name: _____

LANGUAGE (correct this sentence)

There grandmother baked fresh bread and they all eight it _____

MATH

Marilyn bought 12 feet (3.7 m) of ribbon to wrap some presents. She had 36 inches (91.4 cm) of ribbon left over. How many feet did she use? Hint: There are 12 inches in 1 foot.

_____

SCIENCE

List three activities you do each day that help contribute to your body's hygiene.

_____

GEOGRAPHY

Which two rivers meet south of St. Louis, Missouri?

_____

DID YOU KNOW?

There are a variety of cloud types: cumulus, stratus, cirrus, and cumulonimbus. Describe the clouds that are out today. Then, look up the different kinds of clouds to identify them.

© Learning Resources, Inc.

ANSWER KEY

Lesson 31

LANGUAGE (correct this sentence)

that peace of cake is two big too eat said gloria

"That piece of cake is too big to eat," said Gloria.

MATH

A car leaves Greenville at 10:00 a.m., traveling at an average of 60 miles per hour (97 km/h). Rockford is 180 miles (290 km) away. At what time will the car get to Rockford?

1:00 p.m.

SCIENCE

What is the purpose of the thorns on a rosebush?

Protection

GEOGRAPHY

The London Bridge stretches across which lake in Arizona: Lake Michigan, Lake Havasu, or Brown Lake

Lake Havasu

DID YOU KNOW?

Caterpillars do nothing but eat after they hatch. Write about a leaf-eating contest between a caterpillar, ant, and ladybug. Who would win?

ANSWER KEY

Lesson 32

LANGUAGE (correct this sentence)

There grandmother baked fresh bread and they all eight it

Their grandmother baked fresh bread, and they all ate it.

MATH

Marilyn bought 12 feet (3.7 m) of ribbon to wrap some presents. She had 36 inches (91.4 cm) of ribbon left over. How many feet did she use? Hint: There are 12 inches in 1 foot.

9 feet

SCIENCE

List three activities you do each day that help contribute to your body's hygiene.

Answers will vary but may include washing hair, brushing teeth, washing body, etc.

GEOGRAPHY

Which two rivers meet south of St. Louis, Missouri?

Mississippi and Missouri Rivers

DID YOU KNOW?

There are a variety of cloud types: cumulus, stratus, cirrus, and cumulonimbus. Describe the clouds that are out today. Then, look up the different kinds of clouds to identify them.

© Learning Resources, Inc.

Lesson 33

Name: _____

LANGUAGE (correct this sentence)

How did you due on youre test asked sheila _____

MATH

Mark had $1.00 to get his mother 4 ounces (113 g) of olive oil. Brand A costs $0.25 per ounce. Brand B costs $0.36 per ounce. Brand C cost $0.44 per ounce. Which brand could he afford?

_____

SCIENCE

How many bones are in the human body?

_____

GEOGRAPHY

New Orleans, _____(state) is home to Lake Pontchartrain Causeway, the world's longest bridge over water.

_____

DID YOU KNOW?

Magellan was a seaman who tried to travel around the world. Write about one goal that you would like to achieve this year.

Lesson 34

Name: _____

LANGUAGE (correct this sentence)

will you please put all of them papers in the recycling bin _____

MATH

Carolyn can keep 25% of the money for every candy bar she sells for her club. If she sells 36 candy bars at $1.00 per candy bar, how much money will she get to keep?

_____

SCIENCE

Which body system helps break down food: skeletal, reproductive, or digestive?

_____

GEOGRAPHY

What is the name of the volcano in Washington that exploded in 1980?

_____

DID YOU KNOW?

An adaptation is something an animal has to help it survive in its environment. Describe the adaptations a fish would need to survive on land.

© Learning Resources, Inc.

ANSWER KEY

Lesson 33

LANGUAGE (correct this sentence)

How did you due on youre test asked sheila

"How did you do on your test?" asked Sheila.

MATH

Mark had $1.00 to get his mother 4 ounces (113 g) of olive oil. Brand A costs $0.25 per ounce. Brand B costs $0.36 per ounce. Brand C cost $0.44 per ounce. Which brand could he afford?

Brand A

SCIENCE

How many bones are in the human body?

206 bones

GEOGRAPHY

New Orleans, _____(state) is home to Lake Pontchartrain Causeway, the world's longest bridge over water.

Louisiana

DID YOU KNOW?

Magellan was a seaman who tried to travel around the world? Write about one goal that you would like to achieve this year.

ANSWER KEY

Lesson 34

LANGUAGE (correct this sentence)

will you please put all of them papers in the recycling bin

Will you please put all of those papers in the recycling bin?

MATH

Carolyn can keep 25% of the money for every candy bar she sells for her club. If she sells 36 candy bars at $1.00 per candy bar, how much money will she get to keep?

$9.00

SCIENCE

Which body system helps break down food: skeletal, reproductive, or digestive?

Digestive system

GEOGRAPHY

What is the name of the volcano in Washington that exploded in 1980?

Mount Saint Helens

DID YOU KNOW?

An adaptation is something an animal has to help it survive in its environment. Describe the adaptations a fish would need to survive on land.

© Learning Resources, Inc.

Lesson 35

Name: _____

LANGUAGE (correct this sentence)

bobby jessica and brent saw a movie called space aliens on Friday night

_____

MATH

Marcie walked around her block 6 times. If her block is 40 yards (37 m) long and 40 yards (37 m) wide, how many yards did she walk?

_____

SCIENCE

There is more oxygen than nitrogen in the air we breathe. True or False?

_____

GEOGRAPHY

What is the name of the major fault line that runs through part of California?

_____

DID YOU KNOW?

It takes courage to stand up for what you believe in. Explain something you believe in strongly.

Lesson 36

Name: _____

LANGUAGE (correct this sentence)

derek didnt play no innings in the baseball game today _____

MATH

A red train and a blue train leave Sterling at 2:00 p.m. for Amherst, which is 270 miles away (434 km). The red train averages 90 miles per hour (145 km/h) and the blue train averages 60 miles per hour (97 km/h). What time will each train get to Amherst?

_____

SCIENCE

Why is it dangerous to use electrical appliances in and around water?

_____

GEOGRAPHY

What is the capital of Czechoslovakia?

_____

DID YOU KNOW?

The nervous system sends messages to and from your brain. It is a very fast system. Explain a time when the nervous system protected you from danger.

© Learning Resources, Inc.

ANSWER KEY

Lesson 35

LANGUAGE (correct this sentence)

bobby jessica and brent saw a movie called space aliens on Friday night

Bobby, Jessica, and Brent saw a movie called Space Aliens on Friday night.

MATH

Marcie walked around her block 6 times. If her block is 40 yards (37 m) long and 40 yards (37 m) wide, how many yards did she walk?

960 yards (888 m)

SCIENCE

There is more oxygen than nitrogen in the air we breathe. True or False?

False, nitrogen makes up much of the air we breathe.

GEOGRAPHY

What is the name of the major fault line that runs through part of California?

San Andreas Fault

DID YOU KNOW?

It takes courage to stand up for what you believe in. Explain something you believe in strongly.

ANSWER KEY

Lesson 36

LANGUAGE (correct this sentence)

derek didnt play no innings in the baseball game today

Derek didn't play any innings in the baseball game today.

MATH

A red train and a blue train leave Sterling at 2:00 p.m. for Amherst, which is 270 miles away (434 km). The red train averages 90 miles per hour (145 km/h) and the blue train averages 60 miles per hour (97 km/h). What time will each train get to Amherst?

Red train: 5:00 p.m., blue train: 6:30 p.m.

SCIENCE

Why is it dangerous to use electrical appliances in and around water?

Since water is a good conductor of electricity, someone using electrical appliances in and around water is in danger of electrocution.

GEOGRAPHY

What is the capital of Czechoslovakia?

Prague

DID YOU KNOW?

The nervous system sends messages to and from your brain. It is a very fast system. Explain a time when the nervous system protected you from danger.

© Learning Resources, Inc.

Lesson 37

Name: _____

LANGUAGE (correct this sentence)

my brother donald went to eastern illinois university _____

MATH

Brian's father is 45 years old, his mother is 43, his twin sisters are 12, and his brother is 10. If the total of the family's age is 130, how old is Brian?

_____

SCIENCE

What is the term for an animal that has a spine or backbone?

_____

GEOGRAPHY

In what city was the Declaration of Independence signed?

_____

DID YOU KNOW?

People in the United States live in a climate zone called the temperate zone. What do you think "temperate zone" means? Write about life in that kind on zone.

Lesson 38

Name: _____

LANGUAGE (correct this sentence)

when the whether are cold we always go to the hill to sled _____

MATH

The football team scored 35 points in one whole game. If the team scored 7 points in the first quarter and 4 times that much in the second quarter, how many points did the team score in the second quarter?

_____

SCIENCE

What is a botanist?

_____

GEOGRAPHY

Quito is the capital of what country?

_____

DID YOU KNOW?

Insects do not have bones, but rather a tough material outside their bodies called an exoskeleton. What would it be like to be an insect during the summer? Write about it.

© Learning Resources, Inc.

ANSWER KEY

Lesson 37

LANGUAGE (correct this sentence)

my brother donald went to eastern illinois university

My brother, Donald, went to Eastern Illinois University.

MATH

Brian's father is 45 years old, his mother is 43, his twin sisters are 12, and his brother is 10. If the total of the family's age is 130, how old is Brian?

8-years old

SCIENCE

What is the term for an animal that has a spine or backbone?

Vertebrate

GEOGRAPHY

In what city was the Declaration of Independence signed?

Philadelphia, Pennsylvania

DID YOU KNOW?

People in the United States live in a climate zone called the temperate zone. What do you think "temperate zone" means? Write about life in that kind on zone.

ANSWER KEY

Lesson 38

LANGUAGE (correct this sentence)

when the whether are cold we always go to the hill to sled

When the weather is cold, we always go to the hill to sled.

MATH

The football team scored 35 points in one whole game. If the team scored 7 points in the first quarter and 4 times that much in the second quarter, how many points did the team score in the second quarter?

28 points

SCIENCE

What is a botanist?

Someone who studies plants.

GEOGRAPHY

Quito is the capital of what country?

Ecuador

DID YOU KNOW?

Insects do not have bones, but rather a tough material outside their bodies called an exoskeleton. What would it be like to be an insect during the summer? Write about it.

© Learning Resources, Inc.

Lesson 39

Name: _____

LANGUAGE (correct this sentence)

george shouted look out for that car _____

MATH

If limes cost $1.24 per half pound, how much do 3 1/2 pounds (1.6 kg) cost?

_____

SCIENCE

What is the difference between an element and a compound?

_____

GEOGRAPHY

In which ocean is the Bermuda Triangle found?

_____

DID YOU KNOW?

Magnets have a north pole on one end and a south pole on the other end. Write down 10 objects that you could pick up with a magnet, and then try it to see if you were right.

Lesson 40

Name: _____

LANGUAGE (correct this sentence)

After bob gived his brother a snack he had one to _____

MATH

If 3/5 of the children in a class have brown hair, 1/5 have black hair, and 1/5 have blond hair, what percentage of the children have dark hair?

_____

SCIENCE

Would an object weigh more at the top of a mountain or at sea level? Why?

_____

GEOGRAPHY

What 27-mile (43-km) long structure split Berlin, Germany in two from 1961 to 1989?

_____

DID YOU KNOW?

An Italian city-state was a city that was ruled like a country in the 1400s. Name one school rule that you could use at home. Explain how.

© Learning Resources, Inc.

ANSWER KEY

Lesson 39

LANGUAGE (correct this sentence)

george shouted look out for that car **George shouted, "Look out for that car!"**

MATH

If limes cost $1.24 per half pound, how much do 3 1/2 pounds (1.6 kg) cost?

$8.68

SCIENCE

What is the difference between an element and a compound?

An element is made up of 1 atom, a compound is a group of elements.

GEOGRAPHY

In which ocean is the Bermuda Triangle found?

Atlantic Ocean

DID YOU KNOW?

Magnets have a north pole on one end and a south pole on the other end. Write down 10 objects that you could pick up with a magnet, and then try it to see if you were right.

ANSWER KEY

Lesson 40

LANGUAGE (correct this sentence)

After bob gived his brother a snack he had one to

After Bob gave his brother a snack, he had one, too.

MATH

If 3/5 of the children in a class have brown hair, 1/5 have black hair, and 1/5 have blond hair, what percentage of the children have dark hair?

80%

SCIENCE

Would an object weigh more at the top of a mountain or at sea level? Why?

An object would weigh more at sea level because it is closer to the center of Earth.

GEOGRAPHY

What 27-mile (43-km) long structure split Berlin, Germany in two from 1961 to 1989?

The Berlin Wall

DID YOU KNOW?

An Italian city-state was a city that was ruled like a country in the 1400s. Name one school rule that you could use at home. Explain how.

© Learning Resources, Inc.

Lesson 41

Name: _____

LANGUAGE (correct this sentence)

sometimes i wants to play soccor and sometimes I doesnt _____

MATH

An apartment building has 20 floors. There are 12 apartments per floor on floors 1-10, 8 apartments per floor on floors 11-17, and 3 apartments per floor on floors 18-20. How many apartments are there in the building?

_____

SCIENCE

Your _____ system carries messages from one part of your body to another part.

_____

GEOGRAPHY

What is the southernmost state in the U.S.?

_____

DID YOU KNOW?

Sharp teeth in an animal may mean that it is a carnivore (eats meat). Look at your own teeth in the mirror. Describe the ones that seem to be the sharpest.

Lesson 42

Name: _____

LANGUAGE (correct this sentence)

carly you musnt play until after you done your chores said mom _____

MATH

The distance from the classroom to the cafeteria is 76 feet (23.2 m). If you walk at a speed of 4 feet (1.2 m) per second, how long would it take you to get to the cafeteria?

_____

SCIENCE

What is the term for the distance that a beam of light travels in one year?

_____

GEOGRAPHY

In which state were four of the first five U.S. Presidents born?

_____

DID YOU KNOW?

A little bit of respect can go a long way. Write a letter to an adult explaining why you respect him or her.

© Learning Resources, Inc.

ANSWER KEY

Lesson 41

LANGUAGE (correct this sentence)

sometimes i wants to play soccor and sometimes I doesnt

Sometimes I want to play soccer and sometimes I don't.

MATH

An apartment building has 20 floors. There are 12 apartments per floor on floors 1-10, 8 apartments per floor on floors 11-17, and 3 apartments per floor on floors 18-20. How many apartments are there in the building?

185 apartments

GEOGRAPHY

What is the southernmost state in the U.S.?

Hawaii

SCIENCE

Your _____ system carries messages from one part of your body to another part.

Nervous

DID YOU KNOW?

Sharp teeth in an animal may mean that it is a carnivore (eats meat). Look at your own teeth in the mirror. Describe the ones that seem to be the sharpest.

ANSWER KEY

Lesson 42

LANGUAGE (correct this sentence)

carly you musnt play until after you done your chores said mom

"Carly, you mustn't play until after you have done your chores," said Mom.

MATH

The distance from the classroom to the cafeteria is 76 feet (23.2 m). If you walk at a speed of 4 feet (1.2 m) per second, how long would it take you to get to the cafeteria?

19 seconds

GEOGRAPHY

In which state were four of the first five U.S. Presidents born?

Virginia

SCIENCE

What is the term for the distance that a beam of light travels in one year?

Light year

DID YOU KNOW?

A little bit of respect can go a long way. Write a letter to an adult explaining why you respect him or her.

© Learning Resources, Inc.

Lesson 43

Name: _____

LANGUAGE (correct this sentence)

i may take piano lessons or i may learn to play the guitar said johnny _____

MATH

John worked for Mr. Wilson for 28 days in the summer. The first 3 weeks he was paid $20.00 per day and the last week he was paid $35.00 per day. How much did he earn in 28 days?

_____

SCIENCE

What is the difference between a meteor and a comet?

_____

GEOGRAPHY

What is the longest man-made waterway in Central America?

_____

DID YOU KNOW?

The brain is the control center of the body. Compare a brain to a computer. How are they similar? How are they different?

Lesson 44

Name: _____

LANGUAGE (correct this sentence)

her cousin jack went to washington dc for a vacation _____

MATH

Kim spent 3 out of her 12 weeks of summer vacation at a camp. What fraction of her summer did she spend at camp? What percentage of her summer did she spend at camp?

_____

SCIENCE

Which of the following would a geologist study: Earth, plants, or animals?

_____

GEOGRAPHY

What Canadian province is Latin for "New Scotland?"

_____

DID YOU KNOW?

Lakes are large bodies of water that collect in dents of the land. Imagine you are a dent of land and you are trying to protect yourself from being filled by water. What would you do?

© Learning Resources, Inc.

ANSWER KEY

Lesson 43

LANGUAGE (correct this sentence)

i may take piano lessons or i may learn to play the guitar said johnny

"I may take piano lessons, or I may learn to play the guitar," said Johnny.

MATH

John worked for Mr. Wilson for 28 days in the summer. The first 3 weeks he was paid $20.00 per day and the last week he was paid $35.00 per day. How much did he earn in 28 days?

John received $665 in total

SCIENCE

What is the difference between a meteor and a comet?

A meteor is a rock that burns up in Earth's atmosphere. A comet is a gaseous mixture that orbits the Sun and never enters Earth's atmosphere.

GEOGRAPHY

What is the longest man-made waterway in Central America?

The Panama Canal

DID YOU KNOW?

The brain is the control center of the body. Compare a brain to a computer. How are they similar? How are they different?

ANSWER KEY

Lesson 44

LANGUAGE (correct this sentence)

her cousin jack went to washington dc for a vacation

Her cousin, Jack, went to Washington, D.C. for a vacation.

MATH

Kim spent 3 out of her 12 weeks of summer vacation at a camp. What fraction of her summer did she spend at camp? What percentage of her summer did she spend at camp?

1/4 or 25%

SCIENCE

Which of the following would a geologist study: Earth, plants, or animals?

Earth

GEOGRAPHY

What Canadian province is Latin for "New Scotland?"

Nova Scotia

DID YOU KNOW?

Lakes are large bodies of water that collect in dents of the land. Imagine you are a dent of land and you are trying to protect yourself from being filled by water. What would you do?

© Learning Resources, Inc.

Lesson 45

Name: _____

LANGUAGE (correct this sentence)

terry need a new helmet for football before hel'l be able to play _____

MATH

Tim has a basket with 22 pieces of fruit in it. There are 3 times as many apples as oranges. If there are 6 peaches, how many apples and oranges are there?

_____

SCIENCE

A meteorologist is someone who studies _____.

_____

GEOGRAPHY

Spain is located on what peninsula?

_____

DID YOU KNOW?

Complete metamorphosis is when an insect hatches from an egg and then changes to a larva, pupa, and adult. Look up one of these life stages (egg, larva, pupa, or adult). Write about what happens to the insect during that time.

Lesson 46

Name: _____

LANGUAGE (correct this sentence)

theys dog gots mud on his pause from splashing in a mud pudddle_____

MATH

Paul and his family drove from Los Angeles to Las Vegas in 4 hours. If half the distance is 140 miles (225 km), what was their average speed on the trip?

_____

SCIENCE

Which of the following is a chemical change: mixing paint, burning wood, or mashing potatoes?

_____

GEOGRAPHY

What is the official language of Brazil?

_____

DID YOU KNOW?

Night happens when the side of the Earth you are is facing away from the sun. Write about what you do at night.

© Learning Resources, Inc.

ANSWER KEY

Lesson 45

LANGUAGE (correct this sentence)

terry need a new helmet for football before hel'l be able to play

Terry needs a new helmet for football before he'll be able to play.

MATH

Tim has a basket with 22 pieces of fruit in it. There are 3 times as many apples as oranges. If there are 6 peaches, how many apples and oranges are there?

12 apples and 4 oranges

GEOGRAPHY

Spain is located on what peninsula?

Iberian Peninsula

SCIENCE

A meteorologist is someone who studies _____.

the weather

DID YOU KNOW?

Complete metamorphosis is when an insect hatches from an egg and then changes to a larva, pupa, and adult. Look up one of these life stages (egg, larva, pupa, or adult). Write about what happens to the insect during that time.

ANSWER KEY

Lesson 46

LANGUAGE (correct this sentence)

theys dog gots mud on his pause from splashing in a mud pudddle

Their dog has mud on his paws from splashing in a mud puddle.

MATH

Paul and his family drove from Los Angeles to Las Vegas in 4 hours. If half the distance is 140 miles (225 km), what was their average speed on the trip?

70 miles per hour (112.6 km/h)

GEOGRAPHY

What is the official language of Brazil?

Portuguese

SCIENCE

Which of the following is a chemical change: mixing paint, burning wood, or mashing potatoes?

Burning wood

DID YOU KNOW?

Night happens when the side of the Earth you are is facing away from the sun. Write about what you do at night.

© Learning Resources, Inc.

Lesson 47

Name: _____

LANGUAGE (correct this sentence)

kim dont no how to play the star spangled banner yet _____

MATH

At the store, 6 melons cost $3.60, and 9 eggplants cost $5.85. Which costs more, 1 melon or 1 eggplant, and by how much?

_____

SCIENCE

How are reptiles and amphibians different? How are they similar?

_____

GEOGRAPHY

What is the most populated city in Canada?

_____

DID YOU KNOW?

Johannes Gutenberg invented the first printing press around 1440. People were writing books by hand before that! Write about your favorite book.

Lesson 48

Name: _____

LANGUAGE (correct this sentence)

why doesnt you come over four some homemade spaghetti asked colleen

_____

MATH

If the scale on a map shows that 1 cm = 225 miles and it is 45 centimeters to New York, how many miles is it to New York?

_____

SCIENCE

Put the following steps of the scientific method in order: draw conclusions, form a hypothesis, define problem, collect data, and do an experiment.

_____

GEOGRAPHY

In what country is the Taj Mahal located?

_____

DID YOU KNOW?

Animals are called consumers because they eat food to get energy and nutrients. Describe how the word consumer, as an eater, and consumer, as a buyer, are similar.

© Learning Resources, Inc.

ANSWER KEY

Lesson 47

LANGUAGE (correct this sentence)

kim dont no how to play the star spangled banner yet

Kim doesn't know how to play the "Star Spangled Banner" yet.

MATH

At the store, 6 melons cost $3.60, and 9 eggplants cost $5.85. Which costs more, 1 melon or 1 eggplant, and by how much?

1 eggplant by $.05

SCIENCE

How are reptiles and amphibians different? How are they similar?

Reptiles hatch from hard eggs; amphibians spend part of their life underwater; both are cold-blooded animals.

GEOGRAPHY

What is the most populated city in Canada?

Toronto

DID YOU KNOW?

Johannes Gutenberg invented the first printing press around 1440. People were writing books by hand before that! Write about your favorite book.

ANSWER KEY

Lesson 48

LANGUAGE (correct this sentence)

why doesnt you come over four some homemade spaghetti asked colleen

"Why don't you come over for some homemade spaghetti?" asked Colleen.

MATH

If the scale on a map shows that 1 cm = 225 miles and it is 45 centimeters to New York, how many miles is it to New York?

10,125 miles (16,291 km)

SCIENCE

Put the following steps of the scientific method in order: draw conclusions, form a hypothesis, define problem, collect data, and do an experiment.

1. Define problem 2. Form a hypothesis 3. Do an experiment 4. Collect data 5. Draw conclusions

GEOGRAPHY

In what country is the Taj Mahal located?

India

DID YOU KNOW?

Animals are called consumers because they eat food to get energy and nutrients. Describe how the word consumer, as an eater, and consumer, as a buyer, are similar.

© Learning Resources, Inc.

Lesson 49

Name: _____

LANGUAGE (correct this sentence)

im sad mary to see you havent cleaned up your mess _____

MATH

The price of self-serve gasoline is $1.46 per gallon (3.8 l) and the price of full serve is $1.85 per gallon (3.8 l). If you pumped 14 gallons (53.2 l), how much would you save by using self-serve?

_____

SCIENCE

Which of the following body systems is the kidney a part: respiratory, circulatory, digestive, or excretory?

_____

GEOGRAPHY

In what city is Grand Central Station?

_____

DID YOU KNOW?

Honesty truly is the best policy. Write about how you feel when you are not being honest about something.

Lesson 50

Name: _____

LANGUAGE (correct this sentence)

her grandparents went on a cruise to greece for there anniversary

_____

MATH

Max took a business trip that was 60 miles (96.5 km) one way. His car gets 15 miles (24 km) to the gallon (3.8 l). How many gallons will Max need for one round-trip?

_____

SCIENCE

Put these terms in order from shortest to longest: inch, centimeter, kilometer, meter, and foot.

_____

GEOGRAPHY

What type of climate has a layer of frozen ground 10 inches (25.4 cm) below the surface called permafrost?

_____

DID YOU KNOW?

The heart pumps blood to the lungs to pick up oxygen. Describe the last time you ran an errand to pick up something really important. What was it, and how did it help you or your family?

© Learning Resources, Inc.

ANSWER KEY

Lesson 49

LANGUAGE (correct this sentence)

im sad mary to see you havent cleaned up your mess

I'm sad, Mary, to see you haven't cleaned up your mess.

MATH

The price of self-serve gasoline is $1.46 per gallon (3.8 l) and the price of full serve is $1.85 per gallon (3.8 l). If you pumped 14 gallons (53.2 l), how much would you save by using self-serve?

$5.46

SCIENCE

Which of the following body systems is the kidney a part: respiratory, circulatory, digestive, or excretory?

Either digestive or excretory is acceptable.

GEOGRAPHY

In what city is Grand Central Station?

New York City

DID YOU KNOW?

Honesty truly is the best policy. Write about how you feel when you are not being honest about something.

ANSWER KEY

Lesson 50

LANGUAGE (correct this sentence)

her grandparents went on a cruise to greece for there anniversary

Her grandparents went on a cruise to Greece for their anniversary.

MATH

Max took a business trip that was 60 miles (96.5 km) one way. His car gets 15 miles (24 km) to the gallon (3.8 l). How many gallons will Max need for one round-trip?

8 gallons (30.4 l)

SCIENCE

Put these terms in order from shortest to longest: inch, centimeter, kilometer, meter, and foot.

Centimeter, inch, foot, meter, kilometer

GEOGRAPHY

What type of climate has a layer of frozen ground 10 inches (25.4 cm) below the surface called permafrost?

Tundra

DID YOU KNOW?

The heart pumps blood to the lungs to pick up oxygen. Describe the last time you ran an errand to pick up something really important. What was it, and how did it help you or your family?

© Learning Resources, Inc.

Lesson 51

Name: _____

LANGUAGE (correct this sentence)

the divers search the shipwreck but they never found no missing treasure

_____

MATH

There are 5 rows of 8 squares each. Each row starts and ends with a green square. All the other squares are red. How many squares are green and how many are red?

_____

SCIENCE

Ligaments connect bones to bones in the human body. What connects bones to muscles?

_____

GEOGRAPHY

In what European city is Buckingham Palace located?

_____

DID YOU KNOW?

The five Great Lakes are Lake Michigan, Lake Superior, Lake Huron, Lake Erie, and Lake Ontario. Write a poem about the Great Lakes using the name of each lake at the start of each line.

Lesson 52

Name: _____

LANGUAGE (correct this sentence)

there rehearsing the play romeo and juliet in drama class

_____

MATH

All 16 members of the Drama Club attended an awards ceremony. 75% of the students brought one parent and 25% brought both parents. How many people came in total?

_____

SCIENCE

Which of the following shapes is an ellipse: square, triangle, or oval?

_____

GEOGRAPHY

List one continent that the tropic of Capricorn passes through.

_____

DID YOU KNOW?

Some insects look like small adults, called nymphs, when they hatch from eggs. Write about what would happen if you looked like a small adult? How do you think life would be different for you?

© Learning Resources, Inc.

ANSWER KEY

Lesson 51

LANGUAGE (correct this sentence)

the divers search the shipwreck but they never found no missing treasure

The divers searched the shipwreck, but they never found the missing treasure.

MATH

There are 5 rows of 8 squares each. Each row starts and ends with a green square. All the other squares are red. How many squares are green and how many are red?

Green squares: 10; Red squares: 30

SCIENCE

Ligaments connect bones to bones in the human body. What connects bones to muscles?

Tendons

GEOGRAPHY

In what European city is Buckingham Palace located?

London

DID YOU KNOW?

The five Great Lakes are Lake Michigan, Lake Superior, Lake Huron, Lake Erie, and Lake Ontario. Write a poem about the Great Lakes using the name of each lake at the start of each line.

ANSWER KEY

Lesson 52

LANGUAGE (correct this sentence)

there rehearsing the play romeo and juliet in drama class

They are rehearsing the play <u>Romeo and Juliet</u> in drama class.

MATH

All 16 members of the Drama Club attended an awards ceremony. 75% of the students brought one parent and 25% brought both parents. How many people came in total?

36 people

SCIENCE

Which of the following shapes is an ellipse: square, triangle, or oval?

oval

GEOGRAPHY

List one continent that the tropic of Capricorn passes through.

South America, Africa, or Australia acceptable

DID YOU KNOW?

Some insects look like small adults, called nymphs, when they hatch from eggs. Write about what would happen if you looked like a small adult? How do you think life would be different for you?

© Learning Resources, Inc.

Lesson 53

Name: _____

LANGUAGE (correct this sentence)

we has seen a lot of shooting stars during august _____

MATH

Perry has to mail 9 bills. Stamps cost $0.37 each. If Perry has $4.00, how much money will he have left after buying stamps for his bills?

_____

SCIENCE

Which planet is hotter: Earth or Mercury? Why?

_____

GEOGRAPHY

Perth, Melbourne, and Sydney are all cities in what country?

_____

DID YOU KNOW?

Water molecules move faster when the water is being boiled. Describe what happens to you when you are at the beach walking on hot sand.

Lesson 54

Name: _____

LANGUAGE (correct this sentence)

sylvia and her german friend susanne are traveling to italy together _____

MATH

Beth took a test of 25 questions and scored 80% on it. How many questions did she get wrong?

_____

SCIENCE

Which of the following words does not belong: snow, rain, wind, or ice? Why?

_____

GEOGRAPHY

What is the name of the large island off the eastern coast of Africa?

_____

DID YOU KNOW?

Buddhism came from India and Buddhists believe in always doing good and avoiding evil. Talk about a time when you did a good deed.

© Learning Resources, Inc.

ANSWER KEY

Lesson 53

LANGUAGE (correct this sentence)

we has seen a lot of shooting stars during august

We have seen a lot of shooting stars during August.

MATH

Perry has to mail 9 bills. Stamps cost $0.37 each. If Perry has $4.00, how much money will he have left after buying stamps for his bills?

$0.67

GEOGRAPHY

Perth, Melbourne, and Sydney are all cities in what country?

Australia

SCIENCE

Which planet is hotter: Earth or Mercury? Why?

Mercury is hotter because it is closer to the sun.

DID YOU KNOW?

Water molecules move faster when the water is being boiled. Describe what happens to you when you are at the beach walking on hot sand.

ANSWER KEY

Lesson 54

LANGUAGE (correct this sentence)

sylvia and her german friend susanne are traveling to italy together

Sylvia and her German friend, Susanne, are traveling to Italy together.

MATH

Beth took a test of 25 questions and scored 80% on it. How many questions did she get wrong?

5 questions

GEOGRAPHY

What is the name of the large island off the eastern coast of Africa?

Madagascar

SCIENCE

Which of the following words does not belong: snow, rain, wind, or ice? Why?

Wind because it is not a form of precipitation

DID YOU KNOW?

Buddhism came from India and Buddhists believe in always doing good and avoiding evil. Talk about a time when you did a good deed.

© Learning Resources, Inc.

Lesson 55

Name: _____

LANGUAGE (correct this sentence)

during the thunderstorm we seen lighting and herd the clap of thunder

_____

MATH

A plane travels 125 miles (201 km) in the time a car travels 15 miles (24 km). At this rate, how far will the plane travel when the car has gone 45 miles (72 km)?

_____

SCIENCE

Spores are cells that allow mosses and ferns to _____.

_____

GEOGRAPHY

The West Indies islands are located in which ocean: Atlantic, Pacific, or Indian?

_____

DID YOU KNOW?

Scavengers like crows and vultures wait for something or someone else to kill their food before they eat it. Describe a time when you let someone else do work or a chore for you. How did it make you feel?

Lesson 56

Name: _____

LANGUAGE (correct this sentence)

this hole mess is all youre fault said jacob _____

MATH

Steve will turn 10 next July. His sister, who is 3 years younger, also has her birthday in July. How old will Steve's sister be next July?

_____

SCIENCE

Is a dolphin classified as a mammal, fish, or amphibian?

_____

GEOGRAPHY

What European capital is named for the goddess Athena?

_____

DID YOU KNOW?

People care for you and are looking out for you. Write a story from the point of view of a pet telling how you help care for it.

© Learning Resources, Inc.

ANSWER KEY

Lesson 55

LANGUAGE (correct this sentence)

during the thunderstorm we seen lighting and herd the clap of thunder

During the thunderstorm, we saw lightning and heard the clap of thunder.

MATH

A plane travels 125 miles (201 km) in the time a car travels 15 miles (24 km). At this rate, how far will the plane travel when the car has gone 45 miles (72 km)?

375 miles (603 km)

GEOGRAPHY

The West Indies islands are located in which ocean: Atlantic, Pacific, or Indian?

Atlantic Ocean

SCIENCE

Spores are cells that allow mosses and ferns to _____.

reproduce

DID YOU KNOW?

Scavengers like crows and vultures wait for something or someone else to kill their food before they eat it. Describe a time when you let someone else do work or a chore for you. How did it make you feel?

ANSWER KEY

Lesson 56

LANGUAGE (correct this sentence)

this hole mess is all youre fault said jacob

"This whole mess is all your fault," said Jacob.

MATH

Steve will turn 10 next July. His sister, who is 3 years younger, also has her birthday in July. How old will Steve's sister be next July?

7 years old

GEOGRAPHY

What European capital is named for the goddess Athena?

Athens

SCIENCE

Is a dolphin classified as a mammal, fish, or amphibian?

Mammal

DID YOU KNOW?

People care for you and are looking out for you. Write a story from the point of view of a pet telling how you help care for it.

© Learning Resources, Inc.

Lesson 57

Name: _____

LANGUAGE (correct this sentence)

kathi kim and amy went to mrs theisens house to babysit on saturday

_____

MATH

A local hardware store opened in 1936. How many years has it been in business?

_____

SCIENCE

How many kidneys are in a human being?

_____

GEOGRAPHY

The Ganges River is a major river in which of the following countries: China, Pakistan, or India?

_____

DID YOU KNOW?

The heart beats about 70 beats per minute. Write a word problem using the number of heart beats and the number of minutes.

Lesson 58

Name: _____

LANGUAGE (correct this sentence)

the soccer team eight a hole pizza after the game _____

MATH

You have 6 triangles and 7 squares. Each triangle has 4 dots inside and each square has 7 dots inside. How many dots are inside all the figures?

_____

SCIENCE

What group of bones in the human body protects the heart and lungs?

_____

GEOGRAPHY

In which country was the Berlin Wall located?

_____

DID YOU KNOW?

The regions of the United States are the Pacific Northwest, West, Great Plains, Midwest, Mid-Atlantic, New England, South, and Southwest. Write a letter to your teacher about one of these regions explaining why that region is the best.

© Learning Resources, Inc.

ANSWER KEY

Lesson 57

LANGUAGE (correct this sentence)

kathi kim and amy went to mrs theisens house to babysit on saturday

Kathi, Kim, and Amy went to Mrs. Theisen's house to baby-sit on Saturday.

MATH

A local hardware store opened in 1936. How many years has it been in business?

From 2003, 67 years

SCIENCE

How many kidneys are in a human being?

Two

GEOGRAPHY

The Ganges River is a major river in which of the following countries: China, Pakistan, or India?

India

DID YOU KNOW?

The heart beats about 70 beats per minute. Write a word problem using the number of heart beats and the number of minutes.

ANSWER KEY

Lesson 58

LANGUAGE (correct this sentence)

the soccer team eight a hole pizza after the game

The soccer team ate a whole pizza after the game.

MATH

You have 6 triangles and 7 squares. Each triangle has 4 dots inside and each square has 7 dots inside. How many dots are inside all the figures?

73

SCIENCE

What group of bones in the human body protects the heart and lungs?

The ribs

GEOGRAPHY

In which country was the Berlin Wall located?

Germany

DID YOU KNOW?

The regions of the United States are the Pacific Northwest, West, Great Plains, Midwest, Mid-Atlantic, New England, South, and Southwest. Write a letter to your teacher about one of these regions explaining why that region is the best.

© Learning Resources, Inc.

Lesson 59

Name: _____

LANGUAGE (correct this sentence)

can you read the giving tree to my friends and me

_____

MATH

Karen bought 12 quarts (11.4 l) of ice cream for a party. If 50% of the ice cream is chocolate, how many quarts of chocolate did she buy?

_____

SCIENCE

Which word refers to animals: fauna or flora?

_____

GEOGRAPHY

In which U.S. city was President John F. Kennedy assassinated?

_____

DID YOU KNOW?

The color on a butterfly is actually flattened hairs. Describe the last butterfly you saw. Add a picture of it.

Lesson 60

Name: _____

LANGUAGE (correct this sentence)

is will going to lake geneva in august or september

_____

MATH

If it takes you 30 minutes to walk 2 miles (3.2 km), how many hours will it take you to walk 10 miles (16 km)?

_____

SCIENCE

What is the term in botany for the transfer of pollen to a plant?

_____

GEOGRAPHY

What continent is closest to Antarctica?

_____

DID YOU KNOW?

The Amazon is in South America. Rain forests are being cut down. Imagine you are a tree in the rain forest. Write a letter to the government.

© Learning Resources, Inc.

ANSWER KEY

Lesson 59

LANGUAGE (correct this sentence)

can you read the giving tree to my friends and me

Can you read The Giving Tree to my friends and me?

MATH

Karen bought 12 quarts (11.4 l) of ice cream for a party. If 50% of the ice cream is chocolate, how many quarts of chocolate did she buy?

6 quarts (5.7 l) of chocolate

SCIENCE

Which word refers to animals: fauna or flora?

Fauna

GEOGRAPHY

In which U.S. city was President John F. Kennedy assassinated?

Dallas

DID YOU KNOW?

The color on a butterfly is actually flattened hairs. Describe the last butterfly you saw. Add a picture of it.

ANSWER KEY

Lesson 60

LANGUAGE (correct this sentence)

is will going to lake geneva in august or september

Is Will going to Lake Geneva in August or September?

MATH

If it takes you 30 minutes to walk 2 miles (3.2 km), how many hours will it take you to walk 10 miles (16 km)?

2 1/2 hours

SCIENCE

What is the term in botany for the transfer of pollen to a plant?

Pollination

GEOGRAPHY

What continent is closest to Antarctica?

South America

DID YOU KNOW?

The Amazon is in South America. Rain forests are being cut down. Imagine you are a tree in the rain forest. Write a letter to the government.

© Learning Resources, Inc.

Lesson 61

Name: _____

LANGUAGE (correct this sentence)

chris don't drive to fast in youre knew truck _____

MATH

It takes Julie 3 minutes and 30 seconds to read one page in her history book. How long will it take her to read a 16-page chapter?

_____

SCIENCE

Lean meat is which one of the following types of nutrients: carbohydrate, fat, or protein?

_____

GEOGRAPHY

In which continent is the country of Somalia located: South America, Africa, or Asia?

_____

DID YOU KNOW?

Benjamin Franklin was a great inventor, philosopher, and politician. Write about an invention that you would like to make.

Lesson 62

Name: _____

LANGUAGE (correct this sentence)

mrs cheever has become a expert on the southwestern geography of the united states

_____

MATH

Paul bought a computer during a storewide sale where everything was marked 25% off. If the original price was $800, how much did he pay for it?

_____

SCIENCE

What is the name for space that has no matter in it: a vacuum or galaxy?

_____

GEOGRAPHY

The Great Smoky Mountains National Park is part of what Mountain range?

_____

DID YOU KNOW?

Birds with longer wings don't have to flap them as much when flying as birds with smaller wings. Write an instruction sheet for a robin, telling it what it needs to do when flying.

© Learning Resources, Inc.

ANSWER KEY

Lesson 61

LANGUAGE (correct this sentence)

chris don't drive to fast in youre knew truck **Chris, don't drive too fast in your new truck.**

MATH

It takes Julie 3 minutes and 30 seconds to read one page in her history book. How long will it take her to read a 16-page chapter?

56 minutes

SCIENCE

Lean meat is which one of the following types of nutrients: carbohydrate, fat, or protein?

protein

GEOGRAPHY

In which continent is the country of Somalia located: South America, Africa, or Asia?

Africa

DID YOU KNOW?

Benjamin Franklin was a great inventor, philosopher, and politician. Write about an invention that you would like to make.

ANSWER KEY

Lesson 62

LANGUAGE (correct this sentence)

mrs cheever has become a expert on the southwestern geography of the united states

Mrs. Cheever has become an expert on the Southwestern geography of the United States.

MATH

Paul bought a computer during a storewide sale where everything was marked 25% off. If the original price was $800, how much did he pay for it?

$600

SCIENCE

What is the name for space that has no matter in it: a vacuum or galaxy?

Vacuum

GEOGRAPHY

The Great Smoky Mountains National Park is part of what Mountain range?

Appalachian Mountains

DID YOU KNOW?

Birds with longer wings don't have to flap them as much when flying as birds with smaller wings. Write an instruction sheet for a robin, telling it what it needs to do when flying.

© Learning Resources, Inc.

Lesson 63

Name: _____

LANGUAGE (correct this sentence)

mr and mrs makoski has driven to florida four many years during the winter season

_____

MATH

If it takes 32 ounces (907 g) of cherries to make a pie, how many pies can you make with 16 pounds (7.2 kg) of cherries? Hint: There are 16 ounces (454 g) in 1 pound (.4 kg).

_____

SCIENCE

What food group should you get 6-11 servings of per day?

_____

GEOGRAPHY

The Ural Mountains run through Russia, separating which two continents?

_____

DID YOU KNOW?

It is better to take the time to complete a task. Write about a project that you were really proud of because you took a lot of time to finish it. What was the project like?

Lesson 64

Name: _____

LANGUAGE (correct this sentence)

ginny said ill clean the chalkboard erasers afterschool today

_____

MATH

Kevin bought a 25-foot (7.6-m) roll of twine to wrap some packages. He used 19.5 feet (5.9 m). How many inches did he have left over?

_____

SCIENCE

What is a seismograph used to measure?

_____

GEOGRAPHY

Phoenix, Tucson, and Flagstaff are all cities in what U.S. state?

_____

DID YOU KNOW?

Exercise strengthens the muscles in your body. Write about your favorite form of exercise. What about it do you like?

© Learning Resources, Inc.

ANSWER KEY

Lesson 63

LANGUAGE (correct this sentence)

mr and mrs makoski has driven to florida four many years during the winter season

Mr. and Mrs. Makoski have driven to Florida for many years during the winter season.

MATH

If it takes 32 ounces (907 g) of cherries to make a pie, how many pies can you make with 16 pounds (7.2 kg) of cherries? Hint: There are 16 ounces (454 g) in 1 pound (.4 kg).

8 pies

SCIENCE

What food group should you get 6-11 servings of per day?

Breads and grains (carbohydrates)

GEOGRAPHY

The Ural Mountains run through Russia, separating which two continents?

Europe & Asia

DID YOU KNOW?

It is better to take the time to complete a task. Write about a project that you were really proud of because you took a lot of time to finish it. What was the project like?

ANSWER KEY

Lesson 64

LANGUAGE (correct this sentence)

ginny said ill clean the chalkboard erasers afterschool today

Ginny said, "I'll clean the chalkboard after school today."

MATH

Kevin bought a 25-foot (7.6-m) roll of twine to wrap some packages. He used 19.5 feet (5.9 m). How many inches did he have left over?

66 inches

SCIENCE

What is a seismograph used to measure?

The strength of earthquakes

GEOGRAPHY

Phoenix, Tucson, and Flagstaff are all cities in what U.S. state?

Arizona

DID YOU KNOW?

Exercise strengthens the muscles in your body. Write about your favorite form of exercise. What about it do you like?

© Learning Resources, Inc.

Lesson 65

Name: _____

LANGUAGE (correct this sentence)

put on your shoes get your backpack and go to school said mrs jordan

_____

MATH

Tim and Susie ran a relay race. Tim ran 95 yards (86.5 m), and Susie ran 566 feet (172.6 m). Who ran farther? Hint: There are 3 feet to 1 yard.

_____

SCIENCE

At what temperature Celcius does water boil?

_____

GEOGRAPHY

What is the southernmost country in Africa?

_____

DID YOU KNOW?

Glaciers dig through the land as they move, creating dents for lakes. Write about three other things that mark up the soil.

Lesson 66

Name: _____

LANGUAGE (correct this sentence)

the best book jane ever read was the greatest swimmer by k a rogers

_____

MATH

An empty pail holds 4 gallons (15.1 l) of water. Anne pours in 3 quarts (2.8 l), Diane pours in 2 pints (.9 l), and Chris pours in 1/2 gallon (1.9 l). How many gallons could still be put in?

_____

SCIENCE

_____ is the process by which a gas turns into a liquid.

_____

GEOGRAPHY

What country in South America has the largest land area?

_____

DID YOU KNOW?

Many insects have compound eyes. That means their eyes are made up of more than one eye. Write a list of 10 compound words (for example, basketball).

© Learning Resources, Inc.

ANSWER KEY

Lesson 65

LANGUAGE (correct this sentence)

put on your shoes get your backpack and go to school said mrs jordan

"Put on your shoes, get your backpack, and go to school," said Mrs. Jordan.

MATH

Tim and Susie ran a relay race. Tim ran 95 yards (86.5 m), and Susie ran 566 feet (172.6 m). Who ran farther? Hint: There are 3 feet to 1 yard.

Susie ran farther.

GEOGRAPHY

What is the southernmost country in Africa?

South Africa

SCIENCE

At what temperature Celcius does water boil?

100 degrees Celcius (212 degrees Fahrenheit)

DID YOU KNOW?

Glaciers dig through the land as they move, creating dents for lakes. Write about three other things that mark up the soil.

ANSWER KEY

Lesson 66

LANGUAGE (correct this sentence)

the best book jane ever read was the greatest swimmer by k a rogers

The best book Jane ever read was <u>The Greatest Swimmer</u> by K.A. Rogers.

MATH

An empty pail holds 4 gallons (15.1 l) of water. Anne pours in 3 quarts (2.8 l), Diane pours in 2 pints (.9 l), and Chris pours in 1/2 gallon (1.9 l). How many gallons could still be put in?

2 1/2 gallons (9.5 l)

GEOGRAPHY

What country in South America has the largest land area?

Brazil

SCIENCE

_____ is the process by which a gas turns into a liquid.

Condensation

DID YOU KNOW?

Many insects have compound eyes. That means their eyes are made up of more than one eye. Write a list of 10 compound words (for example, basketball).

© Learning Resources, Inc.

Lesson 67

Name: _____

LANGUAGE (correct this sentence)

next weak im not going to go nowhere special announced jeff

_____

MATH

Jennifer took her car to two garages to get a repair estimate. Garage A said the parts would be $457 with 2 hours of labor at $40/hr. Garage B said the parts would be $410 with 4 hours of labor at $30/hr. Which garage is cheaper and by how much?

_____

SCIENCE

Where would you see stalactites and stalagmites?

_____

GEOGRAPHY

Is Key West, Florida closer to Havana, Cuba, or Miami, Florida?

_____

DID YOU KNOW?

Dark colors take in more heat. Describe the perfect outfit to go running on a hot day.

Lesson 68

Name: _____

LANGUAGE (correct this sentence)

stacy shouted wow what a wounderful surprise party

_____

MATH

Carrie is packing a box of 36 chocolates. If she puts 6 candies in each row, how many rows will she make?

_____

SCIENCE

What metal is liquid at room temperature and used in thermometers?

_____

GEOGRAPHY

On which continent is 90% of the ice on Earth found?

_____

DID YOU KNOW?

The Civil War started in the United States in 1861 over slavery and states' rights issues. Explain a time when you had an argument with a friend or family member. How did the fight end?

© Learning Resources, Inc.

ANSWER KEY

Lesson 67

LANGUAGE (correct this sentence)

next weak im not going to go nowhere special announced jeff

"Next week, I'm not going anywhere special," announced Jeff.

MATH

Jennifer took her car to two garages to get a repair estimate. Garage A said the parts would be $457 with 2 hours of labor at $40/hr. Garage B said the parts would be $410 with 4 hours of labor at $30/hr. Which garage is cheaper and by how much?

Garage B by $7.00

GEOGRAPHY

Is Key West, Florida closer to Havana, Cuba, or Miami, Florida?

Havana, Cuba

SCIENCE

Where would you see stalactites and stalagmites?

Caves and caverns

DID YOU KNOW?

Dark colors take in more heat. Describe the perfect outfit to go running on a hot day.

ANSWER KEY

Lesson 68

LANGUAGE (correct this sentence)

stacy shouted wow what a wounderful surprise party

Stacy shouted, "Wow, what a wonderful surprise party!"

MATH

Carrie is packing a box of 36 chocolates. If she puts 6 candies in each row, how many rows will she make?

6 rows

GEOGRAPHY

On which continent is 90% of the ice on Earth found?

Antarctica

SCIENCE

What metal is liquid at room temperature and used in thermometers?

Mercury

DID YOU KNOW?

The Civil War started in the United States in 1861 over slavery and states' rights issues. Explain a time when you had an argument with a friend or family member. How did the fight end?

© Learning Resources, Inc.

Lesson 69

Name: _____

LANGUAGE (correct this sentence)

we dont want nobody else in on hour secret said cody

_____

MATH

Wally did yard work for his neighbor, Mr. Carr last week. Mr. Carr pays Wally $7.50 an hour. On Friday, Wally worked 3.5 hours; on Saturday, he worked 6 hours; and on Sunday, he worked 4 hours. If Wally has to pay his mother $25, how much does he have left over?

_____

GEOGRAPHY

What is the capital of Switzerland?

_____

SCIENCE

Egg cells are formed in what part of a flower?

_____

DID YOU KNOW?

Feathers keep birds warm when it's cold outside. Pick a bird and create a coat for it. What kind of bird did you pick? Why?

Lesson 70

Name: _____

LANGUAGE (correct this sentence)

after reading for several hours her eyes were read and sore

_____

MATH

Morgan gets home from school at 3:00 p.m. She spends 45 minutes on homework, 1/2 hour cleaning her room, and 20 minutes on her hair. If it takes her 10 minutes to walk to the golf course, will she get there in time for her 5:00 p.m. lesson? How early or late will she be?

_____

GEOGRAPHY

What is the capital Maine?

_____

SCIENCE

What is the name for the center of an atom?

_____

DID YOU KNOW?

People like it when you ask them questions. Write a letter to someone in the class who you do not know well. Include five questions.

© Learning Resources, Inc.

ANSWER KEY

Lesson 69

LANGUAGE (correct this sentence)

we dont want nobody else in on hour secret said cody

"We don't want anybody else in on our secret," said Cody.

MATH

Wally did yard work for his neighbor, Mr. Carr last week. Mr. Carr pays Wally $7.50 an hour. On Friday, Wally worked 3.5 hours; on Saturday, he worked 6 hours; and on Sunday, he worked 4 hours. If Wally has to pay his mother $25, how much does he have left over?

$76.25

GEOGRAPHY

What is the capital of Switzerland?

Bern

SCIENCE

Egg cells are formed in what part of a flower?

The pistil

DID YOU KNOW?

Feathers keep birds warm when it's cold outside. Pick a bird and create a coat for it. What kind of bird did you pick? Why?

ANSWER KEY

Lesson 70

LANGUAGE (correct this sentence)

after reading for several hours her eyes were read and sore

After reading for several hours, her eyes were red and sore.

MATH

Morgan gets home from school at 3:00 p.m. She spends 45 minutes on homework, 1/2 hour cleaning her room, and 20 minutes on her hair. If it takes her 10 minutes to walk to the golf course, will she get there in time for her 5:00 p.m. lesson? How early or late will she be?

She will be early by 15 minutes.

GEOGRAPHY

What is the capital of Maine?

Augusta

SCIENCE

What is the name for the center of an atom?

The nucleus

DID YOU KNOW?

People like it when you ask them questions. Write a letter to someone in the class who you do not know well. Include five questions.

© Learning Resources, Inc.

Lesson 71

Name: _____

LANGUAGE (correct this sentence)

jamie and me was excited about going to walt disney world in orlando florida

_____

MATH

Which is measured from a circle's center: circumference, diameter, or radius?

_____

SCIENCE

What type of oven cooks food using short electromagnetic waves?

_____

GEOGRAPHY

Which city is the capital of Idaho: Helena, Boise, or Bismarck?

_____

DID YOU KNOW?

The stomach twists and churns food. Write a story about a peach's journey through the digestive system.

Lesson 72

Name: _____

LANGUAGE (correct this sentence)

have you ever saw the john hancock building in downtown chicago

_____

MATH

If you are using a computer 3 hours every day on average, how many minutes will you use in one year?

_____

SCIENCE

Which is an example of a wedge: a nutcracker, a knife, or a hammer?

_____

GEOGRAPHY

Which of the following is not a mountain; Kilimanjaro, McKinley, or Niagara? What is it?

_____

DID YOU KNOW?

When two plates of Earth run into each other, the Earth can push up into mountains. Tell about a time when you traveled up a mountain or hill. What did you see from up high?

© Learning Resources, Inc.

ANSWER KEY

Lesson 71

LANGUAGE (correct this sentence)

jamie and me was excited about going to walt disney world in orlando florida

Jamie and I were excited about going to Walt Disney World in Orlando, Florida.

MATH

Which is measured from a circle's center: circumference, diameter, or radius?

radius

SCIENCE

What type of oven cooks food using short electromagnetic waves?

Microwave oven

GEOGRAPHY

Which city is the capital of Idaho: Helena, Boise, or Bismarck?

Boise

DID YOU KNOW?

The stomach twists and churns food. Write a story about a peach's journey through the digestive system.

ANSWER KEY

Lesson 72

LANGUAGE (correct this sentence)

have you ever saw the john hancock building in downtown chicago

Have you ever seen the John Hancock building in downtown Chicago?

MATH

If you are using a computer 3 hours every day on average, how many minutes will you use in one year?

65,700 minutes

SCIENCE

Which is an example of a wedge: a nutcracker, a knife, or a hammer?

nutcracker

GEOGRAPHY

Which of the following is not a mountain; Kilimanjaro, McKinley, or Niagara? What is it?

Niagara, it is a waterfall.

DID YOU KNOW?

When two plates of Earth run into each other, the Earth can push up into mountains. Tell about a time when you traveled up a mountain or hill. What did you see from up high?

© Learning Resources, Inc.

Lesson 73

Name: _____

LANGUAGE (correct this sentence)

i can see tony that your doing youre best work _____

MATH

Tom got on a train at 10:00 a.m. that averaged 90 miles per hour (145 km/h) on its 360-mile (579-km) trip to Las Vegas. Tim left from the same station for Las Vegas but his train left at 9:30 a.m. and averaged 60 miles per hour (97 km/h). Who got to Las Vegas first and by how much?

_____

SCIENCE

Who was the first American astronaut to set foot on the moon?

_____

GEOGRAPHY

If it is 9:00 a.m. in Washington, D.C., what time is it in Los Angeles, California?

_____

DID YOU KNOW?

Female tarantulas can live to be 25-years old. Write about what you think you will be doing at 25-years old.

Lesson 74

Name: _____

LANGUAGE (correct this sentence)

them flowers mrs barry grew was really pretty _____

MATH

What is the remainder when you divide 777 by 30?

_____

SCIENCE

Which of the following is not a predator: tigers, humans, elephants, or spiders?

_____

GEOGRAPHY

At what degree of latitude is the equator located?

_____

DID YOU KNOW?

Chlorophyll in plants makes them green. Chlorophyll also takes in energy from the sun. Describe a plant you have at home. Aside from sun, what else does it need to live?

© Learning Resources, Inc.

ANSWER KEY

Lesson 73

LANGUAGE (correct this sentence)

i can see tony that your doing youre best work **I can see, Tony, that you're doing your best work.**

MATH

Tom got on a train at 10:00 a.m. that averaged 90 miles per hour (145 km/h) on its 360-mile (579-km) trip to Las Vegas. Tim left from the same station for Las Vegas but his train left at 9:30 a.m. and averaged 60 miles per hour (97 km/h). Who got to Las Vegas first and by how much?

Tom, by 1-1/2 hours

GEOGRAPHY

If it is 9:00 a.m. in Washington, D.C., what time is it in Los Angeles, California?

6:00 a.m.

SCIENCE

Who was the first American astronaut to set foot on the moon?

Neil Armstrong

DID YOU KNOW?

Female tarantulas can live to be 25-years old. Write about what you think you will be doing at 25-years old.

ANSWER KEY

Lesson 74

LANGUAGE (correct this sentence)

them flowers mrs barry grew was really pretty **The flowers Mrs. Barry grew were really pretty.**

MATH

What is the remainder when you divide 777 by 30?

27

GEOGRAPHY

At what degree of latitude is the equator located?

0 degrees

SCIENCE

Which of the following is not a predator: tigers, humans, elephants, or spiders?

elephants

DID YOU KNOW?

Chlorophyll in plants makes them green. Chlorophyll also takes in energy from the sun. Describe a plant you have at home. Aside from sun, what else does it need to live?

© Learning Resources, Inc.

Lesson 75

Name: _____

LANGUAGE (correct this sentence)

gretchen and me is going to see a movie at marlowes theater

_____

MATH

If Dan and Don divided 60 marbles at a ratio of 1 to 2, how many will each have?

_____

SCIENCE

What is the drug found in tobacco that is addictive and can cause disease?

_____

GEOGRAPHY

Does a river flow into another body of water at its mouth or at its source?

_____

DID YOU KNOW?

An amendment was added to the Constitution after the Civil War that made slavery illegal. If you would like to make a change in society with an amendment, what would that change be? Write about it.

Lesson 76

Name: _____

LANGUAGE (correct this sentence)

me and her gots too go two kindergarten in the fall _____

MATH

Round the number 33,675 to the nearest ten thousand.

_____

SCIENCE

Which of the following particles has a positive charge: proton, neutron, or electron?

_____

GEOGRAPHY

Which of the following countries is made up of islands: Malaysia, South Korea, China, or Vietnam?

_____

DID YOU KNOW?

Lizards and snakes are both reptiles but a lizard moves on four legs and a snake moves on its belly. Imagine you are interviewing a snake. What would it say about the things it sees while crawling along?

© Learning Resources, Inc.

ANSWER KEY

Lesson 75

LANGUAGE (correct this sentence)

gretchen and me is going to see a movie at marlowes theater

Gretchen and I are going to see a movie at Marlowe's Theater.

MATH

If Dan and Don divided 60 marbles at a ratio of 1 to 2, how many will each have?

20:40

SCIENCE

What is the drug found in tobacco that is addictive and can cause disease?

Nicotine

GEOGRAPHY

Does a river flow into another body of water at its mouth or at its source?

Mouth

DID YOU KNOW?

An amendment was added to the Constitution after the Civil War that made slavery illegal. If you would like to make a change in society with an amendment, what would that change be? Write about it.

ANSWER KEY

Lesson 76

LANGUAGE (correct this sentence)

me and her gots too go two kindergarten in the fall

She and I get to go to kindergarten in the fall.

MATH

Round the number 33,675 to the nearest ten thousand.

30,000

SCIENCE

Which of the following particles has a positive charge: proton, neutron, or electron?

Proton

GEOGRAPHY

Which of the following countries is made up of islands: Malaysia, South Korea, China, or Vietnam?

Malaysia

DID YOU KNOW?

Lizards and snakes are both reptiles but a lizard moves on four legs and a snake moves on its belly. Imagine you are interviewing a snake. What would it say about the things it sees while crawling along?

© Learning Resources, Inc.

Lesson 77

Name: _____

LANGUAGE (correct this sentence)

hour babysitter jeffrey dont like yams carrots or spinach _____

MATH

How many degrees are there in bisected right angle?

_____

SCIENCE

What are the three parts of an atom?

_____

GEOGRAPHY

When it's winter in the United States, what season is it in Australia?

_____

DID YOU KNOW?

We are living in a world that changes from day to day. Write about something that changed in your life this year and how you feel about it.

Lesson 78

Name: _____

LANGUAGE (correct this sentence)

why did me and him make such a mess with hour painting complained mike

_____

MATH

Compare 39/6 and 6 1/2. Is one greater than the other, or are they equal?

_____

SCIENCE

What is the main channel that sends blood: capillary, artery, or vein?

_____

GEOGRAPHY

Where would you look on a map to find out what the symbols mean?

_____

DID YOU KNOW?

Your stomach stretches to hold your latest meal. Write a story about a stomach that was just filled and how it feels.

© Learning Resources, Inc.

ANSWER KEY

Lesson 77

LANGUAGE (correct this sentence)

hour babysitter jeffrey dont like yams carrots or spinach

Out baby sitter, Jeffrey, doesn't like yams, carrots, or spinach.

MATH

How many degrees are there in bisected right angle?

45 degrees

SCIENCE

What are the three parts of an atom?

Proton, neutron, and electron

GEOGRAPHY

When it's winter in the United States, what season is it in Australia?

Summer

DID YOU KNOW?

We are living in a world that changes from day to day. Write about something that changed in your life this year and how you feel about it.

ANSWER KEY

Lesson 78

LANGUAGE (correct this sentence)

why did me and him make such a mess with hour painting complained mike

"Why did he and I make such a mess with our painting?" complained Mike.

MATH

Compare 39/6 and 6 1/2. Is one greater than the other, or are they equal?

Both numbers are equal.

SCIENCE

What is the main channel that sends blood: capillary, artery, or vein?

Artery

GEOGRAPHY

Where would you look on a map to find out what the symbols mean?

Key or legend

DID YOU KNOW?

Your stomach stretches to hold your latest meal. Write a story about a stomach that was just filled and how it feels.

© Learning Resources, Inc.

Lesson 79

Name: _____

LANGUAGE (correct this sentence)

we weighted in a long line too by tickets for an special concert

_____

MATH

If the rate in Mexico is 8 pesos for every $1.00, and you exchange $22.00 for pesos, how many pesos will you get?

_____

SCIENCE

What is the common name for the star Polaris?

_____

GEOGRAPHY

South America is home to the second longest river in the world. Name it.

_____

DID YOU KNOW?

Earth may have once had one big continent called Pangaea. Imagine if everyone in the world lived on one continent. Write about the benefits of this.

Lesson 80

Name: _____

LANGUAGE (correct this sentence)

theyre reservation at bobbys diner is for 730 pm_____

MATH

What are the multiples of 20 between 0 and 100?

_____

SCIENCE

Name the three things necessary for photosynthesis to take place.

_____

GEOGRAPHY

The Mississippi River flows from _____ to _____. (North to South or East to West?)

_____

DID YOU KNOW?

Did you know a caterpillar inches one part of its body forward and the rest of it catches up. Write a poem about a caterpillar inching along, and include what he sees.

© Learning Resources, Inc.

ANSWER KEY

Lesson 79

LANGUAGE (correct this sentence)

we weighted in a long line too by tickets for an special concert

We waited in a long line to buy tickets for a special concert.

MATH

If the rate in Mexico is 8 pesos for every $1.00, and you exchange $22.00 for pesos, how many pesos will you get?

176 pesos

SCIENCE

What is the common name for the star Polaris?

The North Star

GEOGRAPHY

South America is home to the second longest river in the world. Name it.

Amazon River

DID YOU KNOW?

Earth may have once had one big continent called Pangaea. Imagine if everyone in the world lived on one continent. Write about the benefits of this.

ANSWER KEY

Lesson 80

LANGUAGE (correct this sentence)

theyre reservation at bobbys diner is for 730 pm

Their reservation at Bobby's Diner is for 7:30 p.m.

MATH

What are the multiples of 20 between 0 and 100?

20, 40, 60, 80, 100

SCIENCE

Name the three things necessary for photosynthesis to take place.

Carbon dioxide, water, and sunlight

GEOGRAPHY

The Mississippi River flows from _____ to _____. (North to South or East to West?)

North to South

DID YOU KNOW?

Did you know a caterpillar inches one part of its body forward and the rest of it catches up. Write a poem about a caterpillar inching along, and include what he sees.

© Learning Resources, Inc.

Lesson 81

Name: _____

LANGUAGE (correct this sentence)

mr peters set sale on his boat last tuesday at 600 am

_____

MATH

Terry starts work at 8:00 a.m., takes lunch from 12:00 to 1:00 p.m., and goes home at 5:00 p.m. How many hours did he work? How many minutes did he work?

_____

GEOGRAPHY

How many of the 50 U.S. states share a border with at least one other state?

_____

SCIENCE

Earth will rotate ____ degrees in 24 hours.

_____

DID YOU KNOW?

Photosynthesis means using sunlight, water, and carbon dioxide for food. This is like a recipe for plants. Describe your favorite food. What do you think is in the recipe?

Lesson 82

Name: _____

LANGUAGE (correct this sentence)

that hungry little child eated all the green grapes they done had

_____

MATH

Ryan needed 6.5 feet (2 m) of copper tubing for his science project. Kim gave him 2.5 feet (.8 m), Marcia gave him 2.25 feet (.7 m), and Bobby gave him 3 feet (.9 m). Did he have enough? If yes, how much extra?

_____

GEOGRAPHY

Elevation refers to the _____ of a mountain.

_____

SCIENCE

What instrument do scientists use to study cells?

_____

DID YOU KNOW?

There was a mad rush to the West during the 1800s to find gold. Imagine you are traveling from your state to California for gold. Write about what you might see along the way.

© Learning Resources, Inc.

ANSWER KEY

Lesson 81

LANGUAGE (correct this sentence)

mr peters set sale on his boat last tuesday at 600 am

Mr. Peters set sail on his boat last Tuesday at 6:00 a.m.

MATH

Terry starts work at 8:00 a.m., takes lunch from 12:00 to 1:00 p.m., and goes home at 5:00 p.m. How many hours did he work? How many minutes did he work?

8 hours, 480 minutes

GEOGRAPHY

How many of the 50 U.S. states share a border with at least one other state?

48 states

SCIENCE

Earth will rotate ____ degrees in 24 hours.

360

DID YOU KNOW?

Photosynthesis means using sunlight, water, and carbon dioxide for food. This is like a recipe for plants. Describe your favorite food. What do you think is in the recipe?

ANSWER KEY

Lesson 82

LANGUAGE (correct this sentence)

that hungry little child eated all the green grapes they done had

That hungry, little child ate all the green grapes they had.

MATH

Ryan needed 6.5 feet (2 m) of copper tubing for his science project. Kim gave him 2.5 feet (.8 m), Marcia gave him 2.25 feet (.7 m), and Bobby gave him 3 feet (.9 m). Did he have enough? If yes, how much extra?

Yes, .75 extra feet

GEOGRAPHY

Elevation refers to the _____ of a mountain.

Height

SCIENCE

What instrument do scientists use to study cells?

Microscope

DID YOU KNOW?

There was a mad rush to the West during the 1800s to find gold. Imagine you are traveling from your state to California for gold. Write about what you might see along the way.

© Learning Resources, Inc.

Lesson 83

Name: _____

LANGUAGE (correct this sentence)

both girls kittens was black with white paws _____

MATH

Give the next two numbers in this pattern:
1, 2, 5, 6, 9, 10, ...

_____

SCIENCE

Where are the smallest bones in your body located: ear, foot, or finger?

_____

GEOGRAPHY

On a map, the key can show that 1 inch (2.5 cm) equals 500 miles (804.5 km). The distance from Chicago to San Francisco is 4 inches (8.9 cm). How many miles away is that?

_____

DID YOU KNOW?

Octopus and squid have tentacles with suckers to catch other animals for food. Write a story about an octopus that gets stuck to a mirror.

Lesson 84

Name: _____

LANGUAGE (correct this sentence)

shannon has done gone to visit her sister at southern michigan university

_____

MATH

What are the multiples of 3 that fall between the numbers 9 and 21?

_____

SCIENCE

The aorta is part of what organ?

_____

GEOGRAPHY

In which direction do lines of longitude run: north-south or east-west?

_____

DID YOU KNOW?

People must face many decisions in the work world. What was a decision you had to make recently? Were you glad you made that decision?

© Learning Resources, Inc.

ANSWER KEY

Lesson 83

LANGUAGE (correct this sentence)

both girls kittens was black with white paws

Both girls' kittens were black with white paws.

MATH

Give the next two numbers in this pattern:
1, 2, 5, 6, 9, 10, ...

13, 14

SCIENCE

Where are the smallest bones in your body located: ear, foot, or finger?

Ear

GEOGRAPHY

On a map, the key can show that 1 inch (2.5 cm) equals 500 miles (804.5 km). The distance from Chicago to San Francisco is 4 inches (8.9 cm). How many miles away is that?

2,000 miles

DID YOU KNOW?

Octopus and squid have tentacles with suckers to catch other animals for food. Write a story about an octopus that gets stuck to a mirror.

ANSWER KEY

Lesson 84

LANGUAGE (correct this sentence)

shannon has done gone to visit her sister at southern michigan university

Shannon has gone to visit her sister at Southern Michigan University.

MATH

What are the multiples of 3 that fall between the numbers 9 and 21?

9, 12, 15, 18, 21

SCIENCE

The aorta is part of what organ?

The heart

GEOGRAPHY

In which direction do lines of longitude run: north-south or east-west?

north-south

DID YOU KNOW?

People must face many decisions in the work world. What was a decision you had to make recently? Were you glad you made that decision?

© Learning Resources, Inc.

Lesson 85

Name: _____

LANGUAGE (correct this sentence)

aunt donna said nobody is going nowhere until they're homework is done

_____

MATH

Multiply $43.31 by 9. What is the product?

_____

SCIENCE

An owl is a mammal. True or false?

_____

GEOGRAPHY

Which state is not part of the Midwest: Illinois, North Dakota, Kansas, Louisiana, or Indiana?

_____

DID YOU KNOW?

The body changes food into energy. Write about a time when you were really hungry. Did you have low energy? What was that like?

Lesson 86

Name: _____

LANGUAGE (correct this sentence)

jills kitten sticks out its tongue when it purrs. _____

MATH

What are the factors of 16?

_____

SCIENCE

In what part of an atom would you find protons and neutrons?

_____

GEOGRAPHY

Which of the following cities is in Pennsylvania: Buffalo, Cleveland, Pittsburgh, or Columbus?

_____

DID YOU KNOW?

An earthquake happens when the plates of the Earth rub against each other. Write a safety action plan you would use during an Earthquake.

© Learning Resources, Inc.

ANSWER KEY

Lesson 85

LANGUAGE (correct this sentence)

aunt donna said nobody is going nowhere until they're homework is done

Aunt Donna said, "Nobody is going anywhere until their homework is done."

MATH

Multiply $43.31 by 9. What is the product?

$389.79

SCIENCE

An owl is a mammal. True or false?

False

GEOGRAPHY

Which state is not part of the Midwest: Illinois, North Dakota, Kansas, Louisiana, or Indiana?

Louisiana

DID YOU KNOW?

The body changes food into energy. Write about a time when you were really hungry. Did you have low energy? What was that like?

ANSWER KEY

Lesson 86

LANGUAGE (correct this sentence)

jills kitten sticks out its tongue when it purrs.

Jill's kitten sticks out its tongue when it purrs.

MATH

What are the factors of 16?

1, 2, 4, 8, 16

SCIENCE

In what part of an atom would you find protons and neutrons?

The nucleus

GEOGRAPHY

Which of the following cities is in Pennsylvania: Buffalo, Cleveland, Pittsburgh, or Columbus?

Pittsburgh

DID YOU KNOW?

An earthquake happens when the plates of the Earth rub against each other. Write a safety action plan you would use during an Earthquake.

© Learning Resources, Inc.

Lesson 87

Name: _____

LANGUAGE (correct this sentence)

the triplets lauren ryan and joe wont goes to sleep unless you sings two them

_____

MATH

The low temperature for yesterday was 45 degrees less than the high. If the high was 88 degrees, what was the low?

_____

SCIENCE

Which of the following substances is found in all living things: chlorophyll, carbon, or calcium?

_____

GEOGRAPHY

In which state is Milwaukee the largest city?

_____

DID YOU KNOW?

Birds move to another place when it gets cold. This is called migrating. Write about the last trip you took with your family. Where did you go, and why was it special?

Lesson 88

Name: _____

LANGUAGE (correct this sentence)

bettys little brother hides from people he dont no

_____

MATH

If a car is traveling 70 miles per hour (113 km/h), how many minutes will it take for it to go 210 miles (338 km/h)?

_____

SCIENCE

What type of cloud is thin, feathery, and very high?

_____

GEOGRAPHY

How many hours difference is there from one time zone to the next?

_____

DID YOU KNOW?

White light separates into seven colors: red, orange, yellow, green, blue, indigo, and violet. Pick your favorite color from that group, and describe something you like of that color.

© Learning Resources, Inc.

ANSWER KEY

Lesson 87

LANGUAGE (correct this sentence)

the triplets lauren ryan and joe wont goes to sleep unless you sings two them

The triplets, Lauren, Ryan, and Joe, won't go to sleep unless you sing to them.

MATH

The low temperature for yesterday was 45 degrees less than the high. If the high was 88 degrees, what was the low?

43 degrees

SCIENCE

Which of the following substances is found in all living things: chlorophyll, carbon, or calcium?

Carbon

GEOGRAPHY

In which state is Milwaukee the largest city?

Wisconsin

DID YOU KNOW?

Birds move to another place when it gets cold. This is called migrating. Write about the last trip you took with your family. Where did you go, and why was it special?

ANSWER KEY

Lesson 88

LANGUAGE (correct this sentence)

bettys little brother hides from people he dont no

Betty's little brother hides from people he doesn't know.

MATH

If a car is traveling 70 miles per hour (113 km/h), how many minutes will it take for it to go 210 miles (338 km/h)?

180 minutes

SCIENCE

What type of cloud is thin, feathery, and very high?

Cirrus

GEOGRAPHY

How many hours difference is there from one time zone to the next?

1 hour

DID YOU KNOW?

White light separates into seven colors: red, orange, yellow, green, blue, indigo, and violet. Pick your favorite color from that group, and describe something you like of that color.

© Learning Resources, Inc.

Lesson 89

Name: _____

LANGUAGE (correct this sentence)

me and her wants to go to the new museum in downtown philadephia

_____

MATH

Are Roman numerals capital letters, small letters, or numbers?

_____

SCIENCE

What is the name for electricity that clings to clothes?

_____

GEOGRAPHY

Which mountains divide Russia: the Alps, the Himalayas, or the Urals?

_____

DID YOU KNOW?

George Washington Carver was a famous botanist who found ways to restore nutrients to dry soil. He also invented peanut butter. Describe, step-by-step, how someone would make your favorite sandwich.

Lesson 90

Name: _____

LANGUAGE (correct this sentence)

why don't him play quiet while i talks on the telephone

_____

MATH

It took Kathy 25 minutes to get to the theater, 2 hours and 35 minutes to watch the movie, and 10 minutes to get home. If she left home at 2:00 p.m., what time did she get home?

_____

SCIENCE

Before it divides, which of the following does a cell copy: chromosomes, mitochondria, or nucleus?

_____

GEOGRAPHY

If you fly from New York City to London, England, which ocean do you cross?

_____

DID YOU KNOW?

Scientists classify animals into groups by similar features. Pick four animals, and explain why they should be classified together because of their features.

© Learning Resources, Inc.

ANSWER KEY

Lesson 89

LANGUAGE (correct this sentence)

me and her wants to go to the new museum in downtown philadephia

She and I want to go to the new museum in downtown Philadelphia.

MATH

Are Roman numerals capital letters, small letters, or numbers?

Capital letters

SCIENCE

What is the name for electricity that clings to clothes?

Static electricity

GEOGRAPHY

Which mountains divide Russia: the Alps, the Himalayas, or the Urals?

The Ural Mountains

DID YOU KNOW?

George Washington Carver was a famous botanist who found ways to restore nutrients to dry soil. He also invented peanut butter. Describe, step-by-step, how someone would make your favorite sandwich.

ANSWER KEY

Lesson 90

LANGUAGE (correct this sentence)

why don't him play quiet while i talks on the telephone

Why doesn't he play quietly while I talk on the telephone?

MATH

It took Kathy 25 minutes to get to the theater, 2 hours and 35 minutes to watch the movie, and 10 minutes to get home. If she left home at 2:00 p.m., what time did she get home?

5:10 p.m.

SCIENCE

Before it divides, which of the following does a cell copy: chromosomes, mitochondria, or nucleus?

chromosomes

GEOGRAPHY

If you fly from New York City to London, England, which ocean do you cross?

Atlantic Ocean

DID YOU KNOW?

Scientists classify animals into groups by similar features. Pick four animals, and explain why they should be classified together because of their features.

© Learning Resources, Inc.

Lesson 91

Name: _____

LANGUAGE (correct this sentence)

bob dave and janet was having fun at there first guitar lesson

_____

MATH

Becky ran 1,760 yards (1,601 m), Lisa ran 5,280 feet (1,610 m), and Michelle ran 1 mile (1.6 km). Did they all run approximately 1 mile?

_____

SCIENCE

What star in our galaxy is closest to Earth?

_____

GEOGRAPHY

What continent is located north of South America?

_____

DID YOU KNOW?

Each culture has its own traditions and holidays. Write about a tradition in your family and what you like about that tradition.

Lesson 92

Name: _____

LANGUAGE (correct this sentence)

did them boxes mr lauer ordered gets to him on time.

_____

MATH

What is the sum of 7 x 6 and 14 x 3?

_____

SCIENCE

Why does a wooden spoon stay cool to the touch even if it has been used in boiling water?

_____

GEOGRAPHY

How many cardinal points are there on a compass?

_____

DID YOU KNOW?

Platelets in your blood help clot blood. Write about a time when you scraped yourself. How did it happen and how long did it take for you to heal?

© Learning Resources, Inc.

ANSWER KEY

Lesson 91

LANGUAGE (correct this sentence)

bob dave and janet was having fun at there first guitar lesson

Bob, Dave, and Janet were having fun at their first guitar lesson.

MATH

Becky ran 1,760 yards (1,601 m), Lisa ran 5,280 feet (1,610 m), and Michelle ran 1 mile (1.6 km). Did they all run approximately 1 mile?

yes

SCIENCE

What star in our galaxy is closest to Earth?

The Sun

GEOGRAPHY

What continent is located north of South America?

North America

DID YOU KNOW?

Each culture has its own traditions and holidays. Write about a tradition in your family and what you like about that tradition.

ANSWER KEY

Lesson 92

LANGUAGE (correct this sentence)

did them boxes mr lauer ordered gets to him on time.

Did the boxes Mr. Lauer ordered get to him on time?

MATH

What is the sum of 7 x 6 and 14 x 3?

84

SCIENCE

Why does a wooden spoon stay cool to the touch even if it has been used in boiling water?

Wood is a poor conductor of heat.

GEOGRAPHY

How many cardinal points are there on a compass?

4

DID YOU KNOW?

Platelets in your blood help clot blood. Write about a time when you scraped yourself. How did it happen and how long did it take for you to heal?

© Learning Resources, Inc.

Lesson 93

Name: _____

LANGUAGE (correct this sentence)

they was thirsty and hungry after helping cyndi and i rake the yard

_____

MATH

What is the name of the line segment that bisects a circle: radius, circumference, or diameter?

_____

SCIENCE

If a baby has 1 X and 1 Y chromosome, will it be a boy or a girl?

_____

GEOGRAPHY

Portuguese is the national language of what South American country?

_____

DID YOU KNOW?

Time zones were created based on when an area of land faces the sun. Write about how school would be different if you went at night.

Lesson 94

Name: _____

LANGUAGE (correct this sentence)

mrs white asked when is they taking the team picture at 130 or 230

_____

MATH

Which of the following are prime numbers: 7, 8, 9, 10, 11, 12, 13, 14?

_____

SCIENCE

What part of a garlic plant is food: leaves, seeds, or the bulb?

_____

GEOGRAPHY

What is the name for the 24 areas around the globe that measure time?

_____

DID YOU KNOW?

Spiders belong to a group of critters called arachnids. Arachnids have eight legs, two body parts, and no wings. Create a spider that has a new feature (wings, nose, fingers, etc.) Describe your spider and what it can do.

© Learning Resources, Inc.

ANSWER KEY

Lesson 93

LANGUAGE (correct this sentence)

they was thirsty and hungry after helping cyndi and i rake the yard

They were thirsty and hungry after helping Cyndi and me rake the yard.

MATH

What is the name of the line segment that bisects a circle: radius, circumference, or diameter?

Diameter

SCIENCE

If a baby has 1 X and 1 Y chromosome, will it be a boy or a girl?

A boy

GEOGRAPHY

Portuguese is the national language of what South American country?

Brazil

DID YOU KNOW?

Time zones were created based on when an area of land faces the sun. Write about how school would be different if you went at night.

ANSWER KEY

Lesson 94

LANGUAGE (correct this sentence)

mrs white asked when is they taking the team picture at 130 or 230

Mrs. White asked, "When are they taking the team picture, at 1:30 or 2:30?"

MATH

Which of the following are prime numbers: 7, 8, 9, 10, 11, 12, 13, 14?

7, 11, 13

SCIENCE

What part of a garlic plant is food: leaves, seeds, or the bulb?

The bulb

GEOGRAPHY

What is the name for the 24 areas around the globe that measure time?

Time zones

DID YOU KNOW?

Spiders belong to a group of critters called arachnids. Arachnids have eight legs, two body parts, and no wings. Create a spider that has a new feature (wings, nose, fingers, etc.) Describe your spider and what it can do.

© Learning Resources, Inc.

Lesson 95

Name: _____

LANGUAGE (correct this sentence)

martha said you cant make him do nothing he dont want to do

_____

MATH

What is the term for a graph that shows information using bars of different lengths?

_____

SCIENCE

Is plasma found in blood, liquid, solid, or gas?

_____

GEOGRAPHY

Which country is not in Central America: Costa Rica, Colombia, Nicaragua, or Belize?

_____

DID YOU KNOW?

Thorns protect a plant. Describe something on your body that protects you. How does it protect you?

Lesson 96

Name: _____

LANGUAGE (correct this sentence)

Brittneys sister don't loke the dark so mom buyed her a nightlight

_____

MATH

An isosceles triangle has how many equal sides?

_____

SCIENCE

What force keeps the planets of the Milky Way in place?

_____

GEOGRAPHY

What is the capital of Missouri and for whom was it named?

_____

DID YOU KNOW?

Astronauts may live for months in space. Imagine you are an astronaut about to venture out. What three things would you take with you, and why?

© Learning Resources, Inc.

ANSWER KEY

Lesson 95

LANGUAGE (correct this sentence)

martha said you cant make him do nothing he dont want to do

Martha said, "You can't make him do anything he doesn't want to do."

MATH

What is the term for a graph that shows information using bars of different lengths?

A bar graph

SCIENCE

Is plasma found in blood, liquid, solid, or gas?

Blood

GEOGRAPHY

Which country is not in Central America: Costa Rica, Colombia, Nicaragua, or Belize?

Colombia

DID YOU KNOW?

Thorns protect a plant. Describe something on your body that protects you. How does it protect you?

ANSWER KEY

Lesson 96

LANGUAGE (correct this sentence)

Brittneys sister don't loke the dark so mom buyed her a nightlight

Brittney's sister doesn't like the dark so Mom bought her a nightlight.

MATH

An isosceles triangle has how many equal sides?

Two

SCIENCE

What force keeps the planets of the Milky Way in place?

Gravity

GEOGRAPHY

What is the capital of Missouri and for whom was it named?

Jefferson City, Thomas Jefferson

DID YOU KNOW?

Astronauts may live for months in space. Imagine you are an astronaut about to venture out. What three things would you take with you, and why?

© Learning Resources, Inc.

Lesson 97

Name: _____

LANGUAGE (correct this sentence)

rosie who lived in new york goed to central park often

_____

MATH

What is the decimal value of 3/5?

_____

SCIENCE

The _____ system carries messages from your brain to your body and from your _____ to your brain.

_____

GEOGRAPHY

What is the difference between a peninsula and a bay?

_____

DID YOU KNOW?

Jane Addams opened the Hull House in 1889. It was community center for the poor. Write about three things you could do to help the poor.

Lesson 98

Name: _____

LANGUAGE (correct this sentence)

Leaves of grass by walt whitman is my grandmothers favorite poem

_____

MATH

Give the next two numbers in the following sequence: 60, 59, 57, 54, 50, ...

_____

SCIENCE

What is the green material in plants that draws energy from the sun?

_____

GEOGRAPHY

Chileans are people who live in what country?

_____

DID YOU KNOW?

Some mollusks have two outer shells, like a clam; some mollusks have one outer shell, like a snail; and other mollusks have no shell at all, like an octopus. Pick one type of mollusk and write why you think it is the best.

© Learning Resources, Inc.

ANSWER KEY

Lesson 97

LANGUAGE (correct this sentence)

rosie who lived in new york goed to central park often

Rosie, who lived in New York, went to Central Park often.

MATH

What is the decimal value of 3/5?

0.6

SCIENCE

The _____ system carries messages from your brain to your body and from your _____ to your brain.

nervous, body

GEOGRAPHY

What is the difference between a peninsula and a bay?

A peninsula is land surrounded on three sides by water; a bay is water surrounded on three sides by land.

DID YOU KNOW?

Jane Addams opened the Hull House in 1889. It was community center for the poor. Write about three things you could do to help the poor.

ANSWER KEY

Lesson 98

LANGUAGE (correct this sentence)

Leaves of grass by walt whitman is my grandmothers favorite poem

"Leaves of Grass," by Walt Whitman, is my grandmother's favorite poem.

MATH

Give the next two numbers in the following sequence: 60, 59, 57, 54, 50, ...

45, 39

SCIENCE

What is the green material in plants that draws energy from the sun?

Chlorophyll

GEOGRAPHY

Chileans are people who live in what country?

Chile

DID YOU KNOW?

Some mollusks have two outer shells, like a clam; some mollusks have one outer shell, like a snail; and other mollusks have no shell at all, like an octopus. Pick one type of mollusk and write why you think it is the best.

© Learning Resources, Inc.

Lesson 99

Name: _____

LANGUAGE (correct this sentence)

Jimmy please hand me them scissors said the teacher

_____

MATH

Stacy went to the store with a $20 bill. She bought a bracelet for $7.98, 3 pairs of socks at $1.49 each, and a T-shirt for $8.79. If she received a 20% discount and paid $2.10 in tax how much money did she have left over?

_____

GEOGRAPHY

What is the name of the mountain range that passes through Colorado?

_____

SCIENCE

Which of the following parts of the circulatory system are the smallest: capillaries, veins, or arteries?

_____

DID YOU KNOW?

Listening skills are important in everything you do. Write about a time when all eyes were on you during a presentation. How did that make you feel?

Lesson 100

Name: _____

LANGUAGE (correct this sentence)

im serious I doesn't got no money _____

MATH

How many 90-degree segments are in a circle?

_____

GEOGRAPHY

Which state is known as the Garden State?

_____

SCIENCE

What type of animals does an ornithologist study?

_____

DID YOU KNOW?

Muscles won't move unless the brain tells them to. Write about a time when someone told you to do something. How did it make you feel?

© Learning Resources, Inc.

ANSWER KEY

Lesson 99

LANGUAGE (correct this sentence)

Jimmy please hand me them scissors said the teacher

"Jimmy, please hand me those scissors," said the teacher.

MATH

Stacy went to the store with a $20 bill. She bought a bracelet for $7.98, 3 pairs of socks at $1.49 each, and a T-shirt for $8.79. If she received a 20% discount and paid $2.10 in tax how much money did she have left over?

$.91

GEOGRAPHY

What is the name of the mountain range that passes through Colorado?

The Rocky Mountains

SCIENCE

Which of the following parts of the circulatory system are the smallest: capillaries, veins, or arteries?

Capillaries

DID YOU KNOW?

Listening skills are important in everything you do. Write about a time when all eyes were on you during a presentation. How did that make you feel?

ANSWER KEY

Lesson 100

LANGUAGE (correct this sentence)

im serious I doesn't got no money **I'm serious, I don't have any money.**

MATH

How many 90-degree segments are in a circle?

4

GEOGRAPHY

Which state is known as the Garden State?

New Jersey

SCIENCE

What type of animals does an ornithologist study?

Birds

DID YOU KNOW?

Muscles won't move unless the brain tells them to. Write about a time when someone told you to do something. How did it make you feel?

© Learning Resources, Inc.

Lesson 101

Name: _____

LANGUAGE (correct this sentence)

How did the gooses cross over turtle lake during the violent thunderstorm

_____

MATH

Mark, Pat, and Steve ran a relay race. Mark ran 460 yards (418.6 m), Pat ran 390 yards (354.9 m), and Steve ran 425 yards (386.8 m). How many feet did all three run in total? Hint: There are 3 feet to 1 yard.

_____

SCIENCE

What color reflects the most sunlight?

_____

GEOGRAPHY

What is the only U.S. city that is not located in a state?

_____

DID YOU KNOW?

A physical map shows natural features like mountains, lakes, grasslands, and desert. Would you rather live by the mountains, by a lake, in the grasslands, or in the desert. Why?

Lesson 102

Name: _____

LANGUAGE (correct this sentence)

her favorite book is my life as an alien by ja powers

_____

MATH

When you bisect a circle, what new forms are produced?

_____

SCIENCE

Are water molecules all the same, sort of the same, or different?

_____

GEOGRAPHY

What two continents border the Mediterranean Sea?

_____

DID YOU KNOW?

Wolf spiders and jumping spiders do not use a web to catch their next meal. Instead, they run after or jump on their prey. Write about the last time you played tag and what happened.

© Learning Resources, Inc.

ANSWER KEY

Lesson 101

LANGUAGE (correct this sentence)

How did the gooses cross over turtle lake during the violent thunderstorm

How did the geese cross over Turtle Lake during the violent thunderstorm?

MATH

Mark, Pat, and Steve ran a relay race. Mark ran 460 yards (418.6 m), Pat ran 390 yards (354.9 m), and Steve ran 425 yards (386.8 m). How many feet did all three run in total? Hint: There are 3 feet to 1 yard.

3,825 feet (1,167 m)

GEOGRAPHY

What is the only U.S. city that is not located in a state?

Washington, D.C.

SCIENCE

What color reflects the most sunlight?

White

DID YOU KNOW?

A physical map shows natural features like mountains, lakes, grasslands, and desert. Would you rather live by the mountains, by a lake, in the grasslands, or in the desert. Why?

ANSWER KEY

Lesson 102

LANGUAGE (correct this sentence)

her favorite book is my life as an alien by ja powers

Her favorite book is My Life as an Alien by J.A. Powers.

MATH

When you bisect a circle, what new forms are produced?

Two half circles

GEOGRAPHY

What two continents border the Mediterranean Sea?

Europe and Asia (a correct answer is also Eurasia)

SCIENCE

Are water molecules all the same, sort of the same, or different?

All the same

DID YOU KNOW?

Wolf spiders and jumping spiders do not use a web to catch their next meal. Instead, they run after or jump on their prey. Write about the last time you played tag and what happened.

© Learning Resources, Inc.

Lesson 103

Name: _____

LANGUAGE (correct this sentence)

my sister and me needs to put on boots gloves a hat and a coat to go outside in this whether

_____

MATH

Of the 32 people at the birthday party, 0.75 of them were children and the rest were adults. How many adults were at the party?

_____

SCIENCE

Which of the following do not grow from seeds: corn, tomatoes, beans, or mushrooms?

_____

GEOGRAPHY

What is the capital of the state known as the "Land of Lincoln?"

_____

DID YOU KNOW?

Earth is made up of layers: the core, mantle, and crust. Describe how an apple is like the Earth.

Lesson 104

Name: _____

LANGUAGE (correct this sentence)

During the winter in toronto its below zero most days

_____

MATH

List all the multiples of 5 between the numbers 21 and 53.

_____

SCIENCE

Tobacco is only harmful to the people who smoke it. True or False?

_____

GEOGRAPHY

Name one South American country the equator passes through.

_____

DID YOU KNOW?

There was a famous meeting in 1848 in New York in which women demanded equal rights. Look up one of the women involved, Lucretia Mott or Elizabeth Cady Stanton. Write a paragraph about what she believed in.

© Learning Resources, Inc.

ANSWER KEY

Lesson 103

LANGUAGE (correct this sentence)

my sister and me needs to put on boots gloves a hat and a coat to go outside in this whether

My sister and I need to put on boots, gloves, a hat, and a coat to go outside in this weather.

MATH

Of the 32 people at the birthday party, 0.75 of them were children and the rest were adults. How many adults were at the party?

8

SCIENCE

Which of the following do not grow from seeds: corn, tomatoes, beans, or mushrooms?

Mushrooms, they grow from spores.

GEOGRAPHY

What is the capital of the state known as the "Land of Lincoln?"

Springfield

DID YOU KNOW?

Earth is made up of layers: the core, mantle, and crust. Describe how an apple is like the Earth.

ANSWER KEY

Lesson 104

LANGUAGE (correct this sentence)

During the winter in toronto its below zero most days

During the winter in Toronto, it's below zero most days.

MATH

List all the multiples of 5 between the numbers 21 and 53.

25, 30, 35, 40, 45, 50

SCIENCE

Tobacco is only harmful to the people who smoke it. True or False?

False, secondhand smoke is also very harmful.

GEOGRAPHY

Name one South American country the equator passes through.

Ecuador, Colombia, or Brazil are acceptable

DID YOU KNOW?

There was a famous meeting in 1848 in New York in which women demanded equal rights. Look up one of the women involved, Lucretia Mott or Elizabeth Cady Stanton. Write
a paragraph about what she believed in.

© Learning Resources, Inc.

Lesson 105

Name: _____

LANGUAGE (correct this sentence)

The prairie creek school band were the best in the competition

_____

MATH

What do you subtract from 3/4 to leave a difference of 1/4? Be sure to reduce.

_____

SCIENCE

What natural phenomenon creates sand dunes?

_____

GEOGRAPHY

What state is directly north of Alabama?

_____

DID YOU KNOW?

Sharks have skeletons made of a soft, flexible material called cartilage. You have cartilage at the top of your ears. How would things change for you if you were made of cartilage? Write about it.

Lesson 106

Name: _____

LANGUAGE (correct this sentence)

When will the veterinarian dr marshall sea hour dog

_____

MATH

Which is the shortest period of time: a quarter of a century, 3 decades, or 26 years?

_____

SCIENCE

Does lightning cause thunder or does thunder cause lightning?

_____

GEOGRAPHY

The only ocean through which the equator does not pass is the _____ Ocean.

_____

DID YOU KNOW?

Many people get nervous during a test. Write a list of three things you do to prepare
for a test.

© Learning Resources, Inc.

ANSWER KEY

Lesson 105

LANGUAGE (correct this sentence)

The prairie creek school band were the best in the competition

The Prairie Creek School Band was the best in the competition.

MATH

What do you subtract from 3/4 to leave a difference of 1/4? Be sure to reduce.

1/2

SCIENCE

What natural phenomenon creates sand dunes?

Wind

GEOGRAPHY

What state is directly north of Alabama?

Tennessee

DID YOU KNOW?

Sharks have skeletons made of a soft, flexible material called cartilage. You have cartilage at the top of your ears. How would things change for you if you were made of cartilage? Write about it.

ANSWER KEY

Lesson 106

LANGUAGE (correct this sentence)

When will the veterinarian dr marshall sea hour dog

When will the veterinarian, Dr. Marshall, see our dog?

MATH

Which is the shortest period of time: a quarter of a century, 3 decades, or 26 years?

A quarter of a century

SCIENCE

Does lightning cause thunder or does thunder cause lightning?

Lightning causes thunder

GEOGRAPHY

The only ocean through which the equator does not pass is the _____ Ocean.

Arctic

DID YOU KNOW?

Many people get nervous during a test. Write a list of three things you do to prepare for a test.

© Learning Resources, Inc.

Lesson 107

Name: _____

LANGUAGE (correct this sentence)

The guinea pigs eyes closed as mom and me petted theyre fur gently

_____

MATH

Jimmy bought 1 pound (.5 kg) of licorice and ate 4 ounces (113 g) of it. What percentage of licorice did he still have? Hint: There are 16 ounces in 1 pound.

_____

SCIENCE

What is your normal body temperature in degrees Celsius: 27, 37, 88, or 98?

_____

GEOGRAPHY

What three continents are located mainly between the North Pole and the equator?

_____

DID YOU KNOW?

The nerves send information to your brain using the spinal cord. What is your favorite way of talking to others: phone, e-mail, or in person? Why?

Lesson 108

Name: _____

LANGUAGE (correct this sentence)

Has you ever red computers for dumies asked paige

_____

MATH

Lisa sold 332 candy bars for a fundraiser. She sold 120 in the first week and 98 in the second week. How many did she sell in the third week?

_____

SCIENCE

What kind of doctor delivers babies: an orthopedist, an optician, or an obstetrician?

_____

GEOGRAPHY

Which has no land underneath it, the South Pole or the North Pole?

_____

DID YOU KNOW?

The Ring of Fire is a bunch of volcanoes around the Philippines that spit lava. Write a poem about volcanoes.

© Learning Resources, Inc.

ANSWER KEY

Lesson 107

LANGUAGE (correct this sentence)

The guinea pigs eyes closed as mom and me petted theyre fur gently

The guinea pigs' eyes closed as mom and I pet their fur gently.

MATH

Jimmy bought 1 pound (.5 kg) of licorice and ate 4 ounces (113 g) of it. What percentage of licorice did he still have? Hint: There are 16 ounces in 1 pound.

75%

SCIENCE

What is your normal body temperature in degrees Celsius: 27, 37, 88, or 98?

37 degrees Celsius (98.6 degrees Fahrenheit)

GEOGRAPHY

What three continents are located mainly between the North Pole and the equator?

North America, Europe, and Asia

DID YOU KNOW?

The nerves send information to your brain using the spinal cord. What is your favorite way of talking to others: phone, e-mail, or in person? Why?

ANSWER KEY

Lesson 108

LANGUAGE (correct this sentence)

Has you ever red computers for dumies asked paige

"Have you ever read Computers for Dummies?" asked Paige.

MATH

Lisa sold 332 candy bars for a fundraiser. She sold 120 in the first week and 98 in the second week. How many did she sell in the third week?

114 bars

SCIENCE

What kind of doctor delivers babies: an orthopedist, an optician, or an obstetrician?

An obstetrician

GEOGRAPHY

Which has no land underneath it, the South Pole or the North Pole?

The North Pole

DID YOU KNOW?

The Ring of Fire is a bunch of volcanoes around the Philippines that spit lava. Write a poem about volcanoes.

© Learning Resources, Inc.

Lesson 109

Name: _____

LANGUAGE (correct this sentence)

Them all singed happy birthday as the lights gone out

_____

MATH

In 5 weeks, Kelly and her family are going to the amusement park. How many days does she have to wait?

_____

SCIENCE

What does a scientist called a meteorologist study?

_____

GEOGRAPHY

Is there more land in the Eastern or the Western Hemisphere?

_____

DID YOU KNOW?

Honey is a food made by bees that people eat. Imagine if your school was all the sudden covered in honey. Explain what you would do.

Lesson 110

Name: _____

LANGUAGE (correct this sentence)

can me and her go to the movies with uncle fred

_____

MATH

When reading a temperature, what symbol stands for "degrees?"

_____

SCIENCE

What color absorbs the most sunlight?

_____

GEOGRAPHY

Name the city that is located on the Missouri River and is North Dakota's capital.

_____

DID YOU KNOW?

The next time Halley's comet will visit will be around the year 2062. How old will you be in 2062? What will you be doing?

© Learning Resources, Inc.

ANSWER KEY

Lesson 109

LANGUAGE (correct this sentence)

Them all singed happy birthday as the lights gone out

They all sang "Happy Birthday" as the lights went out.

MATH

In 5 weeks, Kelly and her family are going to the amusement park. How many days does she have to wait?

35 days

SCIENCE

What does a scientist called a meteorologist study?

The weather

GEOGRAPHY

Is there more land in the Eastern or the Western Hemisphere?

The Eastern Hemisphere

DID YOU KNOW?

Honey is a food made by bees that people eat. Imagine if your school was all the sudden covered in honey. Explain what you would do.

ANSWER KEY

Lesson 110

LANGUAGE (correct this sentence)

can me and her go to the movies with uncle fred

Can she and I go to the movies with Uncle Fred?

MATH

When reading a temperature, what symbol stands for "degrees?"

a small circle after the number and above it

SCIENCE

What color absorbs the most sunlight?

Black

GEOGRAPHY

Name the city that is located on the Missouri River and is North Dakota's capital.

Bismarck

DID YOU KNOW?

The next time Halley's comet will visit will be around the year 2062. How old will you be in 2062? What will you be doing?

© Learning Resources, Inc.

Lesson 111

Name: _____

LANGUAGE (correct this sentence)

was you their when we sung america the beautiful during the school assemly

_____

MATH

Which of the following has two pairs of parallel sides: triangle, parallelogram, or trapezoid?

_____

SCIENCE

If a baby is born with two X chromosomes, is it boy or a girl?

_____

GEOGRAPHY

Greenland, the largest island in the world, is located in what continent?

_____

DID YOU KNOW?

The 26th president, Teddy Roosevelt, believed in saving our natural resources. Describe a park that you like to visit in a letter to a friend. Explain what you think your friend would like about it.

Lesson 112

Name: _____

LANGUAGE (correct this sentence)

after a awful growing season the year before the farmer growed his best crorp in for years

_____

MATH

Paul bought a hamburger for $1.29, fries for $.99, and a shake for $1.79. He gave the girl behind the counter $5.00. How much change did he get back?

_____

SCIENCE

Is a spider classified as an arachnid, an insect, or an amphibian?

_____

GEOGRAPHY

Name the large mountain range that runs along the northern border of India?

_____

DID YOU KNOW?

Amphibians, like frogs, start out life in the water and then live on land. What kind of changes would you need to make to get ready for a new life undersea?

© Learning Resources, Inc.

ANSWER KEY

Lesson 111

LANGUAGE (correct this sentence)

was you their when we sung america the beautiful during the school assemly

Were you there when we sang "America the Beautiful" during the school assembly?

MATH

Which of the following has two pairs of parallel sides: triangle, parallelogram, or trapezoid?

parallelogram

SCIENCE

If a baby is born with two X chromosomes, is it boy or a girl?

A girl

GEOGRAPHY

Greenland, the largest island in the world, is located in what continent?

North America

DID YOU KNOW?

The 26th president, Teddy Roosevelt, believed in saving our natural resources. Describe a park that you like to visit in a letter to a friend. Explain what you think your friend would like about it.

ANSWER KEY

Lesson 112

LANGUAGE (correct this sentence)

after a awful growing season the year before the farmer growed his best crorp in for years

After an awful growing season the year before, the farmer grew his best crop in four years.

MATH

Paul bought a hamburger for $1.29, fries for $.99, and a shake for $1.79. He gave the girl behind the counter $5.00. How much change did he get back?

$.93

SCIENCE

Is a spider classified as an arachnid, an insect, or an amphibian?

Arachnid

GEOGRAPHY

Name the large mountain range that runs along the northern border of India?

Himalayan Mountains

DID YOU KNOW?

Amphibians, like frogs, start out life in the water and then live on land. What kind of changes would you need to make to get ready for a new life undersea?

© Learning Resources, Inc.

Lesson 113

Name: _____

LANGUAGE (correct this sentence)

him replaced the leaky water pump worn brake pads and stearing fluid in hour car in won our

_____

MATH

Which of the following is a prime number: 6, 7, 8, 9, and 10?

_____

SCIENCE

What two gasses make up most of the air that we breathe?

_____

GEOGRAPHY

In what country is the mouth of the Nile River located?

_____

DID YOU KNOW?

Music can make you feel better. Write a letter to a sad friend, describing what kind of music makes you happy.

Lesson 114

Name: _____

LANGUAGE (correct this sentence)

mr wells the school librarian moved them bookshelves all day buy hisself won day

_____

MATH

The price of bananas is 8 for $2.00. What is the ratio of bananas to dollars?

_____

SCIENCE

What part of the body is affected when someone has tuberculosis?

_____

GEOGRAPHY

What is the "Hawkeye State?"

_____

DID YOU KNOW?

Someone who loses a lot of blood will need to get a blood transfusion. Write a story about a pint of blood that is donated to another person. Be sure to include a description of each person.

© Learning Resources, Inc.

ANSWER KEY

Lesson 113

LANGUAGE (correct this sentence)

him replaced the leaky water pump worn brake pads and stearing fluid in hour car in won our

He replaced the leaky water pump, worn brake pads, and steering fluid in our car in one hour.

MATH

Which of the following is a prime number: 6, 7, 8, 9, and 10?

7

SCIENCE

What two gasses make up most of the air that we breathe?

Oxygen and Nitrogen

GEOGRAPHY

In what country is the mouth of the Nile River located?

Egypt

DID YOU KNOW?

Music can make you feel better. Write a letter to a sad friend, describing what kind of music makes you happy.

ANSWER KEY

Lesson 114

LANGUAGE (correct this sentence)

mr wells the school librarian moved them bookshelves all day buy hisself won day

Mr. Wells, the school librarian, moved those bookshelves all day by himself one day.

MATH

The price of bananas is 8 for $2.00. What is the ratio of bananas to dollars?

8:2 or 4:1

SCIENCE

What part of the body is affected when someone has tuberculosis?

The lungs

GEOGRAPHY

What is the "Hawkeye State?"

Iowa

DID YOU KNOW?

Someone who loses a lot of blood will need to get a blood transfusion. Write a story about a pint of blood that is donated to another person. Be sure to include a description of each person.

© Learning Resources, Inc.

Lesson 115

Name: _____

LANGUAGE (correct this sentence)

my brother is gonna get married on september 17 2001 in long grove illinois

_____

MATH

If 6 times 17 equals 102, what is 102 divided by 6?

_____

SCIENCE

Which of the following does your cranium protect: liver, heart, intestines, or brain?

_____

GEOGRAPHY

What is the only continent located entirely in the Northern and Western Hemispheres?

_____

DID YOU KNOW?

The South Pole is in Antarctica, and "anti-" means "opposite of" in Greek. Is there someone you know who is the opposite of you? Describe him or her.

Lesson 116

Name: _____

LANGUAGE (correct this sentence)

montreal canada is a exciting educational place for familys to visit

_____

MATH

If one side of a square is 2 inches (5.1 cm) long, what is the area of the square?

_____

SCIENCE

What is the hardest natural substance on Earth?

_____

GEOGRAPHY

The island nation of Jamaica is surrounded by the _____ Sea.

_____

DID YOU KNOW?

Grasshoppers hide by using camouflage to blend in with their surroundings. Write a story about a grasshopper that is hiding from some children who are playing nearby.

© Learning Resources, Inc.

ANSWER KEY

Lesson 115

LANGUAGE (correct this sentence)

my brother is gonna get married on september 17 2001 in long grove illinois

My brother is going to get married on September 17, 2001 in Long Grove, Illinois.

MATH

If 6 times 17 equals 102, what is 102 divided by 6?

17

SCIENCE

Which of the following does your cranium protect: liver, heart, intestines, or brain?

Brain

GEOGRAPHY

What is the only continent located entirely in the Northern and Western Hemispheres?

North America

DID YOU KNOW?

The South Pole is in Antarctica, and "anti-" means "opposite of" in Greek. Is there someone you know who is the opposite of you? Describe him or her.

ANSWER KEY

Lesson 116

LANGUAGE (correct this sentence)

montreal canada is a exciting educational place for familys to visit

Montreal, Canada is an exciting educational place for families to visit.

MATH

If one side of a square is 2 inches (5.1 cm) long, what is the area of the square?

4 square inches (10.2 square centimeters)

SCIENCE

What is the hardest natural substance on Earth?

Diamond

GEOGRAPHY

The island nation of Jamaica is surrounded by the _____ Sea.

Caribbean

DID YOU KNOW?

Grasshoppers hide by using camouflage to blend in with their surroundings. Write a story about a grasshopper that is hiding from some children who are playing nearby.

© Learning Resources, Inc.

Lesson 117

Name: _____

LANGUAGE (correct this sentence)

hour teacher mrs massey readed us an book called the diary of anne frank

_____

MATH

Carrie sold 14 pens on Monday, 25 on Tuesday, and 17 on Wednesday. If she charged $.35 for each pen, how much money did she make?

_____

SCIENCE

What is your body's largest organ?

_____

GEOGRAPHY

What large river passes through the Grand Canyon?

_____

DID YOU KNOW?

The sun's ultraviolet rays are harmful to your skin. Write an advertisement for sunblock with a catchy logo.

Lesson 118

Name: _____

LANGUAGE (correct this sentence)

once the snow stoped me grant and holden headed to the nearest hill to go sledding

_____

MATH

John drank 16 ounces (453.6g) of apple juice. How many cups did he drink?
Hint: There are 8 ounces in 1 cup.

_____

SCIENCE

What well-known star gives off harmful ultraviolet rays?

_____

GEOGRAPHY

What large Michigan city is considered the home of the automotive industry?

_____

DID YOU KNOW?

The three states of matter are solid, liquid, and gas. Describe what water is like in all three states.

© Learning Resources, Inc.

ANSWER KEY

Lesson 117

LANGUAGE (correct this sentence)

hour teacher mrs massey readed us an book called the diary of anne frank

Our teacher, Mrs. Massey, read us a book called The Diary of Anne Frank.

MATH

Carrie sold 14 pens on Monday, 25 on Tuesday, and 17 on Wednesday. If she charged $.35 for each pen, how much money did she make?

$19.60

SCIENCE

What is your body's largest organ?

The skin

GEOGRAPHY

What large river passes through the Grand Canyon?

The Colorado River

DID YOU KNOW?

The sun's ultraviolet rays are harmful to your skin. Write an advertisement for sunblock with a catchy logo.

ANSWER KEY

Lesson 118

LANGUAGE (correct this sentence)

once the snow stoped me grant and holden headed to the nearest hill to go sledding

Once the snow stopped, Grant, Holden, and I headed to the nearest hill to go sledding.

MATH

John drank 16 ounces (453.6g) of apple juice. How many cups did he drink?
Hint: There are 8 ounces in 1 cup.

2 cups

SCIENCE

What well-known star gives off harmful ultraviolet rays?

The sun

GEOGRAPHY

What large Michigan city is considered the home of the automotive industry?

Detroit

DID YOU KNOW?

The three states of matter are solid, liquid, and gas. Describe what water is like in all three states.

© Learning Resources, Inc.

Lesson 119

Name: _____

LANGUAGE (correct this sentence)

chelsea baked several batch of cookies four her neighbors the hamptons during the holidays

_____

MATH

Which of the following numbers is not a multiple of 9: 18, 36, 56, 63, or 81?

_____

SCIENCE

Which of the following storms forms over land: typhoon, tornado, or hurricane?

_____

GEOGRAPHY

What strait separates North America from Asia?

_____

DID YOU KNOW?

Martin Luther King, Jr. helped African Americans gain rights during the 1960s. Write what you know about Martin Luther King, Jr. and what you would like to learn about him.

Lesson 120

Name: _____

LANGUAGE (correct this sentence)

mr chully red the chicago tribune before he goed two work _____

MATH

What is 0.6912 rounded to the nearest tenth?

_____

SCIENCE

Which of the following is the name of the force that slows down an object or stops its motion: inertia, gravity, or friction?

_____

GEOGRAPHY

Name the 3 countries that border Mexico.

_____

DID YOU KNOW?

The duckbilled platypus is actually a mammal, even though it lays eggs and it looks like a duck. Create an animal from three other animals. Describe the features of your animal.

© Learning Resources, Inc.

ANSWER KEY

Lesson 119

LANGUAGE (correct this sentence)

chelsea baked several batch of cookies four her neighbors the hamptons during the holidays

Chelsea baked several batches of cookies for her neighbors, the Hamptons, during the holidays.

MATH

Which of the following numbers is not a multiple of 9: 18, 36, 56, 63, or 81?

56

SCIENCE

Which of the following storms forms over land: typhoon, tornado, or hurricane?

Tornado

GEOGRAPHY

What strait separates North America from Asia?

The Bering Strait

DID YOU KNOW?

Martin Luther King, Jr. helped African Americans gain rights during the 1960s. Write what you know about Martin Luther King, Jr. and what you would like to learn about him.

ANSWER KEY

Lesson 120

LANGUAGE (correct this sentence)

mr chully red the chicago tribune before he goed two work

Mr. Chully read the Chicago Tribune before he went to work.

MATH

What is 0.6912 rounded to the nearest tenth?

0.7

SCIENCE

Which of the following is the name of the force that slows down an object or stops its motion: inertia, gravity, or friction?

Friction

GEOGRAPHY

Name the 3 countries that border Mexico.

United States, Guatemala, and Belize

DID YOU KNOW?

The duckbilled platypus is actually a mammal, even though it lays eggs and it looks like a duck. Create an animal from three other animals. Describe the features of your animal.

© Learning Resources, Inc.

LESSON 1 QUIZ (Lessons 1-10)

Shade in the correct answer.

LANGUAGE ARTS

1. has you ever been to the circus?
   - ✡ Have you ever been to the circus?
   - ✢ Has you ever gone to the circus?
   - ✣ Have you ever going to the circus
   - ✤ Correct as is

2. My uncle went to the washington redskins Game, too.
   - ✡ My uncle went to the Washington Redskins game too.
   - ✢ My uncle went to the Washington Redskins game, too.
   - ✣ My Uncle going to the Washington Redskins game, too.
   - ✤ Correct as is.

3. wasn't there no seats left in the theater?
   - ✡ Wasn't there any seats left in the theater?
   - ✢ Weren't there no seats left in the theater?
   - ✣ Weren't there any seats left in the theater?
   - ✤ Weren't there any seats left in the theater.

MATH

4. How much money would Mona have left if she went to the store with $30 and then bought a CD for $11.99 and a shirt for $9.98?
   - ✡ $8.23
   - ✢ $8.04
   - ✣ $8.03
   - ✤ $8.43

5. At Burger Barn, a customer gets 1 free lunch after paying for 5 lunches. Jeff ate lunch at Burger Barn 35 times. How many of his lunches were free?
   - ✡ 4 lunches were free
   - ✢ 5 lunches were free
   - ✣ 6 lunches were free
   - ✤ 7 lunches were free

6. Jane took six spelling tests. Her scores were 100%, 92%, 72%, 80%, 96%, and 76%. What was her average?
   - ✡ 84%
   - ✢ 85%
   - ✣ 86%
   - ✤ 87%

SCIENCE

7. What is the natural phenomenon that keeps us on Earth's surface?
   - ✡ Wind
   - ✢ Mass
   - ✣ Gravity
   - ✤ Magnetic attraction

8. What kind of star is older, a Red Giant or a White Dwarf?
   - ✡ Red Giant
   - ✢ White Dwarf
   - ✣ They are the same

9. This ancient astronomer was able to discover the moons of Jupiter due to his improvements on the telescope. Who was he?
   - ✡ Copernicus
   - ✢ Ptolemy
   - ✣ Galileo
   - ✤ Newton

GEOGRAPHY

10. How many continents are there? Name them.
    - ✡ 7, Asia, Australia, Antarctica, Africa, Europe, North America, and South America
    - ✢ 7, Asia, Australia, Arctic, Africa, Europe, North America, and South America
    - ✣ 7, Asia, Australia, Canada, Europe, North America, and South America
    - ✤ 7, Asia, Australia, Antarctica, Africa, Europe, North America, and Mexico

11. What is the largest country in South America?
    - ✡ Argentina
    - ✢ Ecuador
    - ✣ Brazil
    - ✤ Peru

12. What do you call a piece of land completely surrounded by water?
    - ✡ Island
    - ✢ Peninsula
    - ✣ Isthmus
    - ✤ Continent

© Learning Resources, Inc.

LESSON 2 QUIZ (Lessons 11-20)

Shade in the correct answer.

LANGUAGE ARTS

1. we don't got cousins in hour family
   - ✡ We don't have cousins in our family.
   - ✢ We have cousins in our family.
   - ✣ We don't have cousins in our family?
   - ✤ Correct as is

2. please don't eat the cookies in you're lunch first
   - ✡ Please don't eat the cookies in your lunch, first.
   - ✢ Please don't eat the cookies in you're lunch first.
   - ✣ Please don't eat the cookies in your lunch first.
   - ✤ Please don't eat the cookies first in your lunch.

3. dr. amis asked whose my first patient today?
   - ✡ Dr. Amis asked "whose my first patient today?"
   - ✢ Dr. Amis asked, "whose my first patient today"
   - ✣ Dr. Amis asked, "Who's my first patient today?"
   - ✤ Dr. Amis Asked, "Whose my first patient today?"

MATH

4. There are 7 children and 4 dogs playing in a yard. What is the total number of heads and legs in that yard?
   - ✡ 11 heads, 30 legs
   - ✢ 12 heads, 28 legs
   - ✣ 11 heads, 28 legs
   - ✤ 13 heads, 30 legs

5. What three consecutive odd numbers have the sum of 339?
   - ✡ 112, 113, 114
   - ✢ 113, 111, 115
   - ✣ 109, 111, 119
   - ✤ 111, 113, 115

6. A class of 28 students has 16 girls and 12 boys. If 3/4 of the girls and all but 2 of the boys are in a school play, how many children are in the play?
   - ✡ 23 children
   - ✢ 28 children
   - ✣ 25 children
   - ✤ 22 children

SCIENCE

7. A zoologist is someone who studies _____:
   - ✡ Stars
   - ✢ Zoos
   - ✣ Animals
   - ✤ Insects

8. Which of the following is an element?
   - ✡ Water
   - ✢ Sugar
   - ✣ Carbon
   - ✤ Salt

9. How many colors are there in the spectrum?
   - ✡ 5
   - ✢ 6
   - ✣ 7
   - ✤ 8

GEOGRAPHY

10. What is the longest river in the United States?
    - ✡ The Missouri River
    - ✢ The Mississippi River
    - ✣ The Yellow River
    - ✤ None of the above

11. Which two continents are entirely in the Southern Hemisphere?
    - ✡ Asia and Australia
    - ✢ Australia and South America
    - ✣ Australia and Antarctica
    - ✤ Australia and Europe

12. What country is south of the United States but part of North America?
    - ✡ Mexico
    - ✢ Canada
    - ✣ Alaska
    - ✤ Brazil

© Learning Resources, Inc.

LESSON 3 QUIZ (Lessons 21-30)

Shade in the correct answer.

LANGUAGE ARTS

1. we throwed him an party for his graduation last june
   - ✡ We threw him an party for his graduation last june.
   - ✢ We throwed him a party for his graduation last June!
   - ✣ We threw him a party for his graduation last june.
   - ✤ We threw him a party for his graduation last June.

2. watch out she yelled that truck is backing up
   - ✡ "Watch out!" she yelled, "That truck is backing up!"
   - ✢ "Watch out" she yelled "that truck is backing up!"
   - ✣ "Watch out!" she yelled "that truck is backing up"
   - ✤ watch out! She yelled that truck is backing up.

3. are ate kittens is growing bigger each day said drew
   - ✡ Our eight kittens are growing bigger each day said drew.
   - ✢ "Our eight kittens are growing bigger each day," said Drew.
   - ✣ "Our ate kittens are growing bigger each day," said Drew.
   - ✤ "Our eight kittens are growing bigger each day" said Drew.

MATH

4. For desert, you may choose from chocolate chip, oatmeal, or peanut butter cookies and milk, orange juice, or lemonade to drink. How many different combinations of cookies and drinks may you choose from?
   - ✡ 10
   - ✢ 8
   - ✣ 9
   - ✤ 6

5. Vegetable oil costs $.16 for 1 ounce. If Carl bought 2 1/2 quarts (2.8 l) of vegetable oil, how much did he pay?
   - ✡ $12.80
   - ✢ $12.50
   - ✣ $12.40
   - ✤ $12.90

6. What would be the next number in the following sequence: 1, 2, 4, 7, 11, 16, 22?
   - ✡ 26
   - ✢ 27
   - ✣ 28
   - ✤ 29

7. Put the following terms in order to describe the life cycle of a butterfly: adult, egg, pupa, and larva.
   - ✡ pupa, egg, larva, adult
   - ✢ egg, pupa, larva, adult
   - ✣ egg, larva, pupa, adult
   - ✤ adult, egg, larva, pupa

8. Water freezes at 0 degrees Celsius. This is ___ degrees Fahrenheit.
   - ✡ 33 degrees Fahrenheit
   - ✢ 30 degrees Fahrenheit
   - ✣ 32 degrees Fahrenheit
   - ✤ 31 degrees Fahrenheit

9. Which of the following cloud types would most likely cause rain?
   - ✡ Cumulonimbus
   - ✢ Stratus
   - ✣ Cirrus
   - ✤ None of the Above

GEOGRAPHY

10. Death Valley is located in which U.S. State?
    - ✡ Colorado
    - ✢ Maine
    - ✣ Connecticut
    - ✤ Arizona

11. The Golden Gate Bridge is located in what U.S. city?
    - ✡ Los Angeles
    - ✢ California
    - ✣ San Francisco
    - ✤ Alcatraz

12. What European country is well known for its windmills and tulips?
    - ✡ Holland
    - ✢ France
    - ✣ Poland
    - ✤ Germany

© Learning Resources, Inc.

LESSON 4 QUIZ (Lessons 31-40)

Shade in the correct answer.

LANGUAGE ARTS

1. will you please put all of them papers in the recycling bin?
   - ✡ Will you, please, put all of the papers in the recycling bin.
   - ✢ Will you please put all of the papers in the recycling bin.
   - ✣ Will you please, put all the papers in the recycling bin?
   - ✤ Will you please put all the papers in the recycling bin?

2. derek didn't play no innings in the baseball game today
   - ✡ Derek didn't play any innings in the baseball game today?
   - ✢ Derek didn't play nor innings in the baseball game today.
   - ✣ Derek didn't play any innings in the baseball game today.
   - ✤ Correct as is

3. when the whether are cold we always go to the hill to sled
   - ✡ When the weather is cold we always go to the hill to sledding.
   - ✢ When the weather is cold, we always go to the hill to sled.
   - ✣ When the whether is cold we always go to the hill to sled.
   - ✤ When the wheather is cold, we always go to the hill to sled?

MATH

4. A car leaves Greenville at 10:00 a.m., traveling at an average of 60 miles per hour (96 km/h). Rockford is 180 miles (290 km) away. At what time with the car get to Rockford?
   - ✡ 2:00 p.m.
   - ✢ 1:00 p.m.
   - ✣ 3:00 p.m.
   - ✤ 4:00 p.m.

5. Marilyn bought 12 feet (3.7 m) of ribben to wrap some presents. She had 36 inches (91.4 cm) of ribben left over. How many feet did she use?
   - ✡ 3 feet
   - ✢ 6 feet
   - ✣ 9 feet
   - ✤ 12 feet

6. Marcie walked around her block 6 times. If her block is 40 yards (37 m) long and 40 yards (37 m) wide, how many yards did she walk?
   - ✡ 960 yards
   - ✢ 480 yards
   - ✣ 160 yards
   - ✤ 230 yards

SCIENCE

7. What is one activity below that does not contribute to your body's hygiene?
   - ✡ Washing your hair
   - ✢ Eating a cookie
   - ✣ Brushing your teeth
   - ✤ Taking a bath

8. Which body system helps break down food?
   - ✡ Digestive
   - ✢ Nervous
   - ✣ Reproductive
   - ✤ Skeletal

9. How many bones are there in the human body?
   - ✡ 400
   - ✢ 206
   - ✣ 220
   - ✤ 180

GEOGRAPHY

10. What is the name of the major fault line that runs through part of California?
    - ✡ California Fault
    - ✢ Los Angeles Fault
    - ✣ San Diego Fault
    - ✤ San Andreas Fault

11. In what U.S. city was the Declaration of Independence signed?
    - ✡ New Orleans
    - ✢ Chicago
    - ✣ New York
    - ✤ Philadelphia

12. What 27-mile (43-km) long structure split Berlin, Germany in two from 1961 to 1989?
    - ✡ The Great Wall
    - ✢ The Berlin Wall
    - ✣ The World War II Wall
    - ✤ The Finnish Wall

© Learning Resources, Inc.

LESSON 5 QUIZ (Lessons 41-50)

Shade in the correct answer.

LANGUAGE ARTS

1. sometimes i want to play soccer and sometimes I doesn't
   - ✡ Sometimes I want to play soccer and sometimes I don't.
   - ✢ Sometimes I want to play soccor, and sometimes I don't
   - ✣ Sometimes I want to play soccer, and sometimes I don't
   - ✤ Sometimes I want to play soccer, though I don't.

2. carly you musn't play until after you done your chores said mom
   - ✡ "Carly, you mustn't play until after you have done your chores," Said mom.
   - ✢ "Carly, you mustn't play until after you have done your chores," said Mom.
   - ✣ "carly you mustn't play until after you have done your chores" said mom.
   - ✤

Carly, you mustn't play until after you have done your chores, said Mom.

3. terry need a new helmet for football before hel'l be able to play
   - ✡ Terry needs a new helmet for football before he'll be able to play
   - ✢ Terry needs a new helmet for football, before he'll be able to play.
   - ✣ Terry need a new helmet for football before he'll be able to play.
   - ✤ Terry needs a new helmet for football before he'll be able to play.

MATH

4. John worked for Mr. Wilson for 28 days in the summer. The first 3 weeks he was paid $20.00 per day and the last week he was paid $35.00 per day. How much did he earn in 28 days?
   - ✡ $660
   - ✢ $550
   - ✣ $840
   - ✤ $665

5. Tim has a basket with 22 pieces of fruit in it. There are 3 times as many apples as oranges. If there are 6 peaches, how many apples and oranges are there?
   - ✡ 12 apples, 4 oranges
   - ✢ 9 apples, 3 oranges
   - ✣ 6 apples, 2 oranges
   - ✤ 4 apples, 1 orange

6. Paul and his family drove from Los Angeles to Las Vegas in 4 hours. If half the distance is 140 miles (225 km), what was their average speed on the trip?
   - ✡ 35 miles per hour
   - ✢ 70 miles per hour
   - ✣ 40 miles per hour
   - ✤ 60 miles per hour

SCIENCE

7. Which system carries messages from one part of your body to another part?
   - ✡ Digestive
   - ✢ Circulatory
   - ✣ Muscular
   - ✤ Nervous

8. What is the term for the distance that a beam of light travels in one year?
   - ✡ Flash Year
   - ✢ Light Year
   - ✣ Space Year
   - ✤ White Light Year

9. Which is a chemical change?
   - ✡ Mixing paint
   - ✢ Burning wood
   - ✣ Mashing potatoes
   - ✤ Eating an apple

GEOGRAPHY

10. What does a geologist study?
    - ✡ Plants
    - ✢ Animals
    - ✣ Earth
    - ✤ Water

11. What is the southernmost state in the United States?
    - ✡ Texas
    - ✢ Florida
    - ✣ Hawaii
    - ✤ California

12. What is the official language of Brazil?
    - ✡ Spanish
    - ✢ Brazilian
    - ✣ Portuguese

© Learning Resources, Inc.

LESSON 6 QUIZ (Lessons 51-60)

Shade in the correct answer.

LANGUAGE ARTS

1. the divers search the shipwreck but they never found no missing treasure
   - ✡ The divers searched the shipwreck, but they never found the missing treasure.
   - ✢ The divers search the shipwreck, but they never found the missing treasure
   - ✣ The divers serch the shipwreck, but they never found the missing treasure!
   - ✤ The divers searched the shipwreck and they never found the missing treasure.

2. sylvia and her german friend susanne are traveling to italy together
   - ✡ Sylvia, and her German friend susanne are traveling to Italy together.
   - ✢ Sylvia and her, German friend, Susanne are traveling to Italy together.
   - ✣ Sylvia and her german friend, Susanne, are traveling to Italy together.
   - ✤ Sylvia and her German friend, Susanne, are traveling to Italy together.

3. kathy kim and amy went to mrs theisens house to baby-sit on Saturday
   - ✡ Kathy, Kim and amy went to Mrs Theisens house to baby-sit on Saturday.
   - ✢ Kathy Kim and Amy went to Mrs. Theisens house too baby-sit on Saturday.
   - ✣ Kathy, Kim, and Amy went to Mrs. Theisen's house to baby-sit on Saturday.
   - ✤ Kathy, Kim and Amy went to Mrs. Theisen's house to babysit on Saturday.

MATH

4. Perry has to mail 9 bills. Stamps cost $0.37 each. If Perry has $4.00, how much money will he have left after buying stamps for his bills?
   - ✡ $0.27
   - ✢ $3.33
   - ✣ $0.67
   - ✤ $0.60

5. Steve will turn 10 next July. His sister, who is 3 years younger, also has her birthday in July. How old will Steve's sister be next June?
   - ✡ 6
   - ✢ 7
   - ✣ 8
   - ✤ 9

6. If it takes you 30 minutes to walk 2 miles (3.2 km), how many hours will it take you to walk 10 miles (16 km)?
   - ✡ 2 hours
   - ✢ 3 hours
   - ✣ 2 1/2 hours
   - ✤ 4 hours

SCIENCE

7. Which shape is an ellipse?
   - ✡ Oval
   - ✢ Triangle
   - ✣ Square
   - ✤ Rectangle

8. Spores are cells that allow mosses and ferns to ____.
   - ✡ Grow
   - ✢ Reproduce
   - ✣ Die
   - ✤ Eat

9. How is a dolphin classified?
   - ✡ Mammal
   - ✢ Fish
   - ✣ Amphibian
   - ✤ Shark

GEOGRAPHY

10. In what European city is Buckingham Palace located?
    - ✡ Paris
    - ✢ Seville
    - ✣ London
    - ✤ Moscow

11. In which Ocean is the West Indies located?
    - ✡ Atlantic
    - ✢ Pacific
    - ✣ Indian
    - ✤ Arctic

12. How many kidneys are in a human being?
    - ✡ 1/2
    - ✢ 1
    - ✣ 2
    - ✤ Answer not given

© Learning Resources, Inc.

LESSON 7 QUIZ (Lessons 61-70)

Shade in the correct answer.

LANGUAGE ARTS

1. mrs cheever has become a expert on the southwestern geography of the united states
   - ✡ Mrs. Cheever has become a expert on the Southwestern geography of the United states.
   - ✢ Mrs. Cheever has become an expert on the Southwestern geography of the United States.
   - ✣ Mrs. Cheever has become an expert on the Southwestern Geography of the United States.
   - ✤ Mrs. Cheever has become a expert on the southwestern geography of the United States.

2. ginny said ill clean the chalkboard erasers afterschool today
   - ✡ Ginny said, "I'll clean the chalkboard erasers after school today."
   - ✢ Ginny said I'll clean up the chalkboard erasers afterschool today.
   - ✣ Ginny said, "I'll clean up, the chalkboard erasers, after school today."
   - ✤ Ginny said, "Ill clean up the chalkboard erasers after school today."

3. mr and mrs makoski has driven to florida
   - ✡ Mr. and Mrs. Makoski have driven to florida?
   - ✢ Mr. and Mrs. Makoski driven to Florida.
   - ✣ Mr. and Mrs. Makoski drove to Florida.
   - ✤ Correct as is

MATH

4. It takes Julie 3 minutes and 30 seconds to read one page in her history book. How long will it take her to read a 16-page chapter?
   - ✡ 54 minutes
   - ✢ 55 minutes
   - ✣ 56 minutes
   - ✤ 57 minutes

5. Kevin bought a 25-foot (7.6-m) roll of twine to wrap packages. If he used 19.5 feet (5.9 m). How many inches did he have left over?
   - ✡ 66 inches
   - ✢ 67 inches
   - ✣ 5 1/2 inches
   - ✤ 5 inches

6. Carrie is packing a box of 36 chocolates. If she puts 6 candies in each row, how many rows will she make?
   - ✡ 6
   - ✢ 4
   - ✣ 7
   - ✤ 8

SCIENCE

7. What is a seismograph used to measure?
   - ✡ Wind
   - ✢ Earthquakes
   - ✣ Temperature
   - ✤ Humidity

8. ___ is the process by which a gas turns into a liquid.
   - ✡ Evaporation
   - ✢ Precipitation
   - ✣ Condensation
   - ✤ Burning

9. Where would you see stalagmites and stalactites?
   - ✡ Caves
   - ✢ Trees
   - ✣ Houses
   - ✤ Ponds

GEOGRAPHY

10. In which continent is the country of Somalia located?
    - ✡ South America
    - ✢ Asia
    - ✣ Europe
    - ✤ Africa

11. Is Key West, Florida closer to Havana, Cuba or Miami, Florida?
    - ✡ Havana, Cuba
    - ✢ Miami, Florida

12. What is the capital of Maine?
    - ✡ Augusta
    - ✢ Hartford
    - ✣ Portsmouth
    - ✤ Concord

© Learning Resources, Inc.

LESSON 8 QUIZ (Lessons 71-80)

Shade in the correct answer.

LANGUAGE ARTS

1. jaimie and me was excited about going to walt disney world in orlando florida
   - ✡ Jaimie and I were excited about going to Walt disney World in Orlando, Florida.
   - ✢ Jamie and I were excited about going to Walt Disney world in Orlando, Florida
   - ✣ Jamie and I was excited about going to Walt Disney World in Orlando, Florida?
   - ✤ Jamie and I were excited about going to Walt Disney World in Orlando, Florida.

2. them flowers mrs barry grew was really pretty
   - ✡ The flowers Mrs. Barry grew were really pretty.
   - ✢ The flowers mrs. Barry Grew was really pretty.
   - ✣ Those flowers that Mrs. barry grew were pretty.
   - ✤ Those are the flowers that Mrs. Barry grew, and they are really pretty.

3. me and her gots too go two kindergarten in the fall
   - ✡ Her and I get to go two kindergarten in the fall.
   - ✢ Her and me get to go to kindergarten in the fall
   - ✣ She and I get to go to Kindergarten in the Fall.
   - ✤ She and I get to go to kindergarten in the fall.

SCIENCE

7. Which is an example of a wedge?
   - ✡ nutcracker
   - ✢ knife
   - ✣ hammer
   - ✤ nail

8. Which of the following particles has a positive charge?
   - ✡ Neutron
   - ✢ Nucleus
   - ✣ Electron
   - ✤ Proton

9. What is the main channel that sends blood?
   - ✡ Capillary
   - ✢ Artery
   - ✣ Vein
   - ✤ None of the above

MATH

4. Which is measured from a circle's center?
   - ✡ Circumference
   - ✢ Diameter
   - ✣ Radius
   - ✤ Area

5. What is the remainder when you divide 777 by 30?
   - ✡ 9
   - ✢ 11
   - ✣ 17
   - ✤ 27

6. Round the number 33,675 to the nearest ten thousand.
   - ✡ 30,000
   - ✢ 40,000
   - ✣ 30,700
   - ✤ 33,000

GEOGRAPHY

10. At what degree latitude is the equator located?
    - ✡ 0 degrees longitude
    - ✢ 0 degrees latitude
    - ✣ 50 degrees latitude
    - ✤ 100 degrees latitude

11. Where does a river flow into another body of water?
    - ✡ Delta
    - ✢ Body
    - ✣ Mouth
    - ✤ Source

12. When it is winter in the United States, what season is it in Australia?
    - ✡ Spring
    - ✢ Fall
    - ✣ Winter
    - ✤ Summer

© Learning Resources, Inc.

LESSON 9 QUIZ (Lessons 81-90)

Shade in the correct answer.

LANGUAGE ARTS

1. that hungry little child eated all the green grapes they done had
   - ✡ That hungry little child done eat all the green grapes they had.
   - ✢ That hungry, little child ate all the green grapes they had.
   - ✣ That hungry, little and child ate all the green grapes they have had.
   - ✤ That hungry, little child will eat all the green grapes they have.

2. both girls kittens was black with white paws
   - ✡ Both girls' kittens were black with white paws?
   - ✢ Both girls' kittens was black with white paws.
   - ✣ Both girls' kittens were black and white with paws.
   - ✤ Both girls' kittens were black with white paws.

3. bettys little brother hides from people he don't know
   - ✡ Betty's little brother hids from people he don't know.
   - ✢ Betty's little brother does hide from people he doesn't know.
   - ✣ Betty's little brother hides from people he doesn't know.
   - ✤ Betty's little brother will go hide when there are people he doesn't know.

MATH

4. Give the next two numbers in this pattern: 1, 2, 5, 6, 9, 10,…
   - ✡ 13, 14
   - ✢ 11, 14
   - ✣ 12, 16
   - ✤ 11, 13

5. Multiply $43.31 by 9. What is the product?
   - ✡ 389.79
   - ✢ $380.79
   - ✣ $389.79
   - ✤ $400.00

6. The low temperature for yesterday was 45 degrees less than the high. If the high was 88 degrees, what was the low?
   - ✡ 42 degrees
   - ✢ 44 degrees
   - ✣ 45 degrees
   - ✤ 43 degrees

SCIENCE

7. Earth will rotate ___ degrees in 24 hours.
   - ✡ 90 degrees
   - ✢ 180 degrees
   - ✣ 270 degrees
   - ✤ 360 degrees

8. Where are the smallest bones in your body located?
   - ✡ Nose
   - ✢ Ear
   - ✣ Toe
   - ✤ Finger

9. An owl is a mammal. True or false?
   - ✡ True
   - ✢ False

GEOGRAPHY

10. Elevation refers to the ___ of a mountain.
    - ✡ Feet
    - ✢ Width
    - ✣ Height
    - ✤ Length

11. Which state is not part of the Midwest?
    - ✡ Illinois
    - ✢ North Dakota
    - ✣ Kansas
    - ✤ Louisiana

12. Which mountains divide Russia?
    - ✡ Himalayas
    - ✢ Alps
    - ✣ Urals
    - ✤ Appalachians

© Learning Resources, Inc.

LESSON 10 QUIZ (Lessons 91-100)

Shade in the correct answer.

LANGUAGE ARTS

1. bob dave and janet was having fun at there first guitar lesson
   - ✡ Bob, Dave, and Janet were having fun at their first guitar lesson.
   - ✢ Were Bob, Dave, and Janet having fun at their first guitar lesson?
   - ✣ Bob Dave, and Janet was having fun at their first guitar lesson.
   - ✤ Bob, Dave, and Janet were having fun at there first guitar lessons.

2. mrs white asked when is they taking the team picture at 130 or 230
   - ✡ Mrs. white asked when are they taking the team picture, at 1:30 or 2:30?
   - ✢ Mrs. White asked, "when are they taking the team picture at 1:30 or 2:30?
   - ✣ Mrs. White asked, "When are they taking the team picture, at 1:30 or 2:30?"
   - ✤ Mrs. White asked, "when are they taking the team picture, at 1:30 or 2:30?"

3. brittneys sister don't loke the dark so mom buyed her a nightlight
   - ✡ Brittneys sister don't like the dark, so mom bought her a nightlight.
   - ✢ Brittney's sister doesn't like the dark, so mom bought her a nightlight?
   - ✣ Brittney's sister doesn't like the dark, so Mom bought her a nightlight.
   - ✤ Brittneys' sister doesn't like the dark, so Mom bought her a nightlight.

MATH

4. What is the name of the line segment that bisects a circle?
   - ✡ Radius
   - ✢ Circumference
   - ✣ Diameter
   - ✤ Circle

5. Which of the following is a prime number?
   - ✡ 8
   - ✢ 9
   - ✣ 10
   - ✤ 11

6. What is the sum of 7 x 6 and 14 x 3?
   - ✡ 82
   - ✢ 84
   - ✣ 42
   - ✤ 86

SCIENCE

7. If a baby has 1 X and 1 Y chromosome, what is the sex of the baby?
   - ✡ Boy
   - ✢ Girl

8. Where is plasma found?
   - ✡ Blood
   - ✢ Liquid
   - ✣ Solid
   - ✤ Gas

9. What is the green material in plants that draws energy from the sun?
   - ✡ Leaves
   - ✢ Photosynthesis
   - ✣ Chlorophyll
   - ✤ Stem

GEOGRAPHY

10. What continent is located north of South America?
    - ✡ North America
    - ✢ Europe
    - ✣ Africa
    - ✤ Asia

11. Which country is not in Central America?
    - ✡ Costa Rica
    - ✢ Colombia
    - ✣ Nicaragua
    - ✤ Belize

12. What is the name of the mountain range that passes through Colorado?
    - ✡ Appalachian Mountains
    - ✢ Rocky Mountains
    - ✣ Blue Mountains
    - ✤ Bear Mountains

© Learning Resources, Inc.

LESSON 11 QUIZ (Lessons 101-110)

Shade in the correct answer.

LANGUAGE ARTS

1. during the winter in toronto its below zero most days
   - ✡ During the winter in Toronto, it's below zero most days.
   - ✢ During the Winter in Toronto, its below zero most days.
   - ✣ During the winter, in Toronto it's below zero most days.
   - ✤ During the winter in Toronto it's below zero most days.

2. the prairie creek school band were the best in the competition
   - ✡ The prairie creek school band was the best in the competition.
   - ✢ The Prairie Creek School Band was the best in the competition.
   - ✣ The Prairie Creek school band was the best in the competition.
   - ✤ The Prairie Creek School band were the best in the competition.

3. The guinea pigs eyes closed as mom and me petted theyre fur gently
   - ✡ The guinea pigs eyes closed as mom and me petted their fur gently.
   - ✢ The guinea pigs eyes closed as Mom and I petted their fur gently.
   - ✣ The guinea pigs' eyes closed as Mom and I pet their fur gently.
   - ✤ The guinea pigs' eyes closed as Mom and I petted their fur gently.

MATH

4. Of the 32 people at the party, .75 of them were children and the rest were adults. How many adults were at the party?
   - ✡ 4
   - ✢ 24
   - ✣ 8
   - ✤ 10

5. What do you subtract from 3/4 to leave a difference of 1/4? Be sure to reduce.
   - ✡ 1/4
   - ✢ 3/4
   - ✣ 1/2
   - ✤ 1

6. Which number is not a multiple of 5 between the numbers 21 and 53?
   - ✡ 25
   - ✢ 31
   - ✣ 35
   - ✤ 45

SCIENCE

7. What color reflects the most sunlight?
   - ✡ Black
   - ✢ White
   - ✣ Blue
   - ✤ Red

8. Which do not grow from seeds?
   - ✡ Apples
   - ✢ Tomatoes
   - ✣ Beans
   - ✤ Mushrooms

9. Does lightning cause thunder or does thunder cause lightning?
   - ✡ Lightning causes thunder
   - ✢ Thunder causes lightning

GEOGRAPHY

10. What is the only U.S. city that is not located in a state?
    - ✡ Chicago
    - ✢ Miami
    - ✣ San Francisco
    - ✤ Washington, D.C.

11. Which has no land underneath it?
    - ✡ The South Pole
    - ✢ The North Pole

12. Where is there more land?
    - ✡ The Eastern Hemisphere
    - ✢ The Western Hemisphere

© Learning Resources, Inc.

LESSON 12 QUIZ (Lessons 111-120)

Shade in the correct answer.

LANGUAGE ARTS

1. was you their when we sung america the beautiful during the school assembly
   - ✡ Were you there when we sang "America the Beautiful" during the school assembly.
   - ✢ Was you there when we sang "America the Beautiful" during the school assembly.
   - ✣ Were you there when we sang America the Beautiful during the school assembly?
   - ✤ Were you there when we sang "America the Beautiful" during the school assembly?

2. mr wells the school librarian moved them bookshelves all day buy hisself one day
   - ✡ Mr. Wells, the school librarian, moved the bookshelves all by himself one day.
   - ✢ Mr. Wells the school librarian, moved the bookshelves all by he one day.
   - ✣ Mr. Wells the school librarian moved the book shelves all by himself one day.
   - ✤ Mr. Wells, the school librarian moved the bookshelves all by himself one day.

3. montreal canada is a exciting place for familys to visit
   - ✡ Montreal, canada is an exciting place for familys to visit
   - ✢ Montreal, Canada is an exciting place for Families to visit.
   - ✣ Montreal, Canada is an exciting place for families to visit.
   - ✤ Correct as is.

MATH

4. Which of the following has two pairs of parallel sides?
   - ✡ Triangle
   - ✢ Parallelogram
   - ✣ Trapezoid
   - ✤ Circle

5. The price of bananas is 8 for $2.00. What is the ratio of bananas to dollars?
   - ✡ 8:2 or 4:1
   - ✢ 8:5
   - ✣ 8:4 or 4:2
   - ✤ 2:8

6. If 6 times 17 equals 102, what is 102 divided by 6?
   - ✡ 102
   - ✢ 6
   - ✣ 17
   - ✤ 18

SCIENCE

7. How is a spider classified?
   - ✡ Insect
   - ✢ Arachnid
   - ✣ Amphibian
   - ✤ Reptile

8. What part of the body is affected when someone has tuberculosis?
   - ✡ Heart
   - ✢ Kidneys
   - ✣ Lungs
   - ✤ Brain

9. What is your body's largest organ?
   - ✡ Skin
   - ✢ Heart
   - ✣ Brain
   - ✤ Stomach

GEOGRAPHY

10. What is the only continent located entirely in the Northern and Western Hemispheres?
    - ✡ Asia
    - ✢ Africa
    - ✣ North America
    - ✤ South America

11. What large river passes through the Grand Canyon?
    - ✡ Colorado River
    - ✢ Mississippi River
    - ✣ Yellow River
    - ✤ Missouri River

12. Which country does not border Mexico?
    - ✡ United States
    - ✢ Guatemala
    - ✣ Belize
    - ✤ Brazil

© Learning Resources, Inc.

ANSWER KEY

LESSON 1 QUIZ, PAGE 124

1. ✡
2. ✢
3. ✣
4. ✣
5. ✢
6. ✣
7. ✣
8. ✢
9. ✣
10. ✡
11. ✣
12. ✡

LESSON 2 QUIZ, PAGE 125

1. ✡
2. ✣
3. ✣
4. ✡
5. ✤
6. ✤
7. ✣
8. ✣
9. ✣
10. ✢
11. ✣
12. ✡

LESSON 3 QUIZ, PAGE 126

1. ✤
2. ✡
3. ✢
4. ✣
5. ✡
6. ✤
7. ✣
8. ✣
9. ✡
10. ✤
11. ✣
12. ✡

LESSON 4 QUIZ, PAGE 127

1. ✤
2. ✣
3. ✢
4. ✢
5. ✣
6. ✡
7. ✢
8. ✡
9. ✢
10. ✤
11. ✤
12. ✢

LESSON 5 QUIZ, PAGE 128

1. ✡
2. ✢
3. ✤
4. ✤
5. ✡
6. ✢
7. ✤
8. ✢
9. ✢
10. ✣
11. ✣
12. ✣

LESSON 6 QUIZ, PAGE 129

1. ✡
2. ✤
3. ✣
4. ✣
5. ✡
6. ✣
7. ✡
8. ✢
9. ✡
10. ✣
11. ✡
12. ✣

LESSON 7 QUIZ, PAGE 130

1. ✢
2. ✡
3. ✣
4. ✣
5. ✡
6. ✡
7. ✢
8. ✣
9. ✡
10. ✤
11. ✡
12. ✡

LESSON 8 QUIZ, PAGE 131

1. ✤
2. ✡
3. ✤
4. ✣
5. ✤
6. ✡
7. ✡
8. ✤
9. ✢
10. ✢
11. ✣
12. ✤

LESSON 9 QUIZ, PAGE 132

1. ✢
2. ✤
3. ✣
4. ✡
5. ✣
6. ✤
7. ✤
8. ✢
9. ✢
10. ✣
11. ✤
12. ✣

LESSON 10 QUIZ, PAGE 133

1. ✡
2. ✣
3. ✣
4. ✣
5. ✤
6. ✢
7. ✡
8. ✡
9. ✣
10. ✡
11. ✢
12. ✢

LESSON 11 QUIZ, PAGE 134

1. ✡
2. ✢
3. ✣
4. ✣
5. ✣
6. ✢
7. ✢
8. ✤
9. ✡
10. ✤
11. ✢
12. ✡

LESSON 12 QUIZ, PAGE 135

1. ✤
2. ✡
3. ✣
4. ✢
5. ✡
6. ✣
7. ✢
8. ✣
9. ✡
10. ✣
11. ✡
12. ✤

© Learning Resources, Inc.