Our 10 Best First Grade Money Worksheets

Help your child learn all about pennies, nickels, dimes, quarters and dollars with these great first grade money math worksheets.

Table of Contents

Play Dice Coin Counting!
Counting Quarters
Counting Coins: Pennies, Nickels, and Dimes
Counting Coins: Shopping with Quarters
Counting Coins in the Piggy Bank
Count the Coins
Counting Money III
Counting Coins: Present Math II
Counting Pennies
Practice Test: Counting Money

1st Grade

Add Up the Dice! Math

COUNTING COINS

Have a grown-up cut out and put both dice together. Roll the dice, then add up the coins shown.
Use the handy list on this page to write down your answers.

ANSWERS

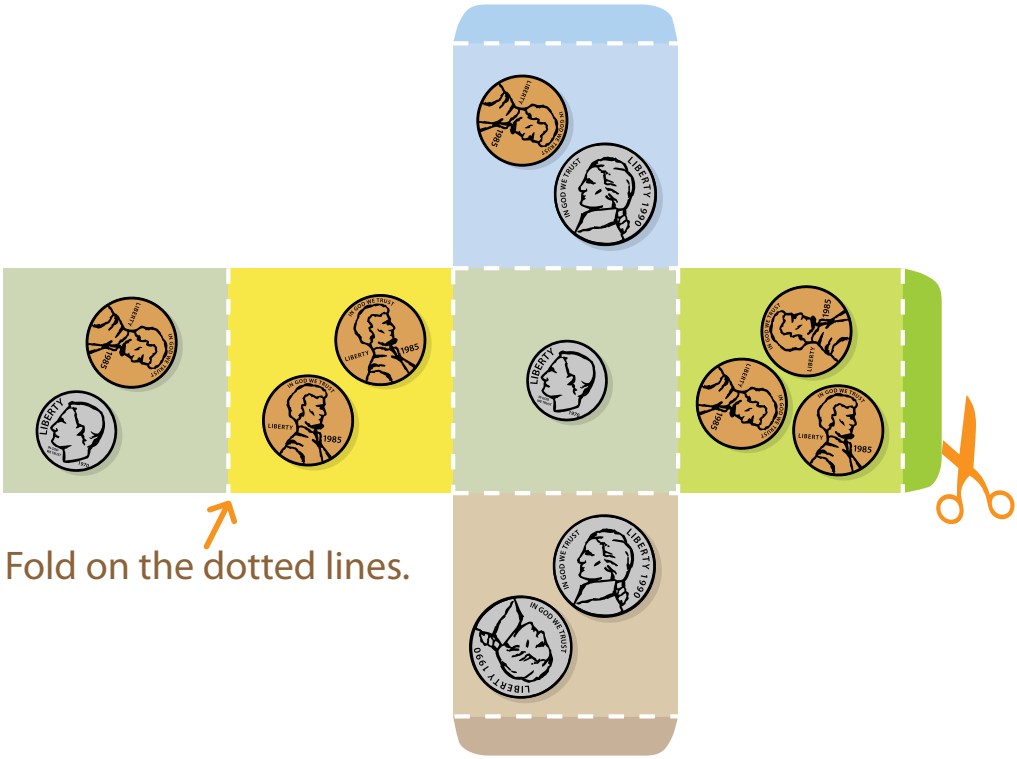

Fold on the dotted lines.

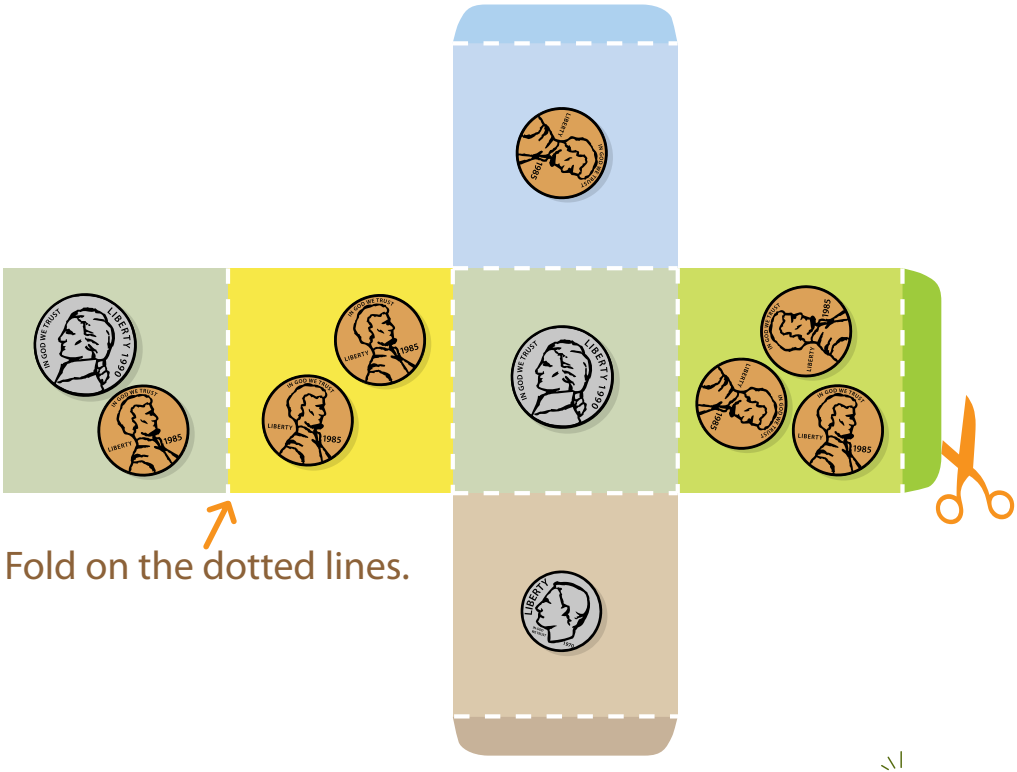

Fold on the dotted lines.

Copyright 2009-2010 Education.com

Created by : education.com
www.education.com/worksheets

Quarters and Cents

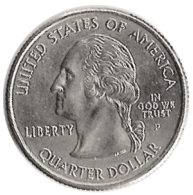

1 QUARTER is the same as **25 CENTs.**

25¢

Count the **QUARTERS** and write the number of **CENTS** on each line.

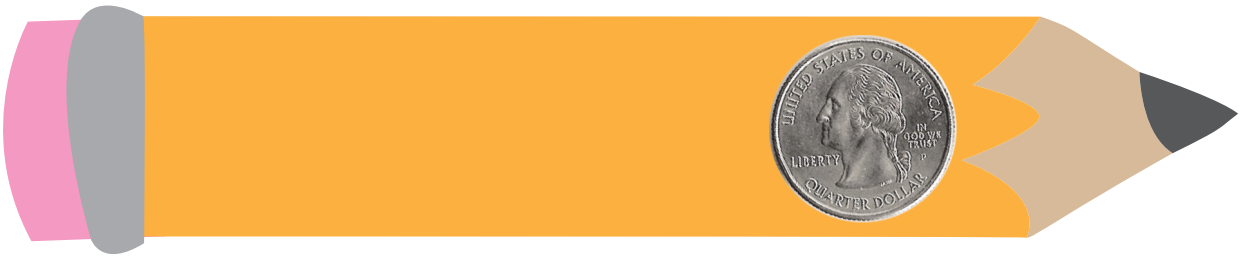

_____ ¢

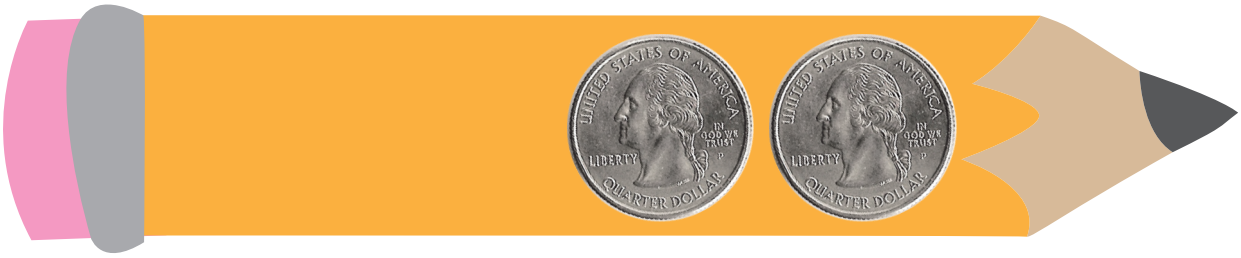

_____ ¢

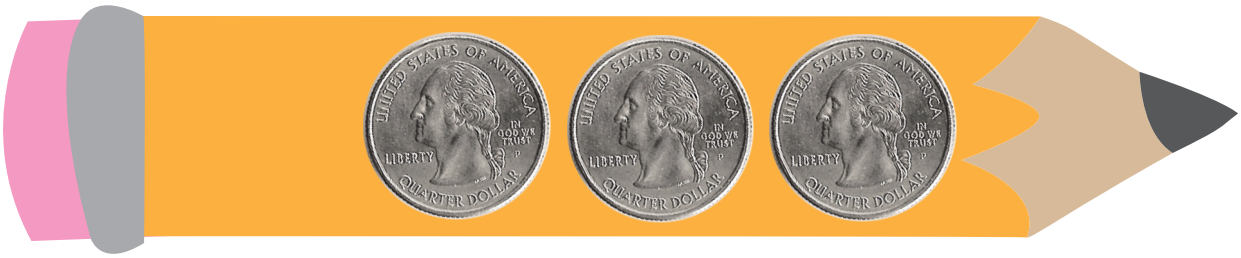

_____ ¢

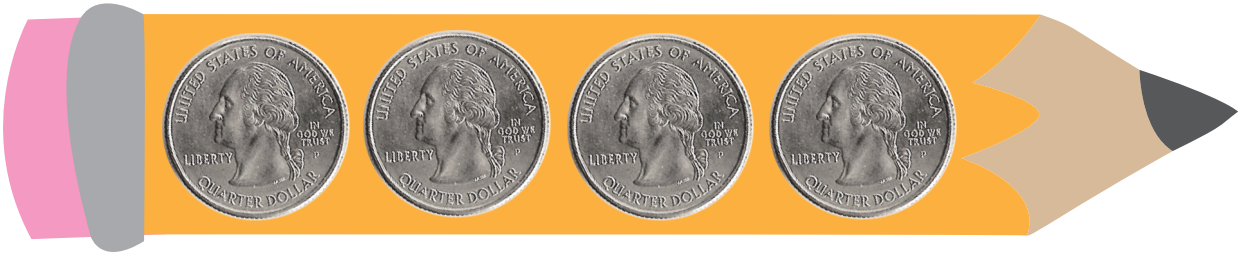

Count the **QUARTERS** and write the number of **DOLLARS** on the line.

$ _____

Copyright 2008-2009 Education.com

Created by : education.com
www.education.com/worksheets

1st Grade Counting Coins

Write the correct amount of money in the space.

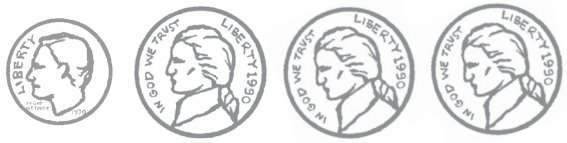

=

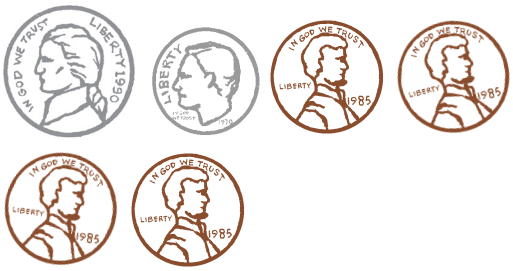

=

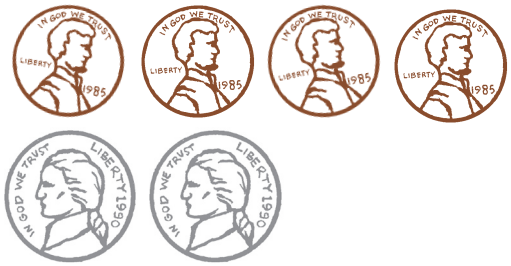

=

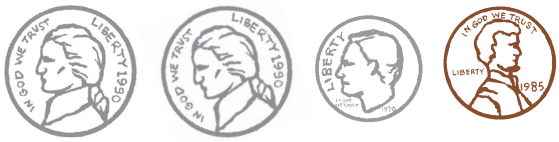

=

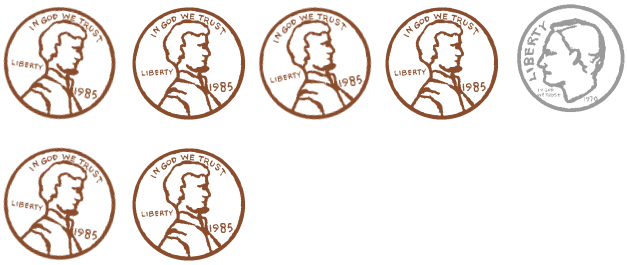

=

Copyright 2009-2010 Education.com

Created by : education.com
www.education.com/worksheets

Shopping with Quarters

How many quarters do you need to buy each piece of candy?
Cut out the quarters and glue the correct amount next to the candy.

50¢

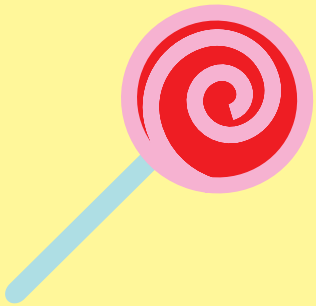

$1

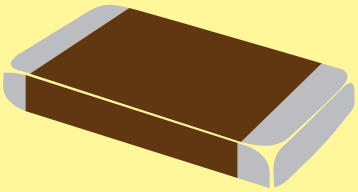

25¢

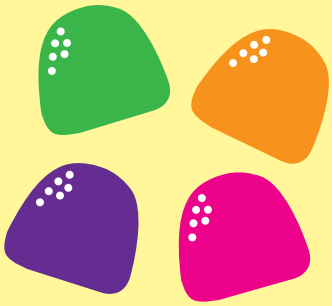

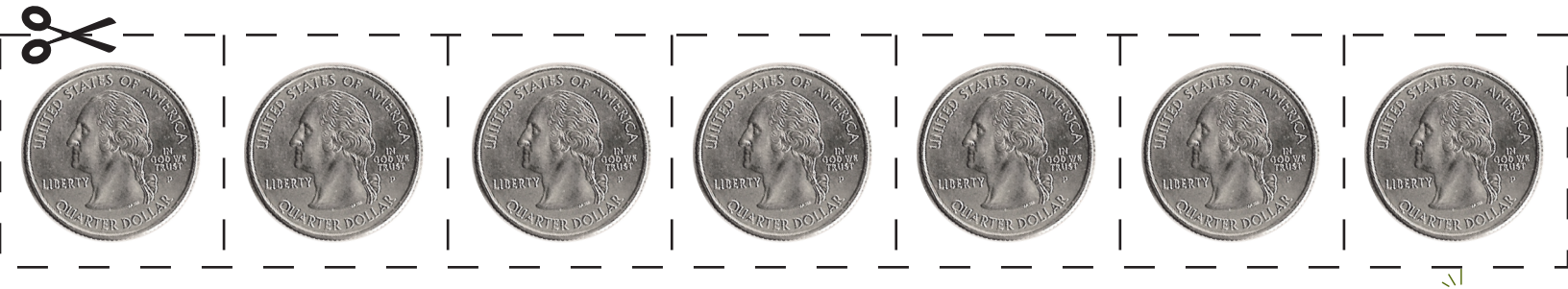

Copyright 2008-2009 Education.com

Created by : education.com
www.education.com/worksheets

Counting Coins

Add the value of the coins in each piggy bank.
Write the total amount below each pig.

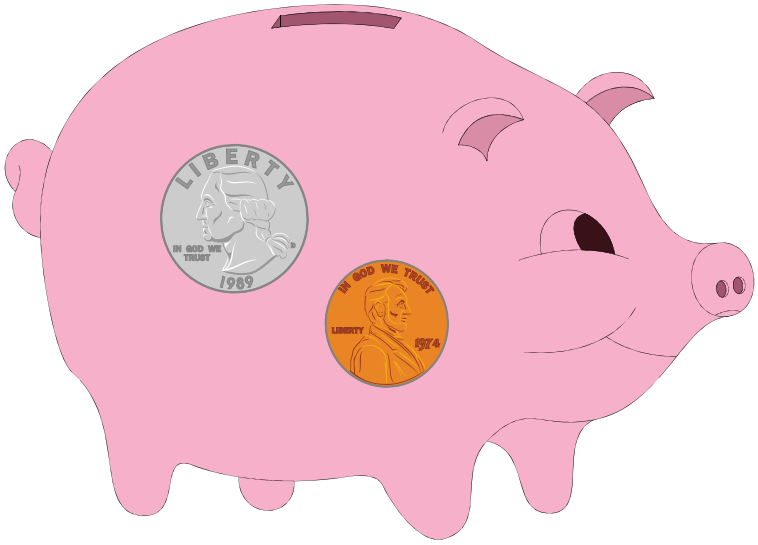

_____ ¢

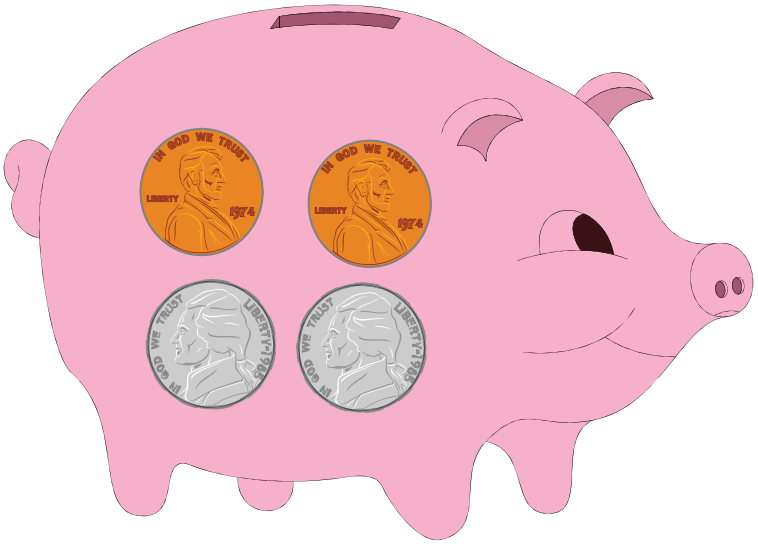

_____ ¢

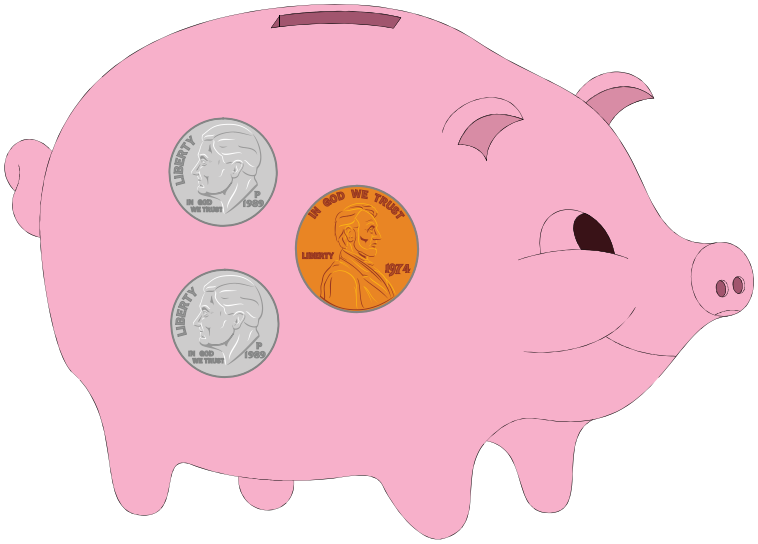

_____ ¢

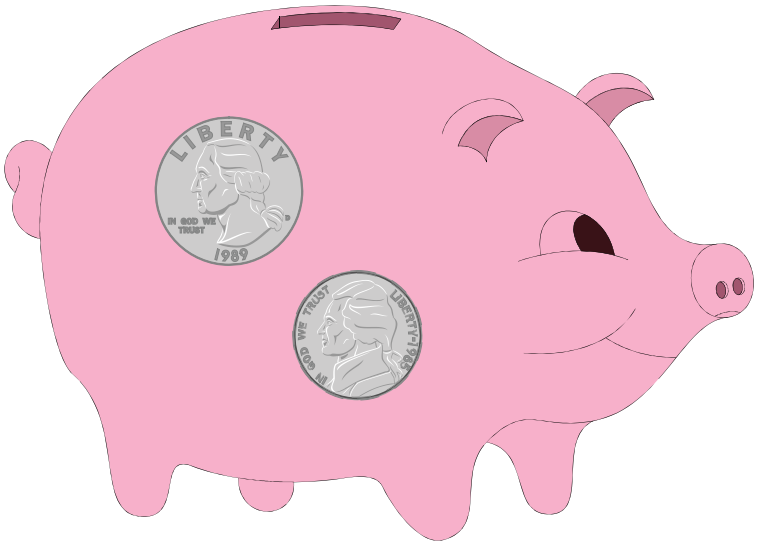

_____ ¢

Copyright 2008-2009 Education.com

Created by : education.com
www.education.com/worksheets

Counting Coins

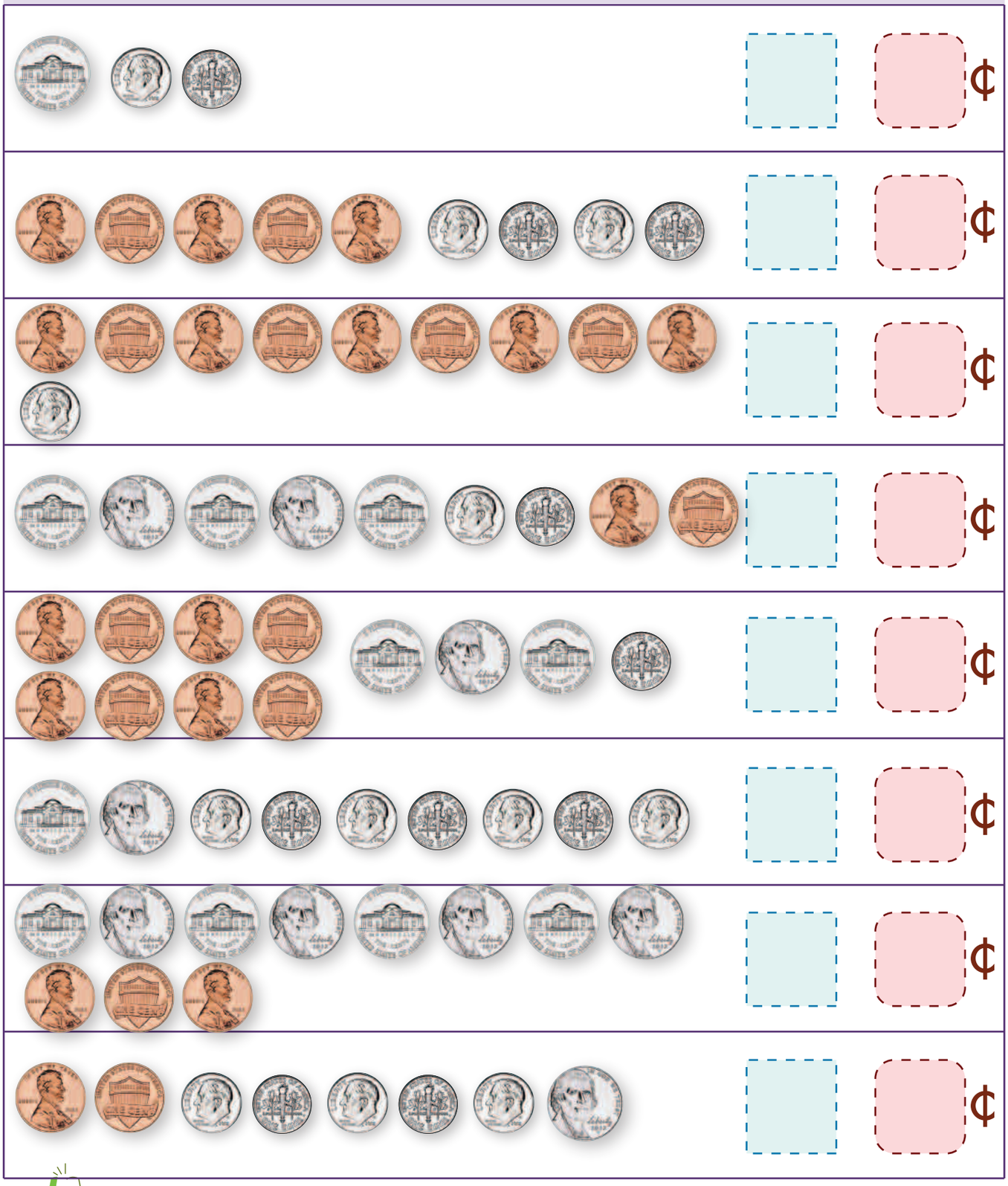

How many coins are in each row? Write the answer in the blue box.
Add the coins up and write the total amount in the pink box.

education.com Copyright © 2013-2014 by Education.com

Counting Money

Cut out the coins and glue them
to equal the amount shown.

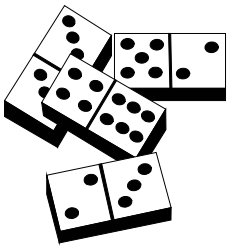

11 ¢

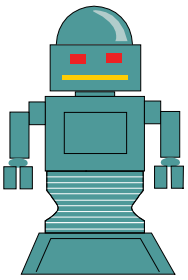

30¢

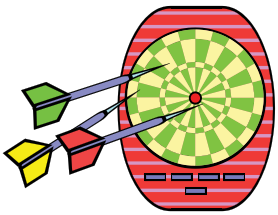

75 ¢

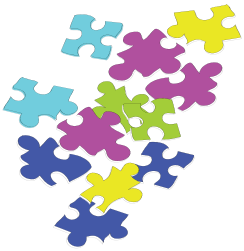

26¢

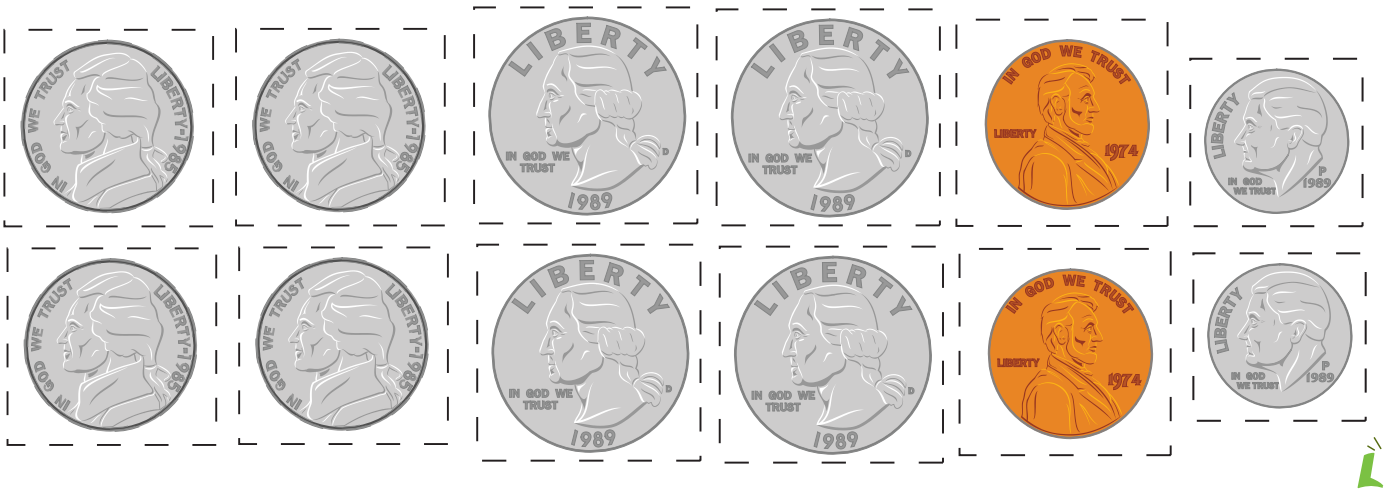

Copyright 2008-2009 Education.com

Created by : education.com
www.education.com/worksheets

1st Grade

Present Math

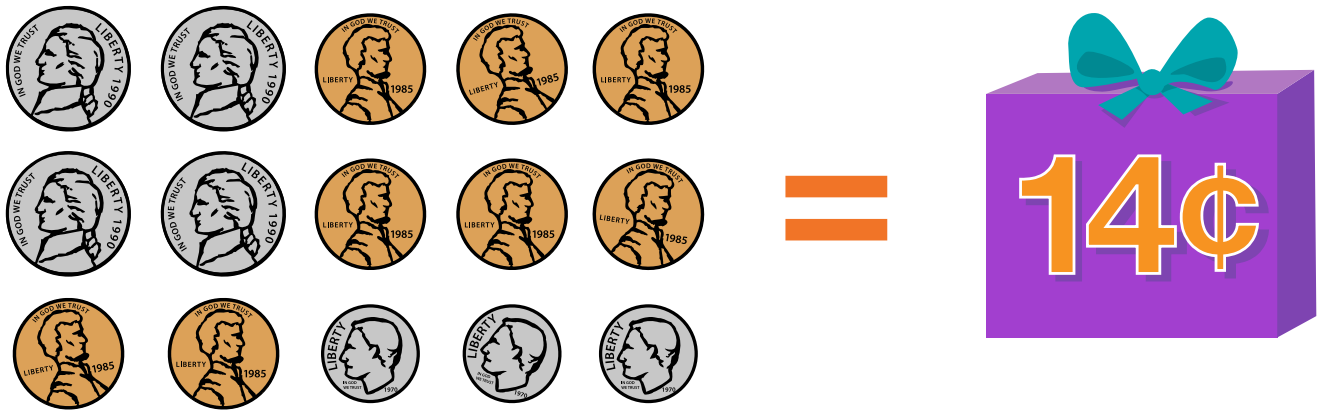

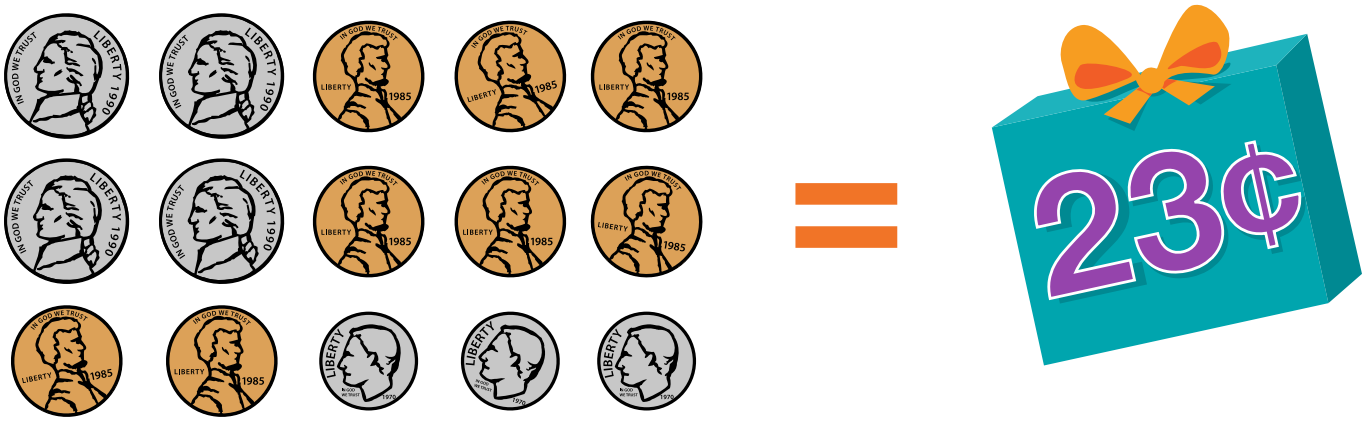

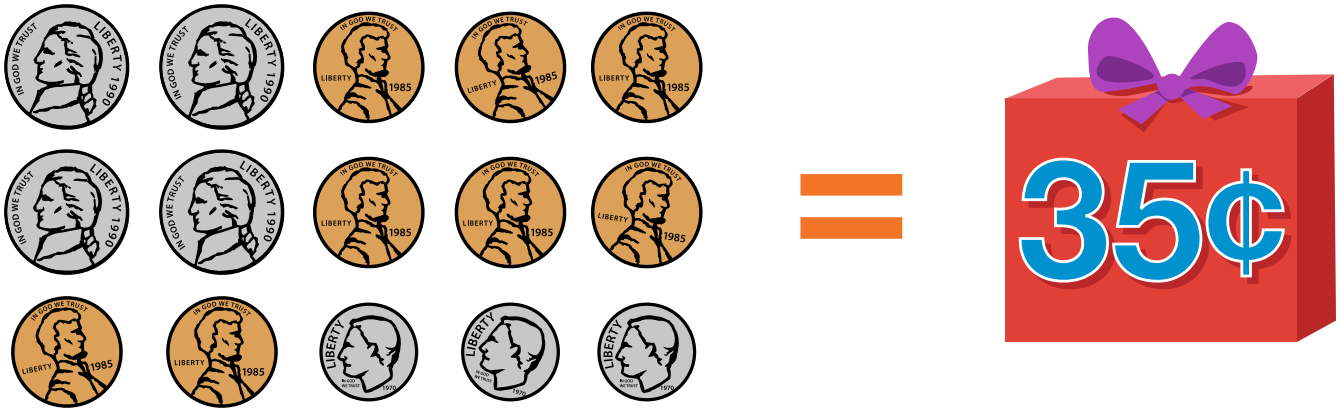

COUNTING COINS

Circle the coins you need to equal the number on the present.

Copyright 2009-2010 Education.com

Created by : education.com
www.education.com/worksheets

Pennies and Cents

1 PENNY is the same as **1 CENT.**

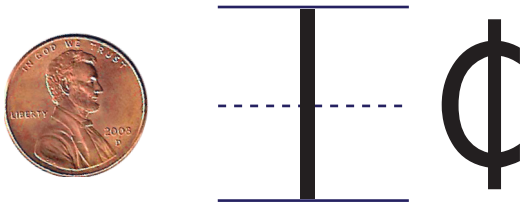

Count the **PENNIES** and write the number of **CENTS** on each line.

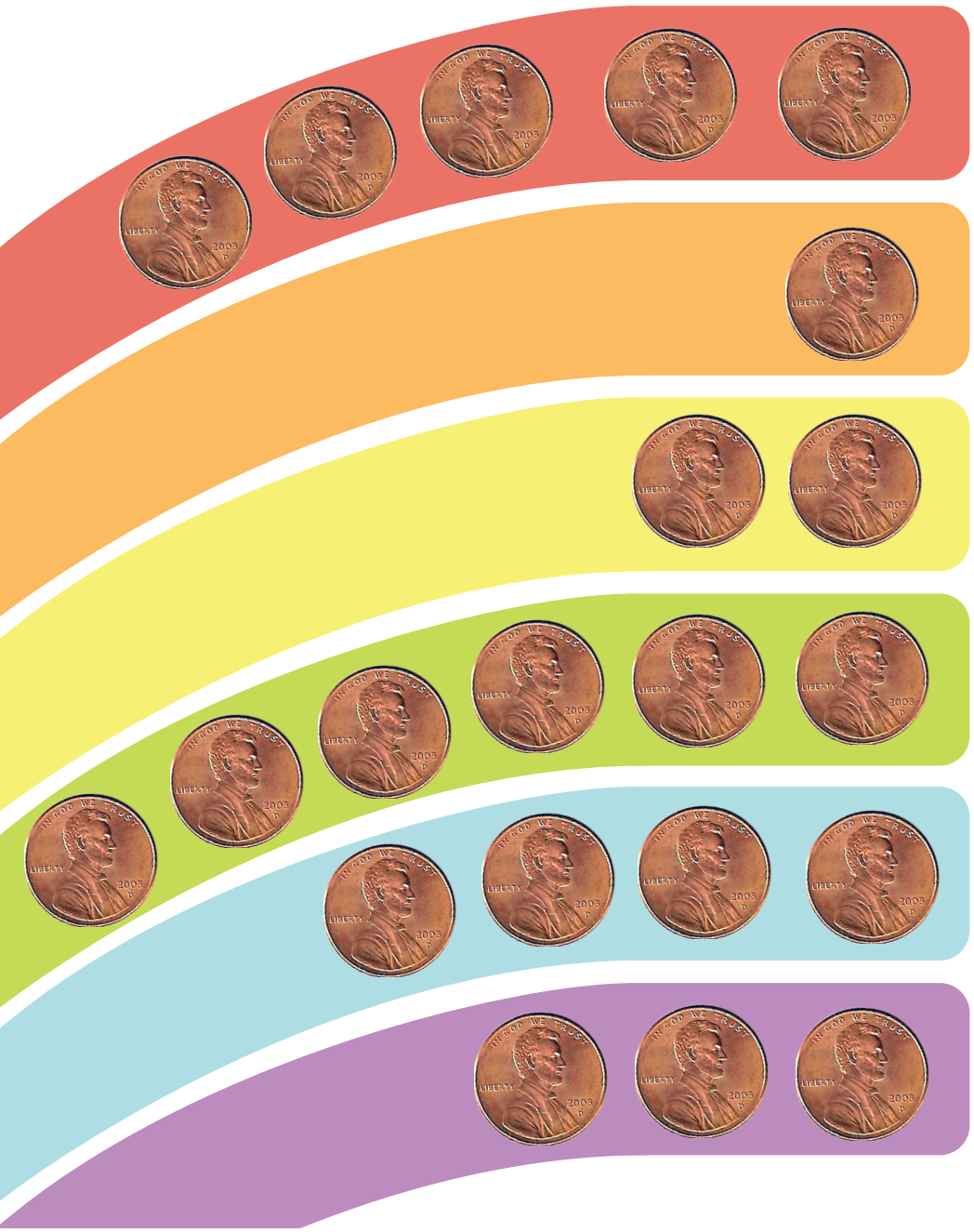

_____ ¢

_____ ¢

_____ ¢

_____ ¢

_____ ¢

_____ ¢

Copyright 2008-2009 Education.com

Created by : education.com
www.education.com/worksheets

Counting Money

Circle the correct answer.

1. 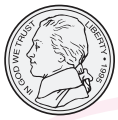

1¢
5¢
10¢

2. 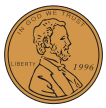

1¢
5¢
10¢

3. 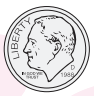

1¢
5¢
10¢

4. 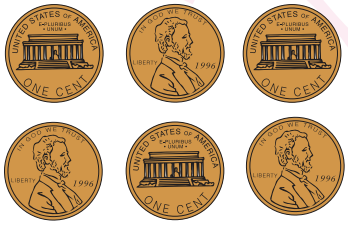

5¢
6¢
7¢

5. 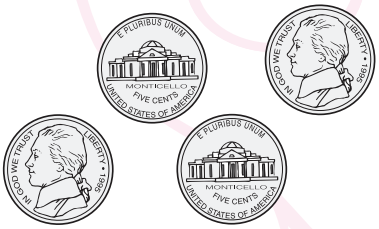

10¢
15¢
20¢

6. 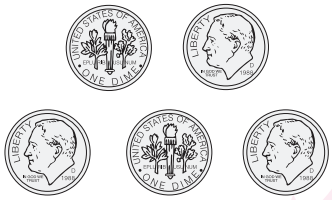

60¢
50¢
40¢

7. 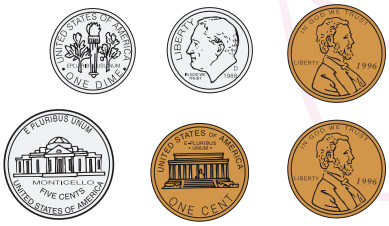

6¢
27¢
28¢

8. 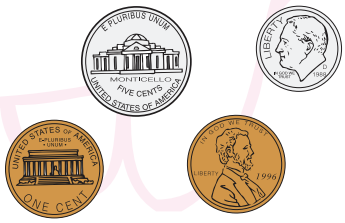

12¢
17¢
20¢

9. Jenny has 45¢. The chocolate bar she wants to buy is 85¢. How much more money does Jenny need?

30¢
35¢
40¢

10. Christopher has 50¢.
Wendy has 45¢.
How much money do they have altogether?

85¢
95¢
99¢

education.com Copyright © 2013-2014 by Education.com

Answer Sheets

Our 10 Best First Grade Money Worksheets

Practice Test: Counting Money

ANSWERS

Counting Money

Circle the correct answer.

1. 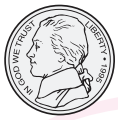

1¢
5¢
10¢

2. 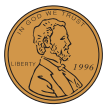

1¢
5¢
10¢

3. 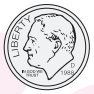

1¢
5¢
10¢

4. 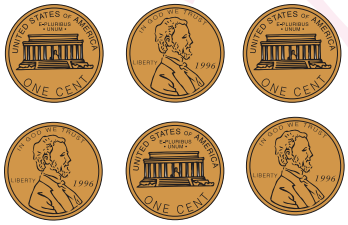

5¢
6¢
7¢

5. 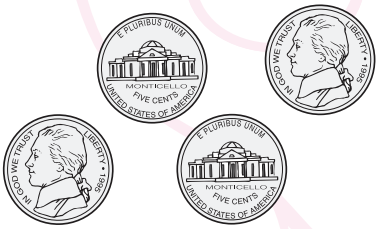

10¢
15¢
20¢

6. 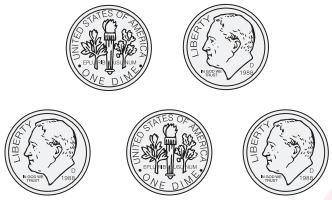

60¢
50¢
40¢

7. 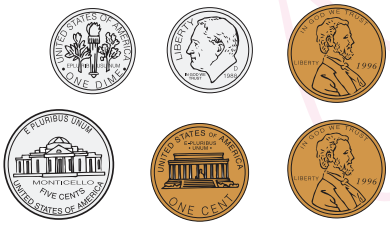

6¢
27¢
28¢

8. 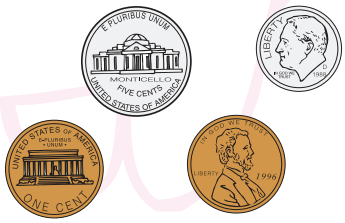

12¢
17¢
20¢

9. Jenny has 45¢. The chocolate bar she wants to buy is 85¢. How much more money does Jenny need?

30¢
35¢
40¢

10. Christopher has 50¢.
Wendy has 45¢.
How much money do they have altogether?

85¢
95¢
99¢

© 2007 - 2019 Education.com