Decimal Practice

4th Grade

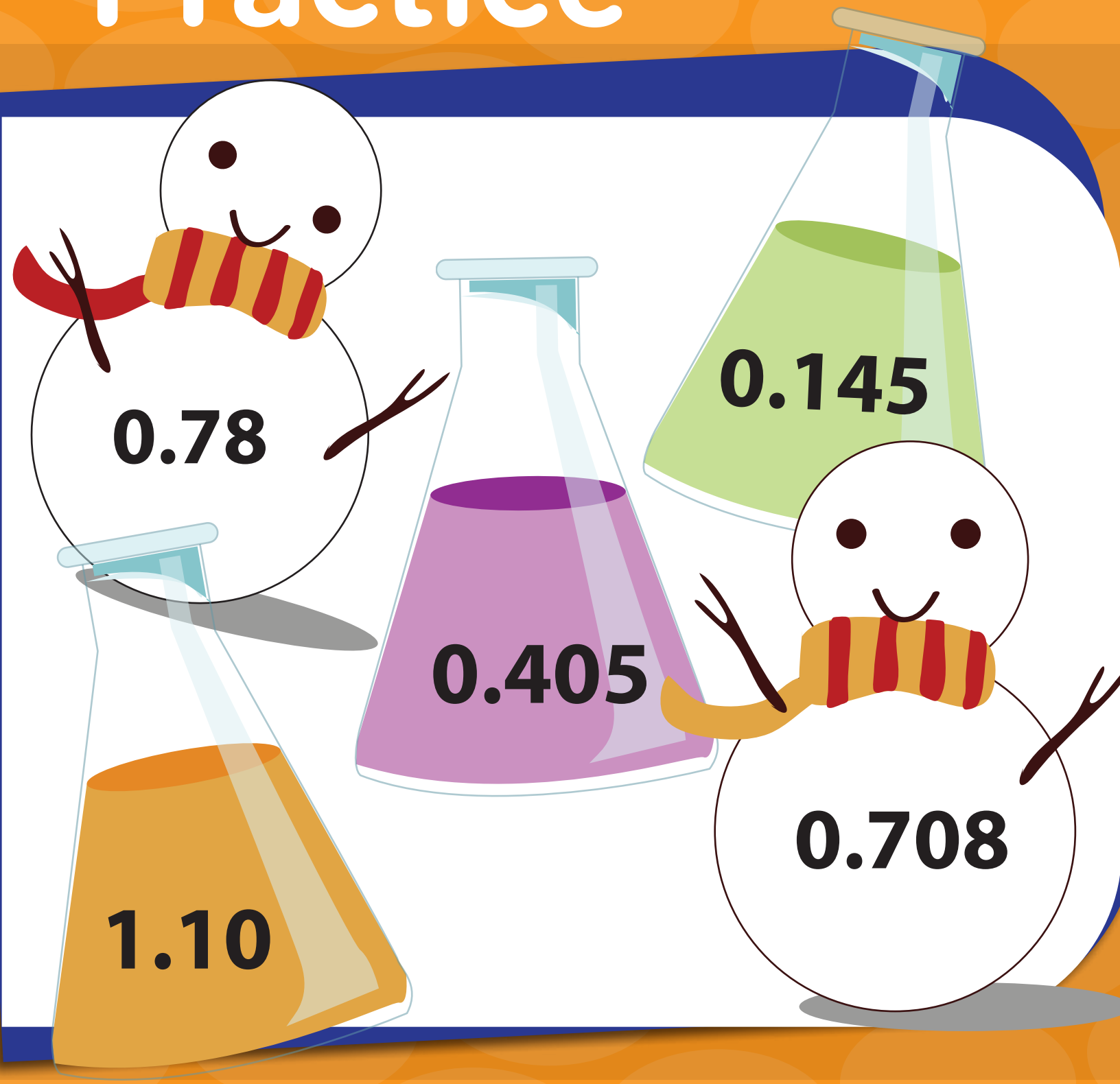

education.com

Table of Contents

Decimal Practice

Rounding and Place Values #1 *
Rounding and Place Values #2 *
Rounding and Place Values #3 *
Beaker Puzzle: Practice Ordering Decimals *
Snowman Puzzle: Practice Ordering Decimals *
Book Puzzle: Practice Ordering Decimals *
Envelope Puzzle: Practice Ordering Decimals *
Soup Can Puzzle: Practice Ordering Decimals *
Flower Puzzle: Practice Ordering Decimals *
Nuts and Bolts: Practice Ordering Decimals *
Conversation: Practice Ordering Decimals *
Marker Puzzle: Practice Ordering Decimals *
Paw Prints Puzzle: Practice Ordering Decimals *
Acorn Puzzle: Practice Ordering Decimals *
Sheep Math *
Mushroom Math *
Addition with Decimals *
Addition with Decimals #1 *
Addition with Decimals #2 *
Addition with Decimals #3 *
Subtraction with Decimals #1 *
Subtraction with Decimals #2 *
Subtraction with Decimals #3 *

Certificate of Completion
Answer Sheets

** Has an Answer Sheet*

Want more workbooks? Join Education.com Plus to save time and money.
http://www.education.com/education-plus/

Copyright © 2012 Education.com. All Rights Reserved

MATH DECIMALS

Skill Practice 1

Rounding and place values

- For the decimals given, write out the name of the number's last place value.

4.253 thousandths	12.02	95.408
0.021	10.5	8.506
8.52	9.321	50.2
89.8	4,512.3	88.22

- For the decimals given, round off each number to the place value listed above its row. In the last row, round off to the underlined place value.

Tenths

8.231 8.2	4`5.128	0.981	2.012	16.061

Hundredths

8.2561 8.26	66.2135	0.8646	7.9843	52.1143

Thousandths

0.8643 0.864	6.5127	0.2155	7.4541	1.8950

Mixed

45.1952 45.20	0.2315	81.0053	90.550	0.0186

Copyright 2010-2011 Education.com

MATH DECIMALS

Skill Practice 2

Rounding and place values

- For the decimals given, write out the name of the number's last place value.

92.81 hundredths	440.251	7.6
96.5	32.59	0.483
70.25	3.200	5.28
840.6	22.341	4.8

- For the decimals given, round off each number to the place value listed above its row. In the last row, round off to the underlined place value.

Tenths

2.953 3.0	6.508	1.455	21.025	8.647

Hundredths

7.1506 7.15	18.0461	6.4548	0.5217	82.6920

Thousandths

51.1593 1.030	4.3544	9.6745	17.3708	5.2667

Mixed

7.8813 24.5	0.1598	12.5135	25.9126	7.4931

Copyright 2010-2011 Education.com

MATH DECIMALS

Skill Practice 3

Rounding and place values

- For the decimals given, write out the name of the number's last place value.

90.3 tenths	1.57	8.6
19.521	325.40	20.050
34.8	18.629	4.51
99.016	16.52	7.1

- For the decimals given, round off each number to the place value listed above its row. In the last row, round off to the underlined place value.

Tenths

5.291 5.3	51.0526	4.832	65.247	1.366

Hundredths

8.2952 7.15	21.5061	84.9315	14.6147	8.4473

Thousandths

52.3615 52.362	0.2381	12.4534	9.0267	9.4125

Mixed

11.24<u>5</u>3 11.245	25.<u>8</u>963	94.41<u>3</u>5	6.3<u>5</u>19	5.<u>7</u>082

Copyright 2010-2011 Education.com

4th Grade

Beaker Puzzle: Practice Ordering Decimals

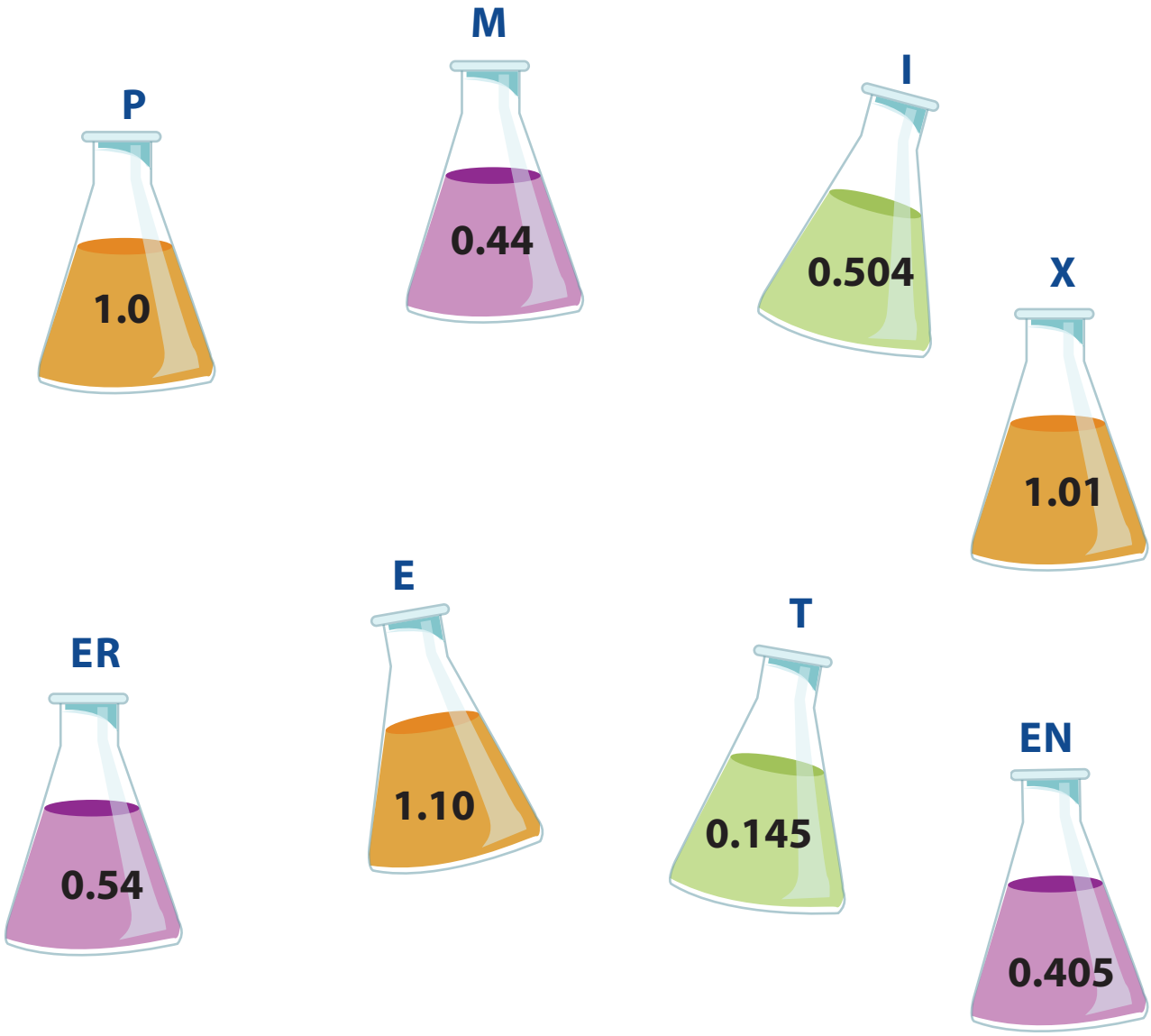

Order the decimal numbers on the beakers from largest to smallest, then use the letters to answer the question below.

What do scientists do?

_____

education.com Copyright © 2010-2011 by Education.com

4th Grade

Snowman Puzzle: Practice Ordering Decimals

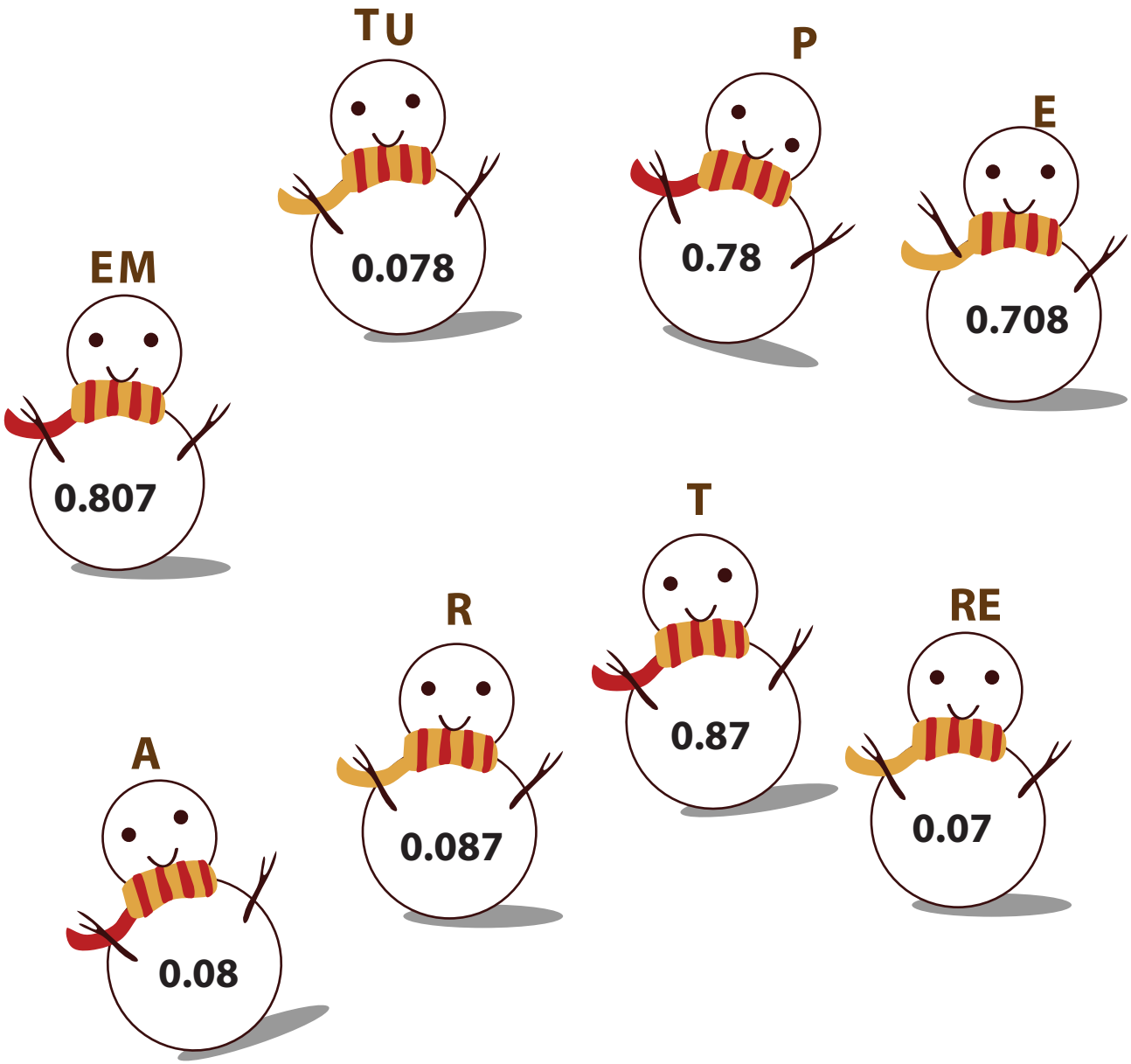

Order the decimal numbers on the snowmen from largest to smallest, then use the letters to answer the question below.

What is very important for snowmen?

_____

education.com Copyright © 2010-2011 by Education.com

4th Grade

Book Puzzle: Practice Ordering Decimals

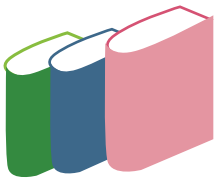

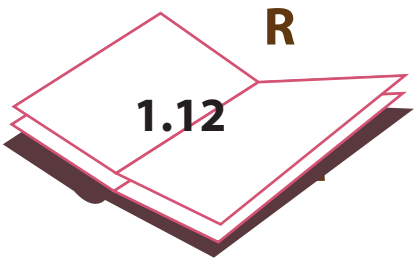

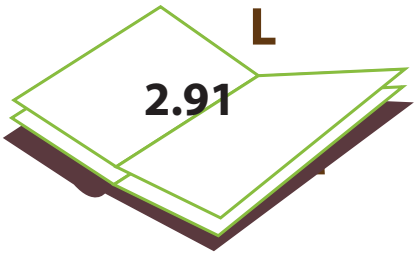

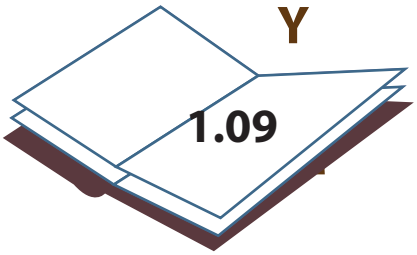

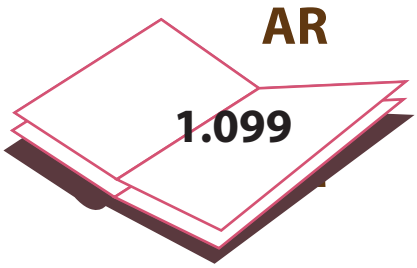

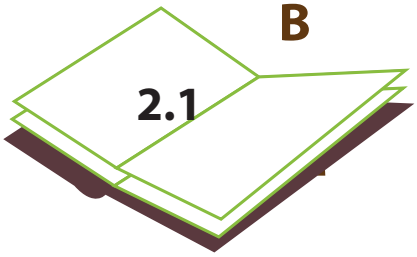

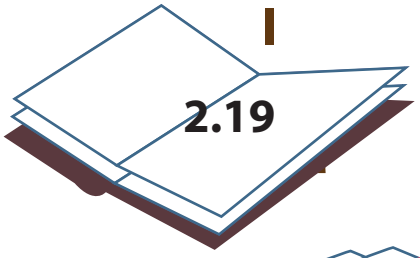

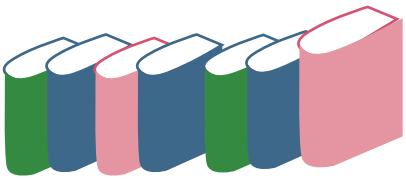

Order the decimal numbers on the books from largest to smallest, then use the letters to answer the question below.

What is the place that houses books?

_____

education.com Copyright © 2010-2011 by Education.com

4th Grade

Envelope Puzzle: Practice Ordering Decimals

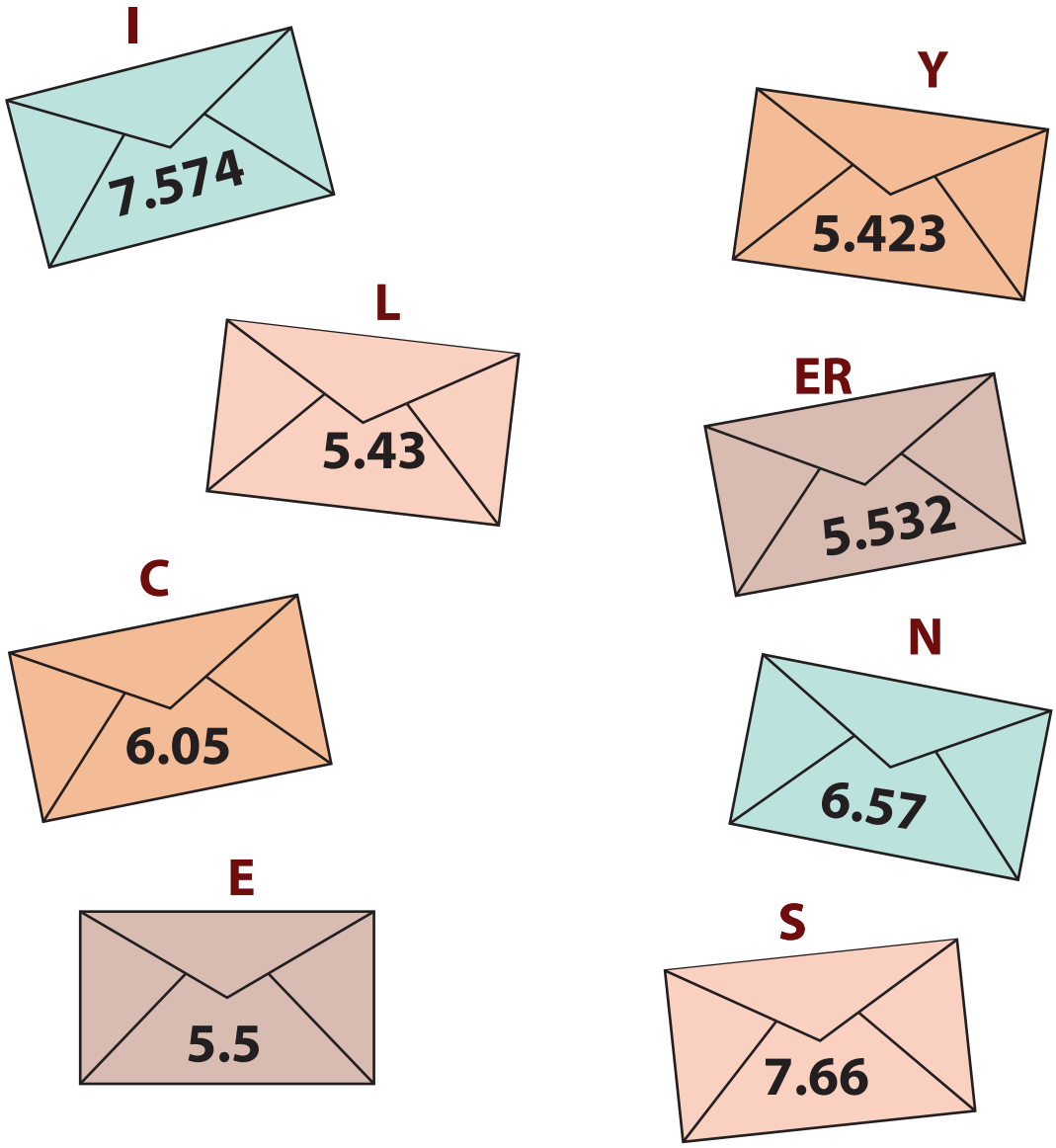

Order the decimal numbers on the envelopes from largest to smallest, then use the letters to answer the question below.

What word do you use to end a letter?

_____

education.com Copyright © 2010-2011 by Education.com

4th Grade

Soup Can Puzzle: Practice Ordering Decimals

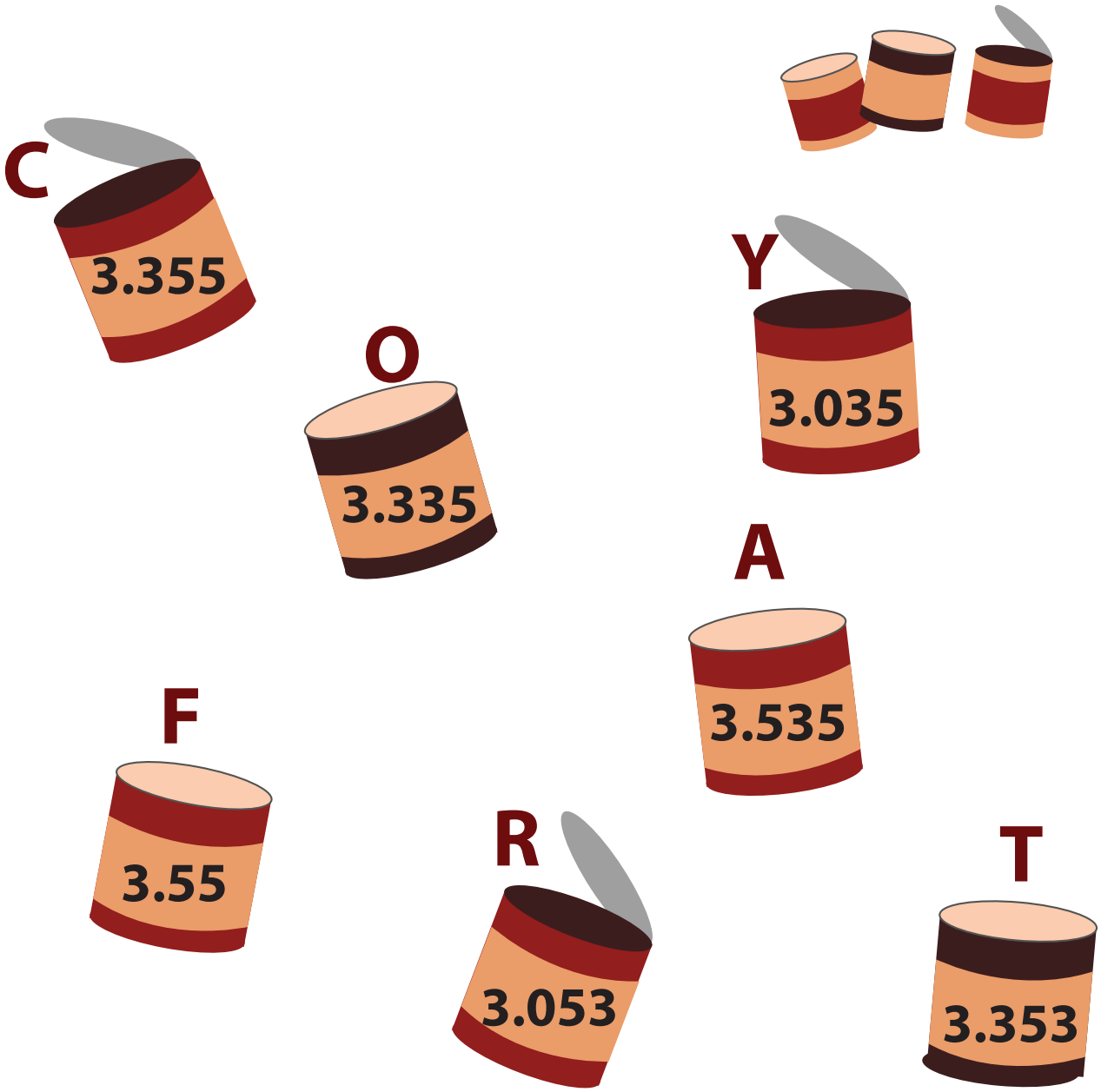

Order the decimal numbers on the soup cans from largest to smallest, then use the letters to answer the question below.

Where do soup cans come from?

_____

education.com Copyright © 2010-2011 by Education.com

4th Grade

Flower Puzzle: Practice Ordering Decimals

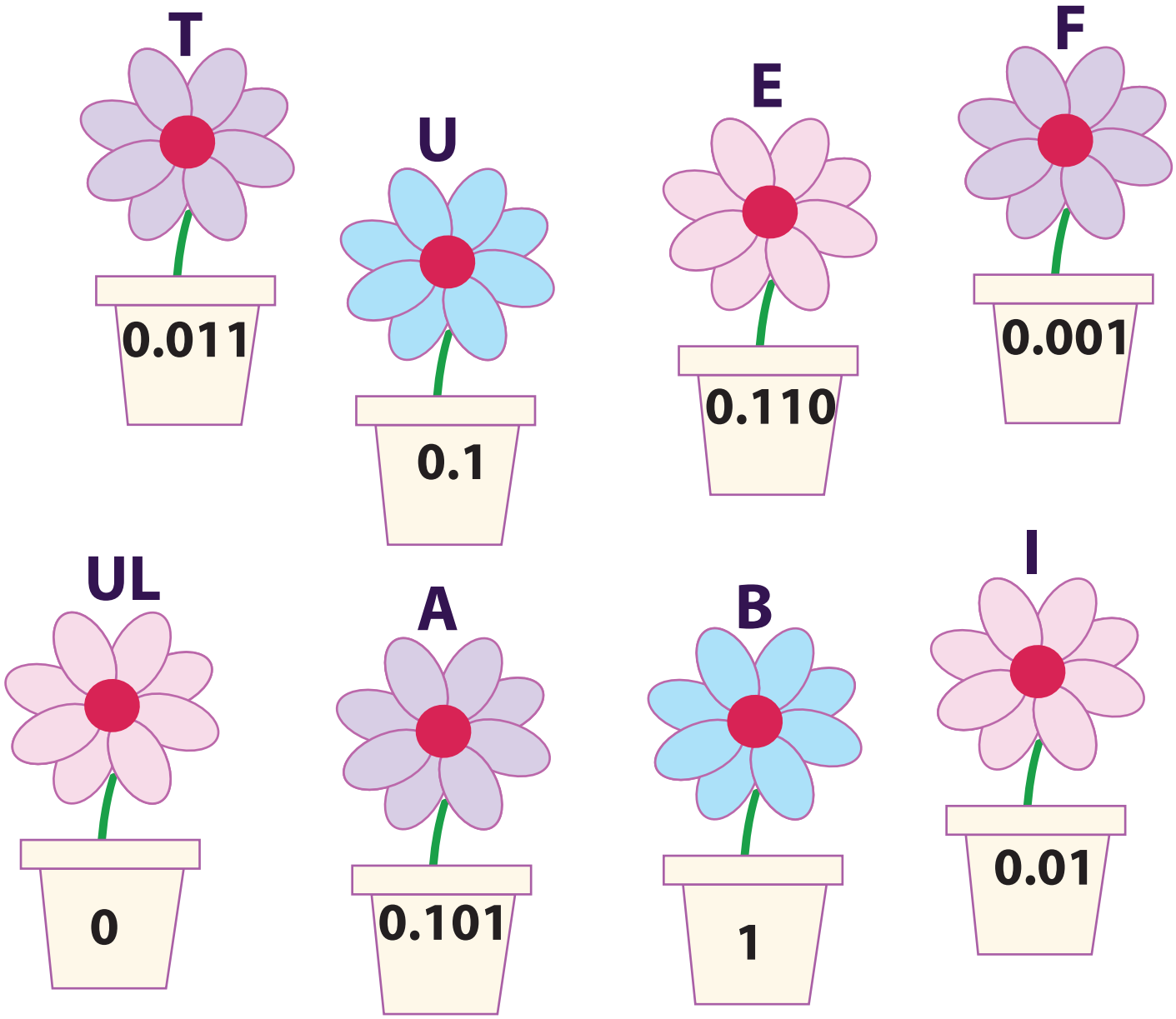

Order the decimal numbers on the flower pots from largest to smallest, then use the letters to answer the question below.

What word describes these flowers?

_____

education.com Copyright © 2010-2011 by Education.com

4th Grade

Nuts and Bolts: Practice Ordering Decimals

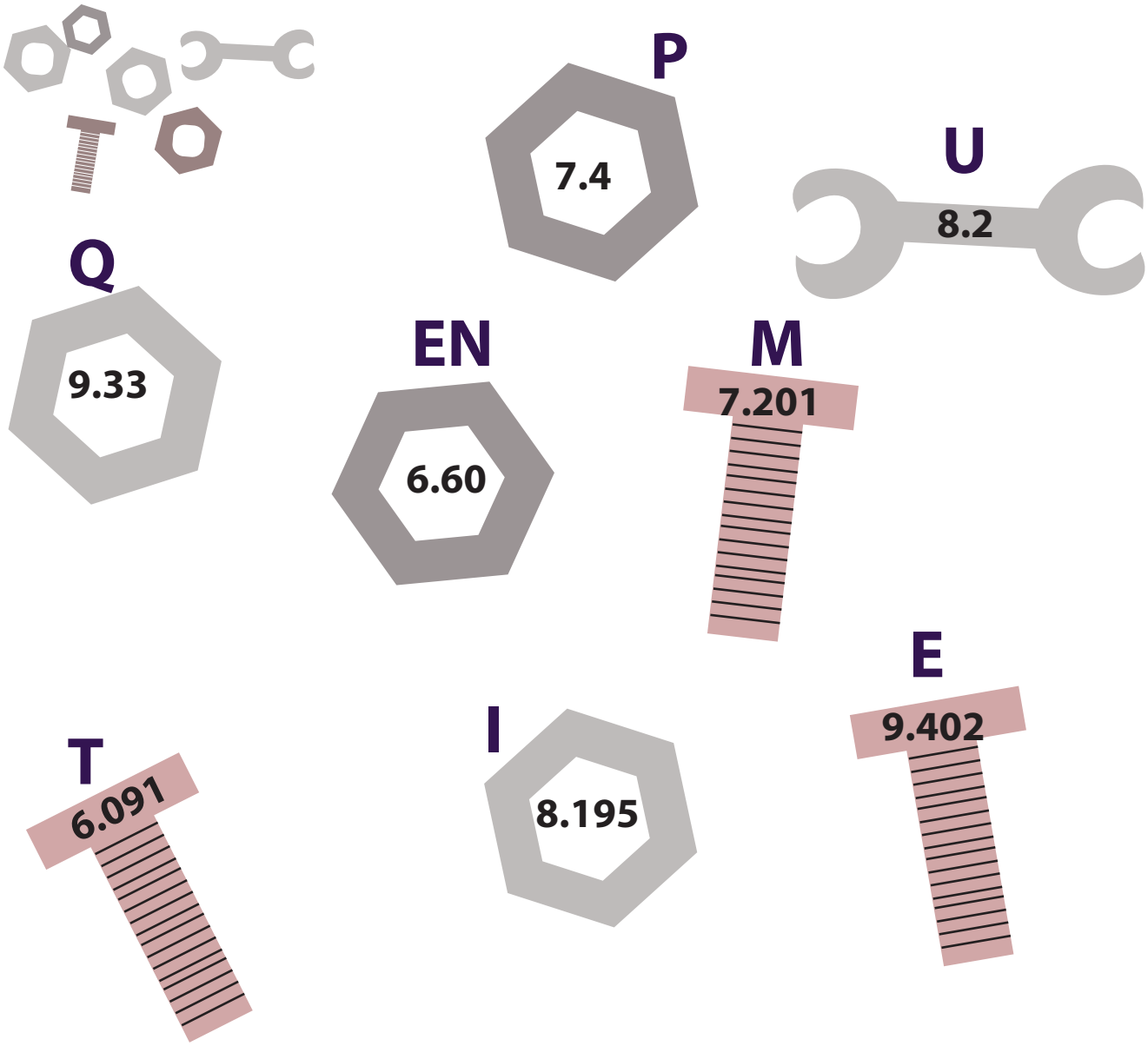

Order the decimal numbers on the nuts and bolts from largest to smallest, then use the letters to answer the question below.

A mechanic always has his _____ on hand.

education.com Copyright © 2010-2011 by Education.com

4th Grade

Conversation: Practice Ordering Decimals

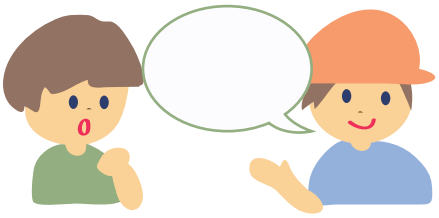

Order the decimal numbers on the conversation bubbles from largest to smallest, then use the letters to answer the question below.

R

9.09219

E

9.35

DE

7.09345

S

8.49461

U

8.03912

P

10.0001

A

7.201

Jacob is trying to _____ Jack.

education.com Copyright © 2010-2011 by Education.com

4th Grade

Marker Puzzle: Practice Ordering Decimals

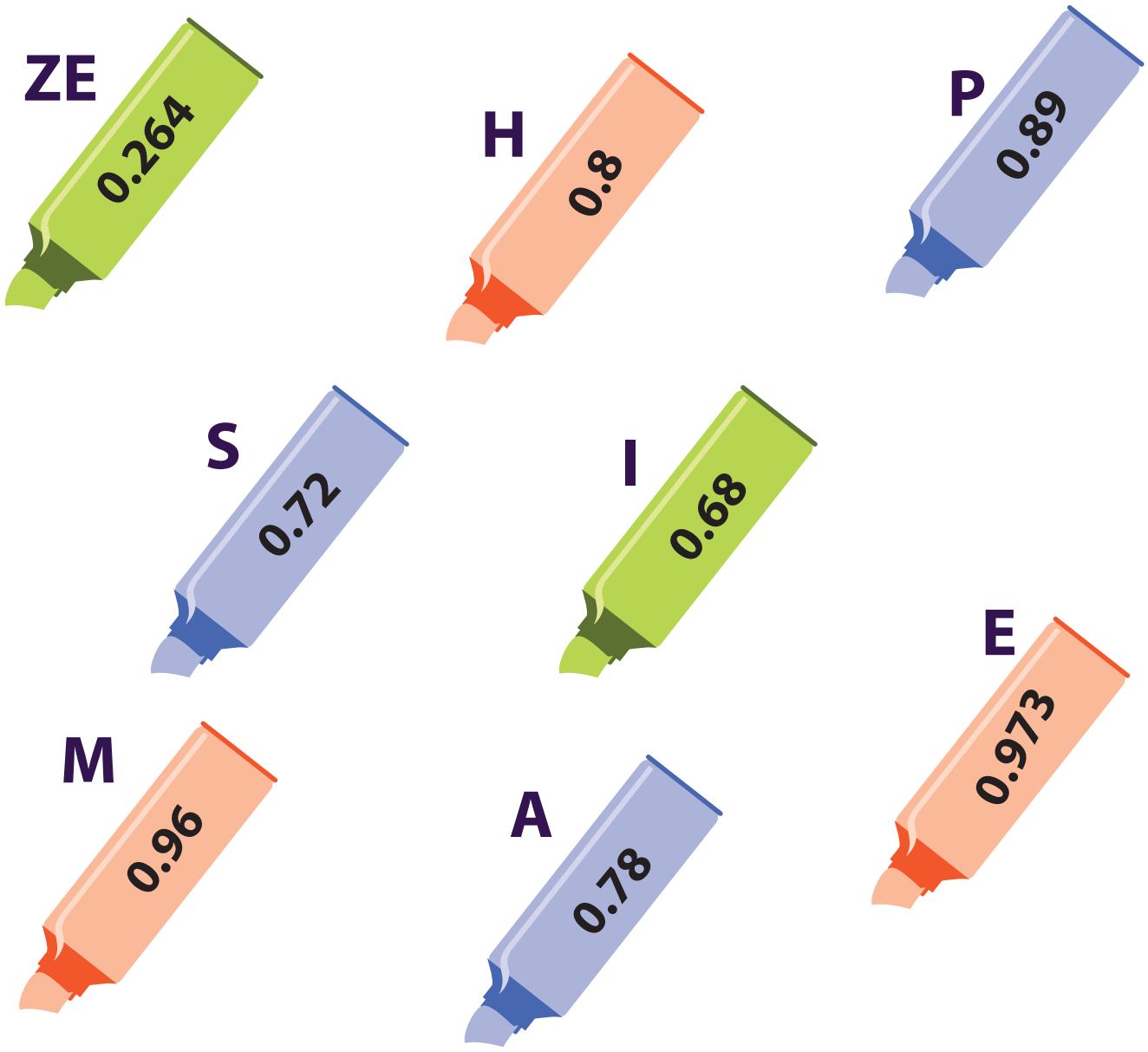

Order the decimal numbers on the markers from largest to smallest, then use the letters to answer the question below.

What do markers help us do?

_____

education.com Copyright © 2010-2011 by Education.com

4th Grade

Paw Prints Puzzle: Practice Ordering Decimals

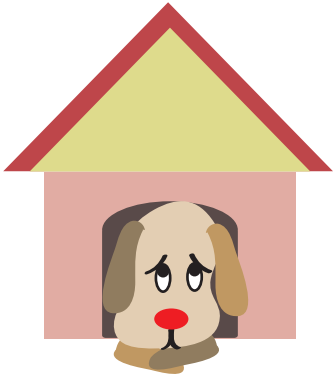

Order the decimal numbers on the paw prints from largest to smallest, then use the letters to answer the question below.

R 0.673

H 0.35

I 0.51

G 0.47

E 0.12

ED 0.09

T 0.135

F 0.736

N 0.092

This puppy is _____.

education.com Copyright © 2010-2011 by Education.com

4th Grade

Acorn Puzzle: Practice Ordering Decimals

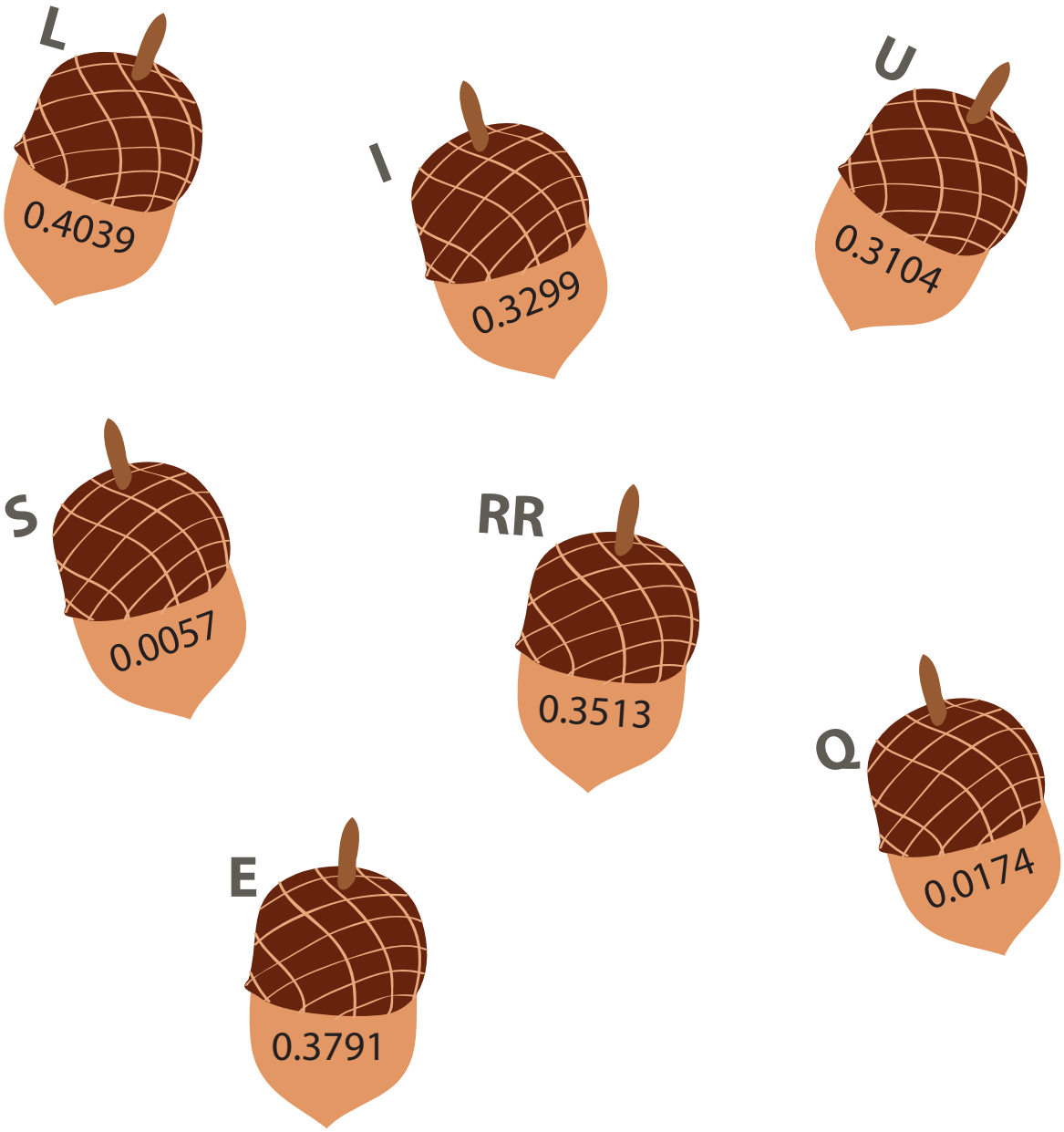

Order the decimal numbers on these acorns from smallest to largest, then use the letters to answer the question below.

What animal eats acorns?

_____

education.com Copyright © 2010-2011 by Education.com

Sheep Math

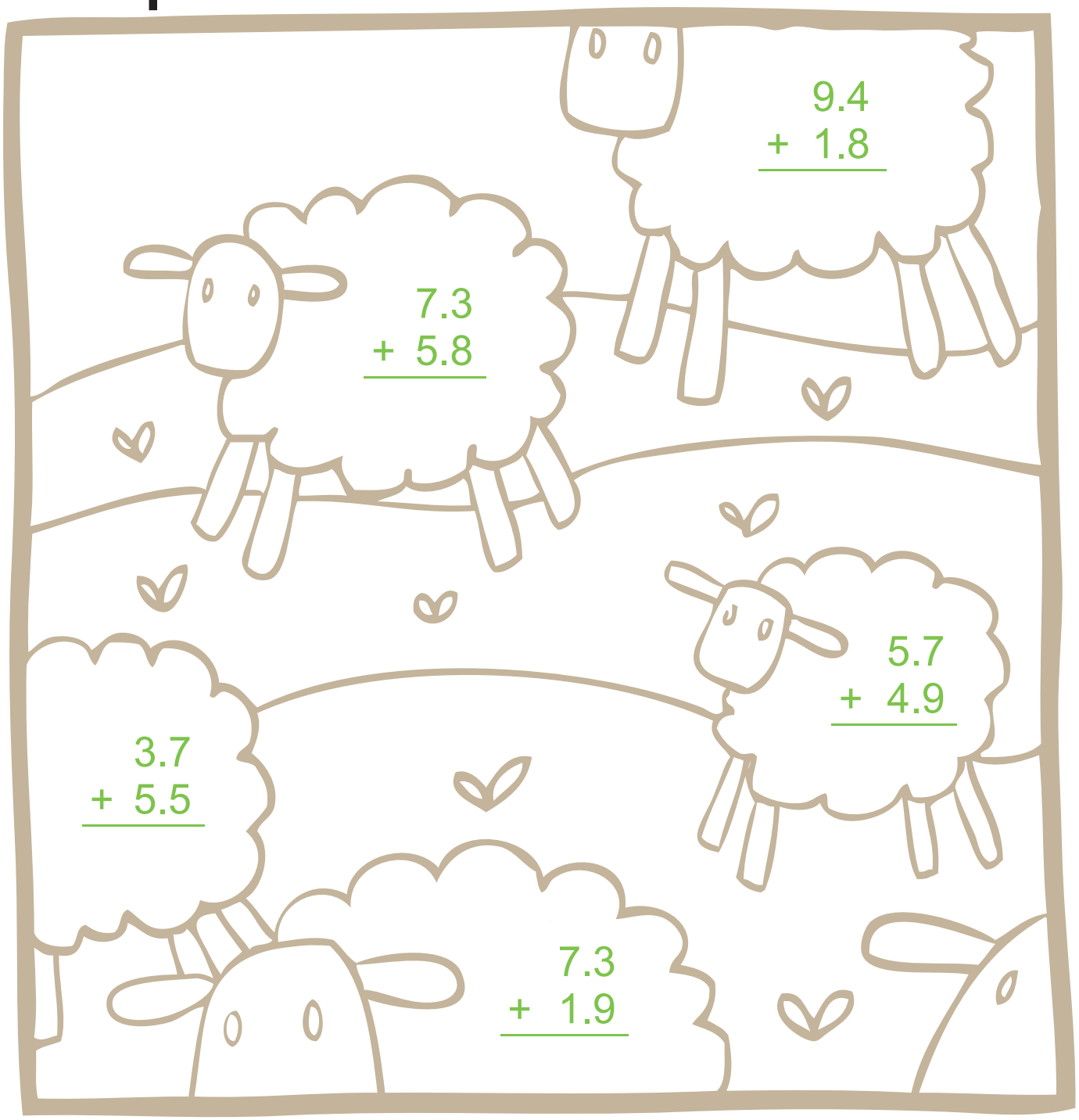

Note: More worksheets at www.education.com/worksheets

Instructions:

Complete each math problem and color the page!

education.com

Copyright @ 2011-2012 by Education.com

Mushroom Math

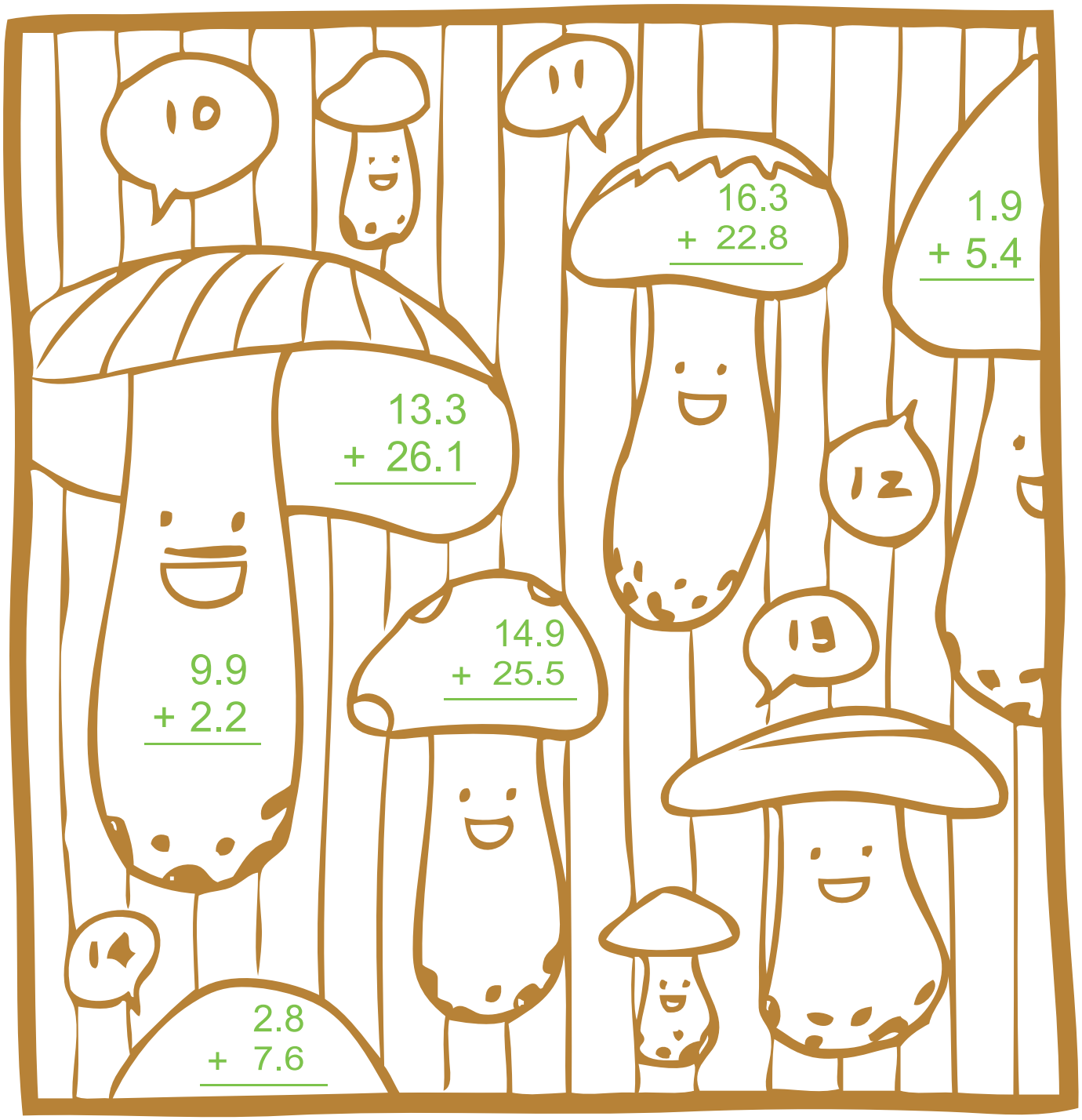

Note: More worksheets at www.education.com/worksheets

Instructions:

Complete each math problem and color the page!

education.com

Copyright @ 2011-2012 by Education.com

Addition with Decimals

Solve the following addition problems by rewriting each expression vertically!

1) 76.22 + 1.843

2) 59.40 + 51.2

3) 1.086 + 17.4

4) 94.8 + 13.45

5) 12.5 + 65.43

6) 46.70 + 7.01

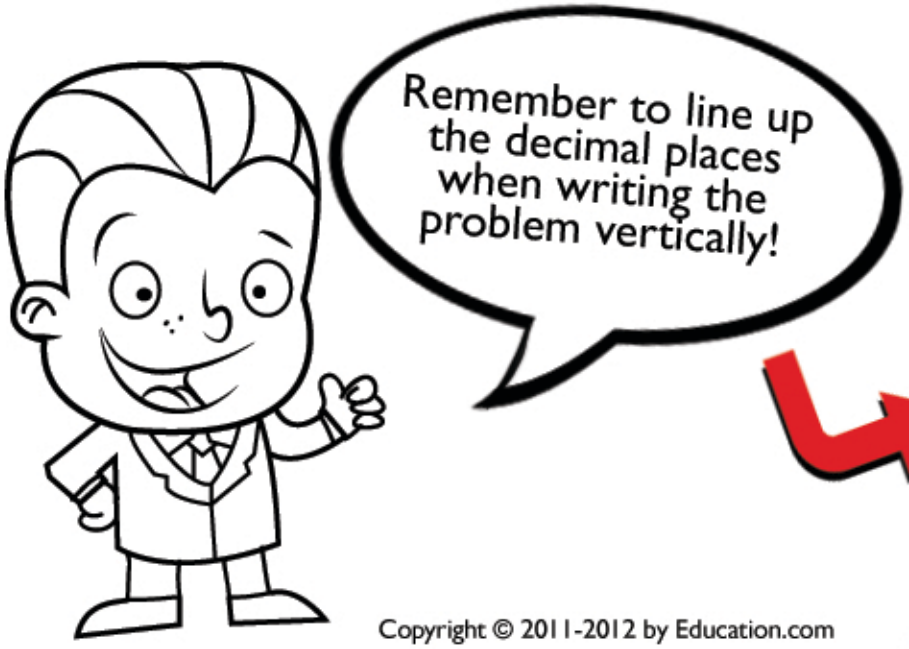

12.2 + 1.542

$$\begin{array}{r} 12.200 \\ +\ \ 1.542 \\ \hline \end{array}$$

Copyright © 2011-2012 by Education.com

education.com

More worksheets at www.education.com/worksheets

MATH DECIMALS

Skill Practice 1

Addition with Decimals

Solve the following addition problems by rewriting each expression vertically and solving. Remember to line up the decimal places when writing the problem vertically.

16.2 + 9.05

$$\begin{array}{r} 16.20 \\ +\ \ 9.05 \\ \hline 25.25 \end{array}$$

2.513 + 19.61

24.9+5.73

72.52 + 0.214

2.83 + 1.994

243.1 + 3.07

1.203 + 16.48

14.63 + 12.9

10.5 + 3.481

37.53 + 22.8

1.358 + 250.2

0.53 + 64.095

Copyright 2010-2011 Education.com

MATH DECIMALS

Skill Practice 2

Addition with Decimals

Solve the following addition problems by rewriting each expression vertically and solving. Remember to line up the decimal places when writing the problem vertically.

15.5 + 2.932

$$\begin{array}{r} 15.500 \\ +\ \ 2.932 \\ \hline 18.432 \end{array}$$

87.44 + 3.9

142.51 + 19.6

635.1 + 42.115

13.826 + 2.8

11.89 + 9.053

43.5 + 3.751

53.01 + 2.613

80.8 + 17.33

1.018 + 0.25

342.841 + 17.3

10.8 + 9.547

Copyright 2010-2011 Education.com

MATH
DECIMALS

Skill Practice 3

Addition with Decimals

Solve the following addition problems by rewriting each expression vertically and solving. Remember to line up the decimal places when writing the problem vertically.

80.215 + 5.61

$$\begin{array}{r} 80.215 \\ +\ \ 5.61 \\ \hline 85.825 \end{array}$$

17.6 + 3.752

19.4 + 12.67

9.415 + 7.2

184.6 + 12.67

83.942 + 5.3

7.62 + 2.508

6.721 + 5.3

99.23 + 72.4

24.813 + 6.7

42.5 + 6.811

7.045 + 2.37

Copyright 2010-2011 Education.com

MATH DECIMALS

Skill Practice 1

Subtracting with Decimals

Solve the following subtraction problems by rewriting each expression vertically and solving. Remember to line up the decimal places when writing the problem vertically.

2.032-0.3

$$\begin{array}{r} 2.032 \\ -\ 0.3 \\ \hline 1.732 \end{array}$$

3.95-1.326

12.02-9.1

8.63-2.4

24.2-15.37

4.351-3.811

42.32-0.813

6.17-1.8

78.2-13.069

1.24-1.035

7.634-6.1

10.42-3.2

Copyright 2010-2011 Education.com

MATH DECIMALS

Skill Practice 2

Subtracting with Decimals

- Solve the following subtraction problems by rewriting each expression vertically and solving. Remember to line up the decimal places when writing the problem vertically.

95.2-5.58

$$\begin{array}{r} 95.20 \\ -\ \ 5.58 \\ \hline 89.62 \end{array}$$

8.23-1.257

61.3-7.35

10.08-9.6

7.109-3.3

75.3-13.19

8.024-6.76

18.8-14.52

5.6-2.863

7.25-6.01

25.3-4.192

70.5-4.61

Copyright 2010-2011 Education.com

MATH DECIMALS

Skill Practice 3

Subtracting with Decimals

Solve the following subtraction problems by rewriting each expression vertically and solving. Remember to line up the decimal places when writing the problem vertically.

18.63-2.041

$$\begin{array}{r} 2.032 \\ -\ 0.3 \\ \hline 1.732 \end{array}$$

8.45-6.3

7.41-.196

4.215-3.2

20.12-13.7

4.2-.429

126.4-.147

77.98-15.6

43.2-12.75

9.35-3.282

62.45-3.187

1.248-1.19

Copyright 2010-2011 Education.com

Great job!

_____

is an Education.com math superstar

education.com

Answer Sheets

Decimal Practice

Rounding and Place Values #1
Rounding and Place Values #2
Rounding and Place Values #3
Beaker Puzzle: Practice Ordering Decimals
Snowman Puzzle: Practice Ordering Decimals
Book Puzzle: Practice Ordering Decimals
Envelope Puzzle: Practice Ordering Decimals
Soup Can Puzzle: Practice Ordering Decimals
Flower Puzzle: Practice Ordering Decimals
Nuts and Bolts: Practice Ordering Decimals
Conversation: Practice Ordering Decimals
Marker Puzzle: Practice Ordering Decimals
Paw Prints Puzzle: Practice Ordering Decimals
Acorn Puzzle: Practice Ordering Decimals
Sheep Math
Mushroom Math
Addition with Decimals
Addition with Decimals #1
Addition with Decimals #2
Addition with Decimals #3
Subtraction with Decimals #1
Subtraction with Decimals #2
Subtraction with Decimals #3

Want more workbooks? Join Education.com Plus to save time and money.
http://www.education.com/education-plus/

Copyright © 2012 Education.com. All Rights Reserved

Answer Sheet

MATH DECIMALS

Skill Practice 1

Rounding and place values

- For the decimals given, write out the name of the number's last place value.

4.253 thousandths	12.02 hundredths	95.408 thousandths
0.021 thousandths	10.5 tenths	8.506 thousandths
8.52 hundredths	9.321 thousandths	50.2 tenths
89.8 tenths	4,512.3 tenths	88.22 hundredths

- For the decimals given, round off each number to the place value listed above its row. In the last row, round off to the underlined place value.

Tenths

8.231	4`5.128	0.981	2.012	16.061
8.2	45.1	1.0	2.0	16.1

Hundredths

8.2561	66.2135	0.8646	7.9843	52.1143
8.26	66.21	0.86	7.98	52.11

Thousandths

0.8643	6.5127	0.2155	7.4541	1.8950
0.864	6.513	0.216	7.454	1.895

Mixed

45.1952	0.2315	81.0053	90.550	0.0186
45.20	0.232	81.005	90.6	0.019

Copyright 2010-2011 Education.com

Answer Sheet

ANSWER SHEET

MATH DECIMALS

Skill Practice 2

Rounding and place values

- *For the decimals given, write out the name of the number's last place value.*

92.81 hundredths	440.251 thousandths	7.6 tenths
96.5 tenths	32.59 hundredths	0.483 thousandths
70.25 hundredths	3.200 thousandths	5.28 hundredths
840.6 tenths	22.341 thousandths	4.8 tenths

- *For the decimals given, round off each number to the place value listed above its row. In the last row, round off to the underlined place value.*

Tenths

2.953 3.0	6.508 6.5	1.455 1.46	21.025 21.0	8.647 8.6

Hundredths

7.1506 7.15	18.0461 18.05	6.4548 6.45	0.5217 0.52	82.6920 82.69

Thousandths

51.1593 51.159	4.3544 4.354	9.6745 9.675	17.3708 17.371	5.2667 5.267

Mixed

7.8813 7.88	0.1598 0.160	12.5135 12.51	25.9126 25.9	7.4931 7.5

Copyright 2010-2011 Education.com

Answer Sheet

ANSWER SHEET

MATH DECIMALS

Skill Practice 3

Rounding and place values

- For the decimals given, write out the name of the number's last place value.

90.3 tenths	1.57 hundredths	8.6 tenths
19.521 thousandths	325.40 hundredths	20.050 thousandths
34.8 tenths	18.629 thousandths	4.51 hundredths
99.016 thousandths	16.52 hundredths	7.1 tenths

- For the decimals given, round off each number to the place value listed above its row. In the last row, round off to the underlined place value.

Tenths

5.291	51.0526	4.832	65.247	1.366
5.3	51.1	4.8	65.2	1.4

Hundredths

8.2952	21.5061	84.9315	14.6147	8.4473
8.30	21.51	84.93	14.61	8.45

Thousandths

52.3615	0.2381	12.4534	9.0267	9.4125
52.362	0.238	12.453	9.027	9.413

Mixed

11.2453	25.8963	94.4135	6.3519	5.7082
11.245	25.9	94.414	6.35	5.7

Copyright 2010-2011 Education.com

Answer Sheet

ANSWER SHEET

4th Grade

Beaker Puzzle: Practice Ordering Decimals

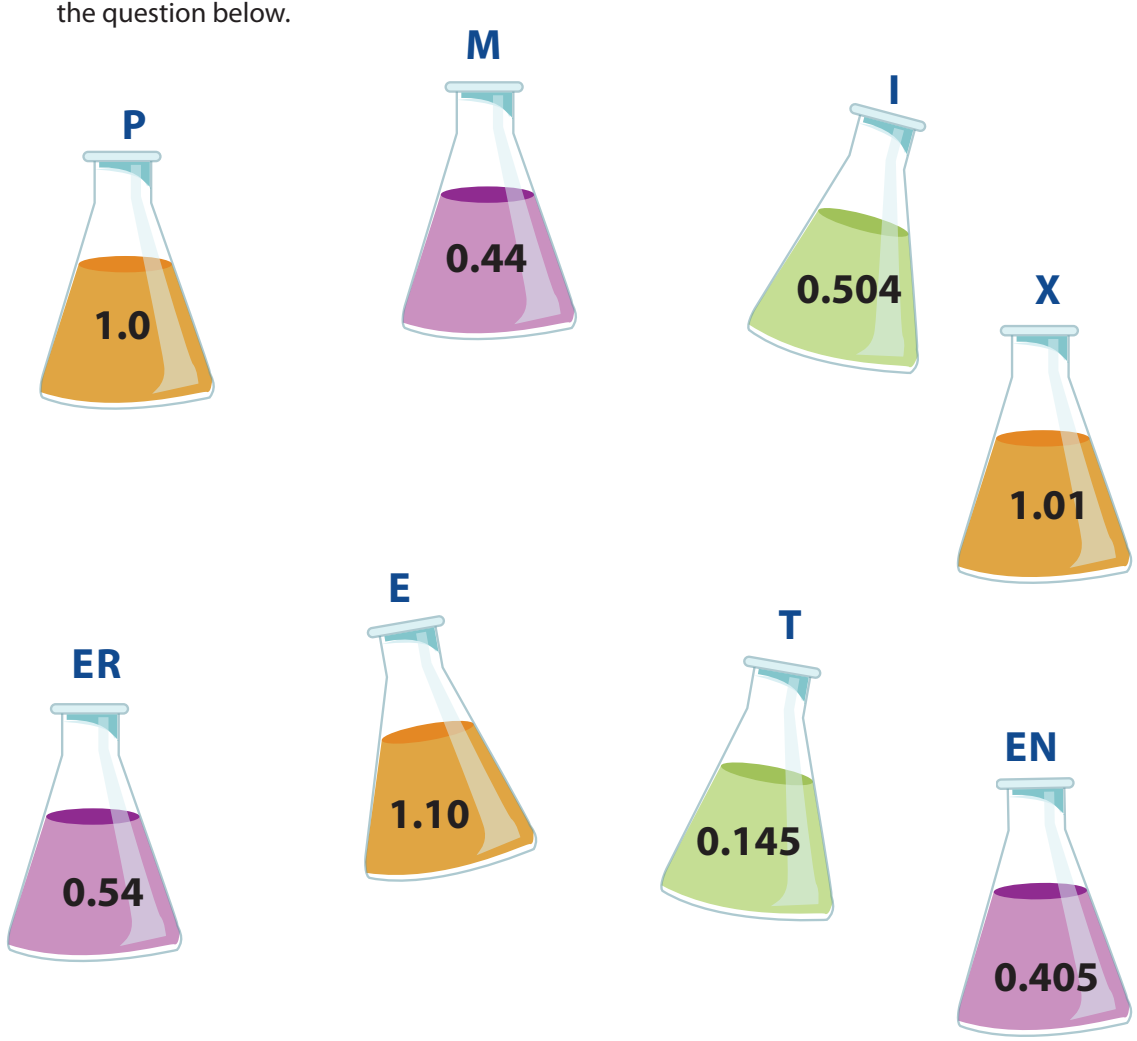

Order the decimal numbers on the beakers from largest to smallest, then use the letters to answer the question below.

E	X	P	ER	I	M	EN	T
1.10	1.01	1.0	0.54	0.504	0.44	0.405	0.145

What do scientists do?

EXPERIMENT

education.com Copyright © 2010-2011 by Education.com

Answer Sheet

ANSWER SHEET

4th Grade

Snowman Puzzle: Practice Ordering Decimals

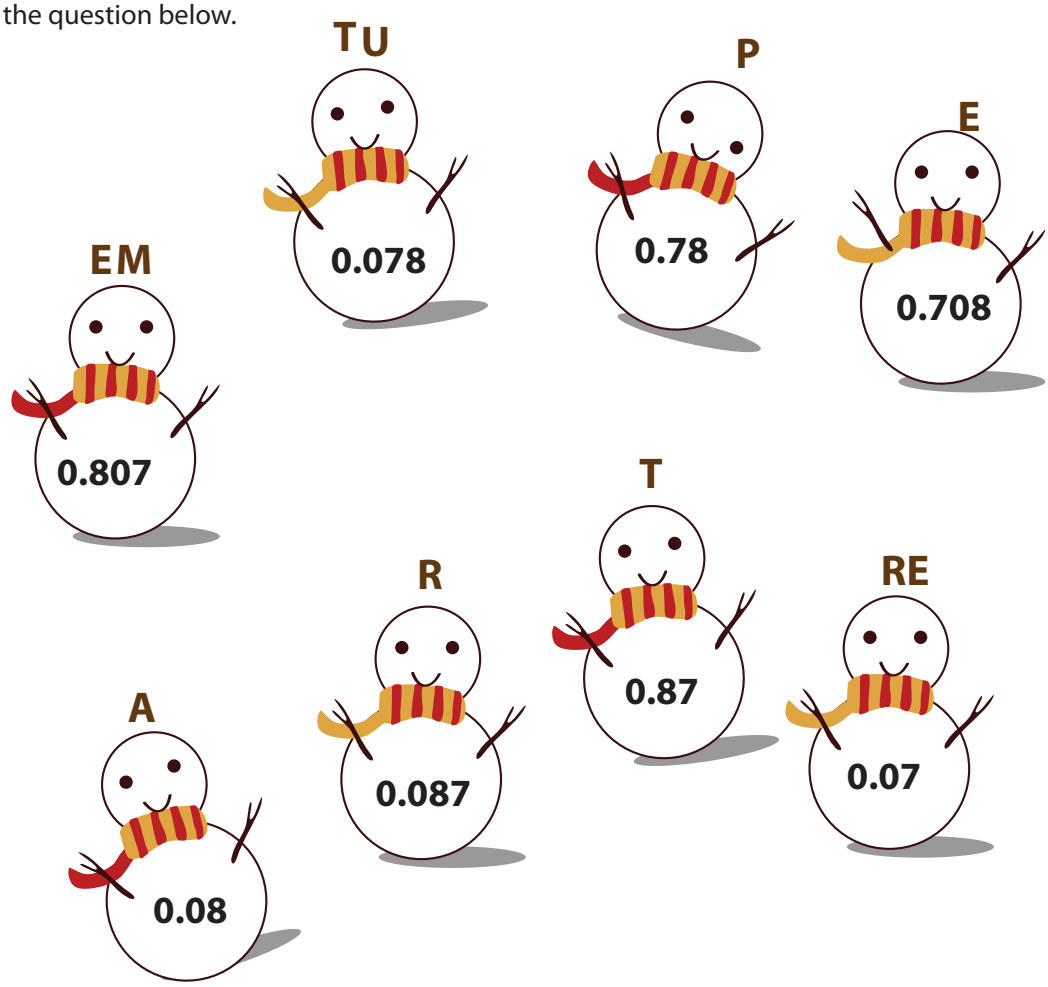

Order the decimal numbers on the snowmen from largest to smallest, then use the letters to answer the question below.

T	EM	P	E	R	A	TU	RE
0.87	0.807	0.78	0.708	0.087	0.08	0.078	0.07

What is very important for snowmen?

TEMPERATURE

education.com Copyright © 2010-2011 by Education.com

More worksheets at www.education.com/worksheets

Answer Sheet

ANSWER SHEET

4th Grade

Book Puzzle: Practice Ordering Decimals

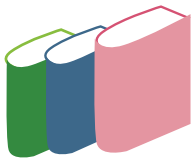

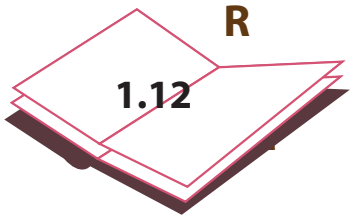

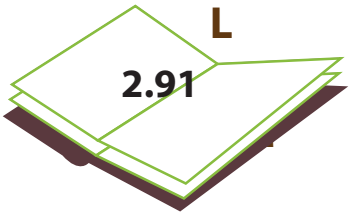

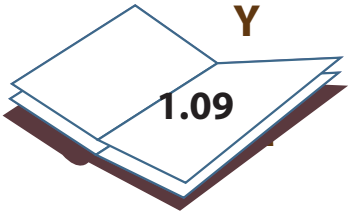

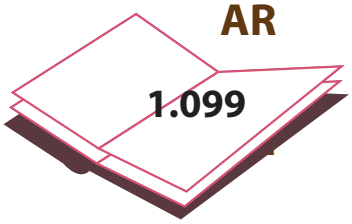

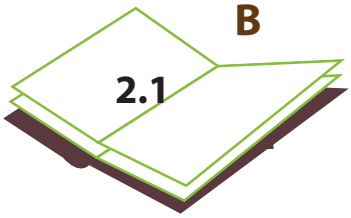

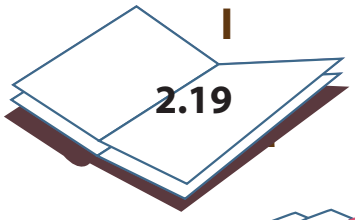

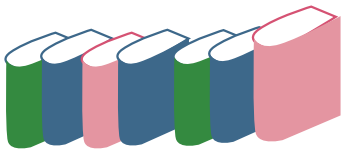

Order the decimal numbers on the books from largest to smallest, then use the letters to answer the question below.

L	I	B	R	AR	Y
2.91	2.19	2.1	1.12	1.099	1.09

What is the place that houses books?

LIBRARY

education.com Copyright © 2010-2011 by Education.com

More worksheets at www.education.com/worksheets

Answer Sheet

ANSWER SHEET

4th Grade

Envelope Puzzle: Practice Ordering Decimals

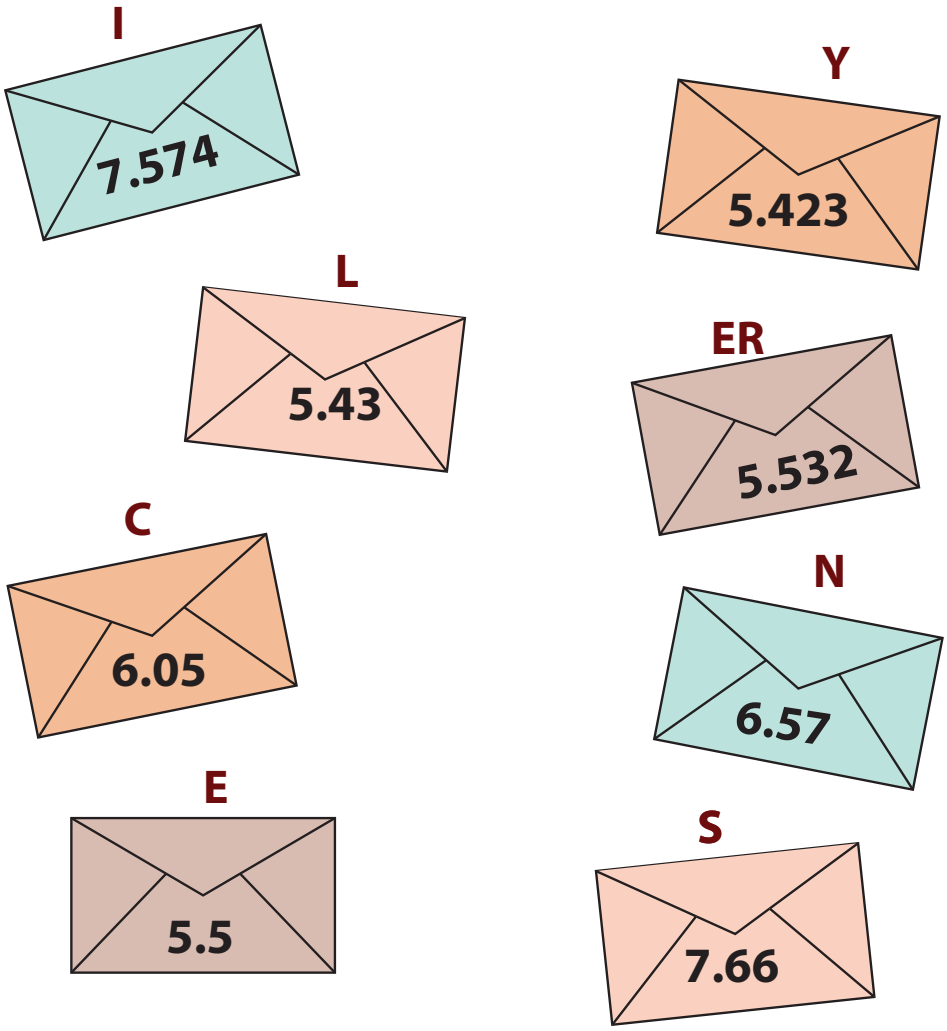

Order the decimal numbers on the envelopes from largest to smallest, then use the letters to answer the question below.

S	I	N	C	ER	E	L	Y
7.66	7.574	6.57	6.05	5.532	5.5	5.43	5.423

What word do you use to end a letter?

SINCERELY

education.com Copyright © 2010-2011 by Education.com

More worksheets at www.education.com/worksheets

Answer Sheet

ANSWER SHEET

4th Grade

Soup Can Puzzle: Practice Ordering Decimals

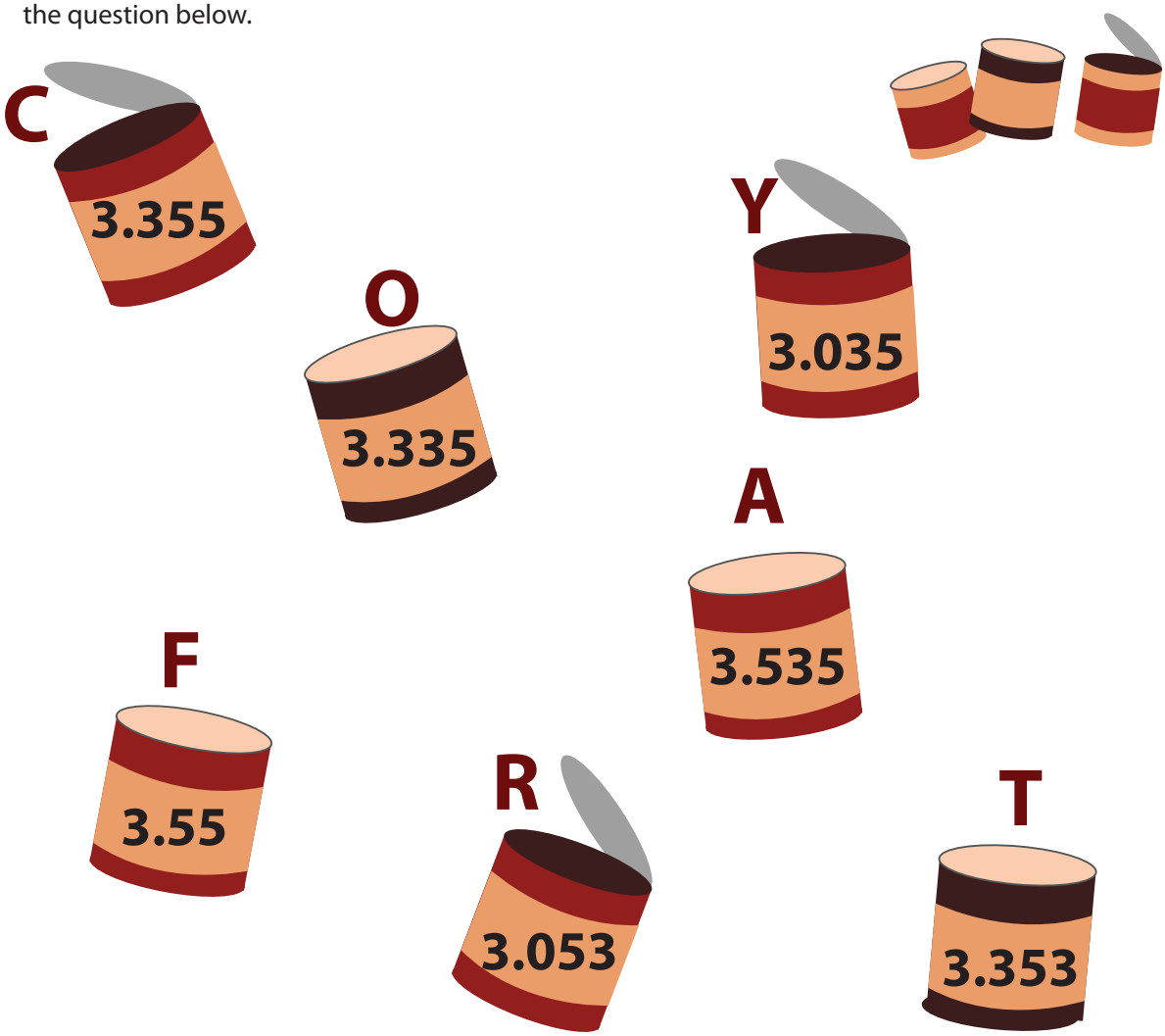

Order the decimal numbers on the soup cans from largest to smallest, then use the letters to answer the question below.

F	A	C	T	O	R	Y
3.55	3.535	3.355	3.353	3.335	3.053	3.035

Where do soup cans come from?

FACTORY

education.com Copyright © 2010-2011 by Education.com

More worksheets at www.education.com/worksheets

Answer Sheet

ANSWER SHEET

4th Grade

Flower Puzzle: Practice Ordering Decimals

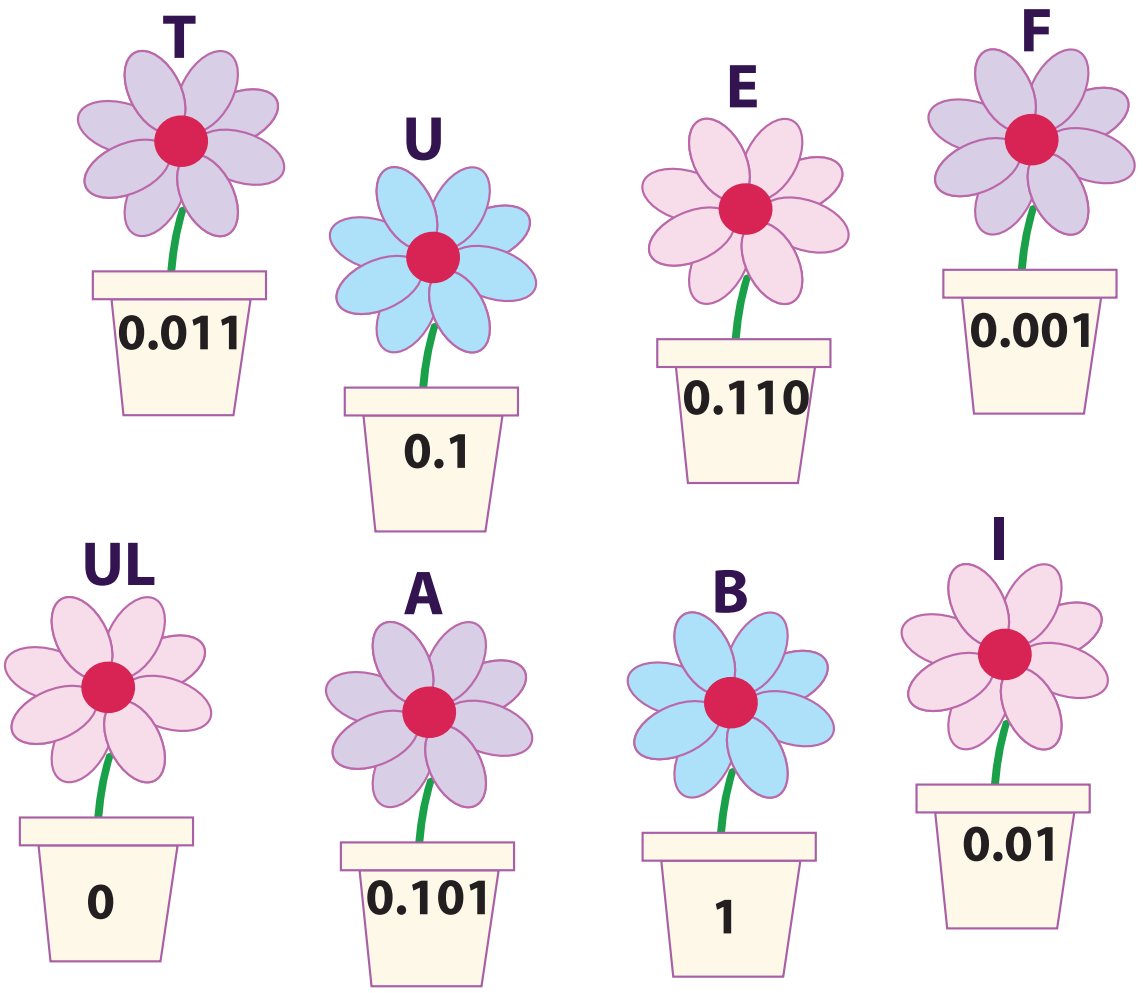

Order the decimal numbers on the flower pots from largest to smallest, then use the letters to answer the question below.

B	E	A	U	T	I	F	UL
1	0.110	0.101	0.1	0.011	0.01	0.001	0

What word describes these flowers?

BEAUTIFUL

education.com Copyright © 2010-2011 by Education.com

More worksheets at www.education.com/worksheets

Answer Sheet

ANSWER SHEET

4th Grade

Nuts and Bolts: Practice Ordering Decimals

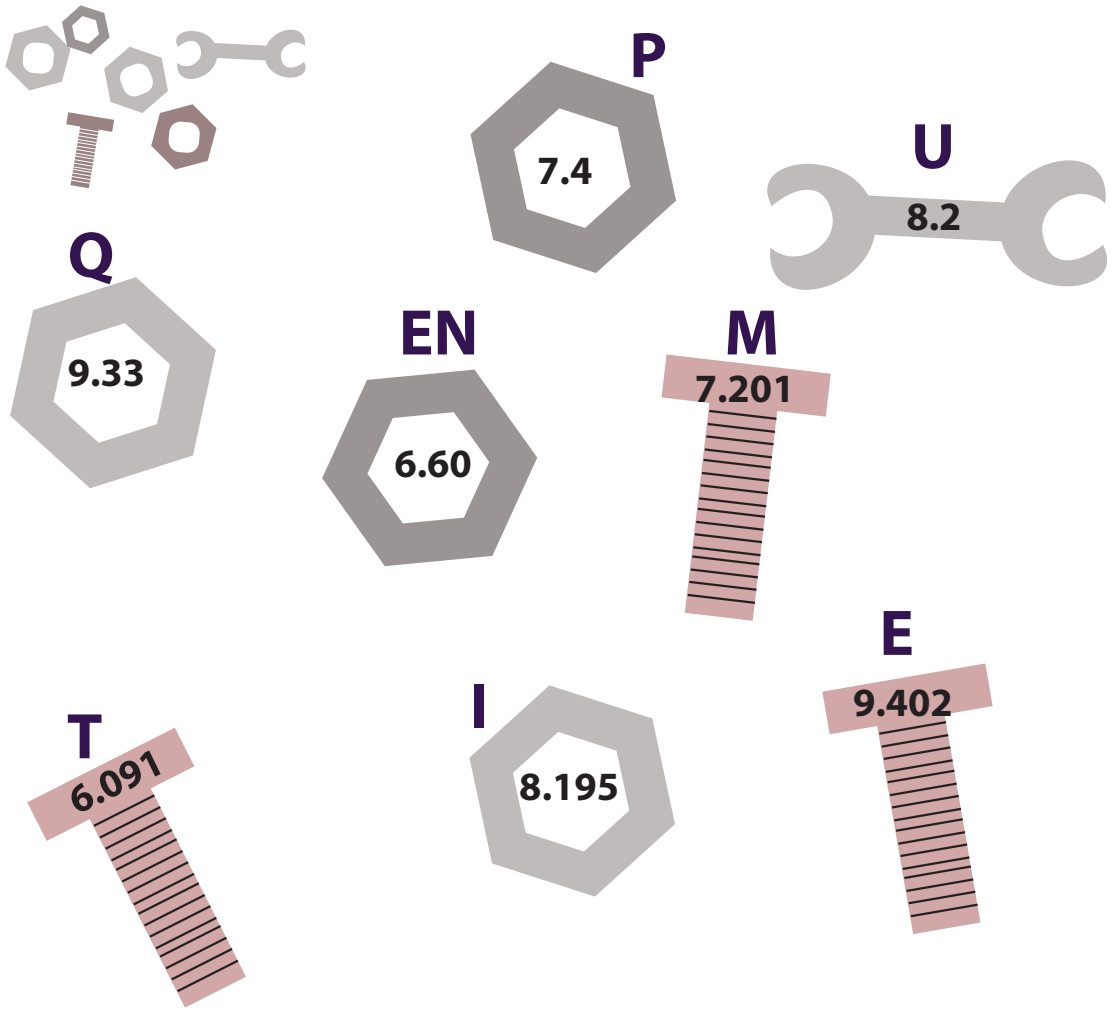

Order the decimal numbers on the nuts and bolts from largest to smallest, then use the letters to answer the question below.

E	Q	U	I	P	M	EN	T
9.402	9.33	8.2	8.195	7.4	7.201	6.60	6.091

A mechanic always has his EQUIPMENT on hand.

education.com Copyright © 2010-2011 by Education.com

Answer Sheet

ANSWER SHEET

4th Grade

Conversation: Practice Ordering Decimals

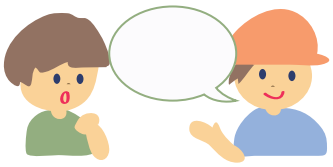

Order the decimal numbers on the conversation bubbles from largest to smallest, then use the letters to answer the question below.

R
9.09219

E
9.35

DE
7.09345

S
8.49461

U
8.03912

A
7.201

P
10.0001

P	E	R	S	U	A	DE
10.0001	9.35	9.09219	8.49461	8.03912	7.201	7.09345

Jacob is trying to PERSUADE Jack.

education.com Copyright © 2010-2011 by Education.com

More worksheets at www.education.com/worksheets

Answer Sheet

ANSWER SHEET

4th Grade

Marker Puzzle: Practice Ordering Decimals

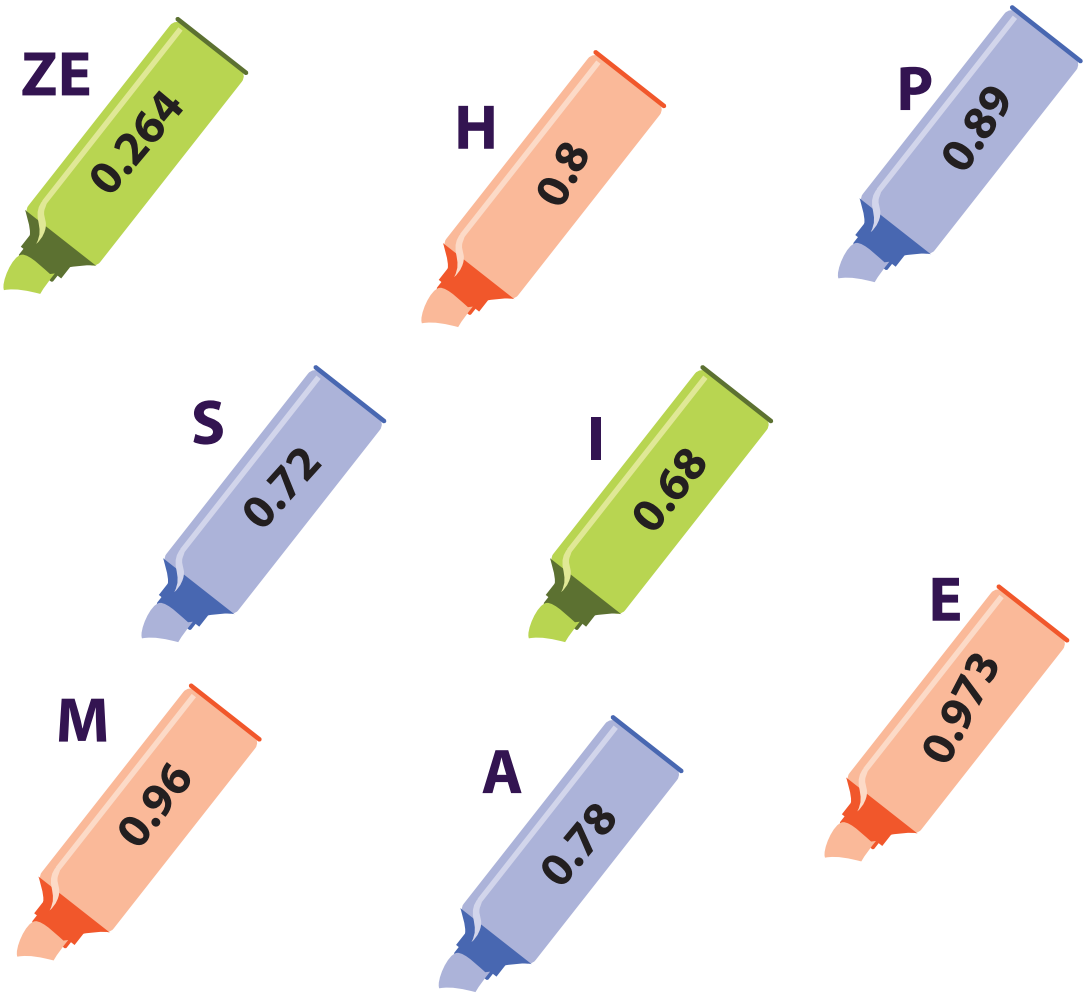

Order the decimal numbers on the markers from largest to smallest, then use the letters to answer the question below.

E	M	P	H	A	S	I	ZE
0.973	0.96	0.89	0.8	0.78	0.72	0.68	0.264

What do markers help us do?

EMPHASIZE

education.com Copyright © 2010-2011 by Education.com

More worksheets at www.education.com/worksheets

Answer Sheet

4th Grade

ANSWER SHEET

Paw Prints Puzzle: Practice Ordering Decimals

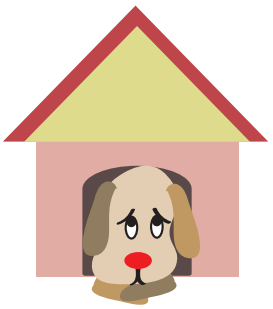

Order the decimal numbers on the paw prints from largest to smallest, then use the letters to answer the question below.

R 0.673

H 0.35

I 0.51

G 0.47

E 0.12

ED 0.09

T 0.135

F 0.736

N 0.092

F	R	I	G	H	T	E	N	ED
0.736	0.673	0.51	0.47	0.35	0.135	0.12	0.092	0.09

This puppy is FRIGHTENED.

education.com Copyright © 2010-2011 by Education.com

Answer Sheet

ANSWER SHEET

4th Grade Acorn Puzzle: Practice Ordering Decimals

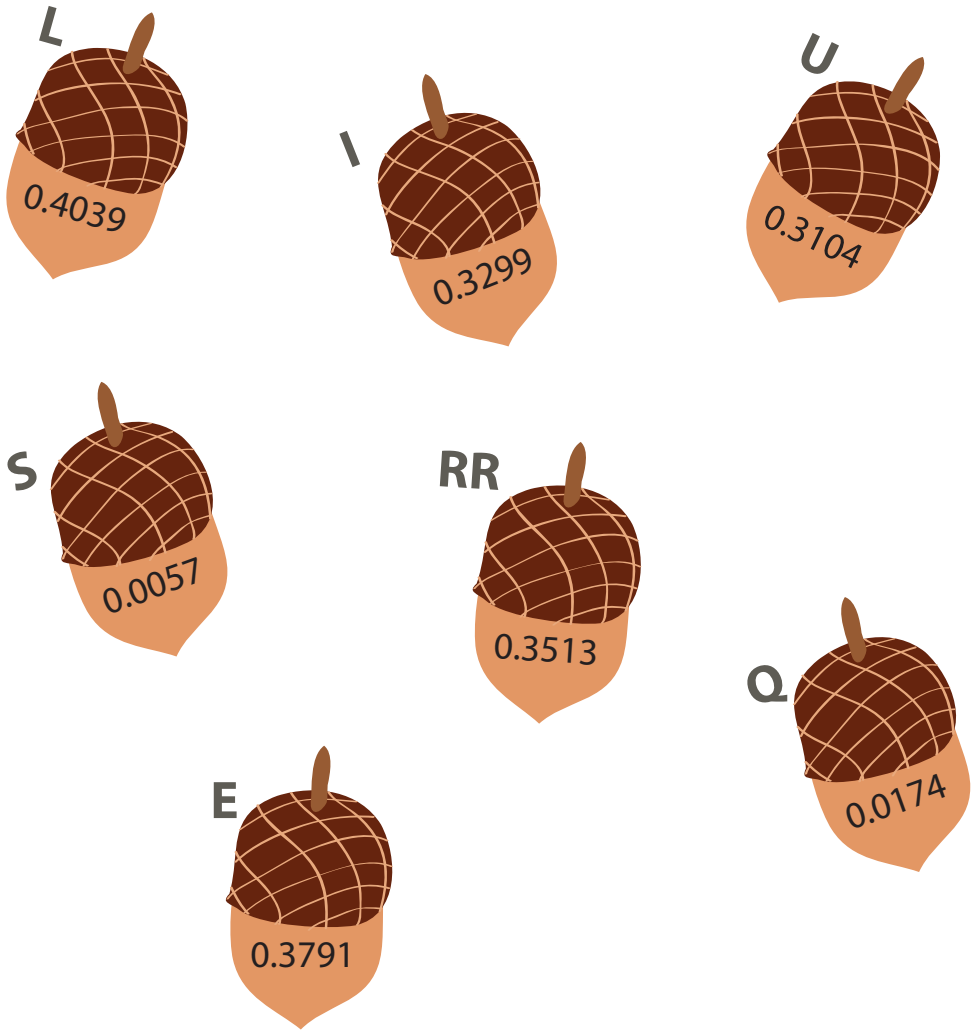

Order the decimal numbers on these acorns from smallest to largest, then use the letters to answer the question below.

S	Q	U	I	RR	E	L
0.0057	0.0174	0.3104	0.3299	0.3513	0.3791	0.4039

What animal eats acorns?

SQUIRREL

education.com Copyright © 2010-2011 by Education.com

Answer Sheet

ANSWER SHEET

Sheep Math

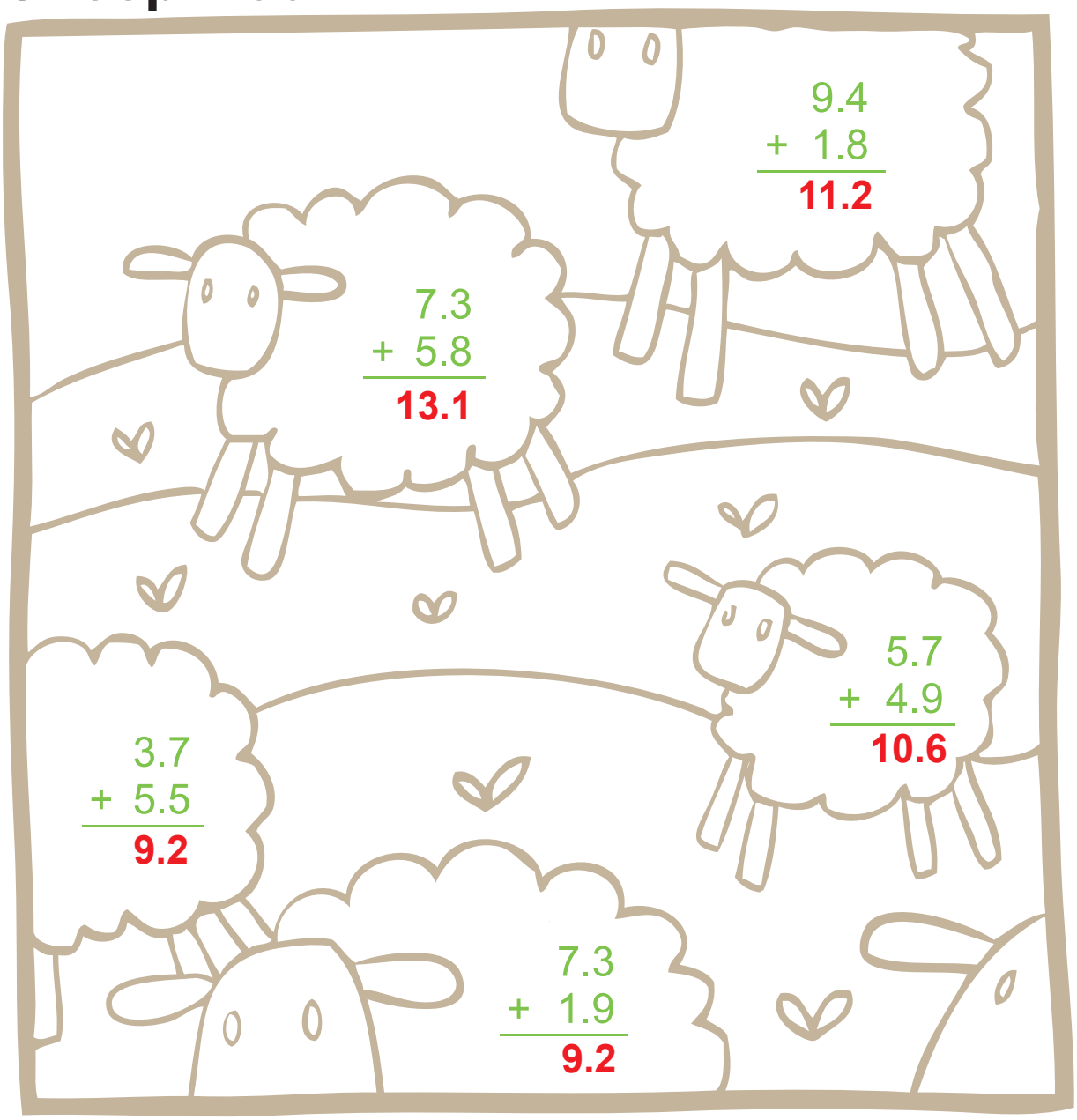

Note: More worksheets at www.education.com/worksheets

Instructions:

Complete each math problem and color the page!

Copyright 2011-2012 Education.com

created by: education.com
www.education.com/worksheets

Answer Sheet

ANSWER SHEET

Mushroom Math

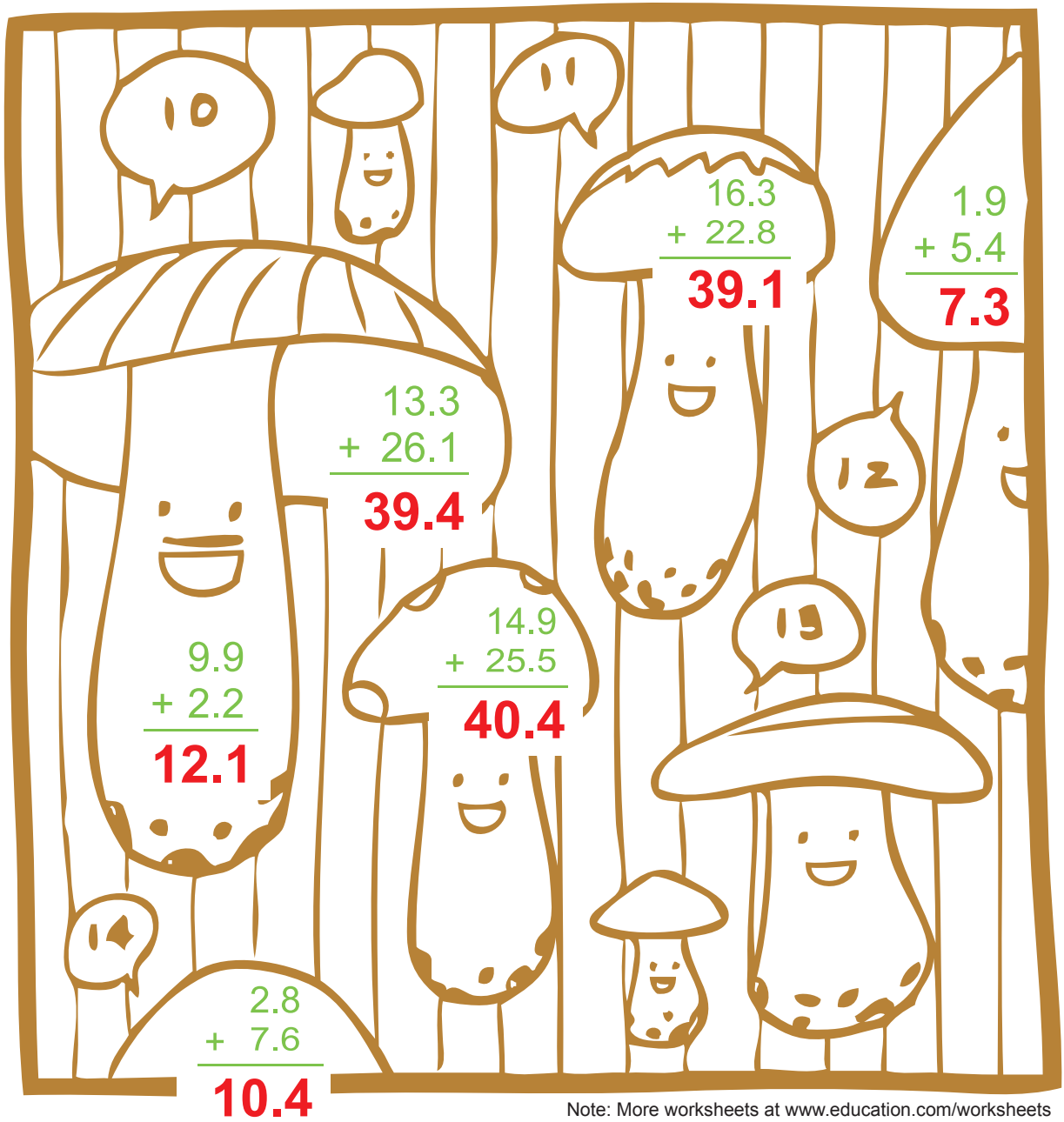

Note: More worksheets at www.education.com/worksheets

Instructions:

Complete each math problem and color the page!

Copyright 2011-2012 Education.com

created by: education.com
www.education.com/worksheets

Answer Sheet

Addition with Decimals

Solve the following addition problems by rewriting each expression vertically!

1) 76.22 + 1.843

```
  76.220
+ 1.843
  78.063
```

2) 59.40 + 51.2

```
  59.40
+ 51.20
  110.60
```

3) 1.086 + 17.4

```
  1.086
+ 17.40
  18.486
```

4) 94.8 + 13.45

```
  94.80
+ 13.45
  108.25
```

5) 12.5 + 65.43

```
  12.50
+ 65.43
  77.93
```

6) 46.70 + 7.01

```
  46.70
+ 07.01
  53.71
```

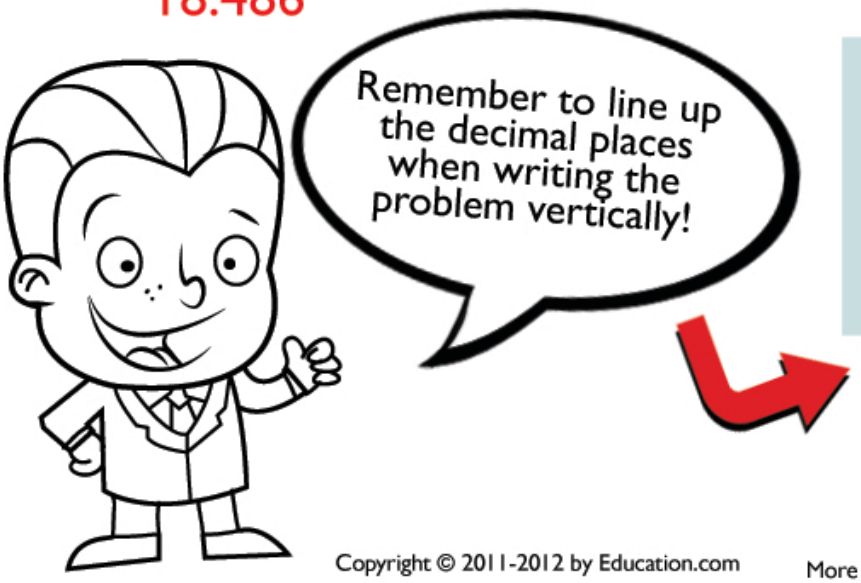

12.2 + 1.542

```
  12.200
+ 1.542
```

Copyright © 2011-2012 by Education.com

education.com
More worksheets at www.education.com/worksheets

Answer Sheet

MATH DECIMALS

Skill Practice 1

Addition with Decimals

Solve the following addition problems by rewriting each expression vertically and solving. Remember to line up the decimal places when writing the problem vertically.

16.2 + 9.05

$$\begin{array}{r} 16.20 \\ +\ \ 9.05 \\ \hline 25.25 \end{array}$$

2.513 + 19.61

$$\begin{array}{r} 2.513 \\ +\ 19.61 \\ \hline 22.123 \end{array}$$

24.9+5.73

$$\begin{array}{r} 24.9 \\ +\ \ 5.73 \\ \hline 30.63 \end{array}$$

72.52 + 0.214

$$\begin{array}{r} 72.52 \\ +\ \ 0.214 \\ \hline 72.734 \end{array}$$

2.83 + 1.994

$$\begin{array}{r} 2.83 \\ +\ 1.994 \\ \hline 4.824 \end{array}$$

243.1 + 3.07

$$\begin{array}{r} 243.1 \\ +\ \ 3.07 \\ \hline 246.17 \end{array}$$

1.203 + 16.48

$$\begin{array}{r} 1.203 \\ +\ 16.48 \\ \hline 17.683 \end{array}$$

14.63 + 12.9

$$\begin{array}{r} 14.63 \\ +\ 12.9 \\ \hline 27.53 \end{array}$$

10.5 + 3.481

$$\begin{array}{r} 10.5 \\ +\ 3.481 \\ \hline 13.981 \end{array}$$

37.53 + 22.8

$$\begin{array}{r} 37.53 \\ +\ \ 22.8 \\ \hline 60.33 \end{array}$$

1.358 + 250.2

$$\begin{array}{r} 1.358 \\ +\ 250.2 \\ \hline 251.558 \end{array}$$

0.53 + 64.095

$$\begin{array}{r} 0.53 \\ +\ 64.095 \\ \hline 64.625 \end{array}$$

Copyright 2010-2011 Education.com

Answer Sheet

MATH DECIMALS

Skill Practice 2

Addition with Decimals

- Solve the following addition problems by rewriting each expression vertically and solving. Remember to line up the decimal places when writing the problem vertically.

15.5 + 2.932

$$\begin{array}{r} 15.500 \\ +\ \ 2.932 \\ \hline 18.432 \end{array}$$

87.44 + 3.9

$$\begin{array}{r} 87.44 \\ +\ \ 3.90 \\ \hline 91.34 \end{array}$$

142.51 + 19.6

$$\begin{array}{r} 142.51 \\ +\ \ 19.60 \\ \hline 162.11 \end{array}$$

635.1 + 42.115

$$\begin{array}{r} 635.100 \\ +\ \ 42.115 \\ \hline 677.215 \end{array}$$

13.826 + 2.8

$$\begin{array}{r} 13.826 \\ +\ \ 2.800 \\ \hline 16.626 \end{array}$$

11.89 + 9.053

$$\begin{array}{r} 11.890 \\ +\ \ 9.053 \\ \hline 20.943 \end{array}$$

43.5 + 3.751

$$\begin{array}{r} 43.500 \\ +\ \ 3.751 \\ \hline 47.251 \end{array}$$

53.01 + 2.613

$$\begin{array}{r} 53.010 \\ +\ \ 2.613 \\ \hline 55.623 \end{array}$$

80.8 + 17.33

$$\begin{array}{r} 80.80 \\ +\ 17.33 \\ \hline 98.13 \end{array}$$

1.018 + 0.25

$$\begin{array}{r} 1.018 \\ +\ \ 0.250 \\ \hline 1.268 \end{array}$$

342.841 + 17.3

$$\begin{array}{r} 342.841 \\ +\ \ 17.300 \\ \hline 360.141 \end{array}$$

10.8 + 9.547

$$\begin{array}{r} 10.800 \\ +\ \ 9.547 \\ \hline 20.347 \end{array}$$

Copyright 2010-2011 Education.com

Answer Sheet

MATH DECIMALS

Skill Practice 3

Addition with Decimals

- Solve the following addition problems by rewriting each expression vertically and solving. Remember to line up the decimal places when writing the problem vertically.

80.215 + 5.61

$$\begin{array}{r} 80.215 \\ +\ \ 5.610 \\ \hline 85.825 \end{array}$$

17.6 + 3.752

$$\begin{array}{r} 17.600 \\ +\ \ 3.752 \\ \hline 21.352 \end{array}$$

19.4 + 12.67

$$\begin{array}{r} 19.40 \\ +\ 12.67 \\ \hline 32.07 \end{array}$$

9.415 + 7.2

$$\begin{array}{r} 9.415 \\ +\ \ 7.200 \\ \hline 16.615 \end{array}$$

184.6 + 12.67

$$\begin{array}{r} 184.60 \\ +\ \ 12.67 \\ \hline 197.27 \end{array}$$

83.942 + 5.3

$$\begin{array}{r} 83.942 \\ +\ \ 5.300 \\ \hline 89.242 \end{array}$$

7.62 + 2.508

$$\begin{array}{r} 7.620 \\ +\ \ 2.508 \\ \hline 10.128 \end{array}$$

6.721 + 5.3

$$\begin{array}{r} 6.721 \\ +\ \ 5.300 \\ \hline 12.021 \end{array}$$

99.23 + 72.4

$$\begin{array}{r} 99.23 \\ +\ 72.40 \\ \hline 171.63 \end{array}$$

24.813 + 6.7

$$\begin{array}{r} 24.813 \\ +\ \ 6.700 \\ \hline 31.513 \end{array}$$

42.5 + 6.811

$$\begin{array}{r} 42.500 \\ +\ \ 6.811 \\ \hline 49.311 \end{array}$$

7.045 + 2.37

$$\begin{array}{r} 7.045 \\ +\ 2.370 \\ \hline 9.415 \end{array}$$

Copyright 2010-2011 Education.com

Answer Sheet

MATH DECIMALS

Skill Practice 1

Subtracting with Decimals

Solve the following subtraction problems by rewriting each expression vertically and solving. Remember to line up the decimal places when writing the problem vertically.

2.032-0.3

$$\begin{array}{r} 2.032 \\ -\ 0.300 \\ \hline 1.732 \end{array}$$

3.95-1.326

$$\begin{array}{r} 3.950 \\ -\ 1.326 \\ \hline 2.624 \end{array}$$

12.02-9.1

$$\begin{array}{r} 12.02 \\ -\ 9.10 \\ \hline 2.92 \end{array}$$

8.63-2.4

$$\begin{array}{r} 8.63 \\ -\ 2.40 \\ \hline 6.23 \end{array}$$

24.2-15.37

$$\begin{array}{r} 24.20 \\ -\ 15.37 \\ \hline 8.83 \end{array}$$

4.351-3.811

$$\begin{array}{r} 4.351 \\ -\ 3.811 \\ \hline 0.540 \end{array}$$

42.32-0.813

$$\begin{array}{r} 42.320 \\ -\ 0.813 \\ \hline 41.507 \end{array}$$

6.17-1.8

$$\begin{array}{r} 6.17 \\ -\ 1.80 \\ \hline 4.37 \end{array}$$

78.2-13.069

$$\begin{array}{r} 78.200 \\ -\ 13.069 \\ \hline 65.131 \end{array}$$

1.24-1.035

$$\begin{array}{r} 1.240 \\ -\ 1.035 \\ \hline 0.205 \end{array}$$

7.634-6.1

$$\begin{array}{r} 7.634 \\ -\ 6.100 \\ \hline 1.534 \end{array}$$

10.42-3.2

$$\begin{array}{r} 10.420 \\ -\ 3.200 \\ \hline 7.220 \end{array}$$

Copyright 2010-2011 Education.com

Answer Sheet

MATH DECIMALS

Skill Practice 2

Subtracting with Decimals

Solve the following subtraction problems by rewriting each expression vertically and solving. Remember to line up the decimal places when writing the problem vertically.

95.2-5.58

```
  95.20
- 5.58
-------
  89.62
```

8.23-1.257

```
  8.230
- 1.257
-------
  6.973
```

61.3-7.35

```
  61.30
-  7.35
-------
  53.95
```

10.08-9.6

```
  10.08
-  9.60
-------
   0.48
```

7.109-3.3

```
  7.109
- 3.300
-------
  3.809
```

75.3-13.19

```
  75.30
- 13.19
-------
  62.11
```

8.024-6.76

```
  8.024
- 6.760
-------
  1.264
```

18.8-14.52

```
  18.80
- 14.52
-------
  04.28
```

5.6-2.863

```
  5.600
- 2.863
-------
  2.737
```

7.25-6.01

```
  7.25
- 6.01
-------
  1.24
```

25.3-4.192

```
  25.300
-  4.192
--------
  21.108
```

70.5-4.61

```
  70.50
-  4.61
-------
  65.89
```

Copyright 2010-2011 Education.com

Answer Sheet

MATH DECIMALS

Skill Practice 3

Subtracting with Decimals

Solve the following subtraction problems by rewriting each expression vertically and solving. Remember to line up the decimal places when writing the problem vertically.

18.63-2.041

$$\begin{array}{r} 18.630 \\ -\ 2.041 \\ \hline 16.589 \end{array}$$

8.45-6.3

$$\begin{array}{r} 8.45 \\ -\ 6.30 \\ \hline 2.15 \end{array}$$

7.41-.196

$$\begin{array}{r} 7.410 \\ -\ 0.196 \\ \hline 7.214 \end{array}$$

4.215-3.2

$$\begin{array}{r} 4.215 \\ -\ 3.200 \\ \hline 1.015 \end{array}$$

20.12-13.7

$$\begin{array}{r} 20.12 \\ -\ 13.70 \\ \hline 6.42 \end{array}$$

4.2-.429

$$\begin{array}{r} 4.200 \\ -\ 0.429 \\ \hline 3.771 \end{array}$$

126.4-.147

$$\begin{array}{r} 126.400 \\ -\ 0.147 \\ \hline 126.253 \end{array}$$

77.98-15.6

$$\begin{array}{r} 77.98 \\ -\ 15.60 \\ \hline 62.38 \end{array}$$

43.2-12.75

$$\begin{array}{r} 43.20 \\ -\ 12.75 \\ \hline 30.45 \end{array}$$

9.35-3.282

$$\begin{array}{r} 9.350 \\ -\ 3.282 \\ \hline 6.068 \end{array}$$

62.45-3.187

$$\begin{array}{r} 62.450 \\ -\ 3.187 \\ \hline 59.263 \end{array}$$

1.248-1.19

$$\begin{array}{r} 1.248 \\ -\ 1.190 \\ \hline 0.058 \end{array}$$

Copyright 2010-2011 Education.com