Fall into

Fractions

2nd GRADE

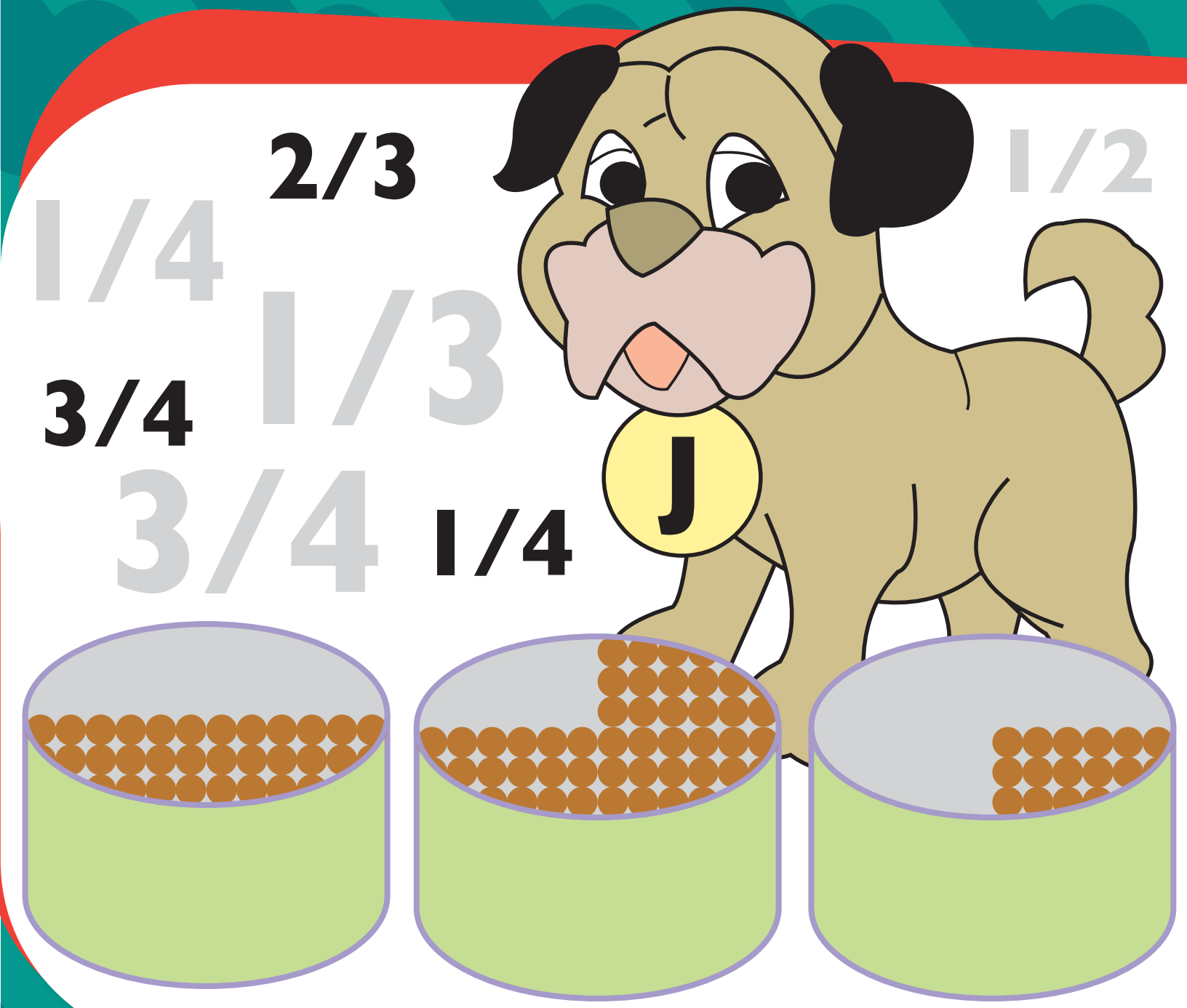

education.com

Table of Contents

Fall into Fractions

Cookie Fractions #1
Cookie Fractions #2
Cookie Fractions #3
Cookie Fractions #4
Cookie Fractions #5
Mission: Fractions #1
Mission: Fractions #2
Mission: Fractions #3
Mission: Fractions #4
Mission: Fractions #5
High Flying Fractions #1
High Flying Fractions #2
High Flying Fractions #3
High Flying Fractions #4
High Flying Fractions #5
Robot Fractions #1
Robot Fractions #2
Robot Fractions #3
Robot Fractions #4
Robot Fractions #5
Feed Cody!
Feed Daisy!
Feed Fido!
Feed Jack!
Feed Lucy!
Mail Call! #1
Mail Call! #2
Mail Call! #3
Mail Call! #4
Mail Call! #5

Certificate of Completion

Want more workbooks? Join Education.com Plus to save time and money.
http://www.education.com/education-plus/

Copyright © 2012 Education.com. All Rights Reserved

COOKIE FRACTIONS #1

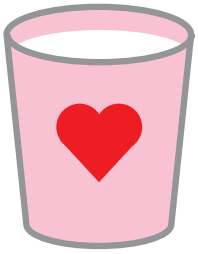

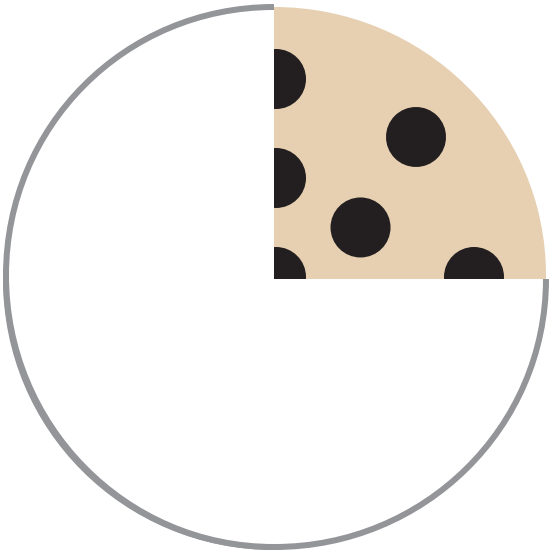

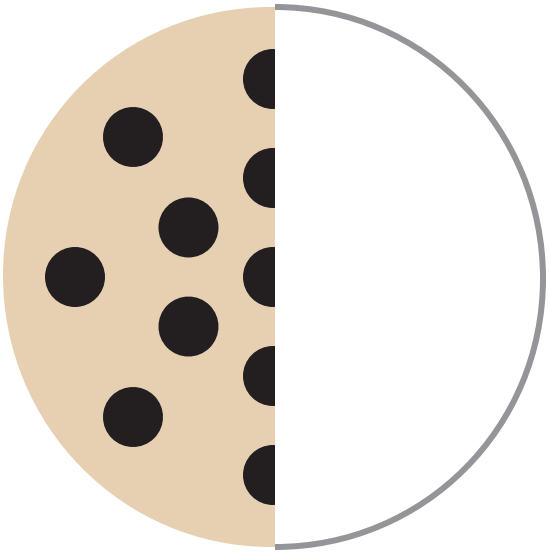

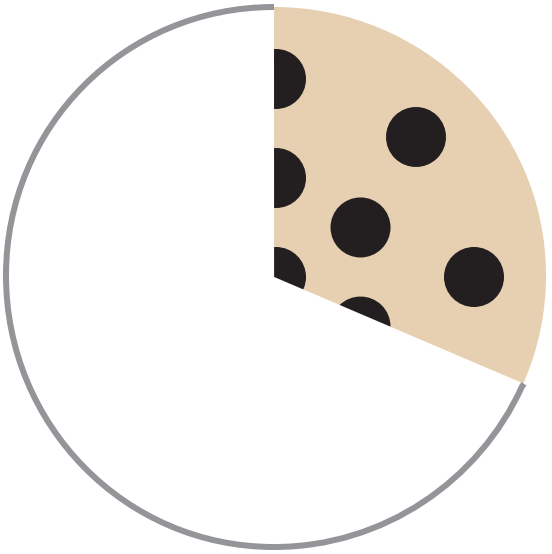

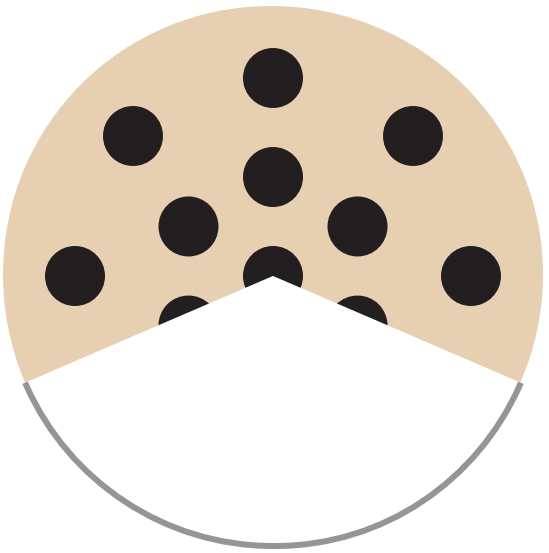

Each cookie shows a fraction: **1/2, 1/3, 2/3 or 1/4.**
Write the correct fraction below each piece of cookie.

Copyright 2011-2012 Education.com

Created by : education.com
www.education.com/worksheets

COOKIE FRACTIONS #2

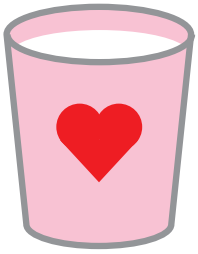

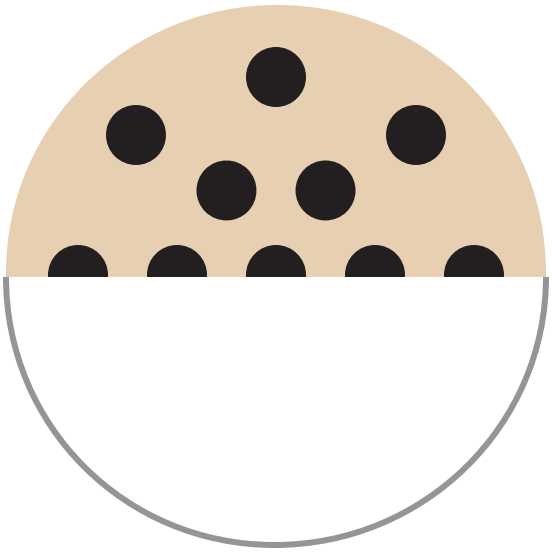

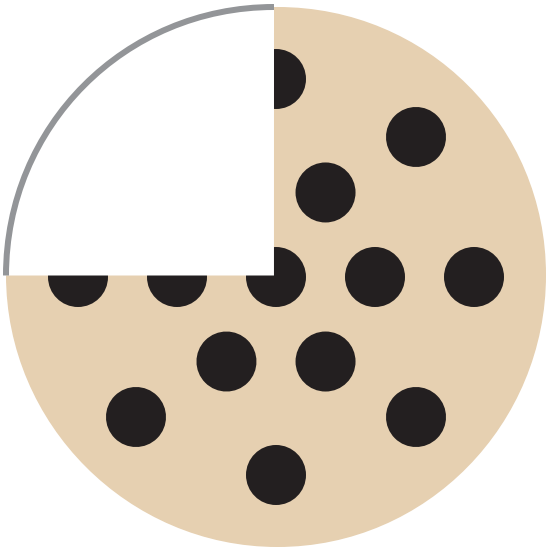

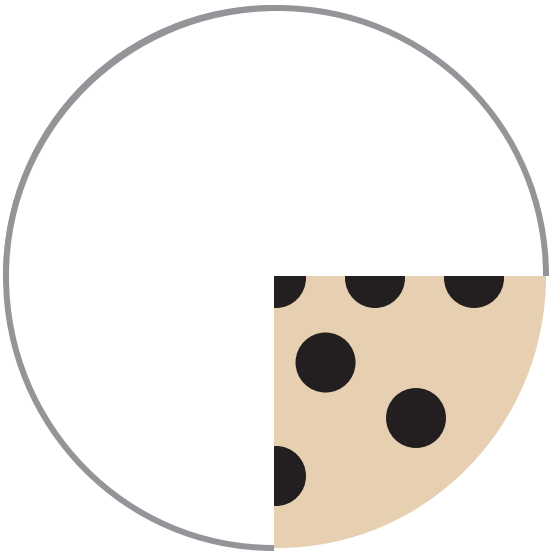

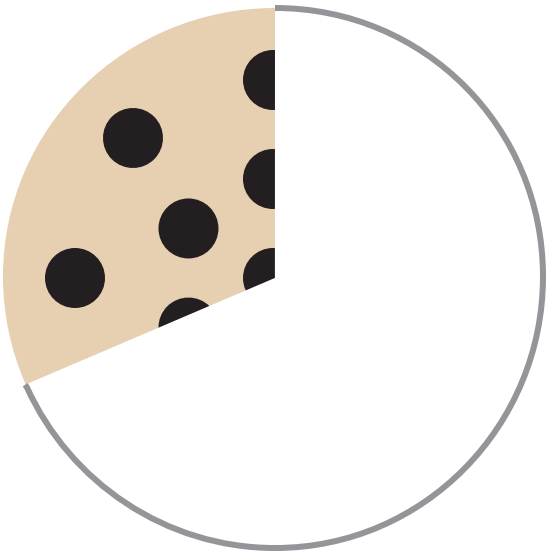

Each cookie shows a fraction: **1/2, 1/3, 1/4 or 3/4.**
Write the correct fraction below each piece of cookie.

Copyright 2011-2012 Education.com

Created by : education.com
www.education.com/worksheets

COOKIE FRACTIONS #3

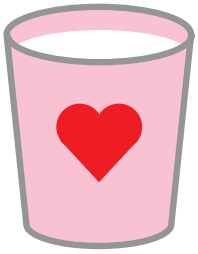

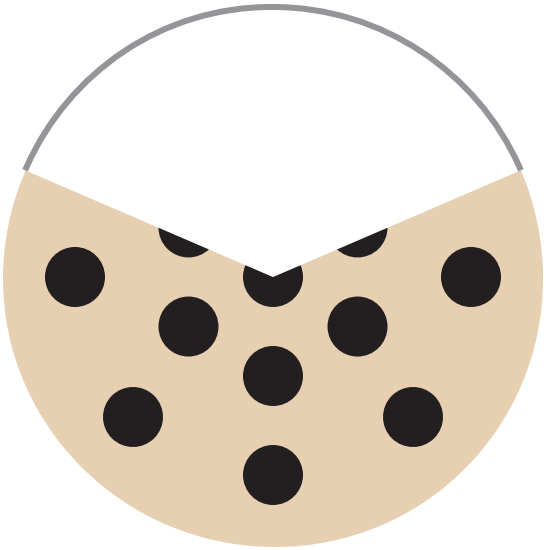

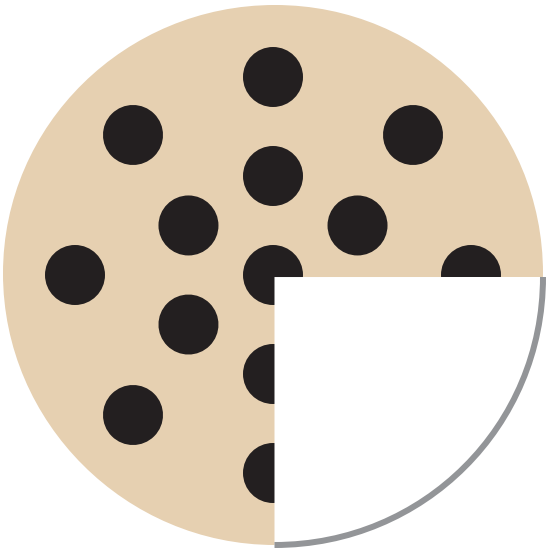

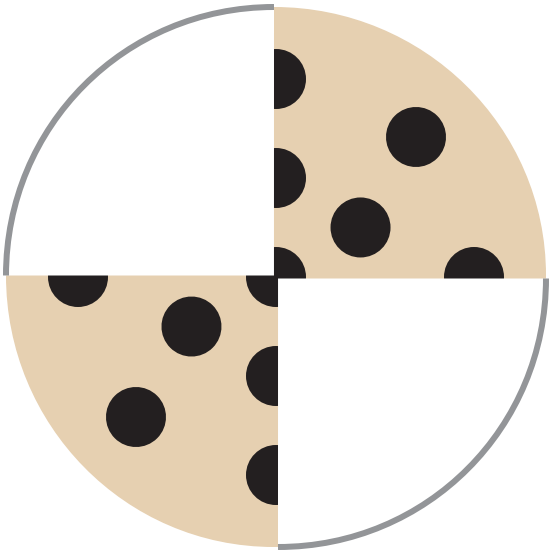

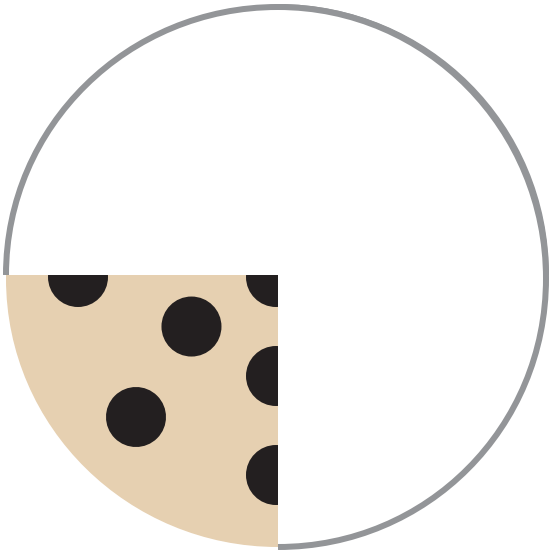

Each cookie shows a fraction: **1/2, 2/3, 1/4 or 3/4.**
Write the correct fraction below each piece of cookie.

Copyright 2011-2012 Education.com

Created by : education.com
www.education.com/worksheets

COOKIE FRACTIONS #4

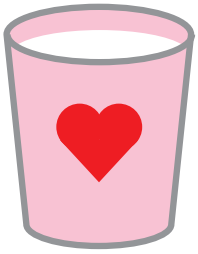

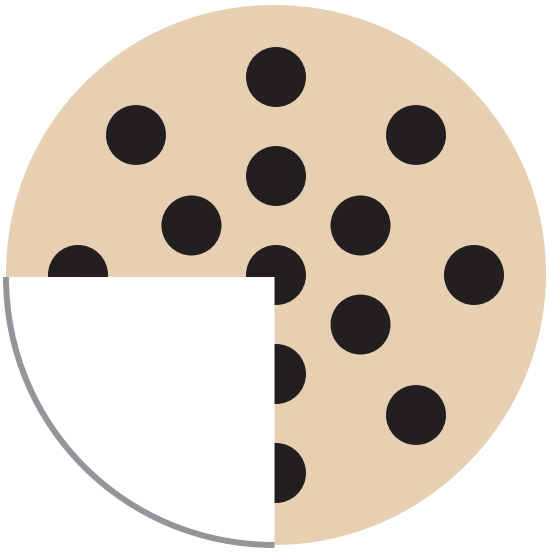

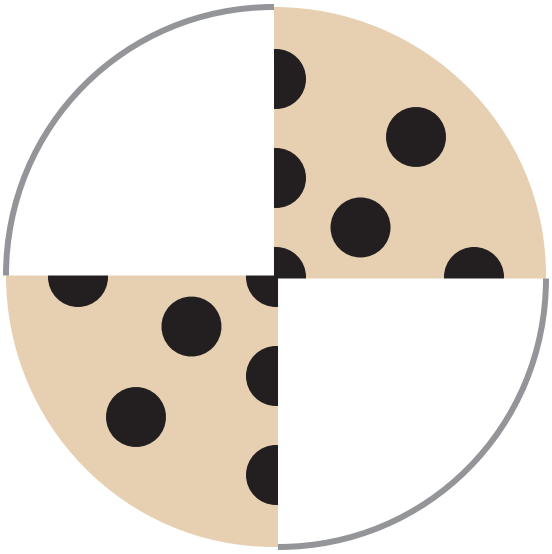

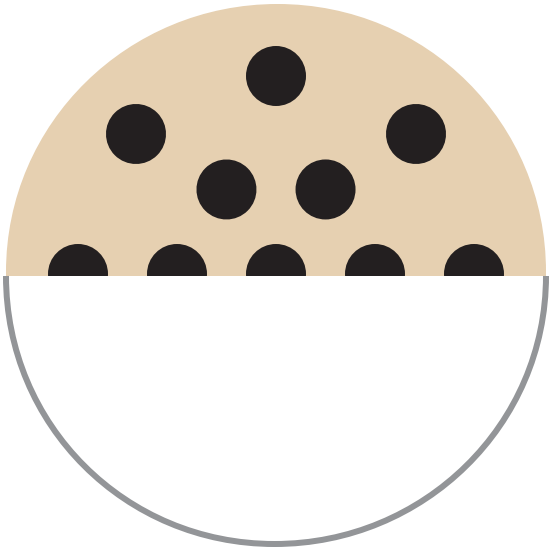

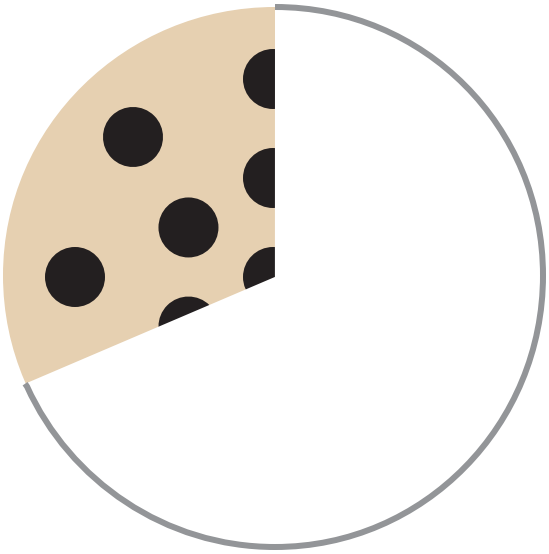

Each cookie shows a fraction: **1/2, 1/3 or 3/4.**
Write the correct fraction below each piece of cookie.

Copyright 2011-2012 Education.com

Created by : education.com
www.education.com/worksheets

COOKIE FRACTIONS #5

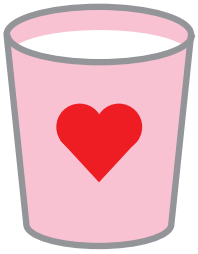

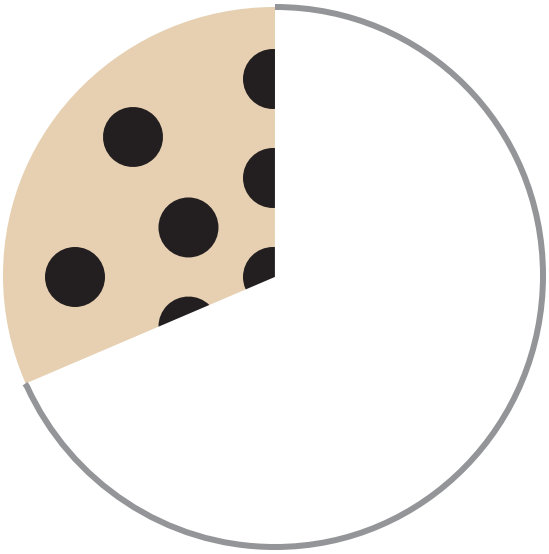

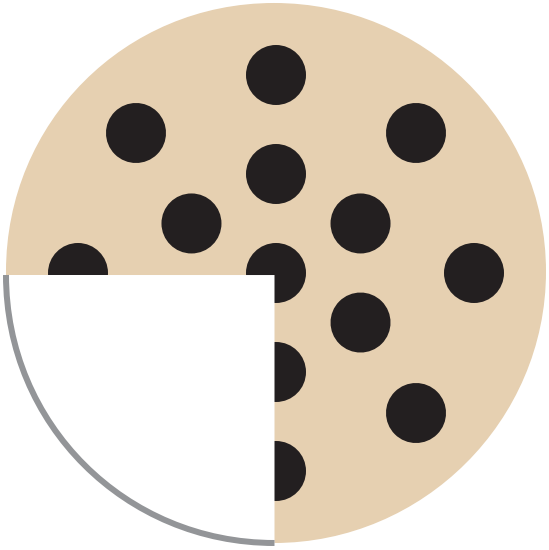

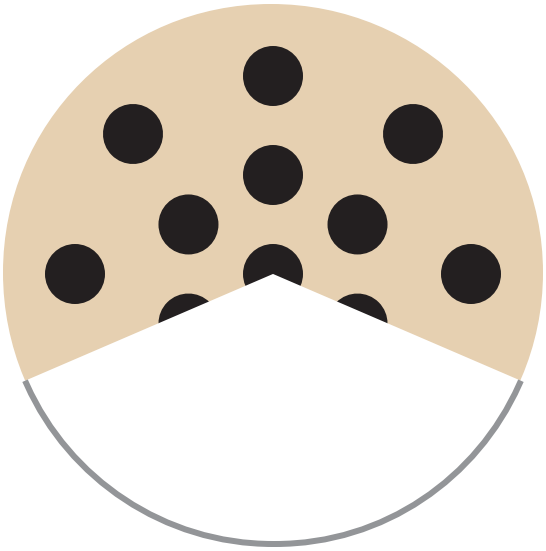

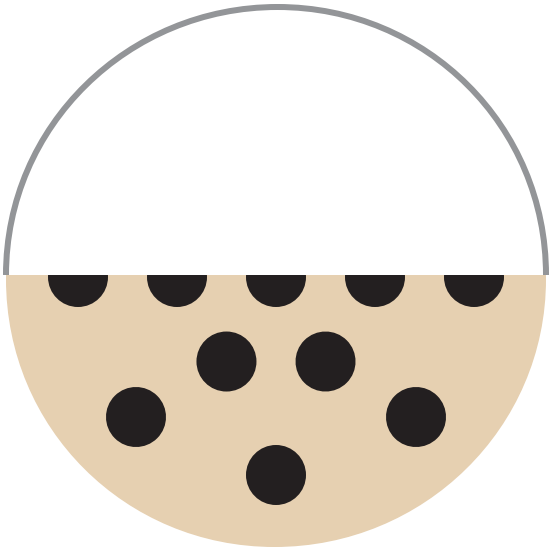

Each cookie shows a fraction: **1/2, 1/3, 2/3 or 3/4.**
Write the correct fraction below each piece of cookie.

Copyright 2011-2012 Education.com

Created by : education.com
www.education.com/worksheets

MISSION: FRACTIONS

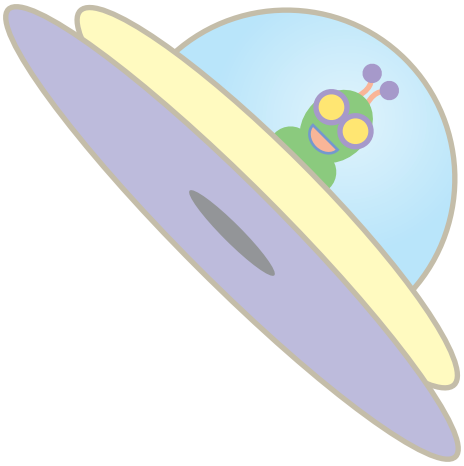

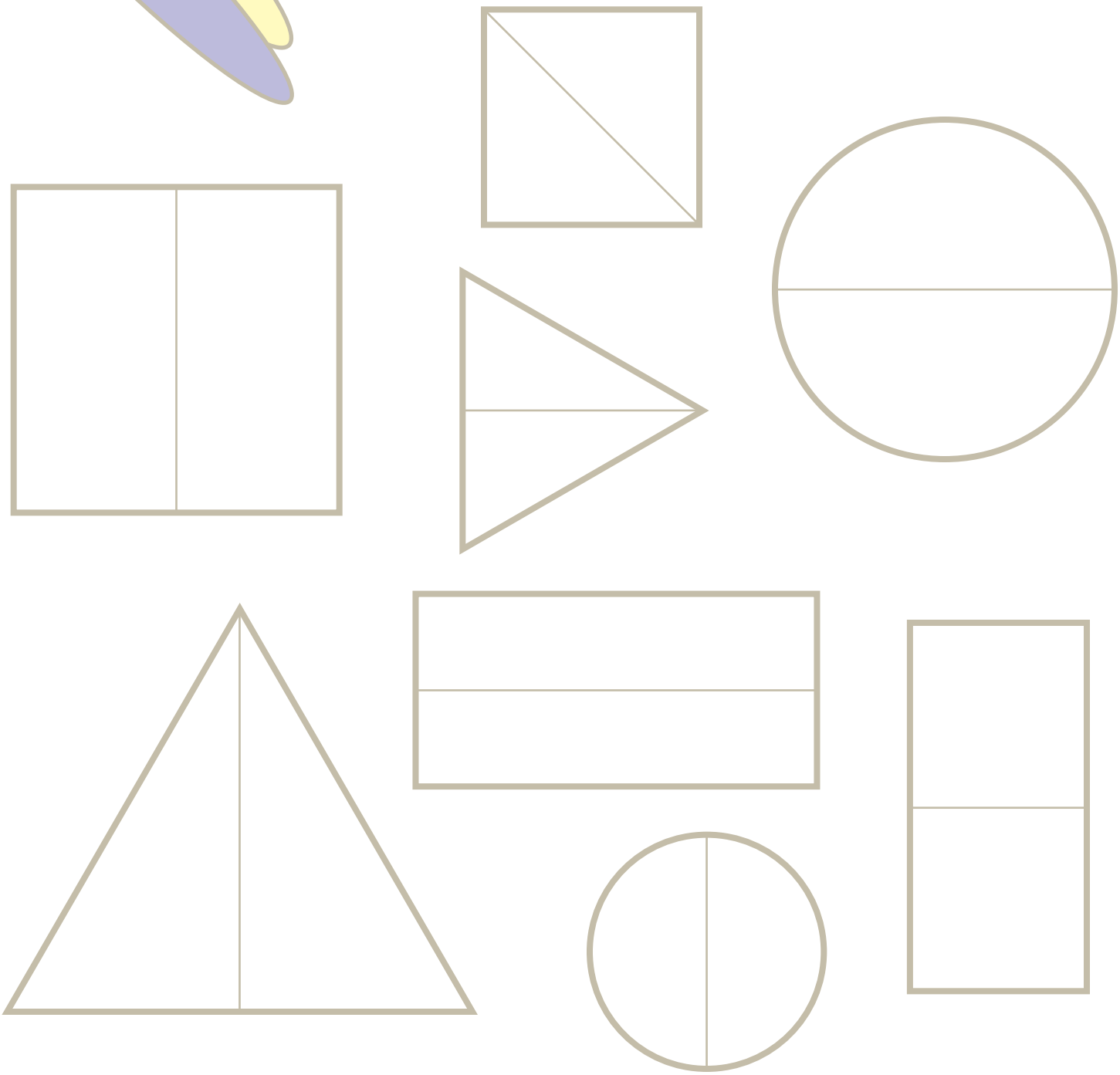

THIS CURIOUS LITTLE ALIEN HAS COME TO OUR GALAXY IN SEARCH OF FRACTIONS. COLOR EACH SHAPE BELOW 1/2 RED & 1/2 BLUE. GOOD LUCK!

education.com Copyright © 2011-2012 by Education.com

MISSION: FRACTIONS

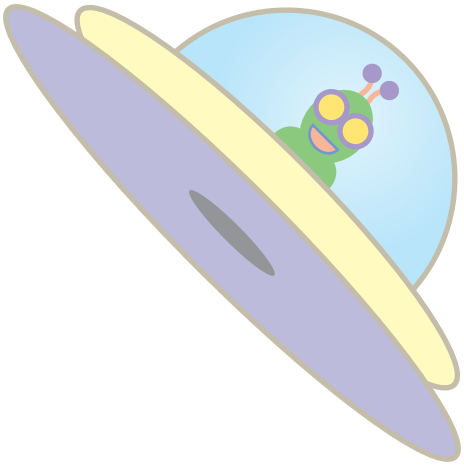

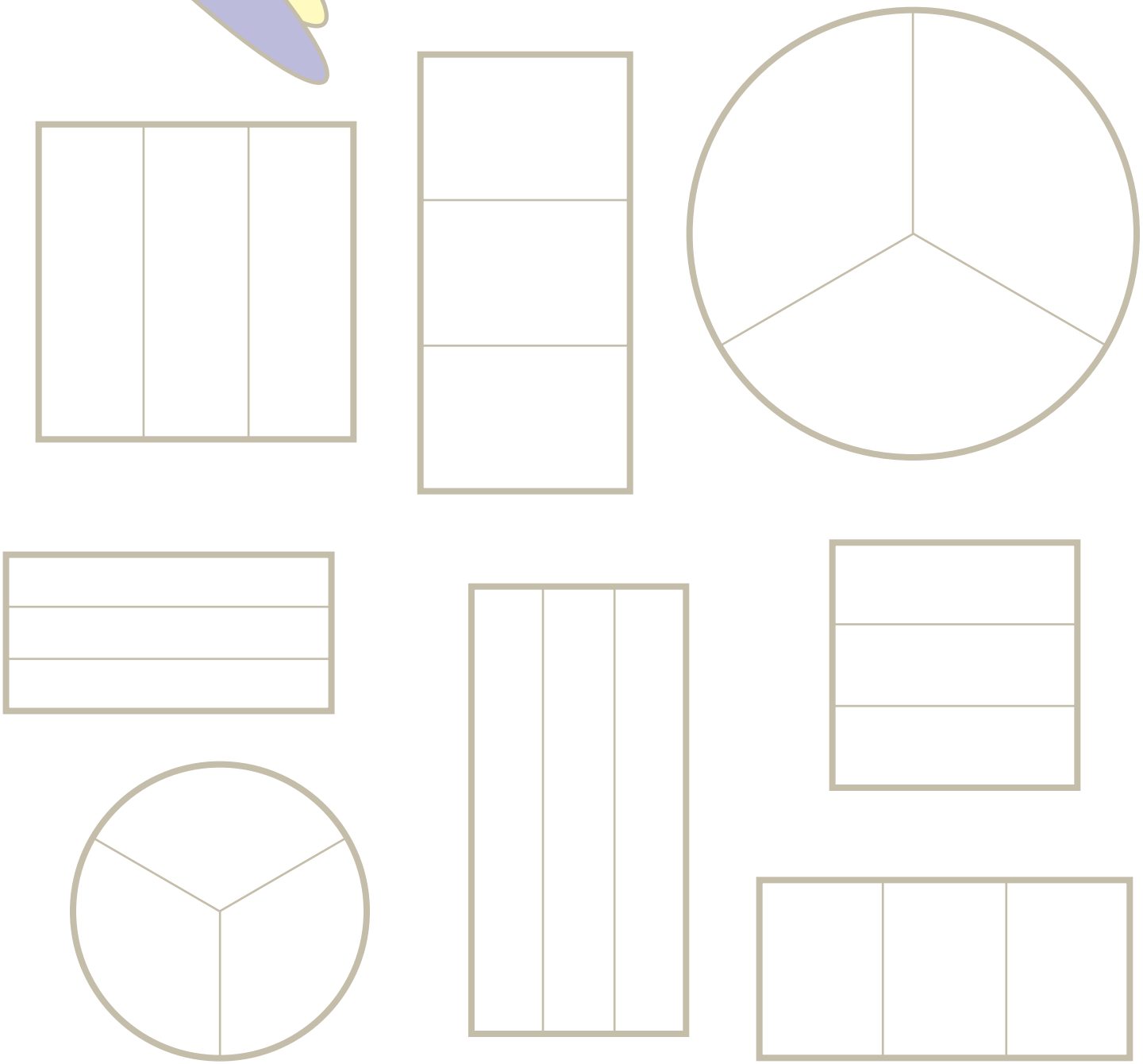

THIS CURIOUS LITTLE ALIEN HAS COME TO OUR GALAXY IN SEARCH OF FRACTIONS. COLOR EACH SHAPE BELOW 1/3 RED, 1/3 BLUE & 1/3 YELLOW. GOOD LUCK!

education.com Copyright © 2011-2012 by Education.com

MISSION: FRACTIONS

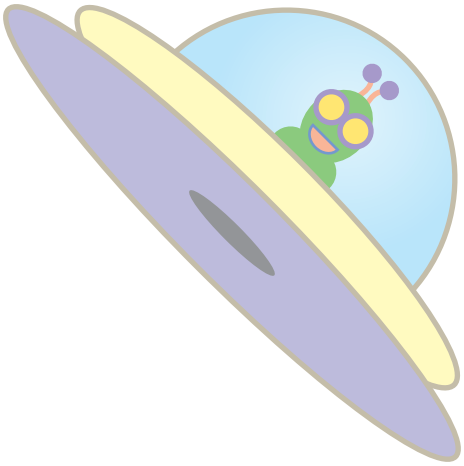

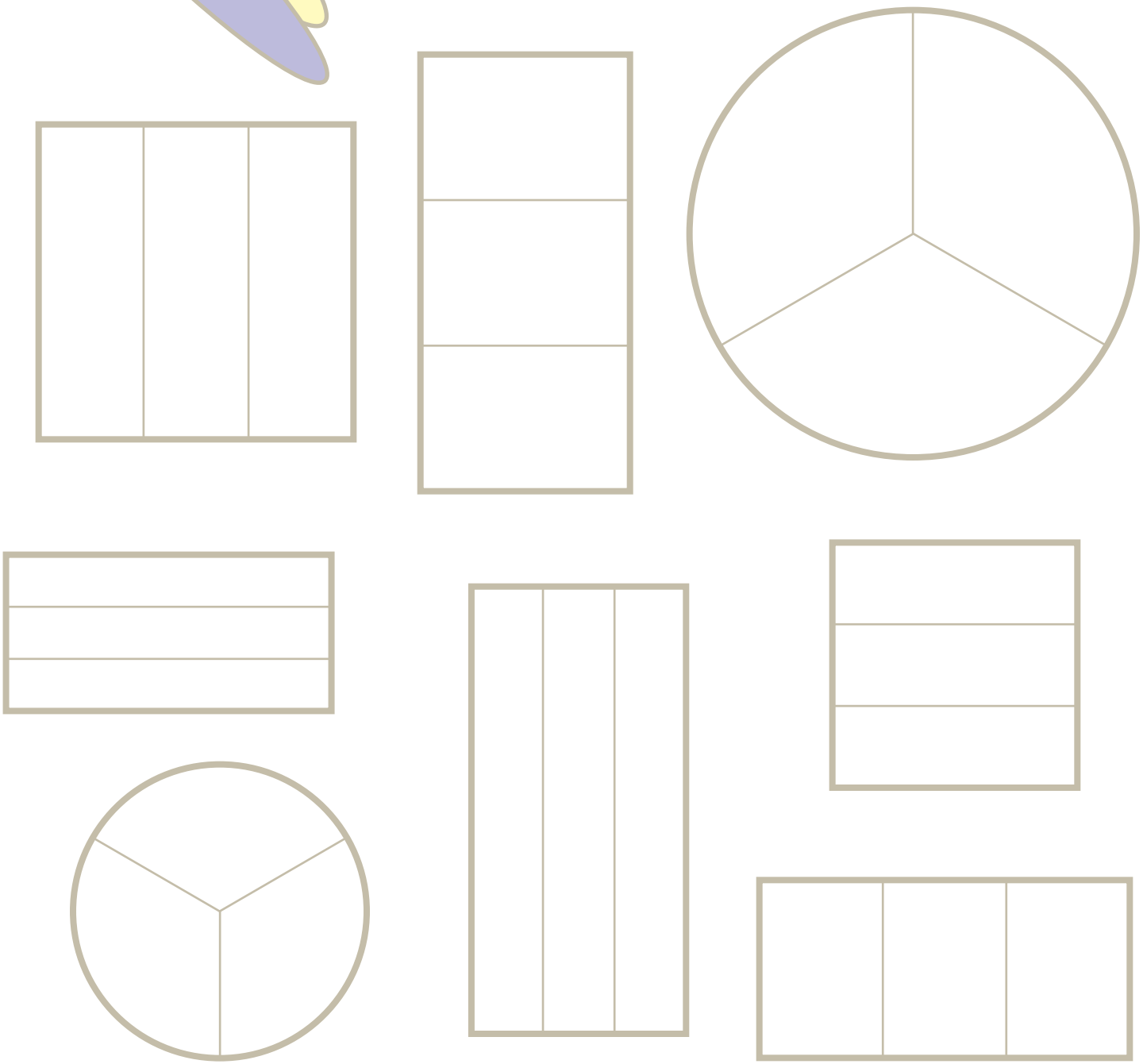

THIS CURIOUS LITTLE ALIEN HAS COME TO OUR GALAXY IN SEARCH OF FRACTIONS. COLOR EACH SHAPE BELOW 1/3 RED & 2/3 BLUE. GOOD LUCK!

education.com Copyright © 2011-2012 by Education.com

MISSION: FRACTIONS

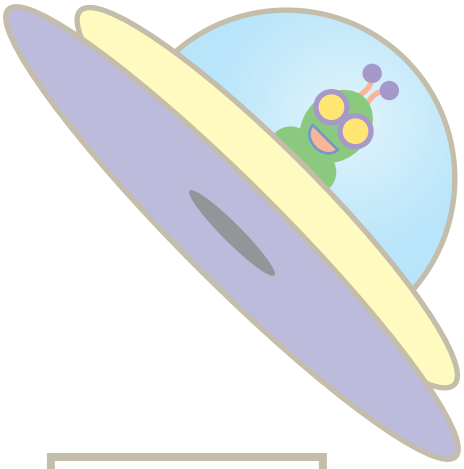

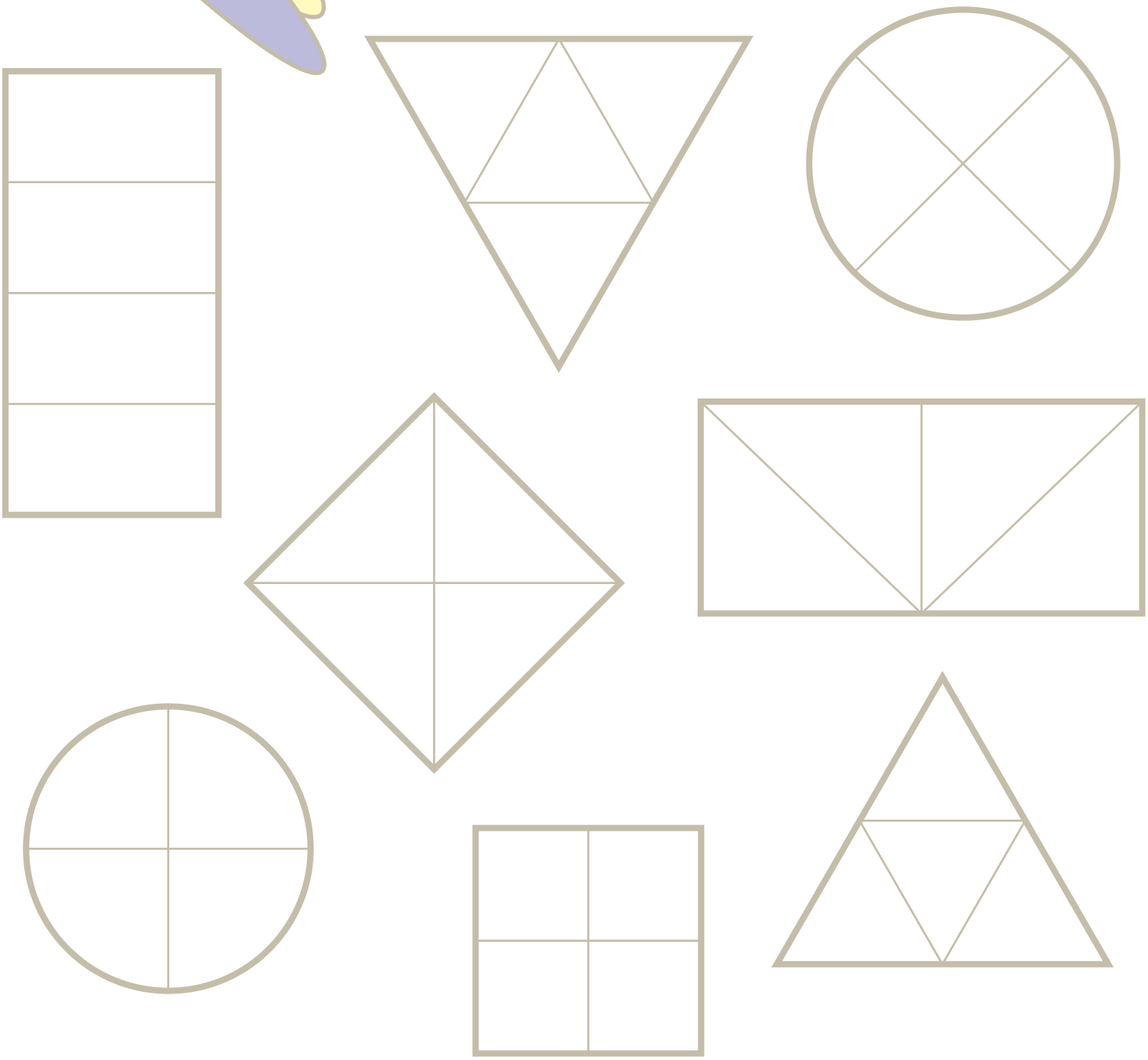

THIS CURIOUS LITTLE ALIEN HAS COME TO OUR GALAXY IN SEARCH OF FRACTIONS. COLOR EACH SHAPE BELOW 1/4 RED, 1/4 BLUE, 1/4 YELLOW & 1/4 GREEN. GOOD LUCK!

education.com Copyright © 2011-2012 by Education.com

More worksheets at www.education.com/worksheets

MISSION: FRACTIONS

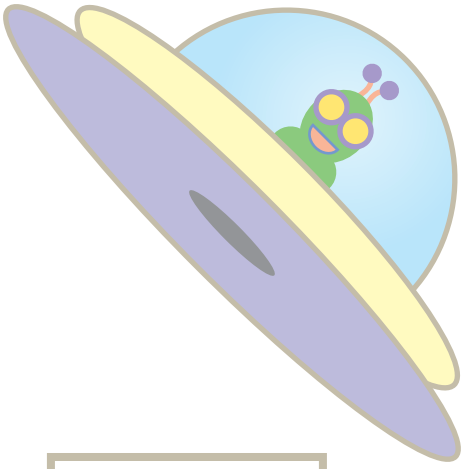

THIS CURIOUS LITTLE ALIEN HAS COME TO OUR GALAXY IN SEARCH OF FRACTIONS. COLOR EACH SHAPE BELOW 1/4 RED & 3/4 BLUE. GOOD LUCK!

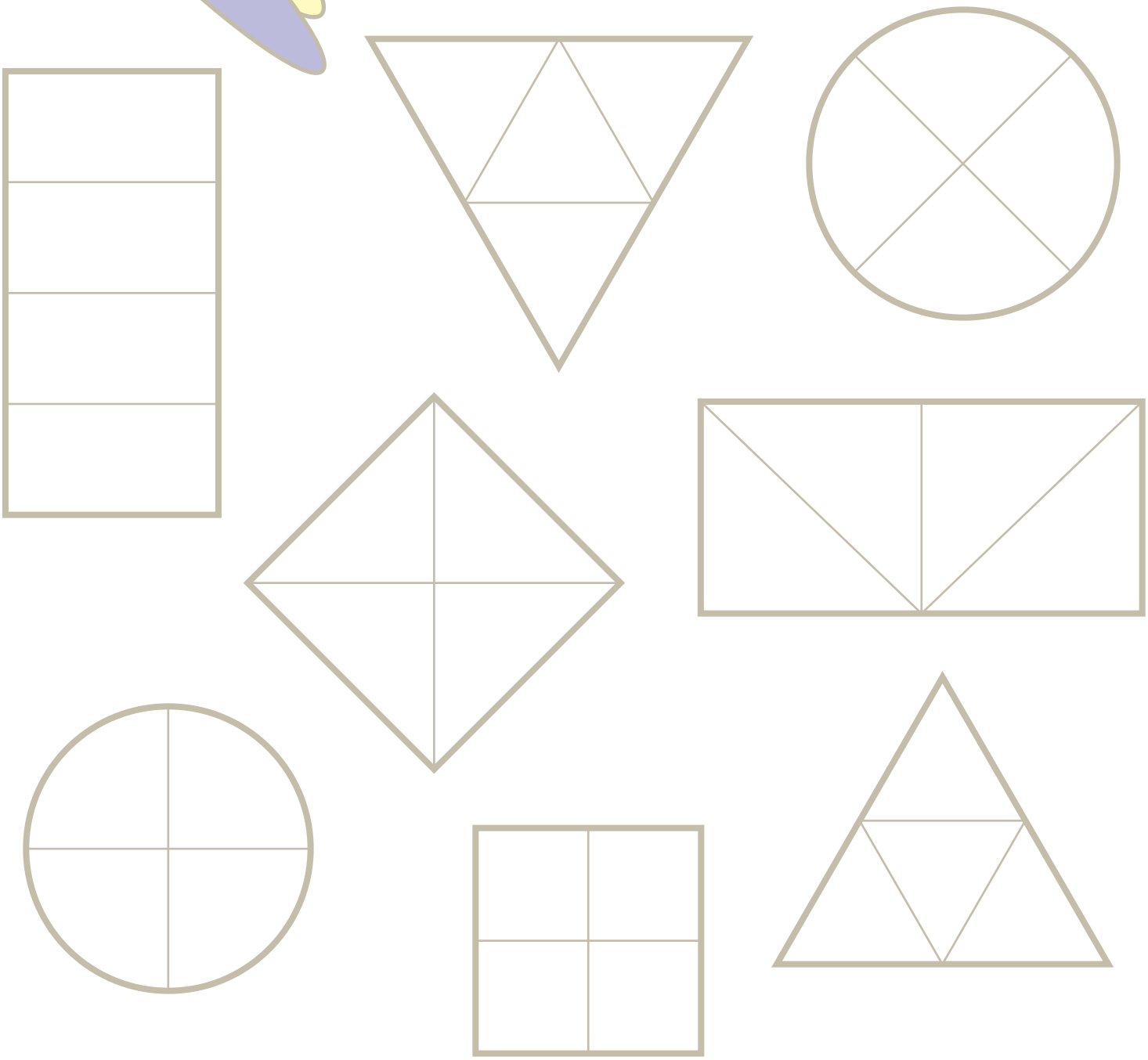

education.com Copyright © 2011-2012 by Education.com

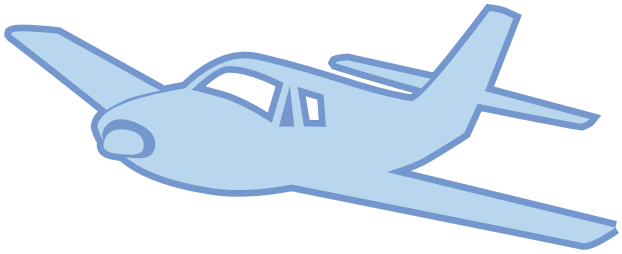

HIGH FLYING FRACTIONS #1

PREPARE FOR TAKE OFF!

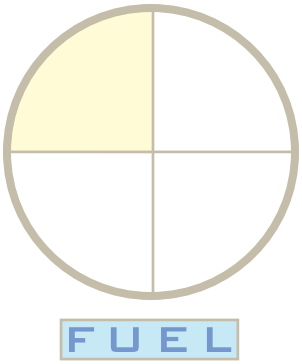

Time to fill up the fuel tank. How much more fuel is needed to fill the tank? Circle the correct answer.

1/2

1/4

3/4

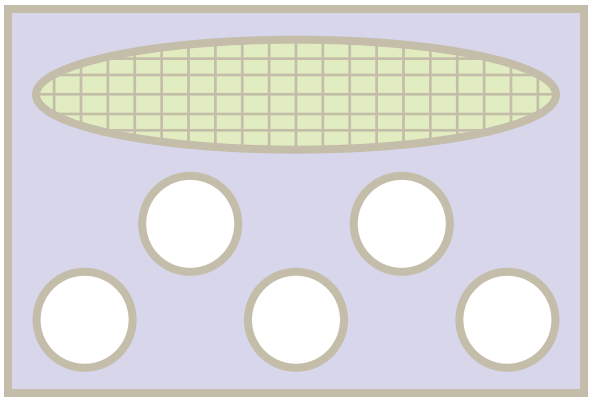

Let's set the instruments for the flight. Color in 1/5 of the buttons on the control panel.

It's a tough day for flying! Cross out 1/3 of the storm clouds to make it back home safely.

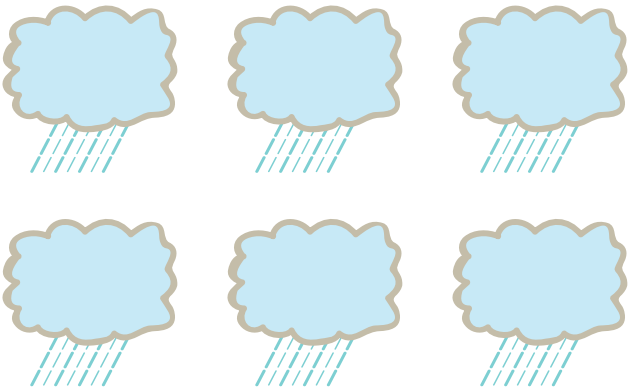

Now bring the plane in for a landing. Circle the runway below that is half full.

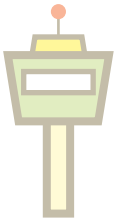

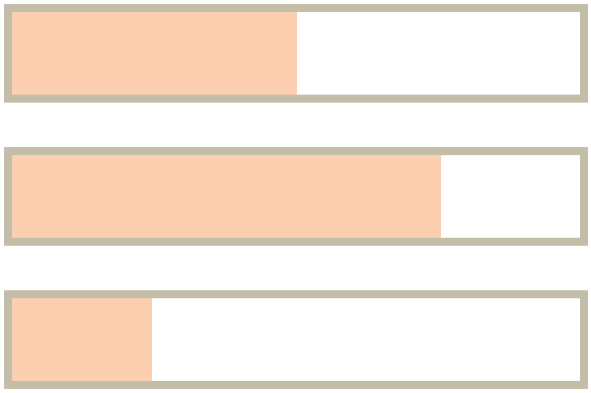

education.com Copyright © 2011-2012 by Education.com

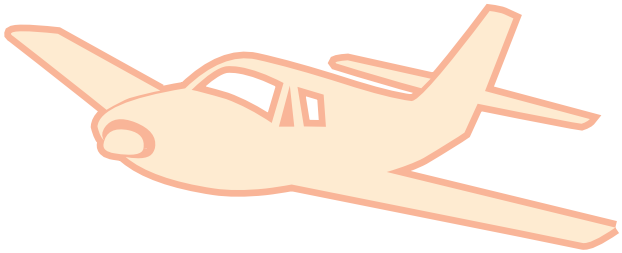

HIGH FLYING FRACTIONS #2

PREPARE FOR TAKE OFF!

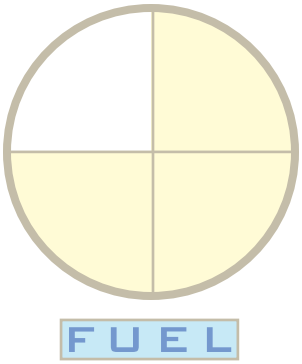

Time to fill up the fuel tank. How much more fuel is needed to fill the tank? Circle the correct answer.

1/2

1/4

3/4

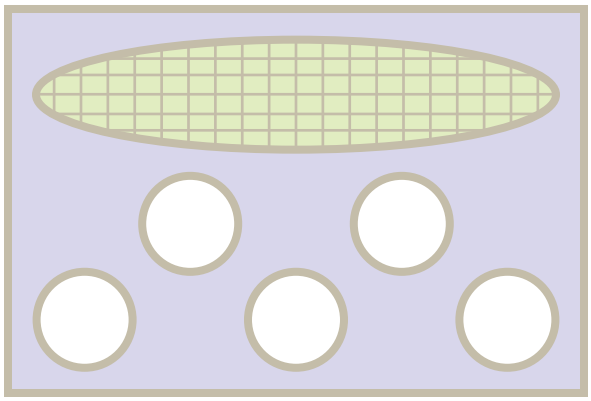

Let's set the instruments for the flight. Color in 2/5 of the buttons on the control panel.

It's a tough day for flying! Cross out 2/3 of the storm clouds to make it back home safely.

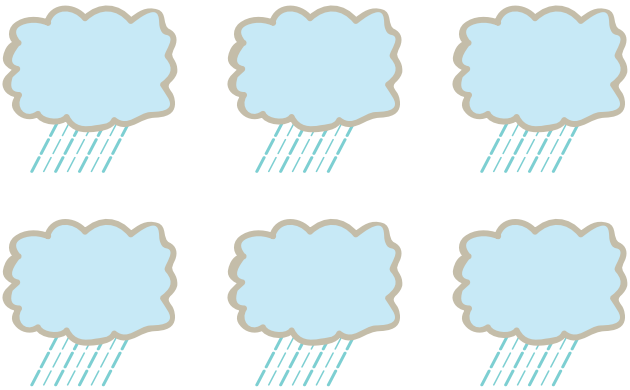

Now bring the plane in for a landing. Circle the runway below that is 1/3 full.

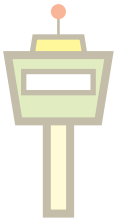

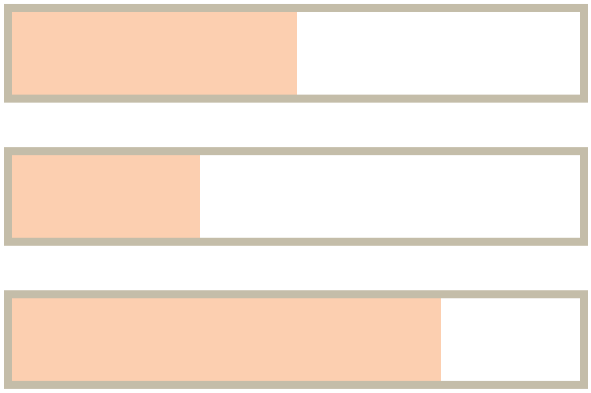

education.com Copyright © 2011-2012 by Education.com

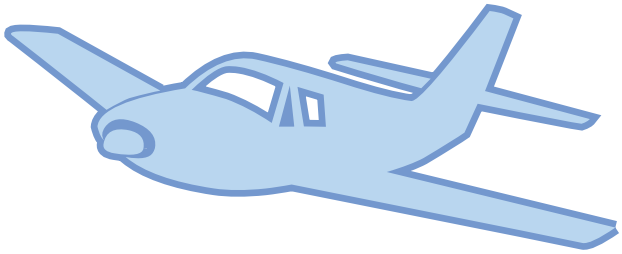

HIGH FLYING FRACTIONS #3

PREPARE FOR TAKE OFF!

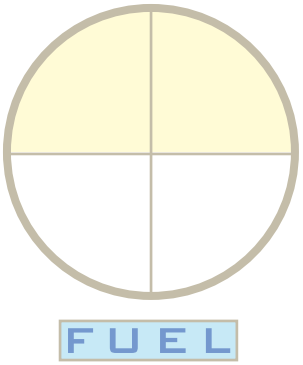

Time to fill up the fuel tank. How much more fuel is needed to fill the tank? Circle the correct answer.

1/2

1/4

3/4

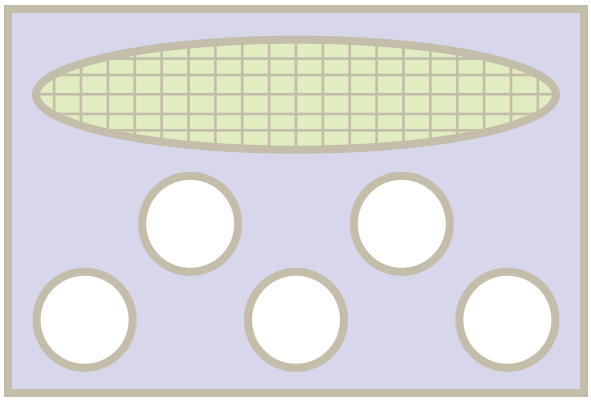

Let's set the instruments for the flight. Color in 3/5 of the buttons on the control panel.

It's a tough day for flying! Cross out 5/6 of the storm clouds to make it back home safely.

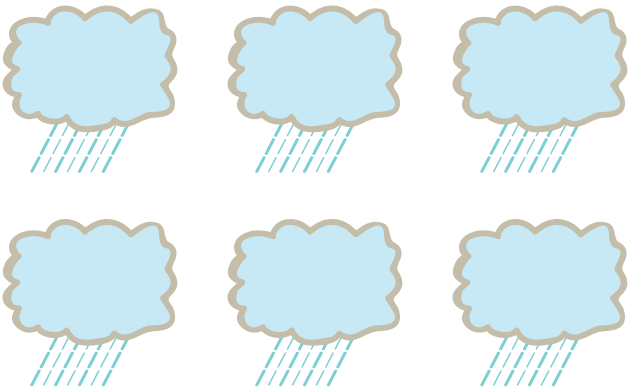

Now bring the plane in for a landing. Circle the runway below that is 2/3 full.

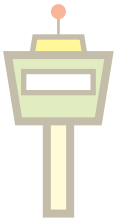

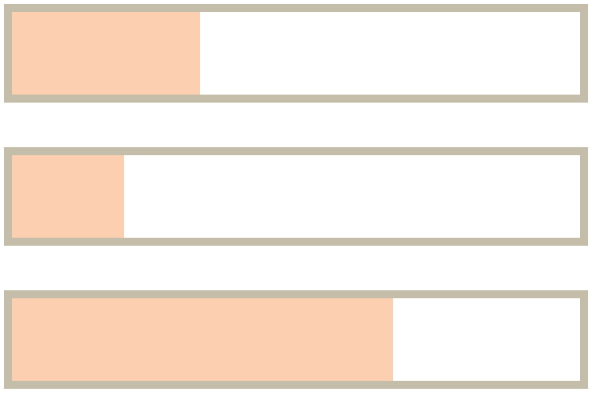

education.com Copyright © 2011-2012 by Education.com

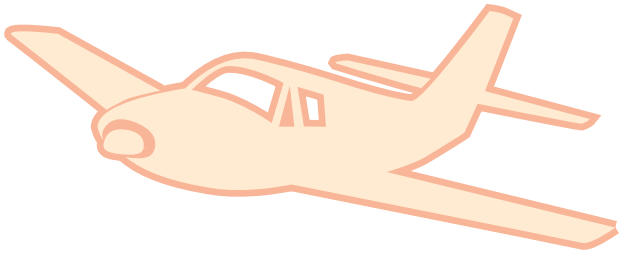

HIGH FLYING FRACTIONS #4

PREPARE FOR TAKE OFF!

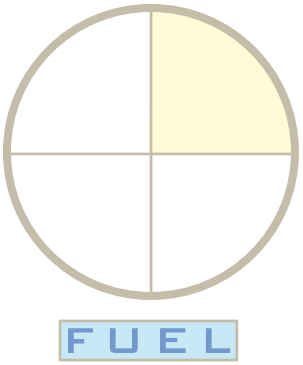

Time to fill up the fuel tank. How much more fuel is needed to fill the tank? Circle the correct answer.

1/2

1/4

3/4

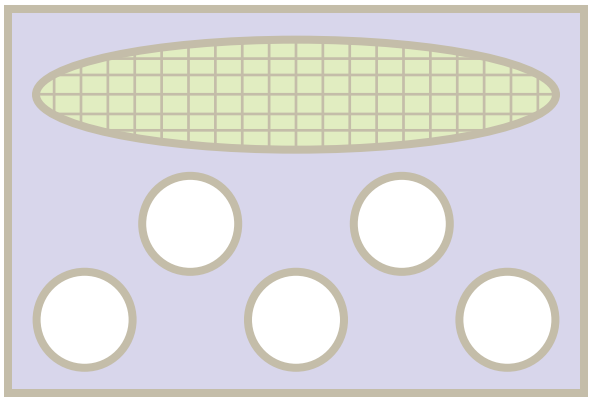

Let's set the instruments for the flight. Color in 4/5 of the buttons on the control panel.

It's a tough day for flying! Cross out 1/6 of the storm clouds to make it back home safely.

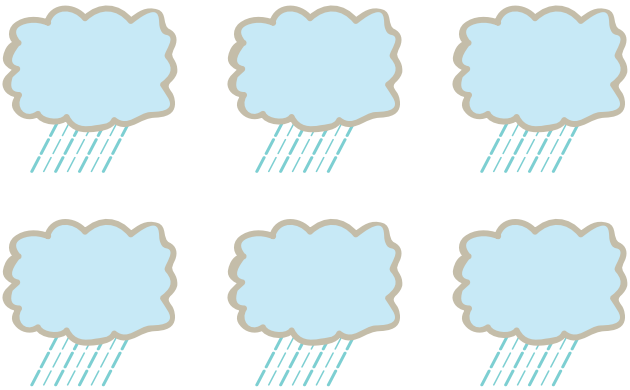

Now bring the plane in for a landing. Circle the runway below that is 1/4 full.

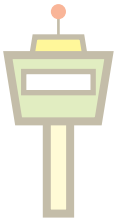

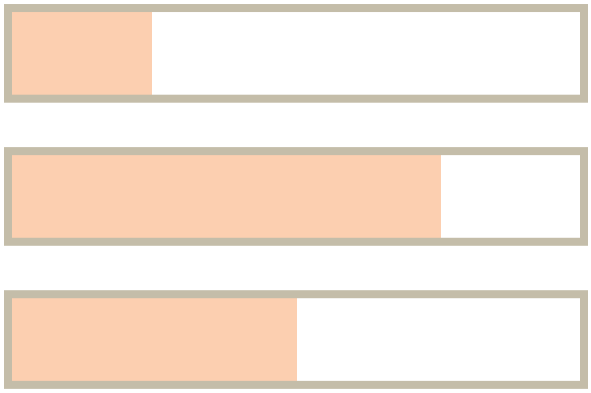

education.com Copyright © 2011-2012 by Education.com

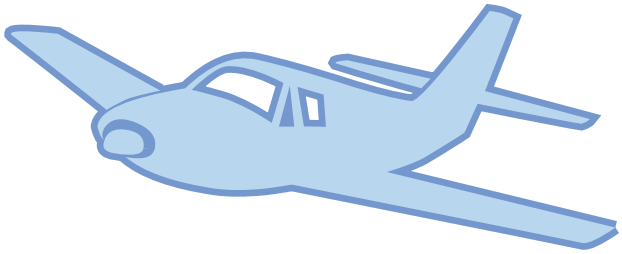

HIGH FLYING FRACTIONS #5

PREPARE FOR TAKE OFF!

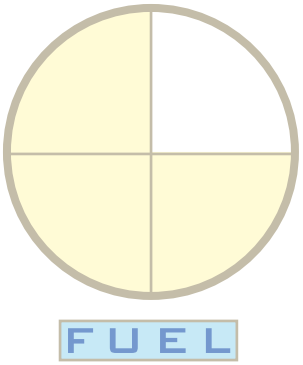

Time to fill up the fuel tank. How much more fuel is needed to fill the tank? Circle the correct answer.

1/2

1/4

3/4

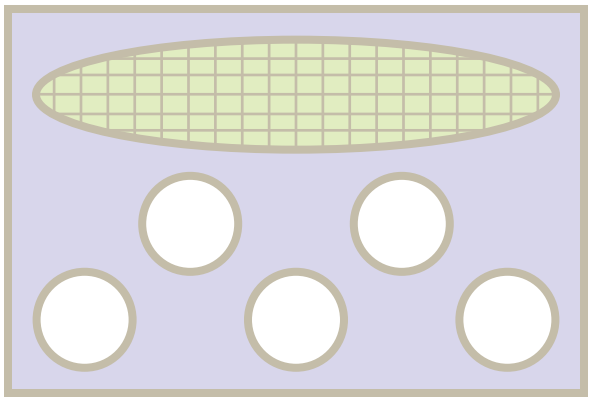

Let's set the instruments for the flight. Color in 1/5 of the buttons on the control panel.

It's a tough day for flying! Cross out 5/6 of the storm clouds to make it back home safely.

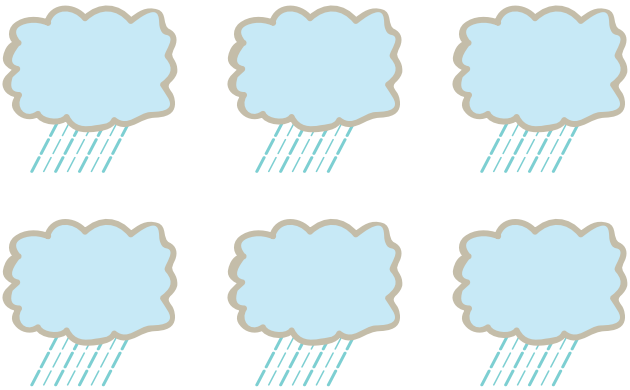

Now bring the plane in for a landing. Circle the runway below that is 3/4 full.

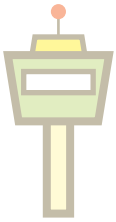

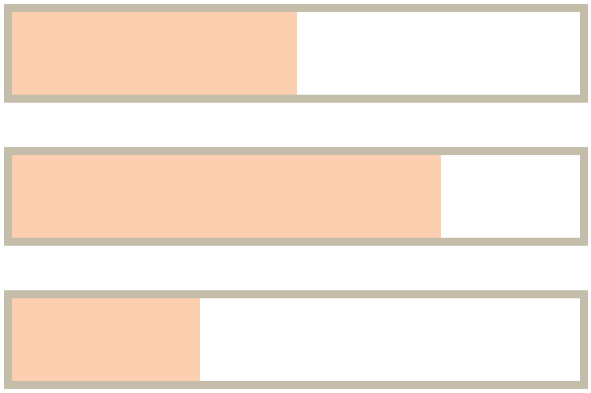

education.com Copyright © 2011-2012 by Education.com

ROBOT FRACTIONS #1

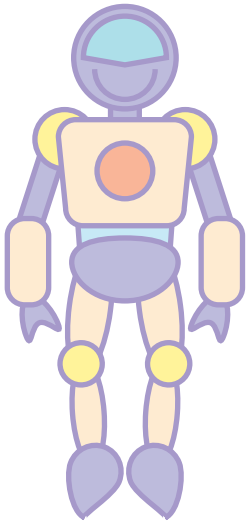

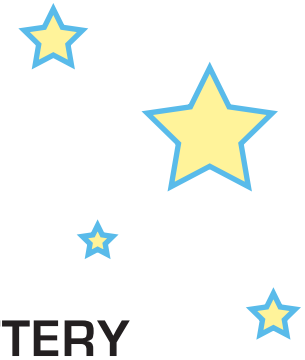

REX THE ROBOT is ready to blast off for home! Power up his equipment by coloring in the correct fractions using the key below.

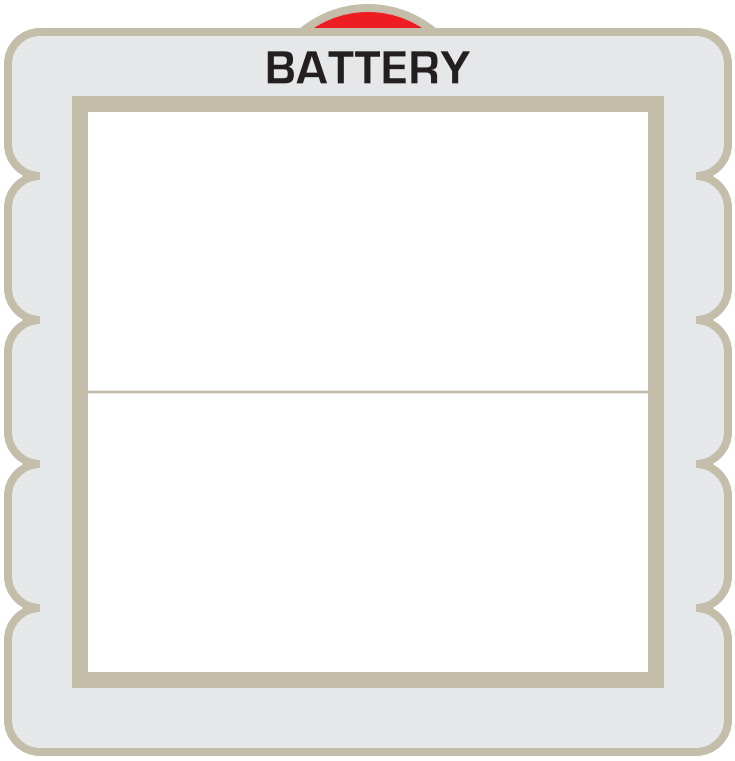

Color the BATTERY
1/2 Red & 1/2 Blue

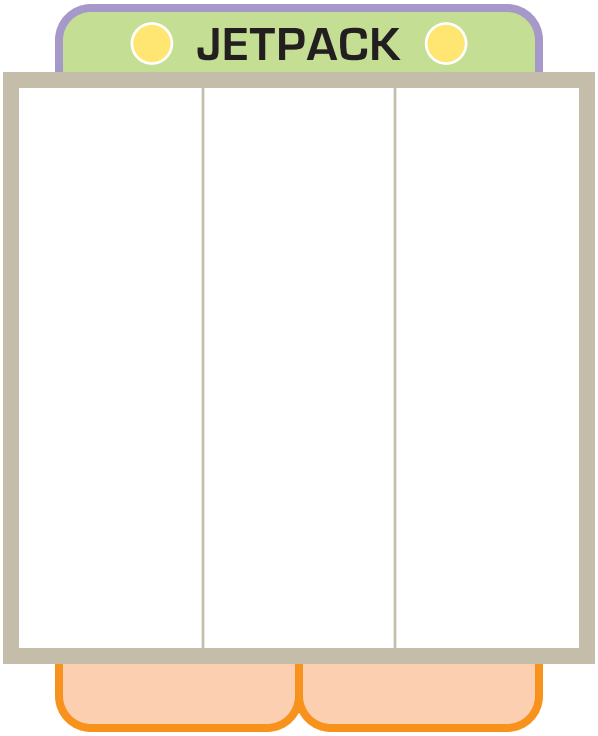

Color the JETPACK
1/3 Yellow & 2/3 Green

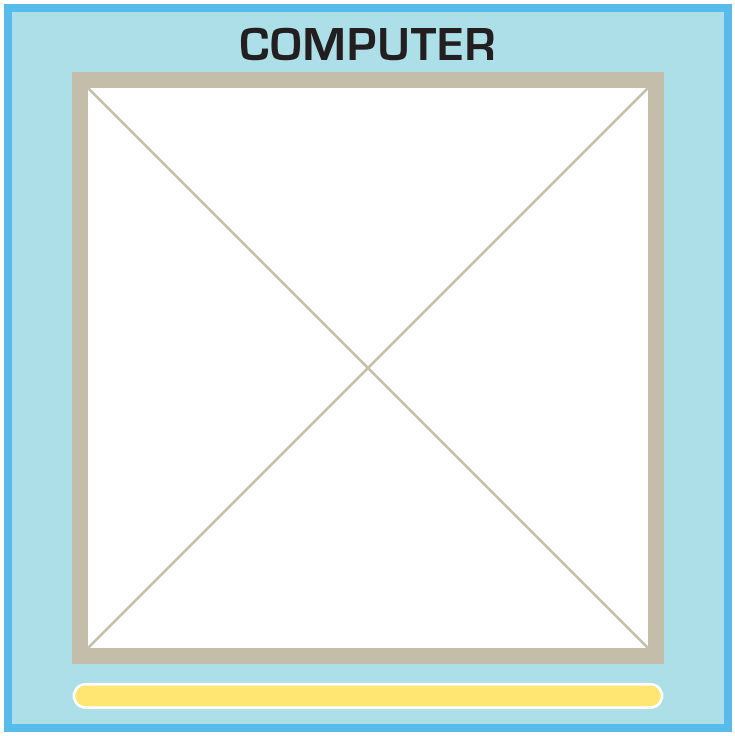

Color the COMPUTER
1/4 Orange & 3/4 Purple

education.com Copyright © 2011-2012 by Education.com

ROBOT FRACTIONS #2

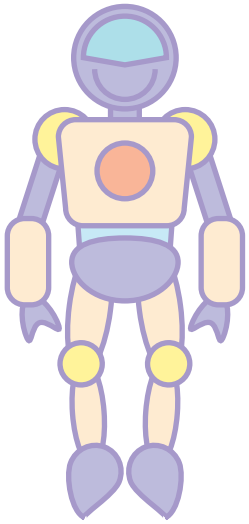

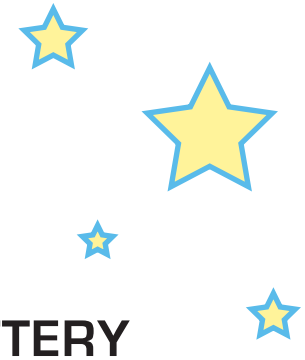

REX THE ROBOT is ready to blast off for home! Power up his equipment by coloring in the correct fractions using the key below.

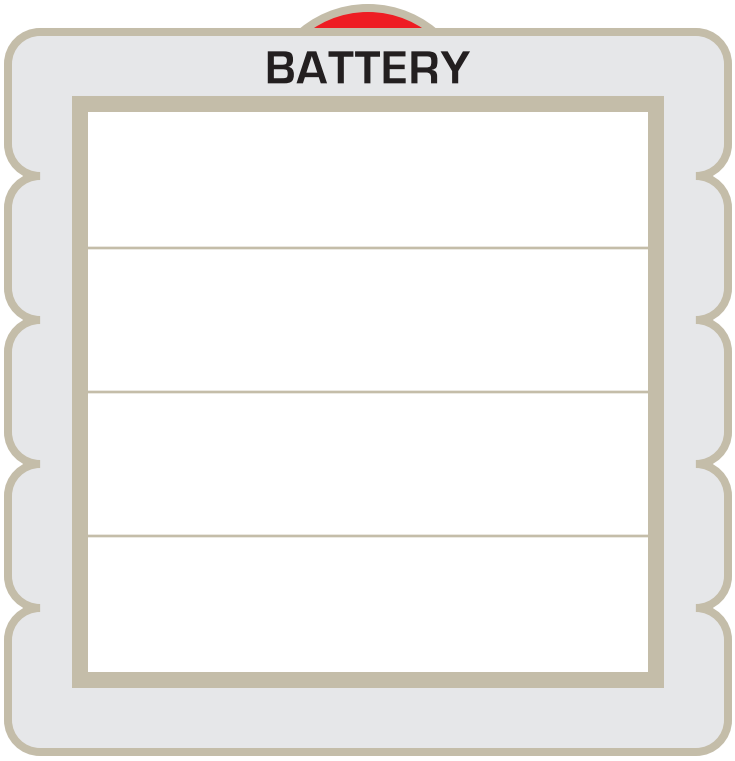

Color the BATTERY
1/4 Red & 3/4 Blue

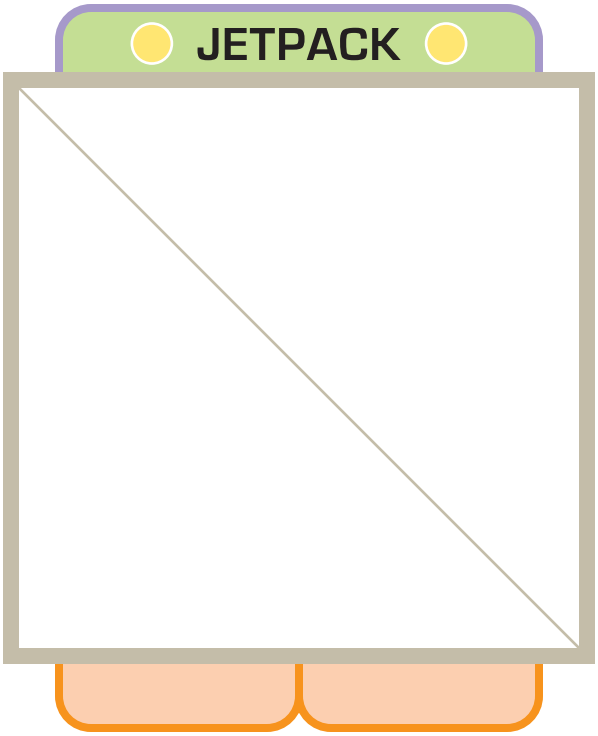

Color the JETPACK
1/2 Yellow & 1/2 Green

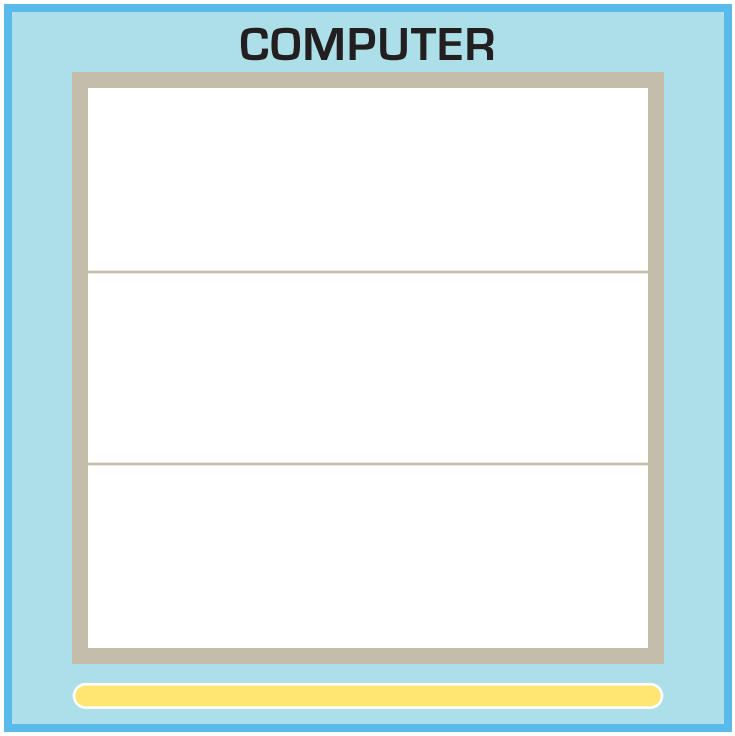

Color the COMPUTER
1/3 Orange & 2/3 Purple

education.com Copyright © 2011-2012 by Education.com

ROBOT FRACTIONS #3

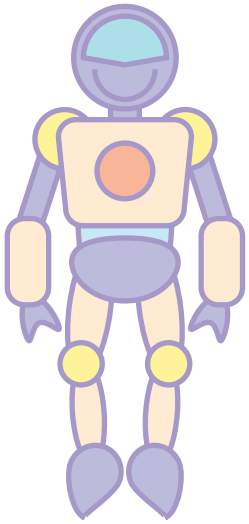

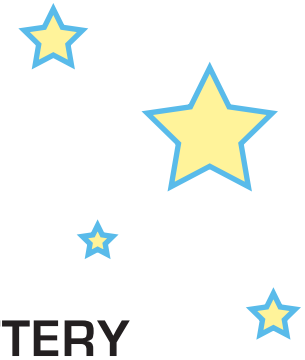

REX THE ROBOT is ready to blast off for home! Power up his equipment by coloring in the correct fractions using the key below.

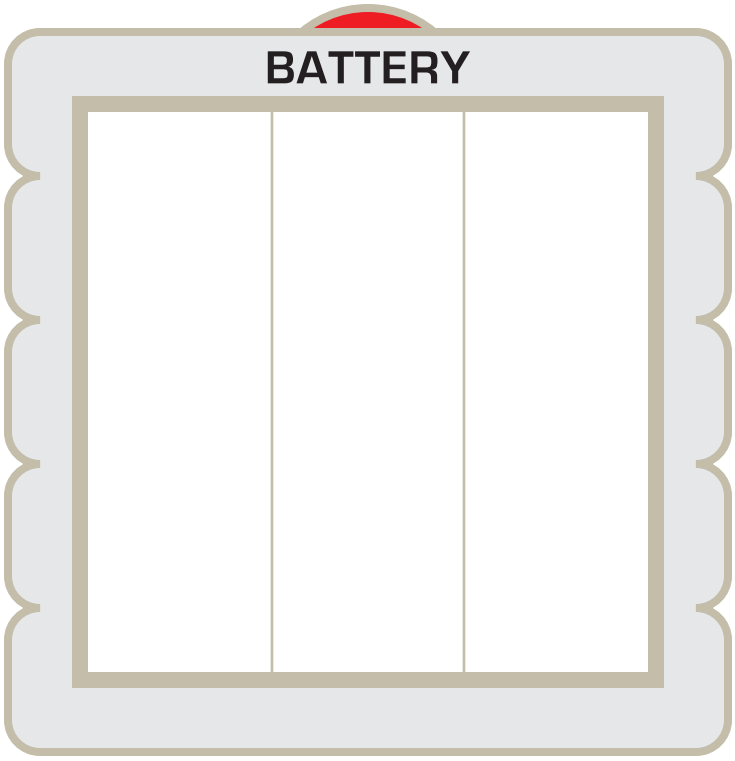

Color the BATTERY
1/3 Red & 2/3 Blue

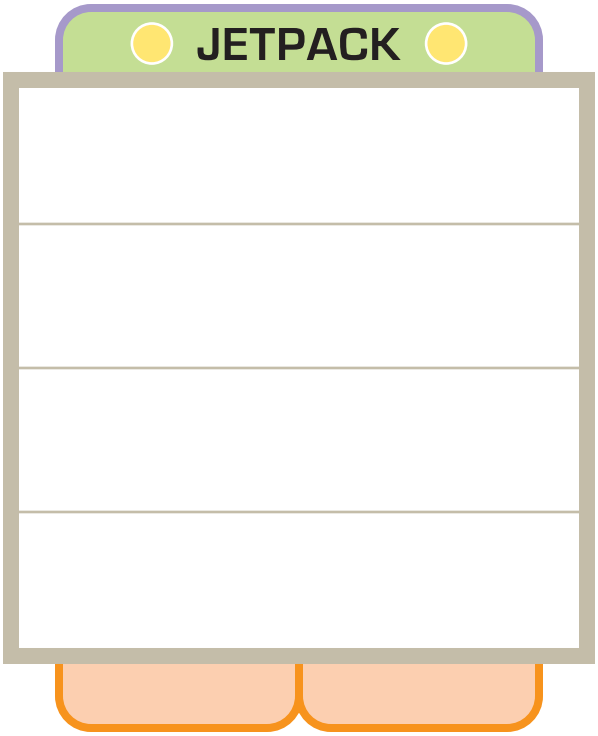

Color the JETPACK
1/4 Yellow & 3/4 Green

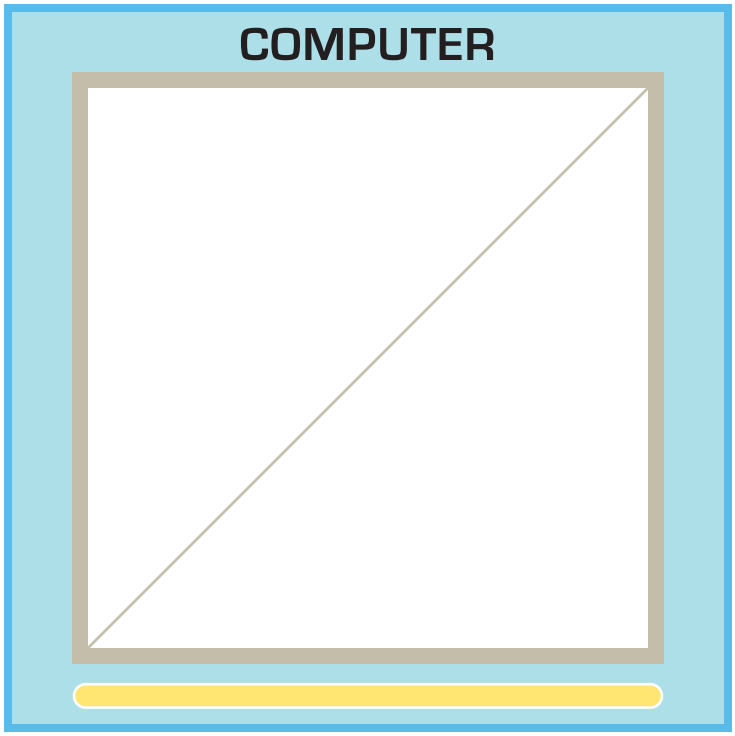

Color the COMPUTER
1/2 Orange & 1/2 Purple

education.com Copyright © 2011-2012 by Education.com

ROBOT FRACTIONS #4

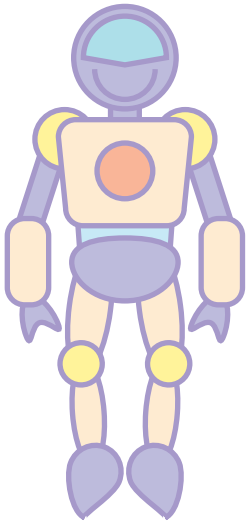

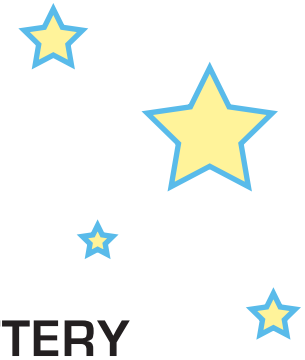

REX THE ROBOT is ready to blast off for home! Power up his equipment by coloring in the correct fractions using the key below.

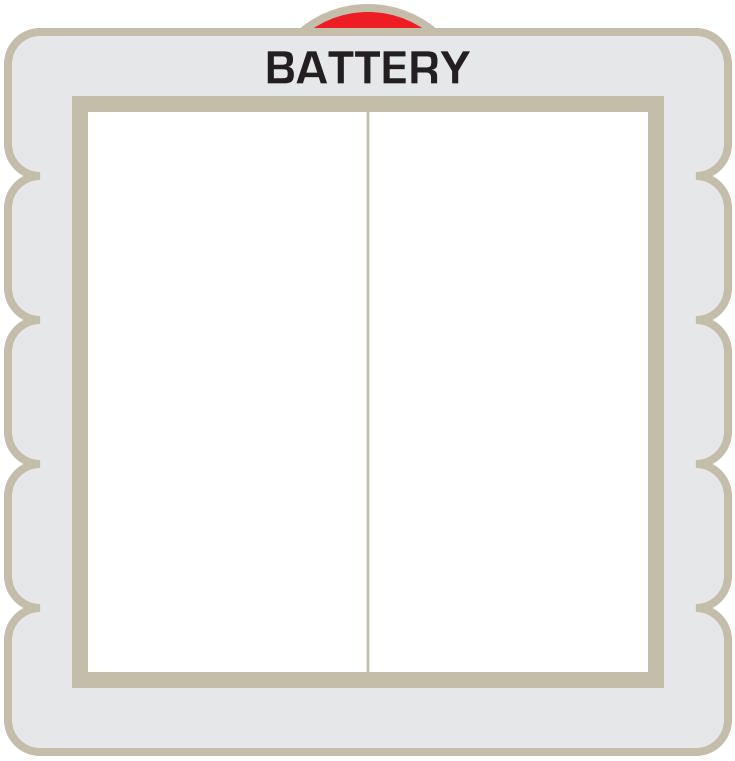

Color the BATTERY
1/2 Red & 1/2 Blue

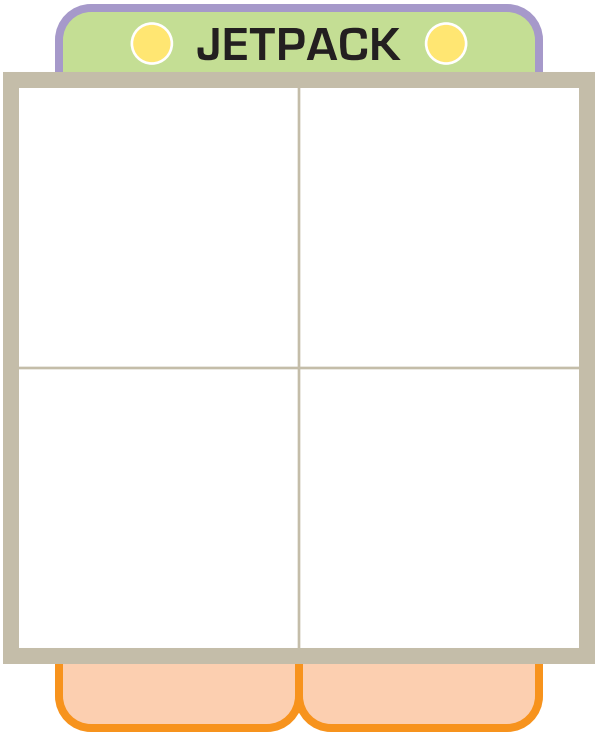

Color the JETPACK
1/4 Yellow & 3/4 Green

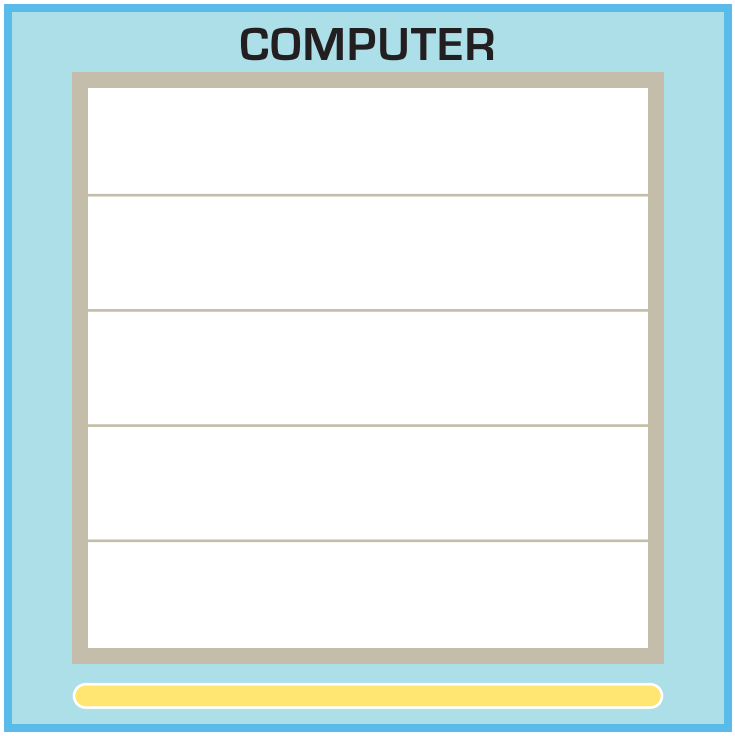

Color the COMPUTER
2/5 Orange & 3/5 Purple

education.com Copyright © 2011-2012 by Education.com

ROBOT FRACTIONS #5

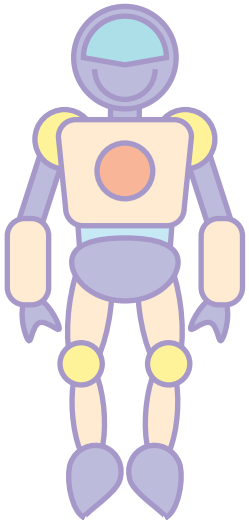

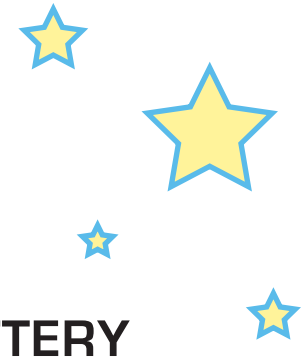

REX THE ROBOT is ready to blast off for home! Power up his equipment by coloring in the correct fractions using the key below.

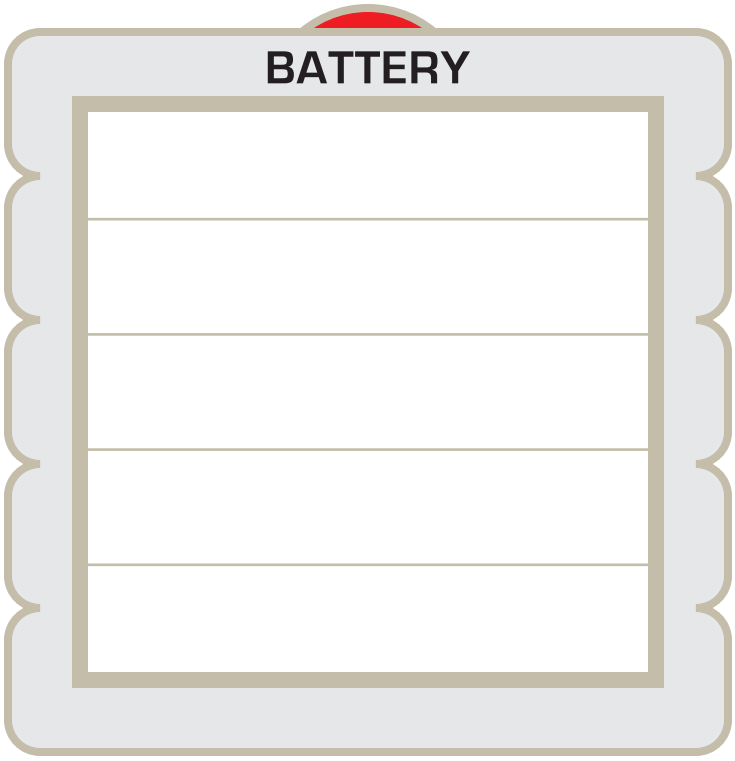

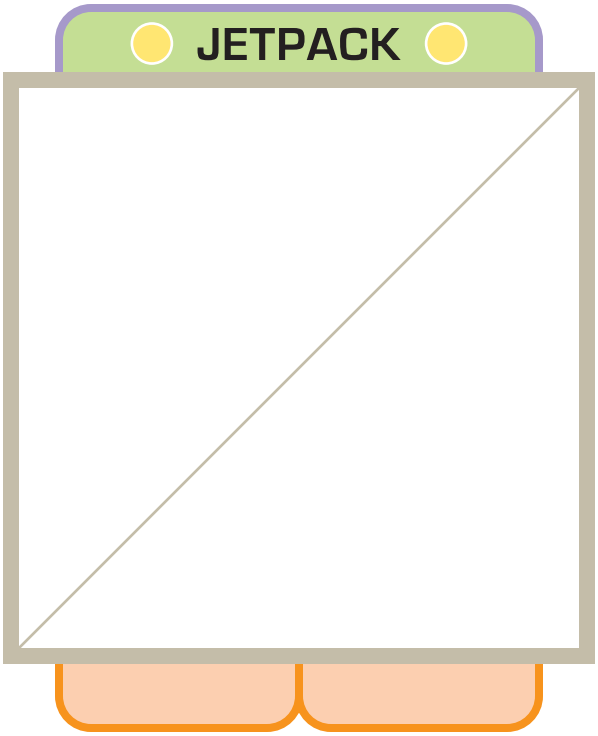

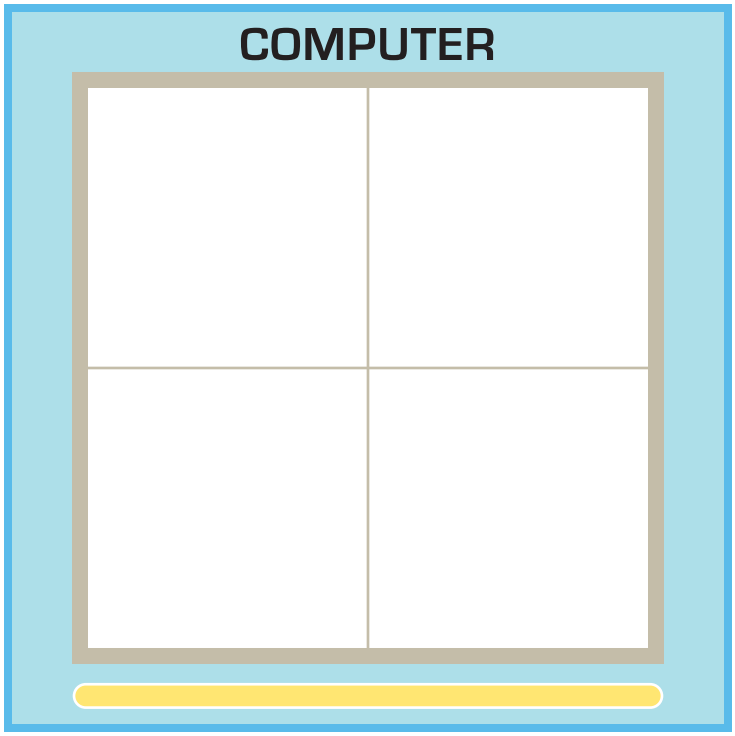

Color the BATTERY
2/5 Red & 3/5 Blue

Color the JETPACK
1/2 Yellow & 1/2 Green

Color the COMPUTER
1/4 Orange & 3/4 Purple

education.com Copyright © 2011-2012 by Education.com

FEED CODY!

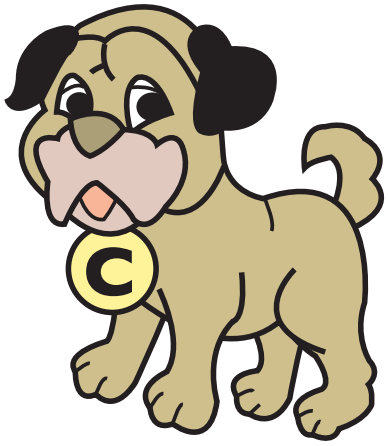

Fill up Cody's tummy by circling just the right amount of treats below.

Feed Cody **3/4** of a bowl of food.

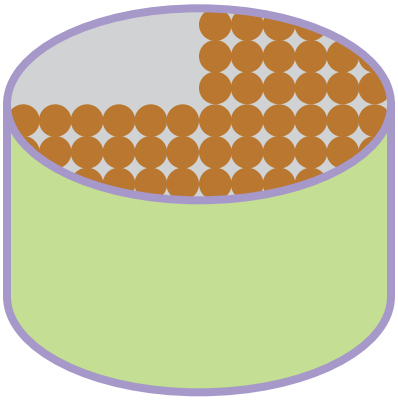

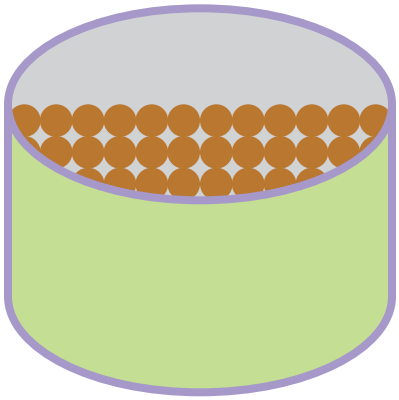

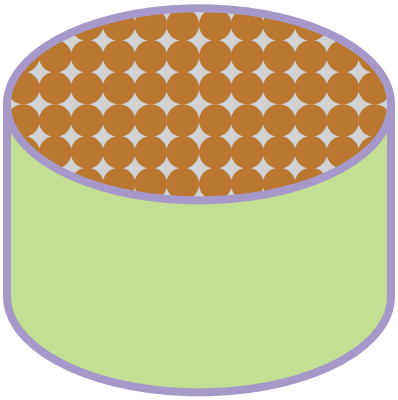

Pour Cody **1/4** of a glass of water.

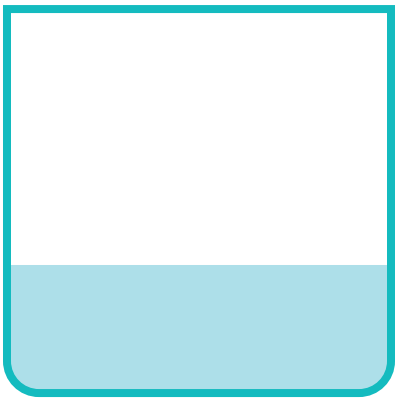

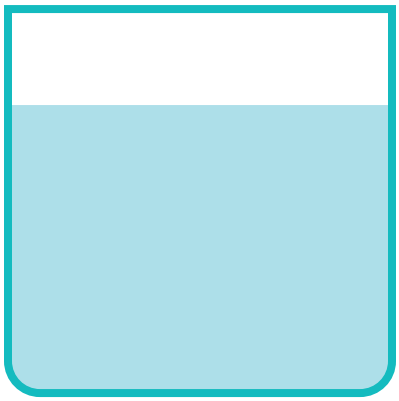

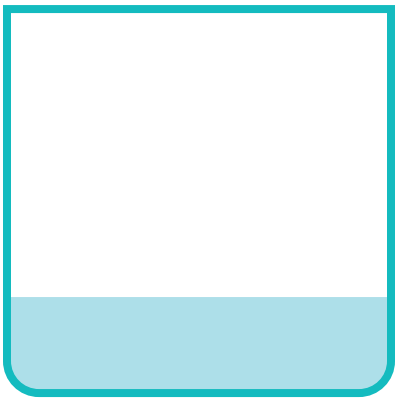

Give Cody **1/2** of a box of dog biscuits.

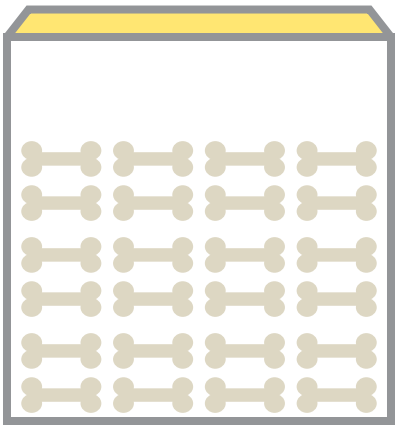

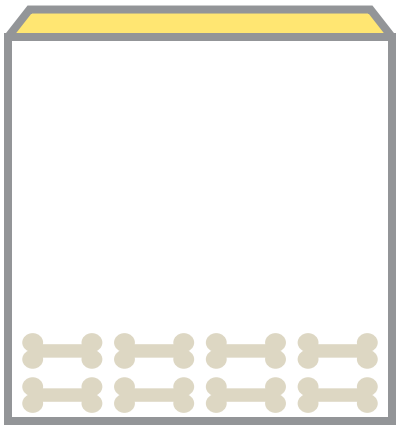

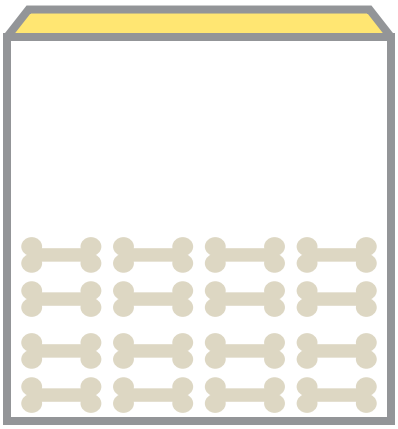

education.com Copyright © 2011-2012 by Education.com

More worksheets at www.education.com/worksheets

FEED DAISY!

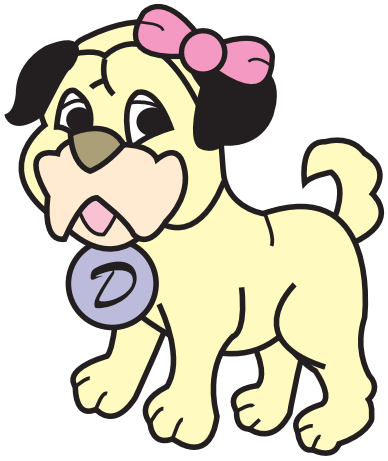

Fill up Daisy's tummy by circling just the right amount of treats below.

Feed Daisy **1/2** of a bowl of food.

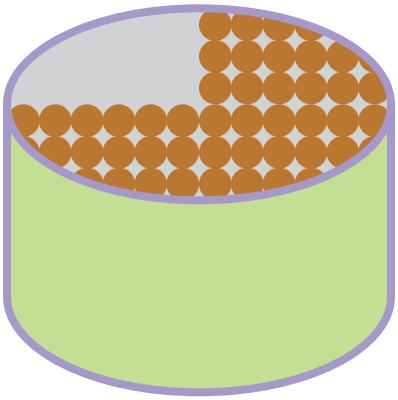

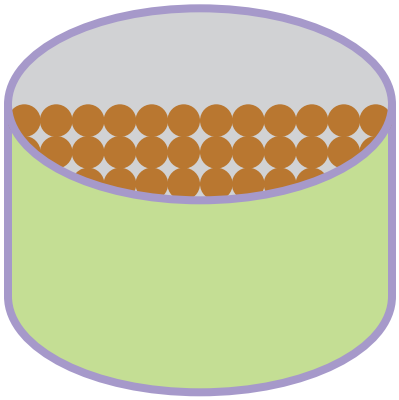

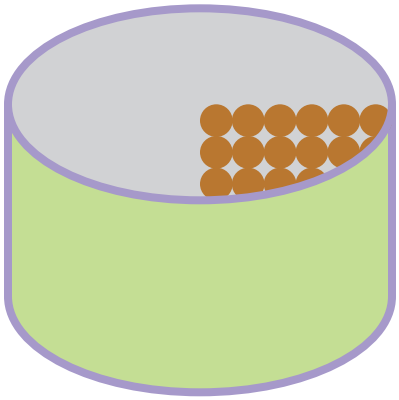

Pour Daisy **1/4** of a glass of water.

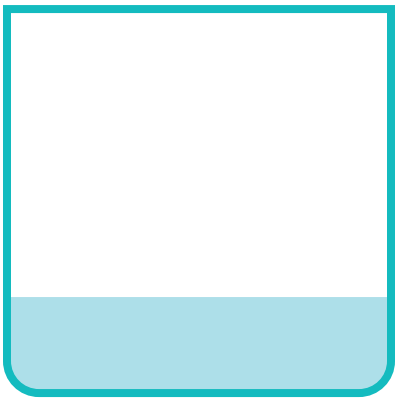

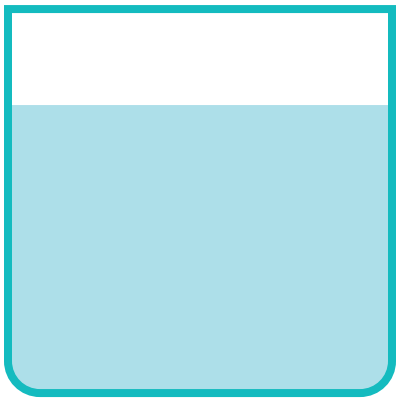

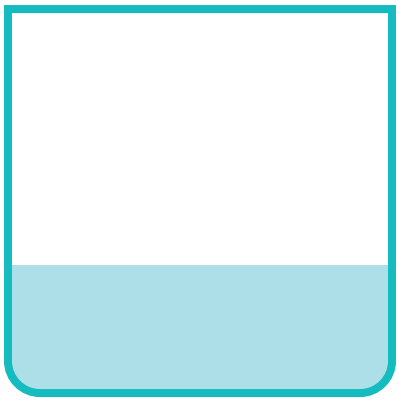

Give Daisy **2/3** of a box of dog biscuits.

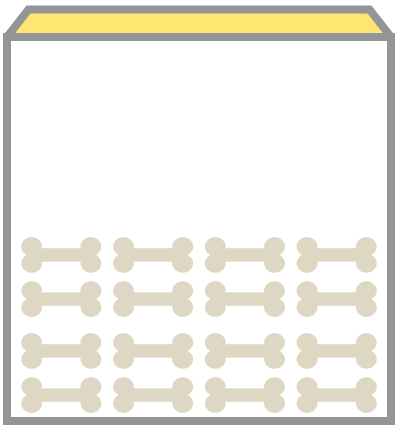

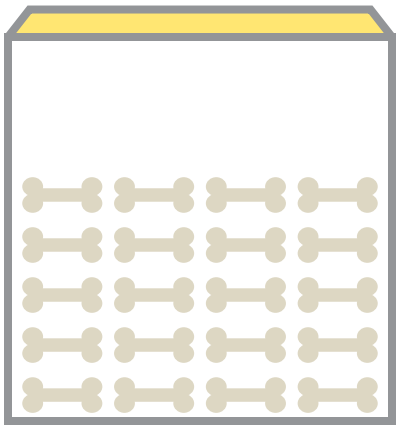

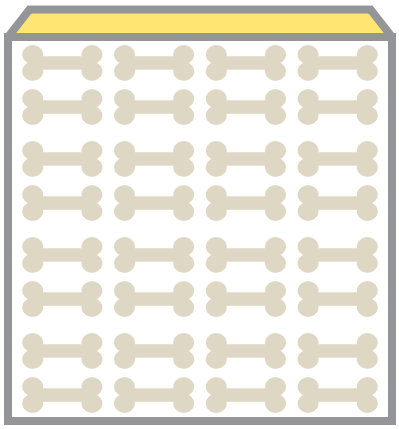

education.com Copyright © 2011-2012 by Education.com

FEED FIDO!

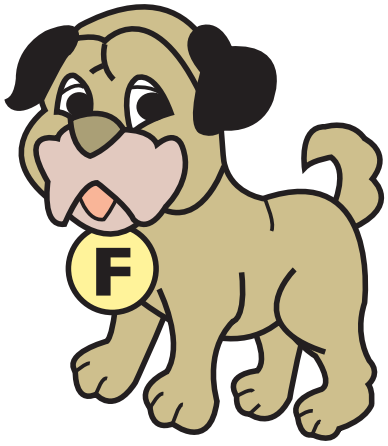

Fill up Fido's tummy by circling just the right amount of treats below.

Feed Fido **1/2** of a bowl of food.

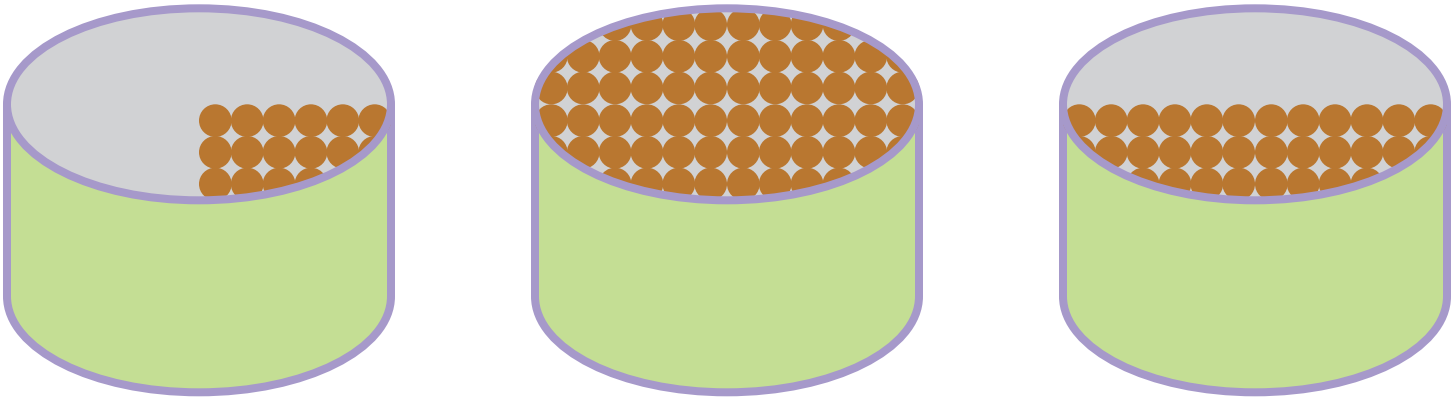

Pour Fido **2/3** of a glass of water.

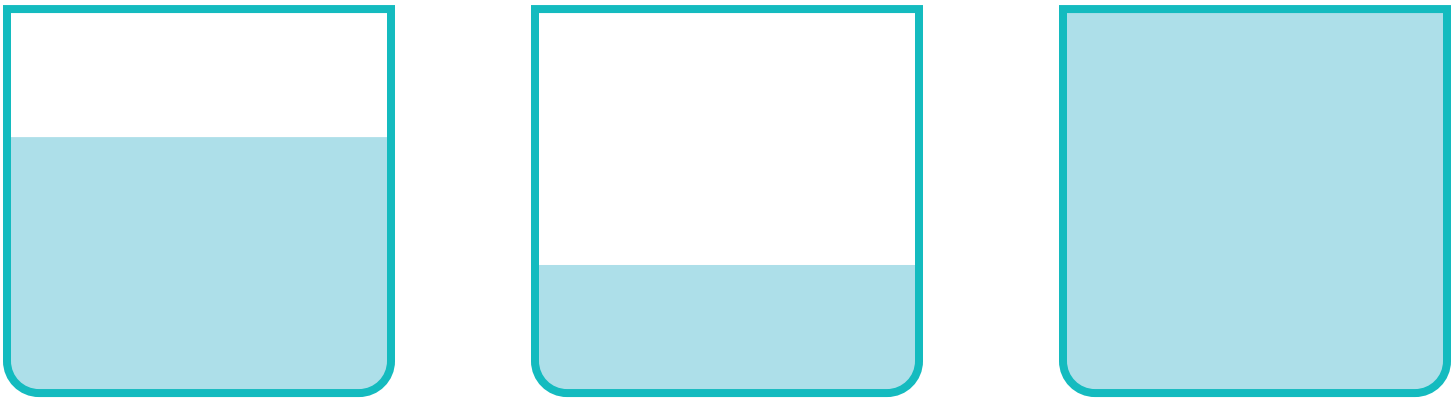

Give Fido **3/4** of a box of dog biscuits.

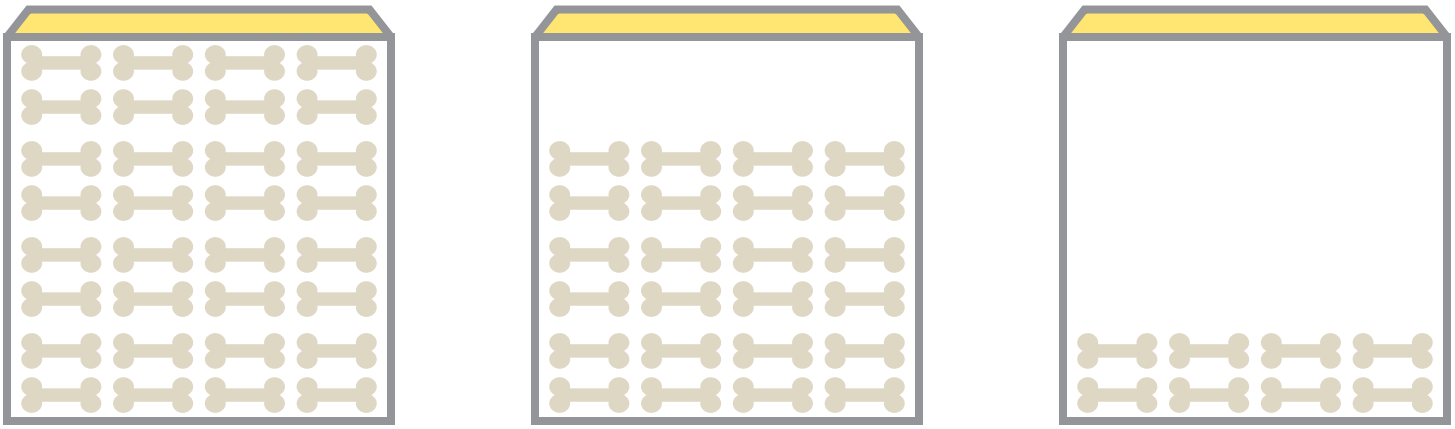

education.com Copyright © 2011-2012 by Education.com

FEED JACK!

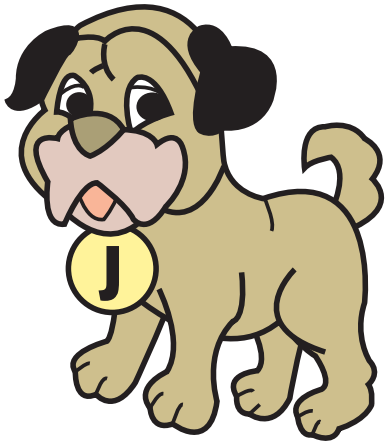

Fill up Jack's tummy by circling just the right amount of treats below.

Feed Jack **1/4** of a bowl of food.

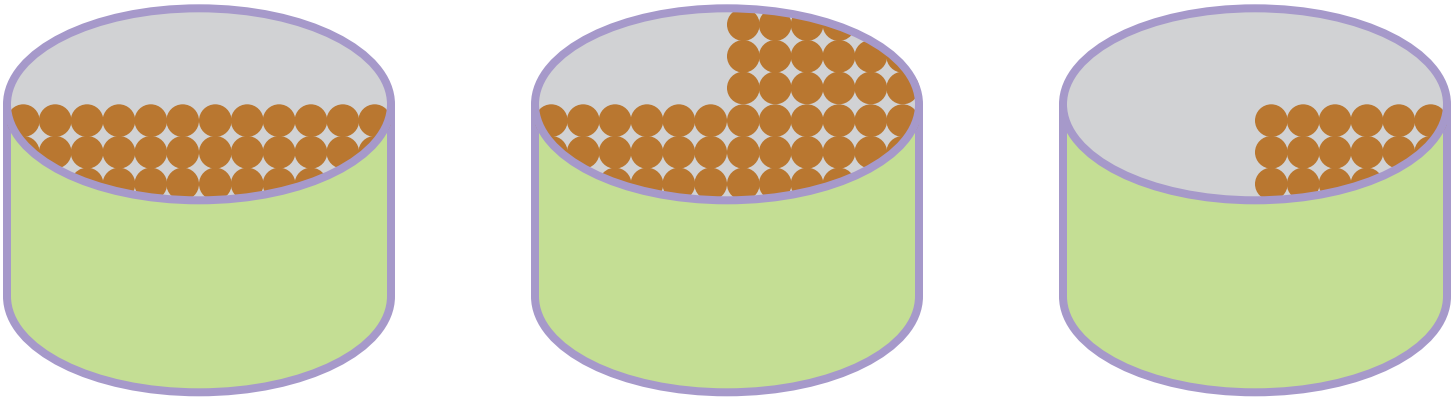

Pour Jack **3/4** of a glass of water.

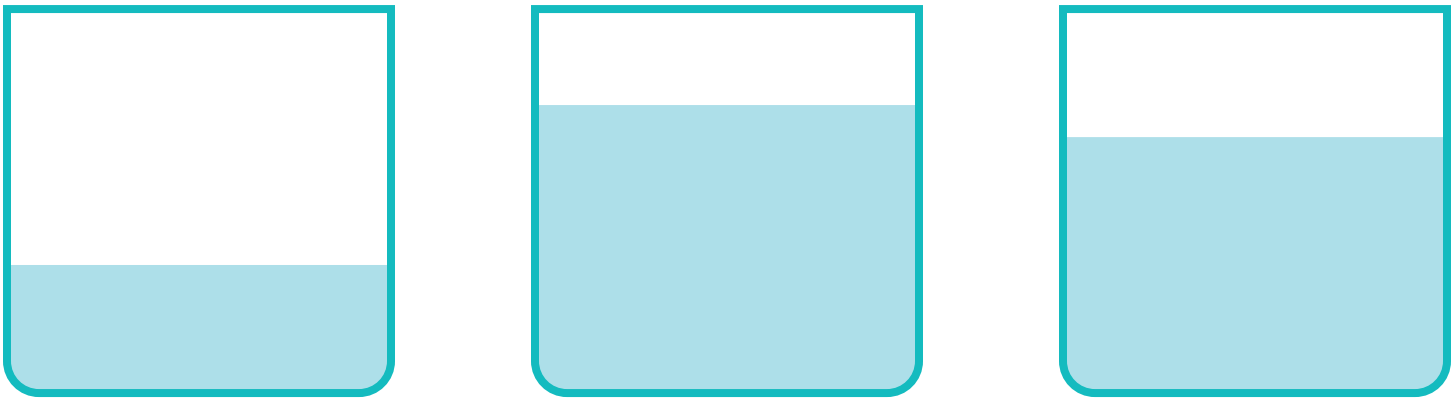

Give Jack **2/3** of a box of dog biscuits.

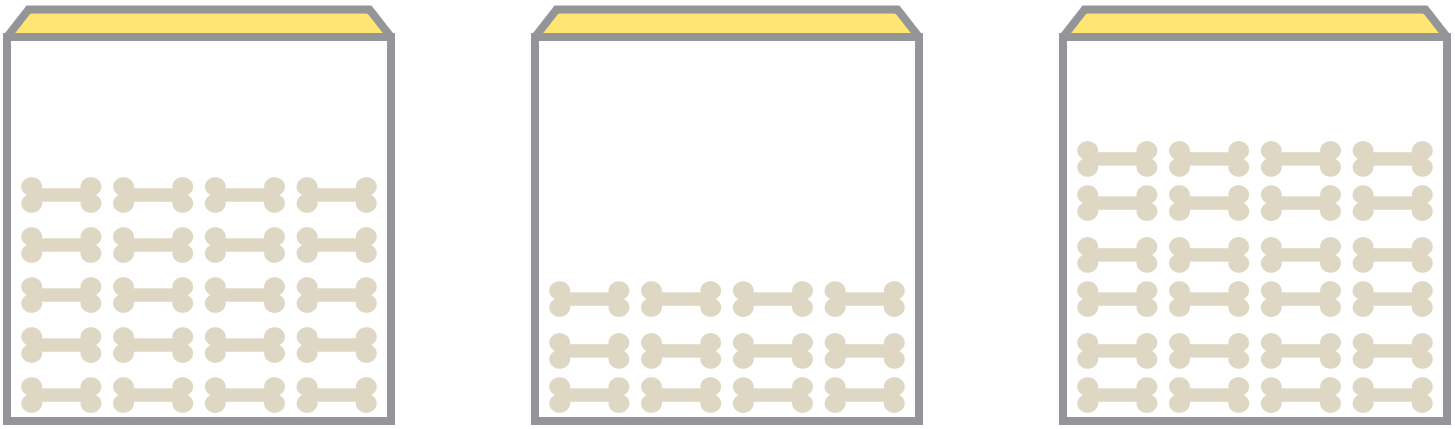

education.com Copyright © 2011-2012 by Education.com

FEED LUCY!

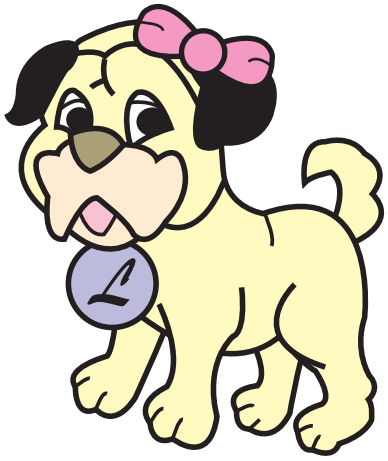

Fill up Lucy's tummy by circling just the right amount of treats below.

Feed Lucy **1/4** of a bowl of food.

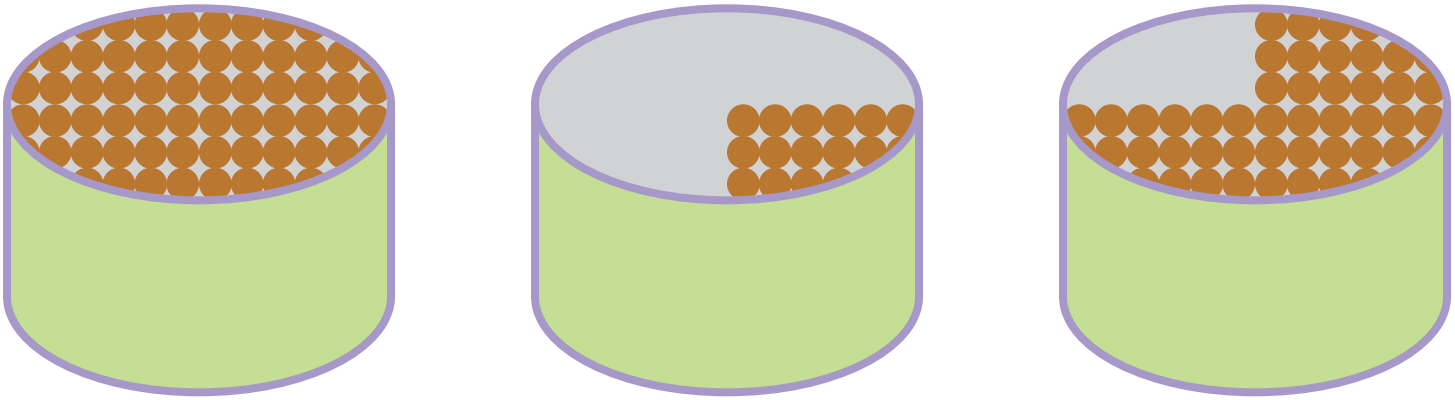

Pour Lucy **1/3** of a glass of water.

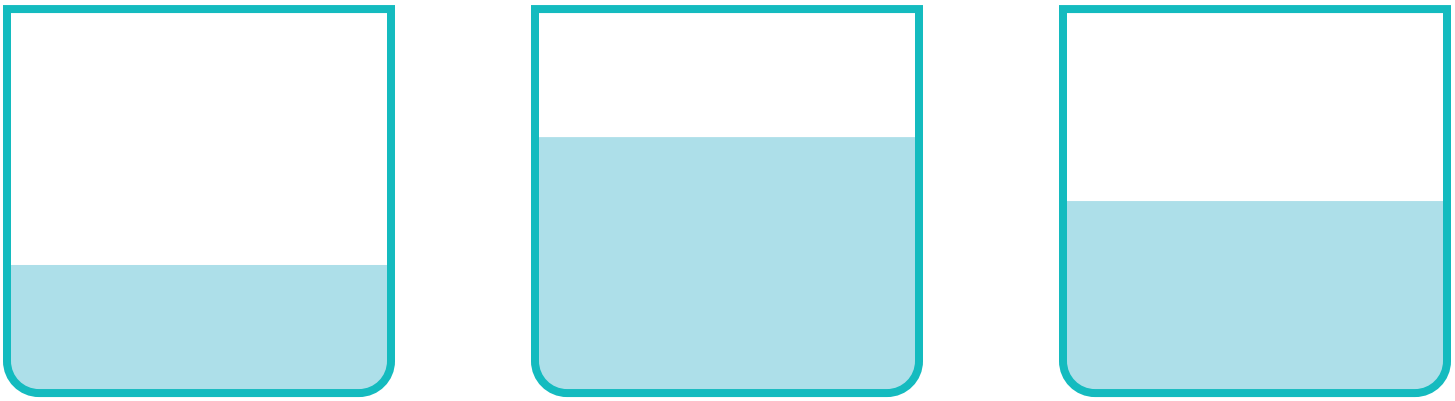

Give Lucy **2/3** of a box of dog biscuits.

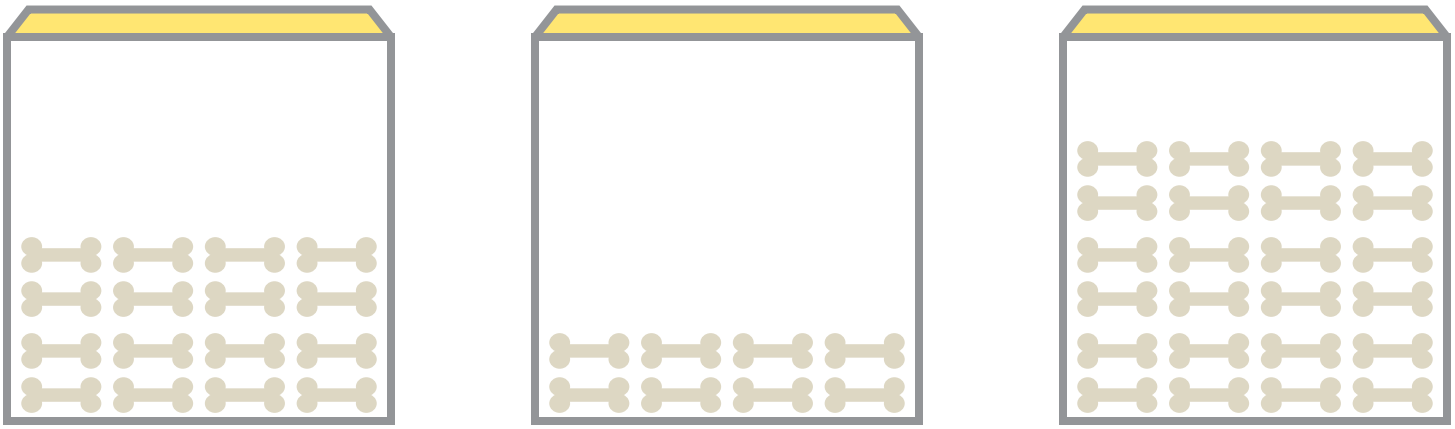

education.com Copyright © 2011-2012 by Education.com

MAIL CALL! #1

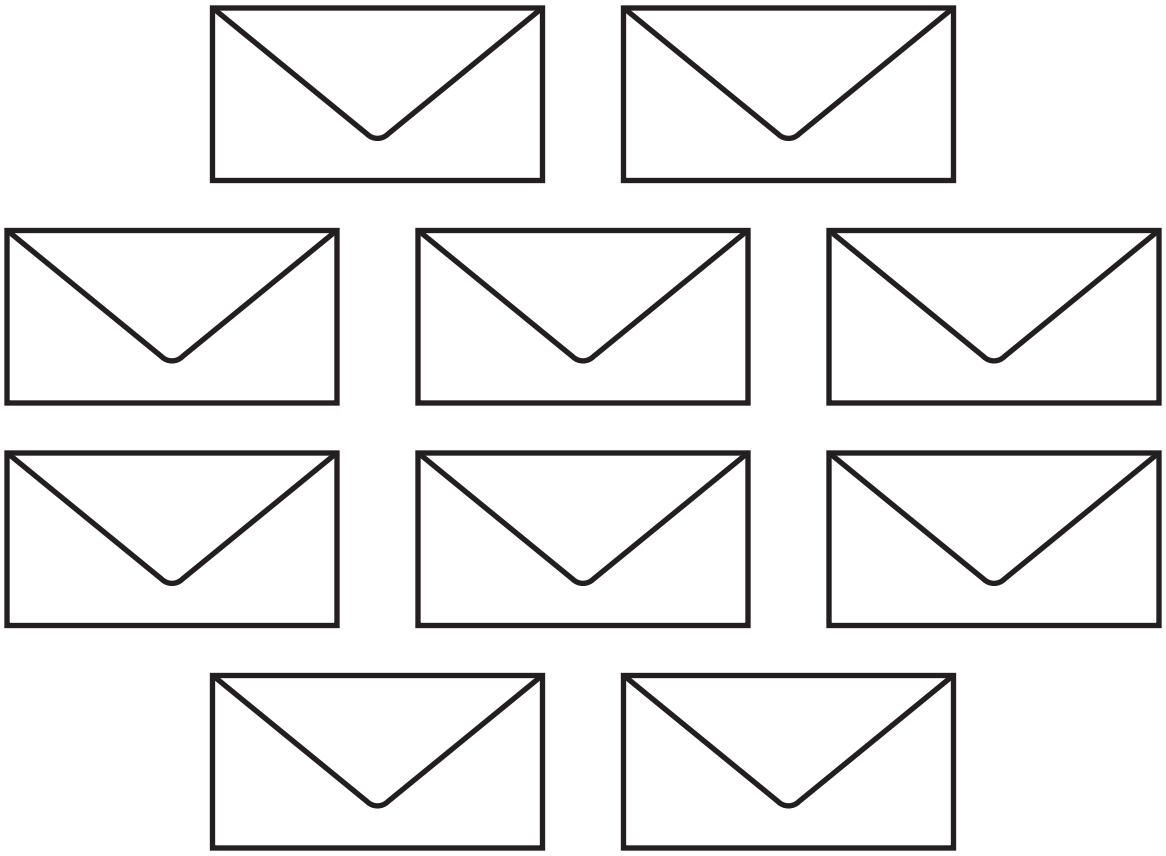

How many letters are there below? _____

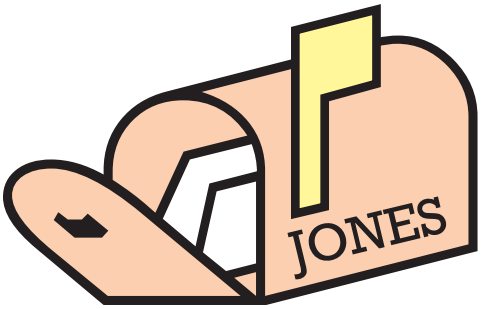

Half of the letters go to the Jones family. Color them **RED**.

How many letters are left? _____

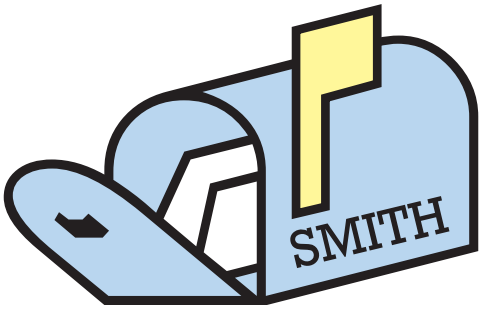

2/5 of the remaining letters go the Smith family. Color them **BLUE**.

How many letters are left? _____

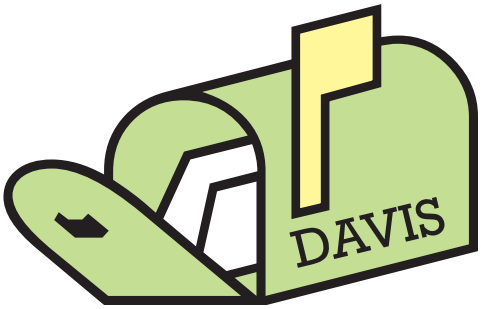

1/3 of the remaining letters go the Davis family. Color them **GREEN**.

Copyright 2011-2012 Education.com

Created by : education.com
www.education.com/worksheets

MAIL CALL! #2

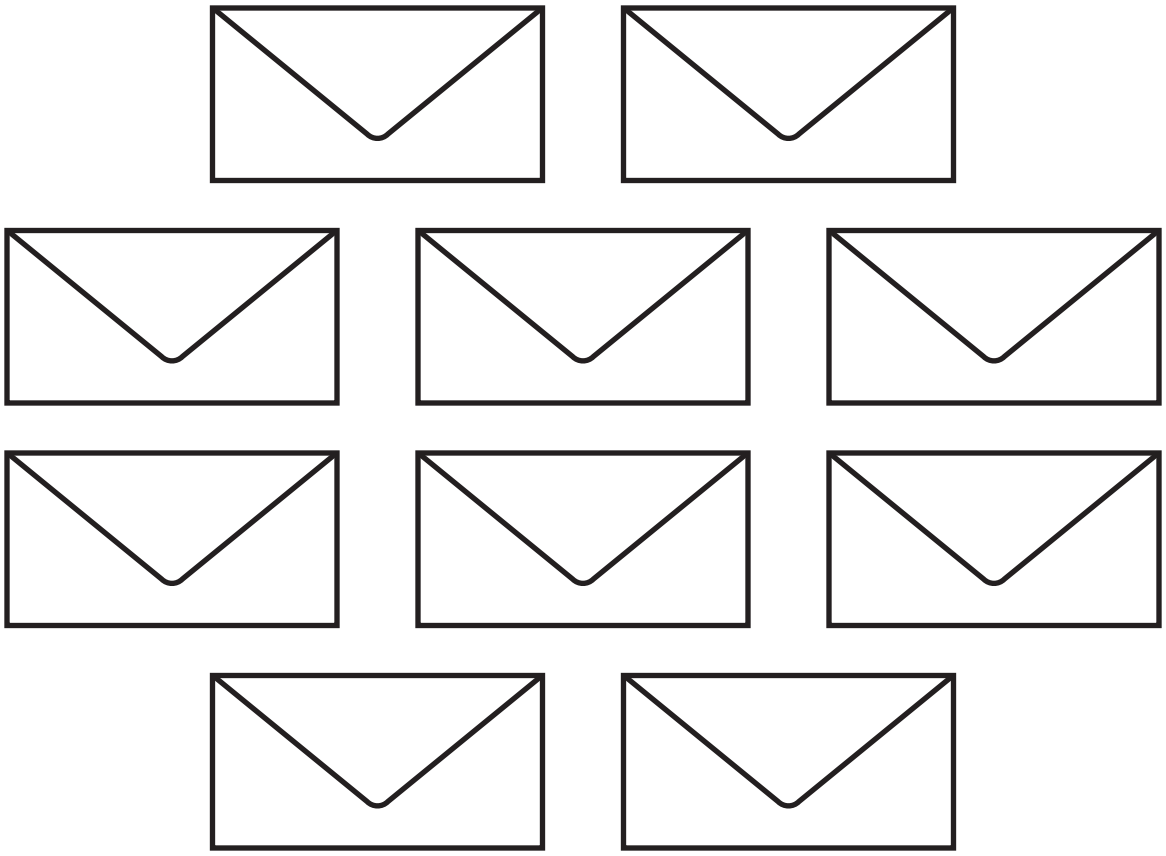

How many letters are there below? _____

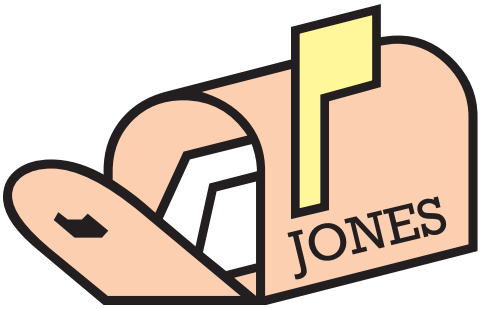

1/5 of the letters go to the Jones family. Color them **RED**.

How many letters are left? _____

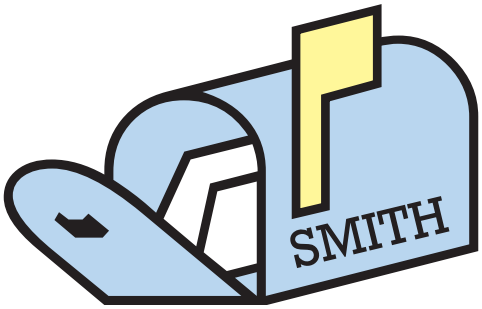

Half of the remaining letters go the Smith family. Color them **BLUE**.

How many letters are left? _____

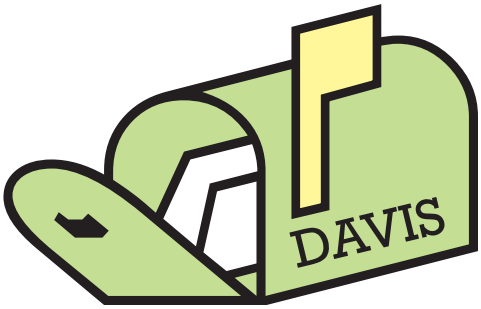

1/4 of the remaining letters go the Davis family. Color them **GREEN**.

Copyright 2011-2012 Education.com

Created by : education.com
www.education.com/worksheets

MAIL CALL! #3

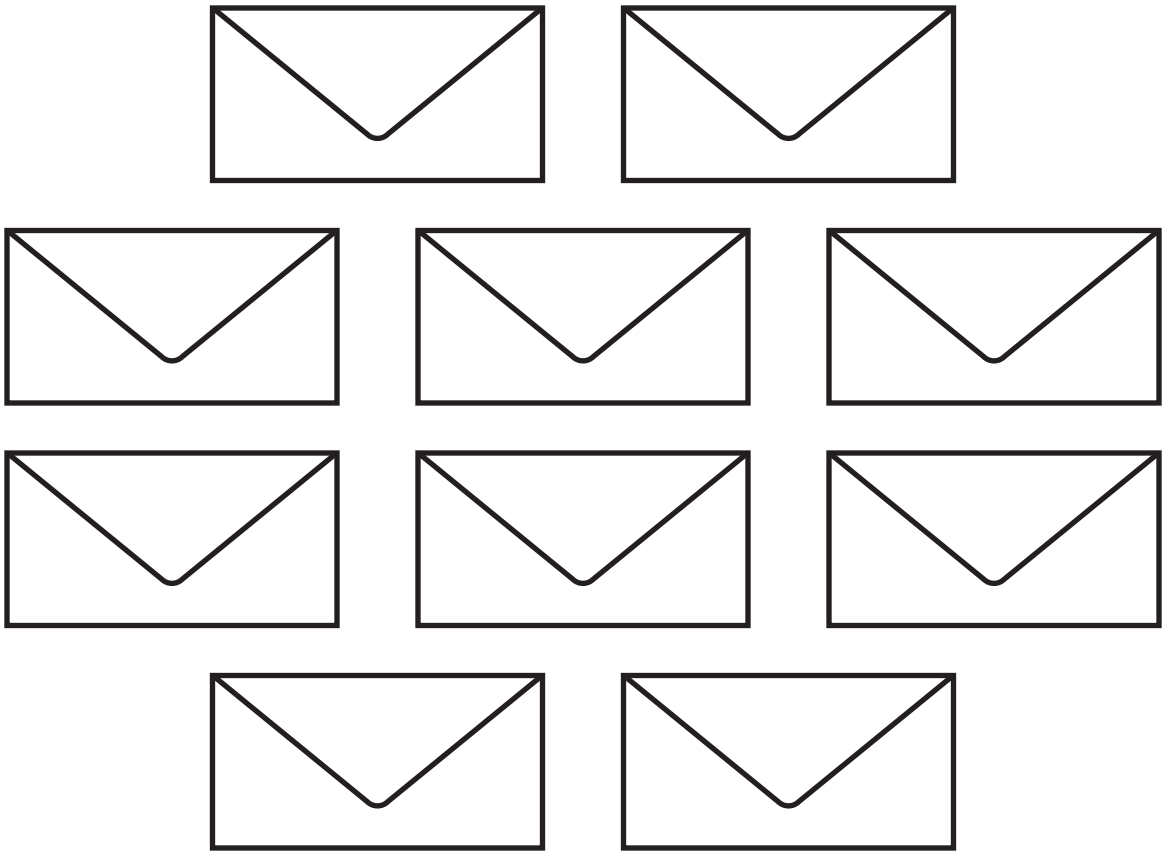

How many letters are there below? _____

2/5 of the letters go to the Jones family. Color them **RED**.

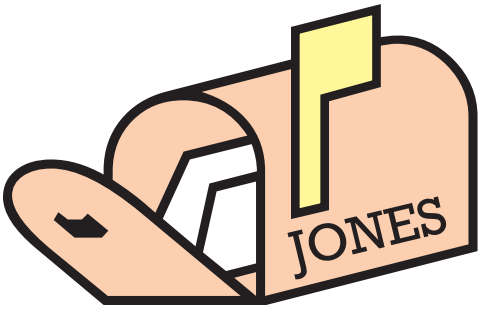

How many letters are left? _____

Half of the remaining letters go the Smith family. Color them **BLUE**.

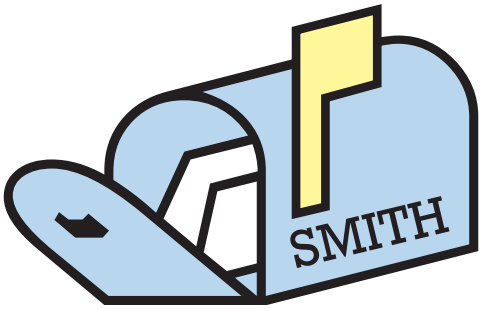

How many letters are left? _____

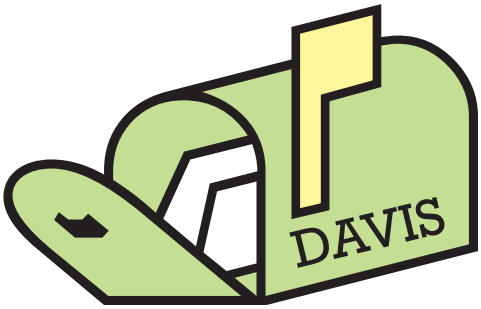

2/3 of the remaining letters go the Davis family. Color them **GREEN**.

Copyright 2011-2012 Education.com

Created by : education.com
www.education.com/worksheets

MAIL CALL! #4

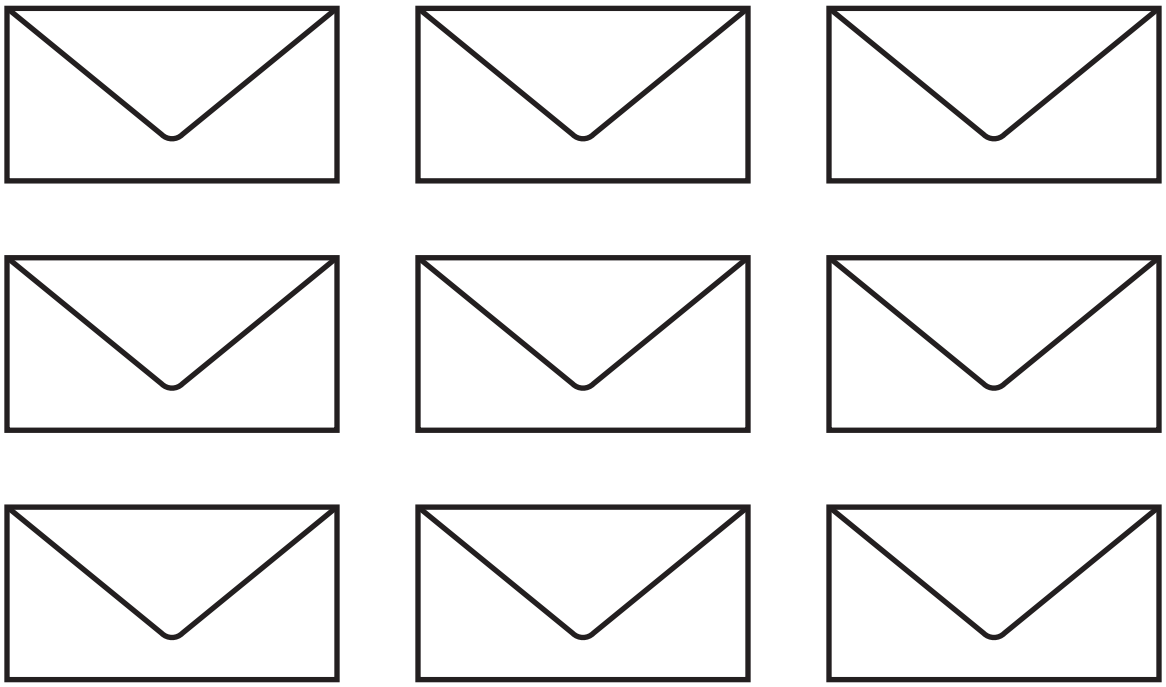

How many letters are there below? _____

1/3 of the letters go to the Jones family. Color them **RED**.

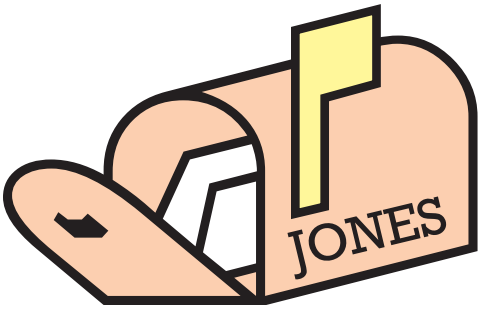

How many letters are left? _____

1/6 of the remaining letters go the Smith family. Color them **BLUE**.

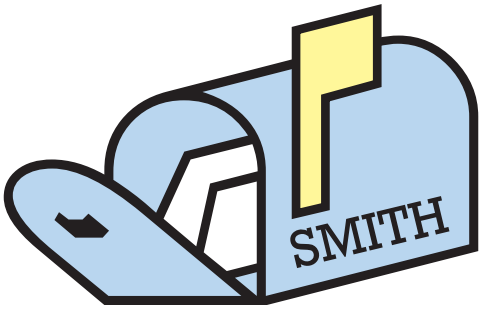

How many letters are left? _____

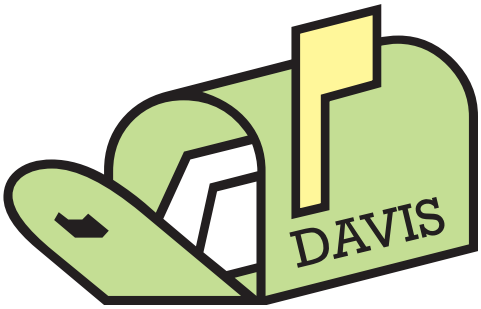

2/5 of the remaining letters go the Davis family. Color them **GREEN**.

Copyright 2011-2012 Education.com

Created by : education.com
www.education.com/worksheets

MAIL CALL! #5

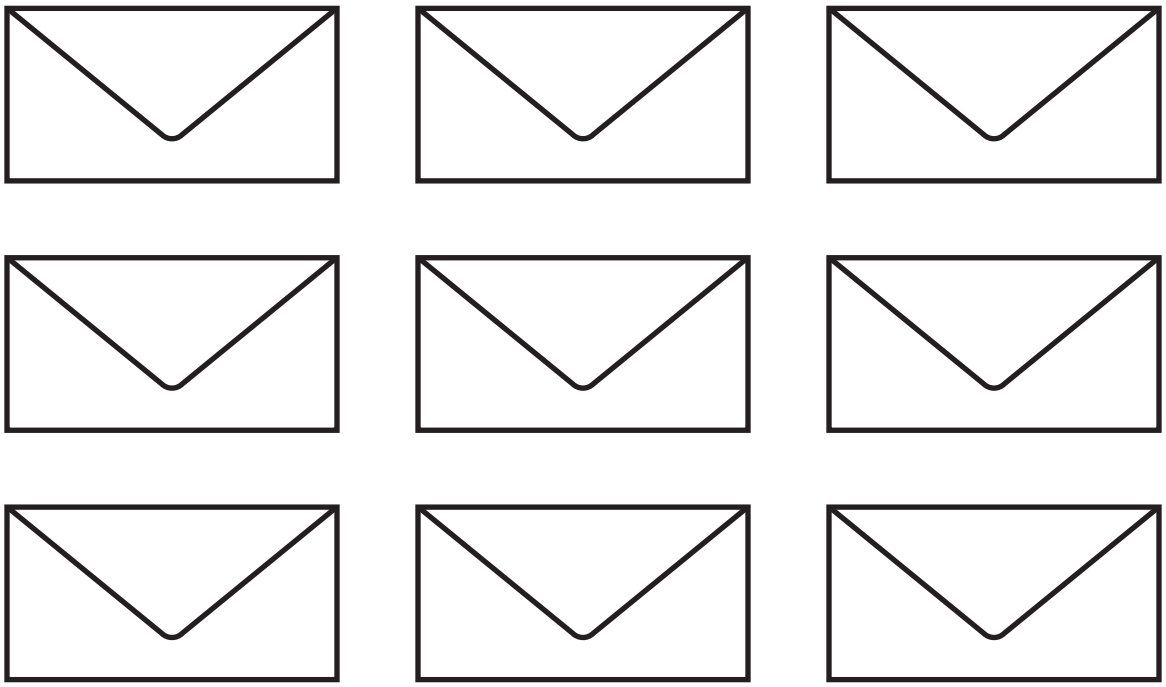

How many letters are there below? _____

2/3 of the letters go to the Jones family. Color them **RED**.

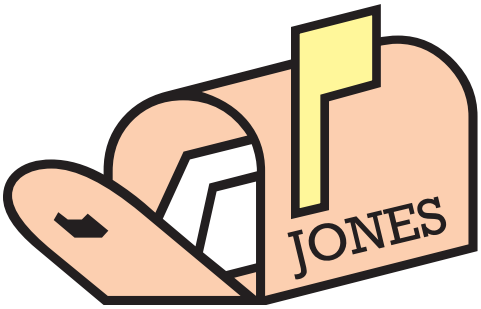

How many letters are left? _____

1/3 of the remaining letters go the Smith family. Color them **BLUE**.

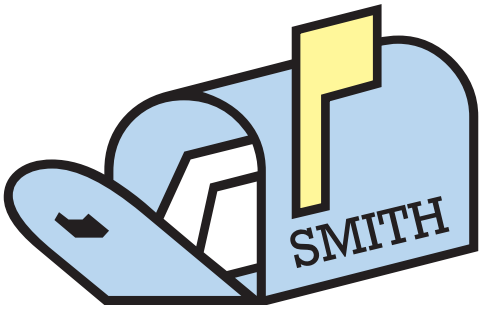

How many letters are left? _____

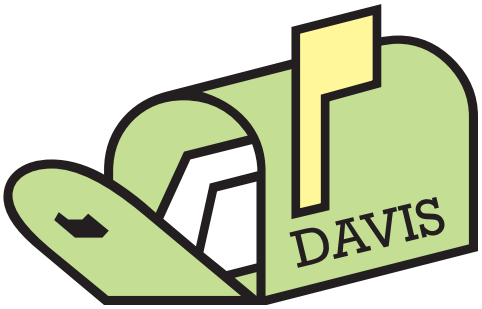

Half of the remaining letters go the Davis family. Color them **GREEN**.

Copyright 2011-2012 Education.com

Created by : education.com
www.education.com/worksheets

Great job!

_____

is an Education.com math superstar

education.com