GEOMETRY

Shape Up

3RD Grade

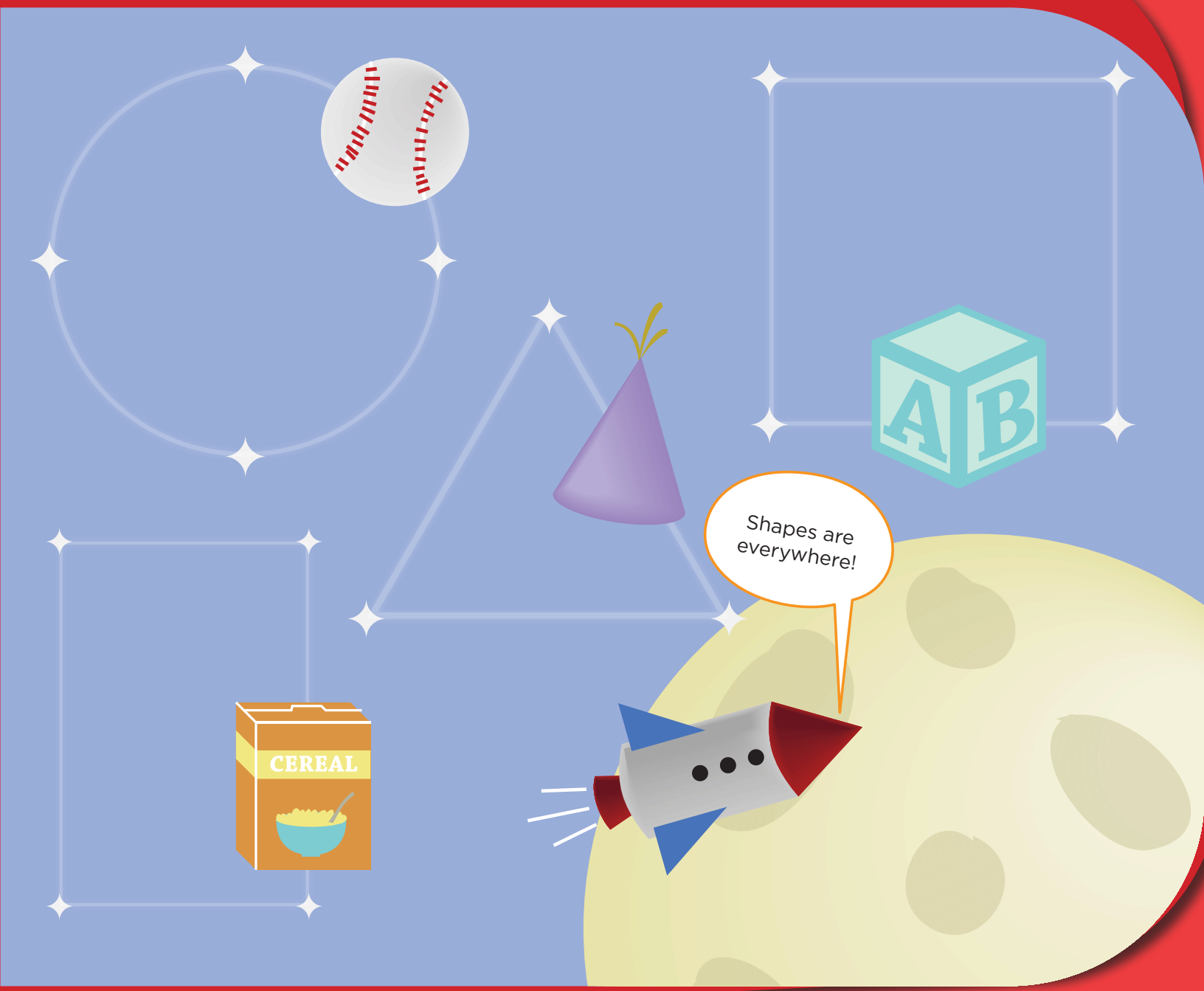

education.com

Table of Contents

Geometry Shape Up

Octagon: Finding the Way Home
Hexagon: Finding the Way Home
Naming Quadrilaterals *
Polygons: Name That Shape *
What is a Polygon?
Drawing & Identifying Polygons
Drawing Polygons
Trapezoid: Find the Hidden Word
Parallelogram: Find the Hidden Word *
Figure This!
Shape Up!

Certificate of Completion
Answer Sheets

** Has an Answer Sheet*

Want more workbooks? Join Education.com Plus to save time and money.
http://www.education.com/education-plus/

Copyright © 2012 Education.com. All Rights Reserved

Octagon: Finding The Way Home

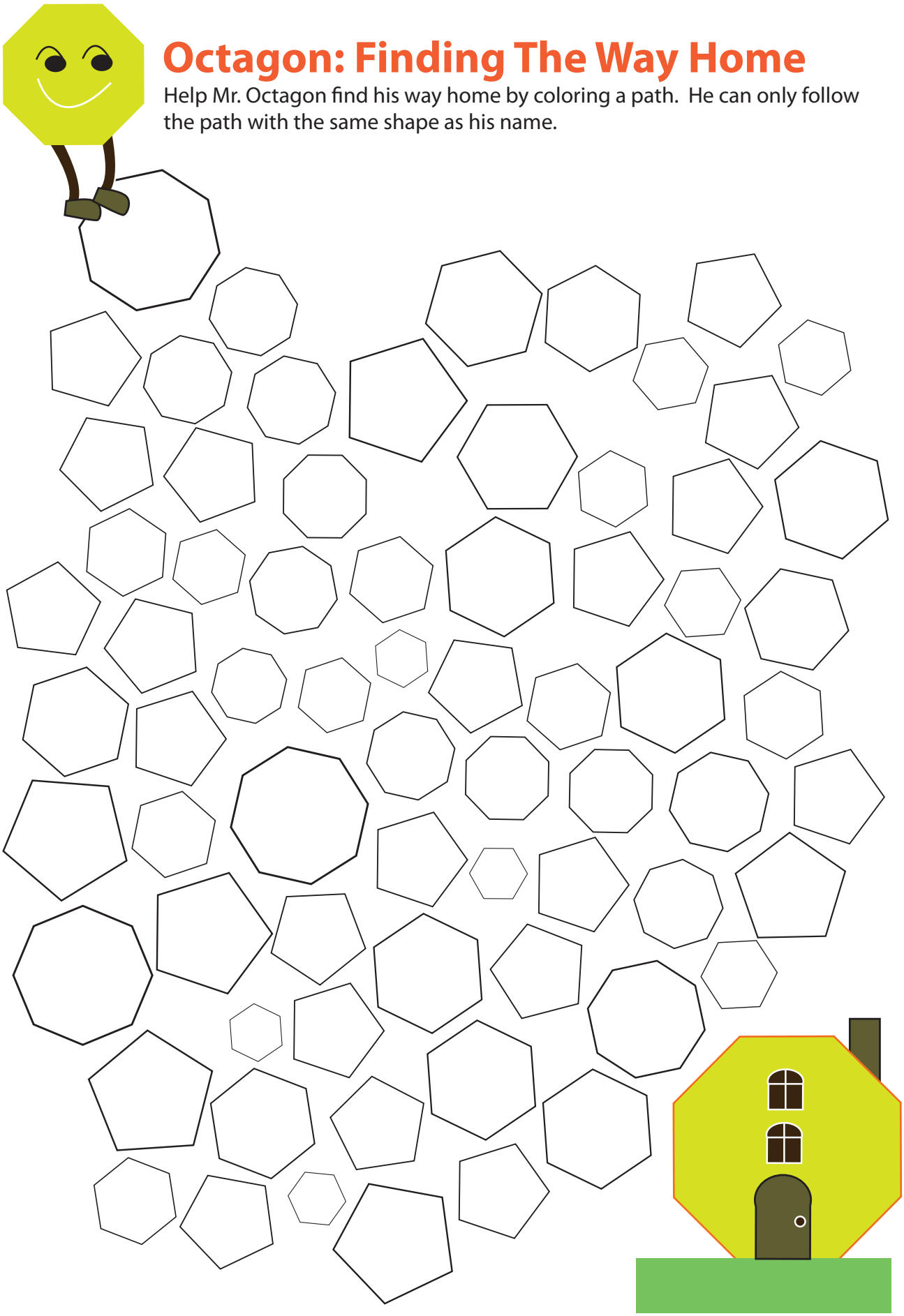

Help Mr. Octagon find his way home by coloring a path. He can only follow the path with the same shape as his name.

education.com Copyright © 2009-2010 by Education.com

Hexagon: Finding The Way Home

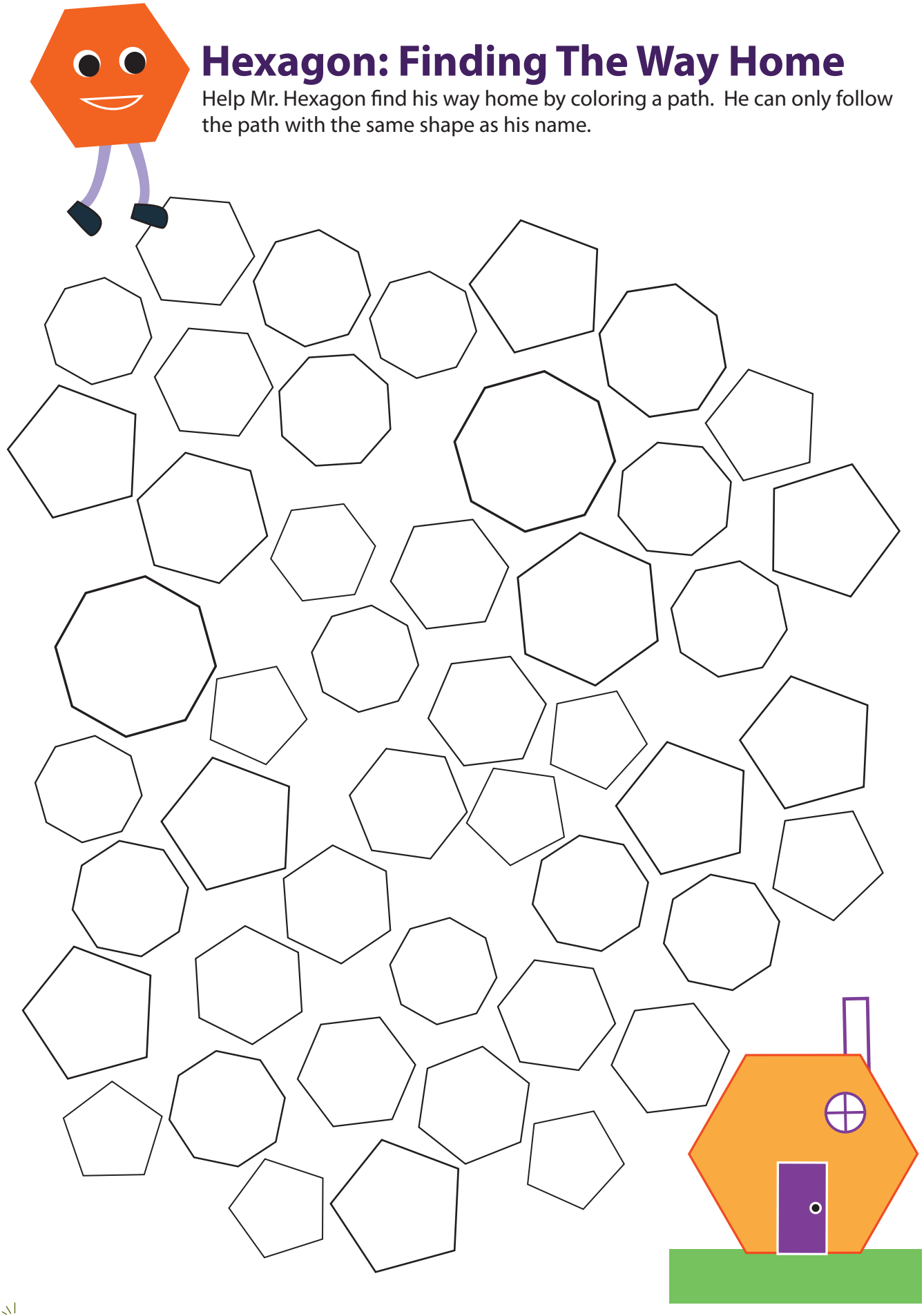

Help Mr. Hexagon find his way home by coloring a path. He can only follow the path with the same shape as his name.

education.com Copyright © 2009-2010 by Education.com

Math
Geometry

Naming Quadrilaterals

Quadrilaterals are polygons with four edges (sides), four vertices (corners).

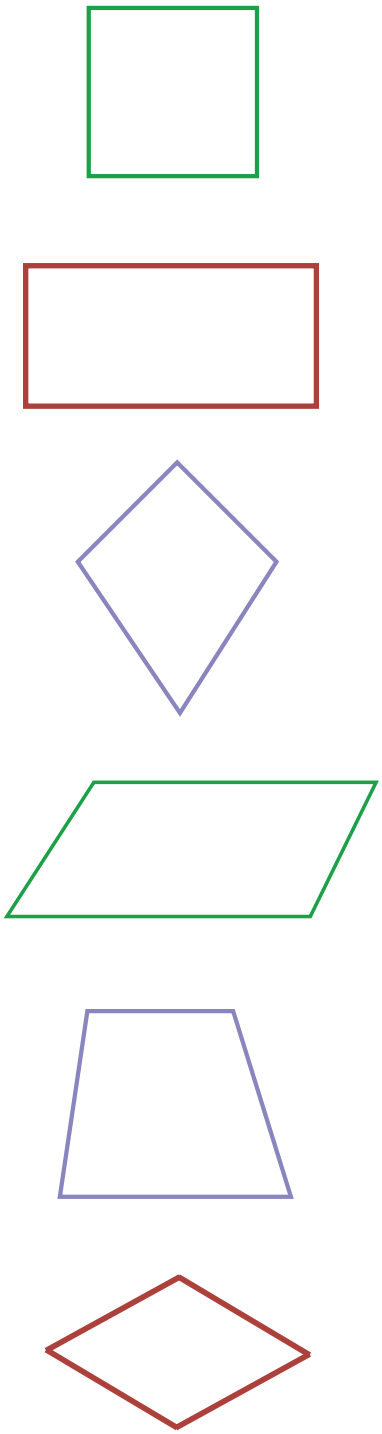

Choose the word from the word bank and write the correct name of each quadrilateral.

Kite

Rhombus

Trapezoid

Rectangle

Square

Parallelogram

_____

_____

_____

_____

_____

_____

education.com Copyright © 2010-2011 by Education.com

Polygons: Name That Shape

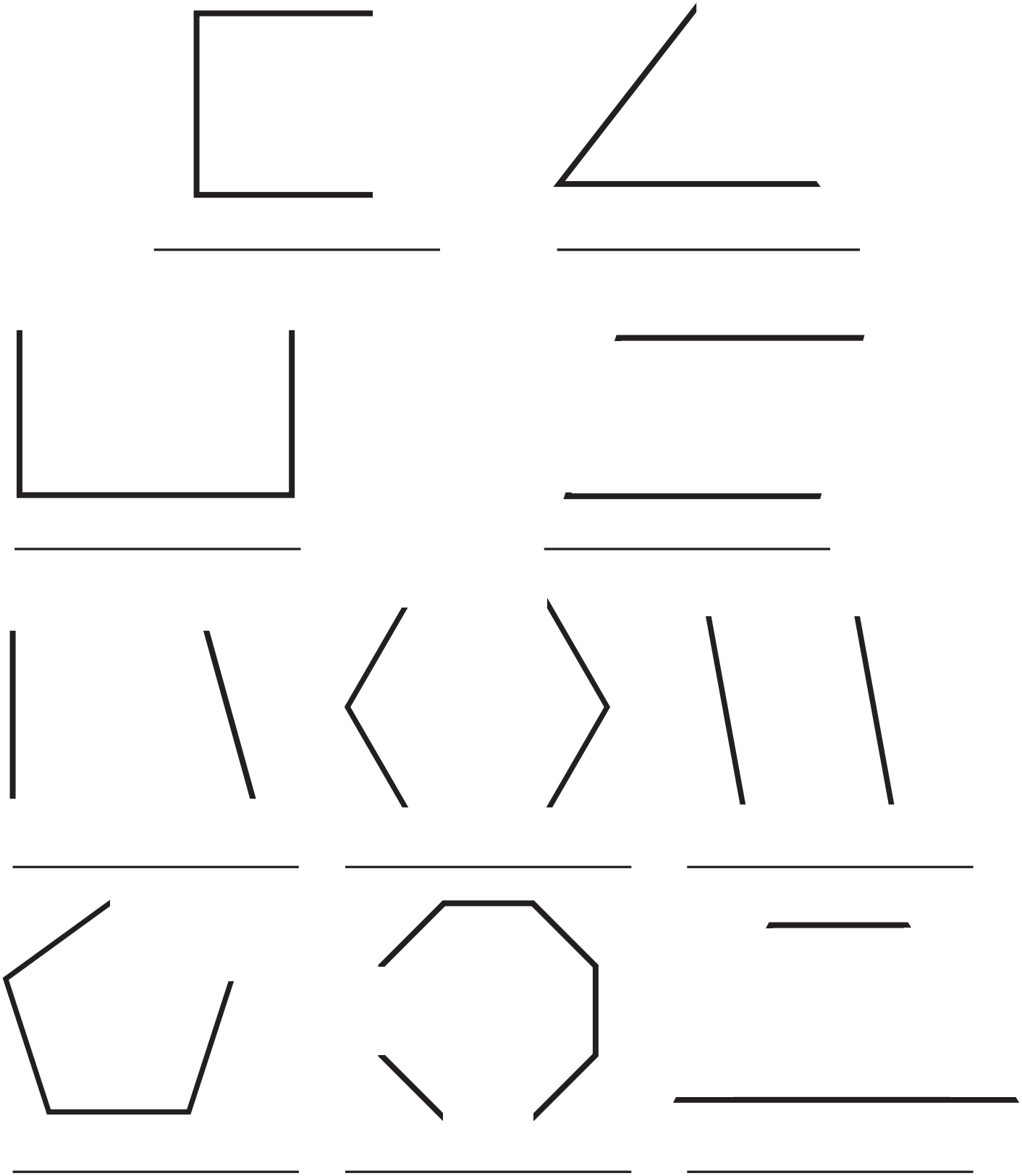

Use a ruler to draw a line to complete each shape. Do you know the name of the shape? Write it down on the line provided.

education.com Copyright © 2009-2010 by Education.com

Math
Geometry

What is a Polygon?

A polygon is a closed figure with straight sides. Color in the shapes below that are polygons.

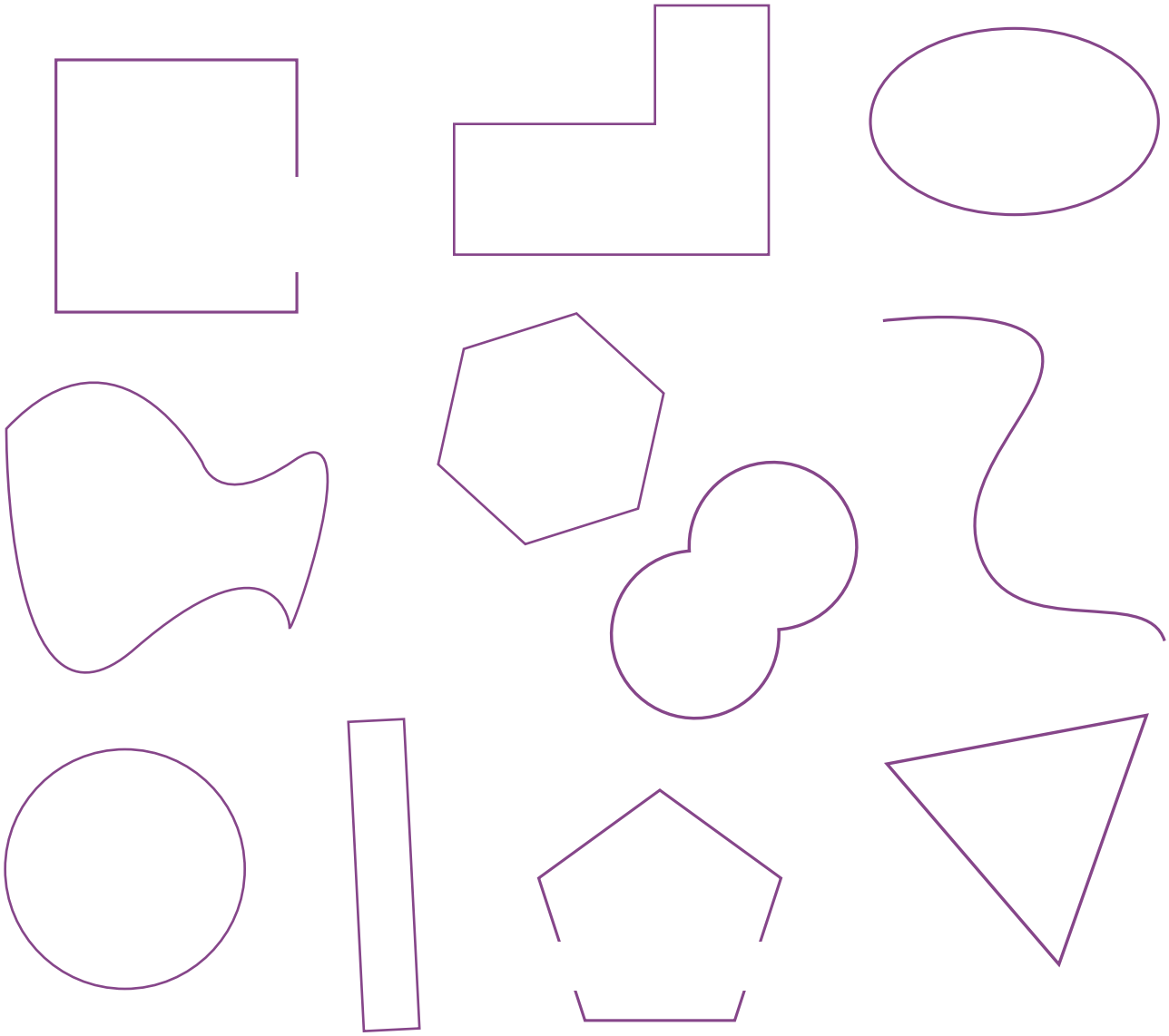

Which of these objects is made of polygons? Circle it.

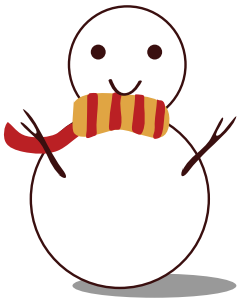

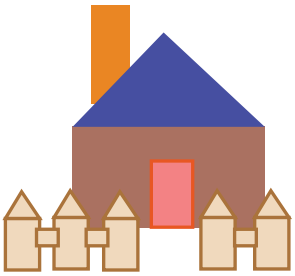

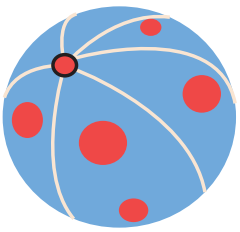

education.com Copyright © 2010-2011 by Education.com

Math
Geometry

Drawing & Identifying Polygons

Write the name of each polygon on the blank space, then draw an object that is made from that polygon. See the example.

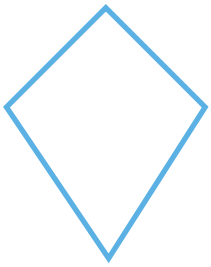

Kite

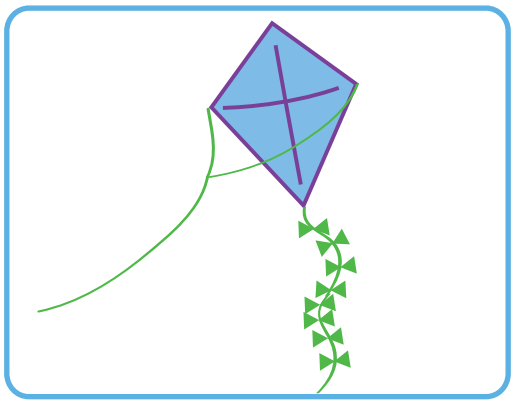

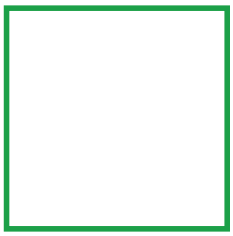

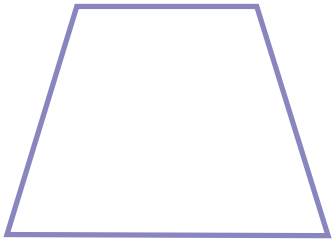

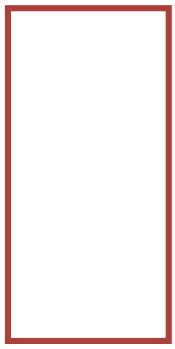

Copyright © 2010-2011 by Education.com

Math
Geometry

Drawing Polygons

A polygon is a closed figure with straight sides. Draw polygons to complete the first picture and draw shapes that are *not* polygons to complete the second picture.

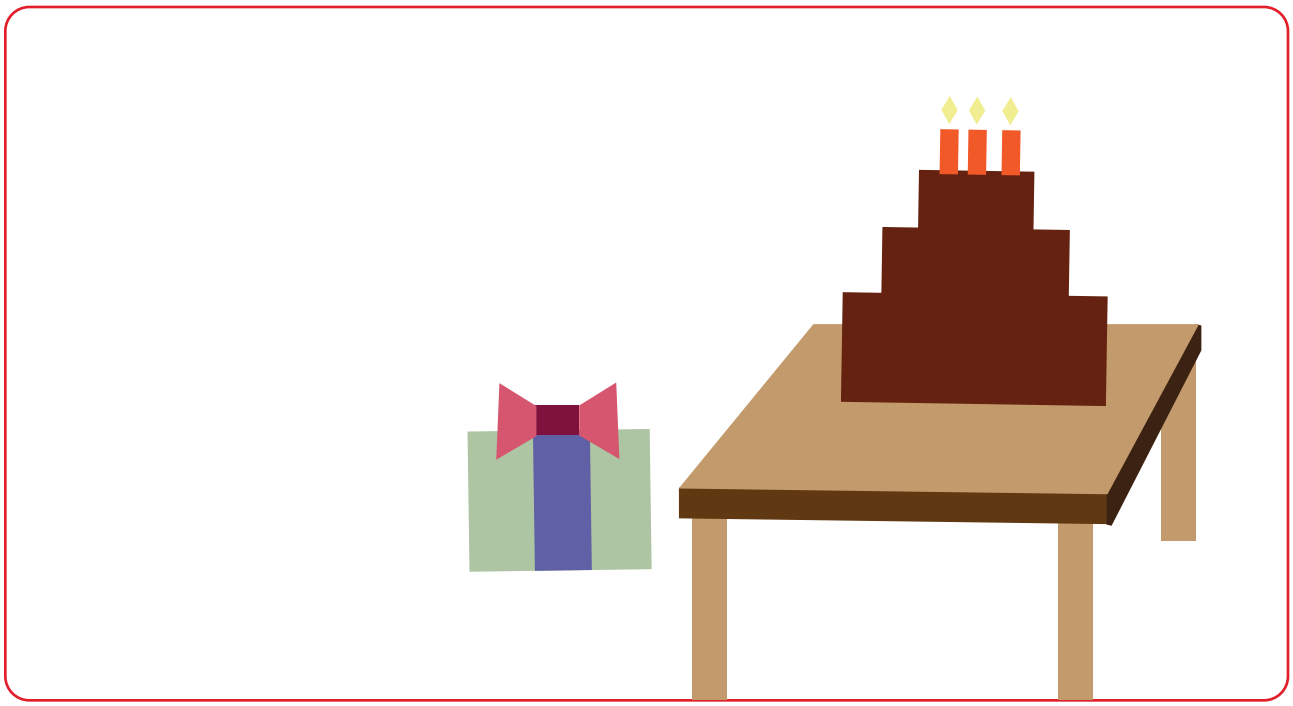

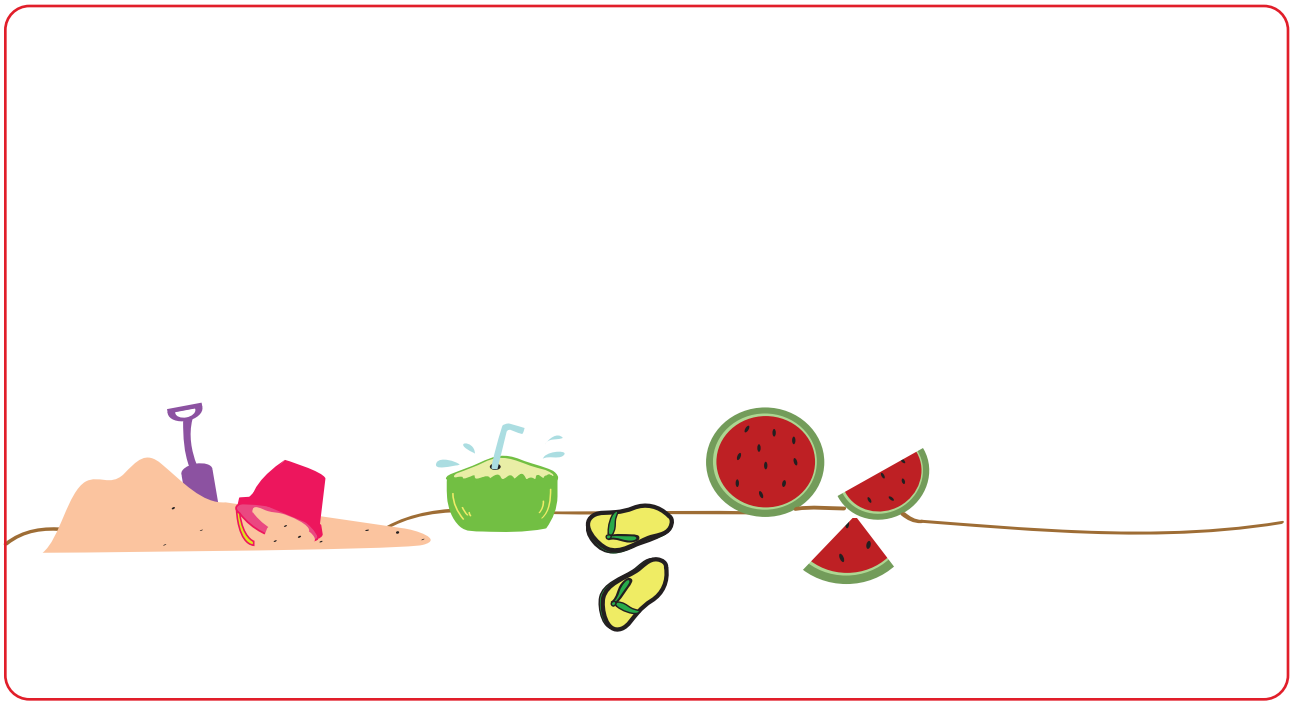

education.com Copyright © 2010-2011 by Education.com

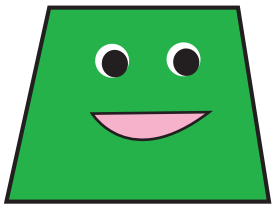

Trapezoid: Find the Hidden Word

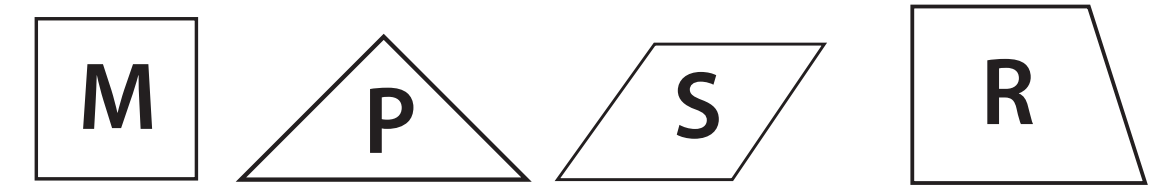

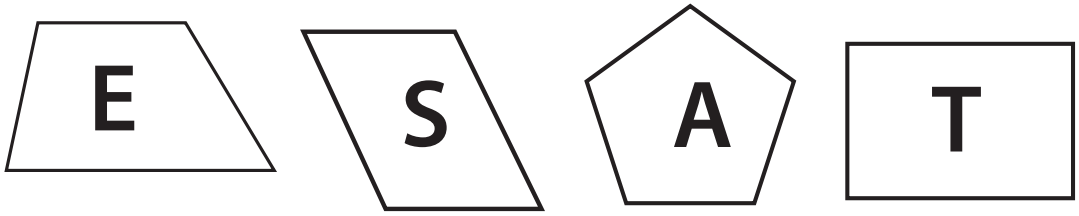

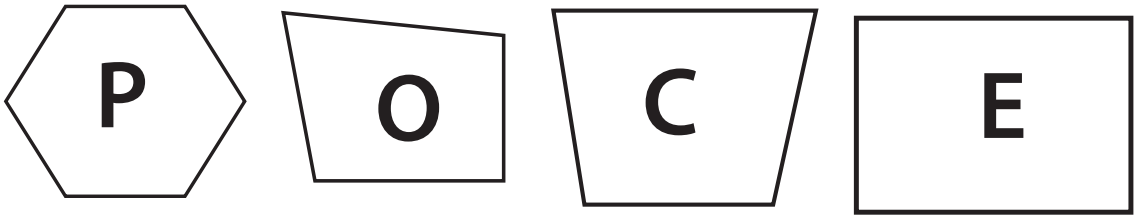

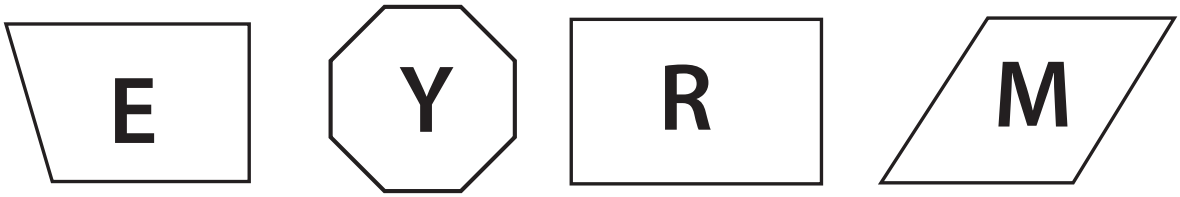

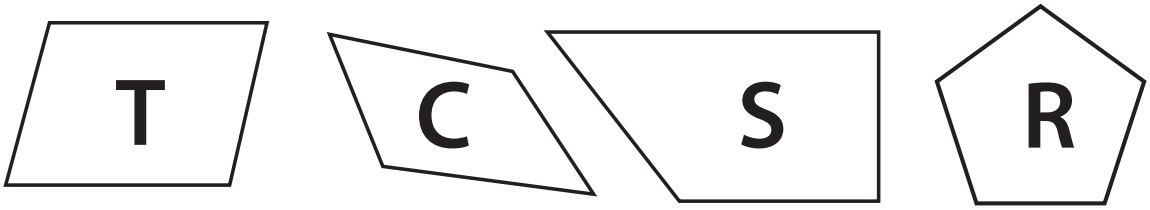

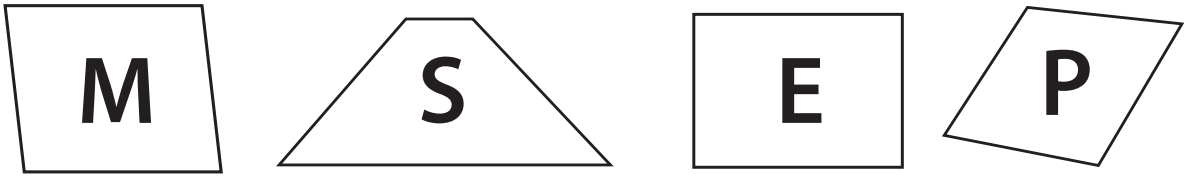

There is one trapezoid in each line. Identify which one it is by coloring it in.
Use the letter in each trapezoid to spell out the hidden word.

The Hidden Word: _ _ _ _ _ _

education.com Copyright © 2009-2010 by Education.com

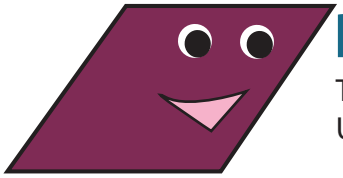

Parallelogram: Find the Hidden Word

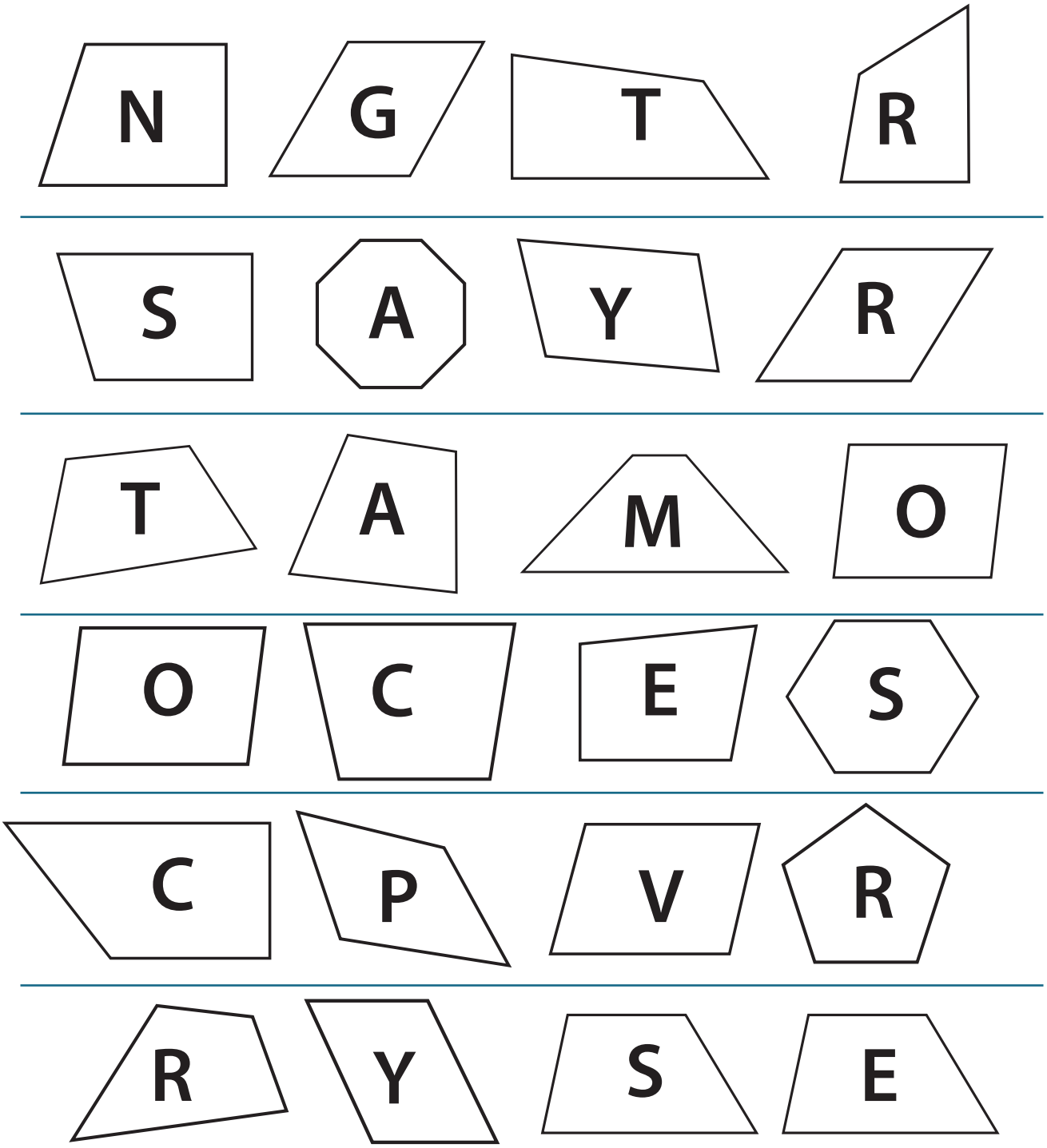

There is one parallelogram in each line. Identify which one it is by coloring it in. Use a letter in each parallelogram to spell out the hidden word.

The Hidden Word: _ _ _ _ _ _

education.com Copyright © 2009-2010 by Education.com

Figure This!

Read about each **solid figure**.

Three-dimensional, or **3-D**, **figures** are also called solid figures.

- The bottom of a solid figure is called the **base**.
- The sides of a solid figure are called **faces**.

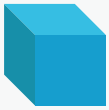

A **cube** is a solid figure with six equal square faces.

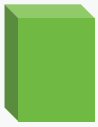

A **rectangular prism** is a solid figure with six rectangular faces.

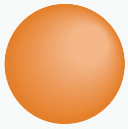

A **sphere** is a round solid figure with all points at an equal distance from the center.

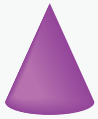

A **cone** is a solid figure that has a circular base and comes to a point at the top.

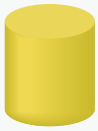

A **cylinder** is a solid figure with two equal circular bases.

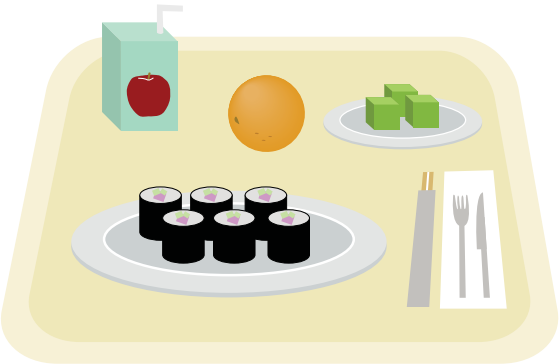

Can you identify **four** solid figures in the drawing?

_____

_____

_____

_____

Copyright 2008-2009 Education.com

Shape Up

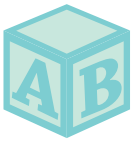

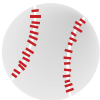

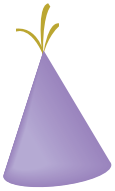

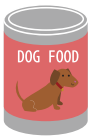

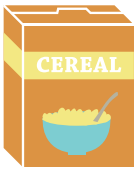

Draw a line to match each **solid figure** to its name.

cone

rectangular prism

cylinder

sphere

cube

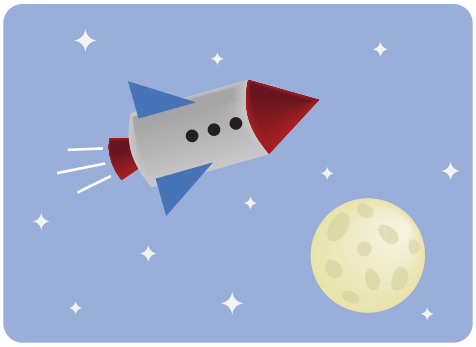

Identify **three** solid figures in the drawing.

_____

_____

_____

Copyright 2008-2009 Education.com

Created by : education.com
www.education.com/worksheets

Great job!

_____

is an Education.com math superstar

education.com

Answer Sheets

Geometry Shape Up

Naming Quadrilaterals
Polygons: Name That Shape
Parallelogram: Find the Hidden Word

Want more workbooks? Join Education.com Plus to save time and money.
http://www.education.com/education-plus/

Copyright © 2012 Education.com. All Rights Reserved

Answer Sheet

Math
Geometry

Naming Quadrilaterals

Quadrilaterals are polygons with four edges (sides), four vertices (corners).

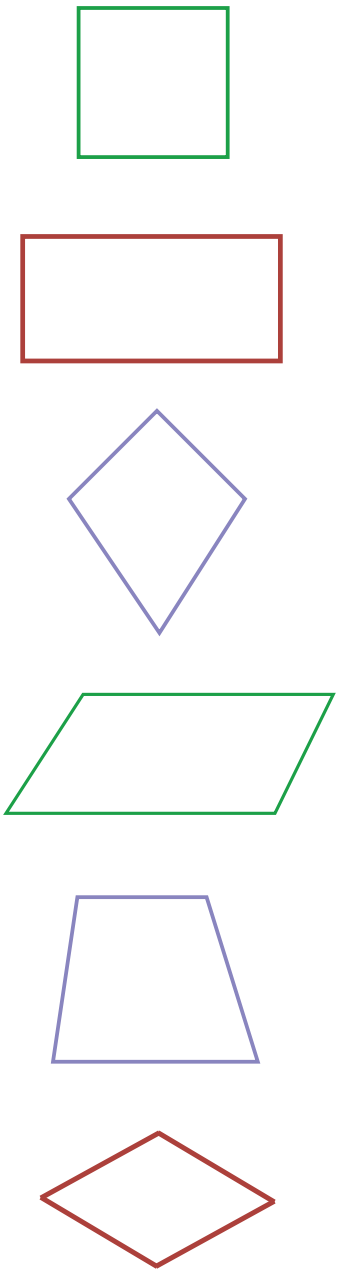

Choose the word from the word bank and write the correct name of each quadrilateral.

Kite

Rhombus

Trapezoid

Rectangle

Square

Parallelogram

SQUARE

RECTANGLE

KITE

PARALLELOGRAM

TRAPEZOID

RHOMBUS

education.com Copyright © 2010-2011 by Education.com

More worksheets at www.education.com/worksheets

Answer Sheet

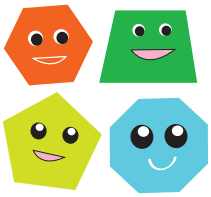

Polygons: Name That Shape

Use a ruler to draw a line to complete each shape. Do you know the name of the shape? Write it down on the line provided.

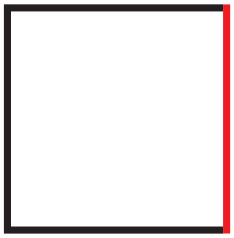

SQUARE

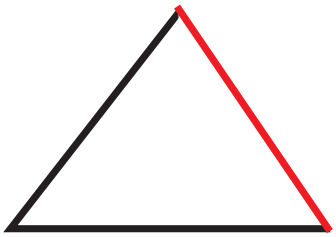

TRIANGLE

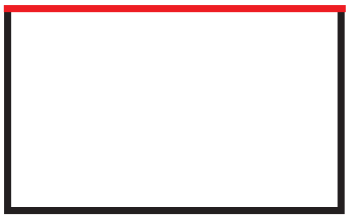

RECTANGLE

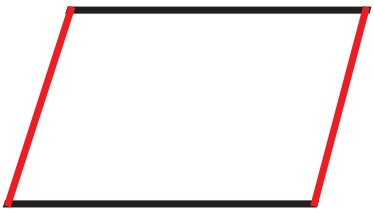

PARALLELOGRAM

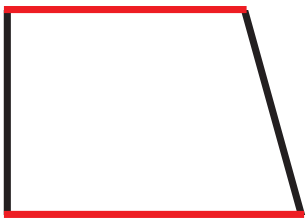

TRAPEZOID

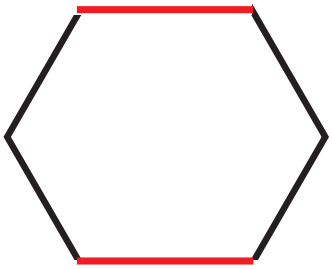

HEXAGON

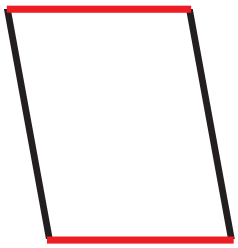

PARALLELOGRAM

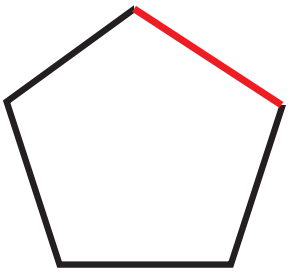

PENTAGON

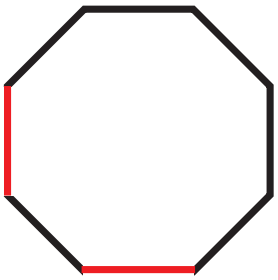

OCTAGON

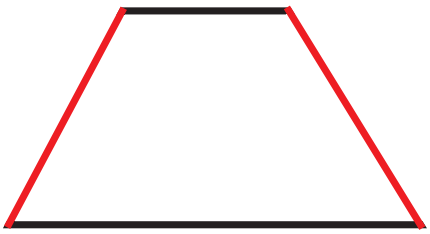

TRAPEZOID

education.com Copyright © 2009-2010 by Education.com

Answer Sheet

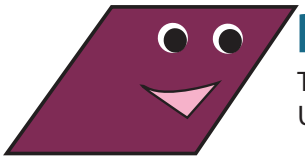

Parallelogram: Find the Hidden Word

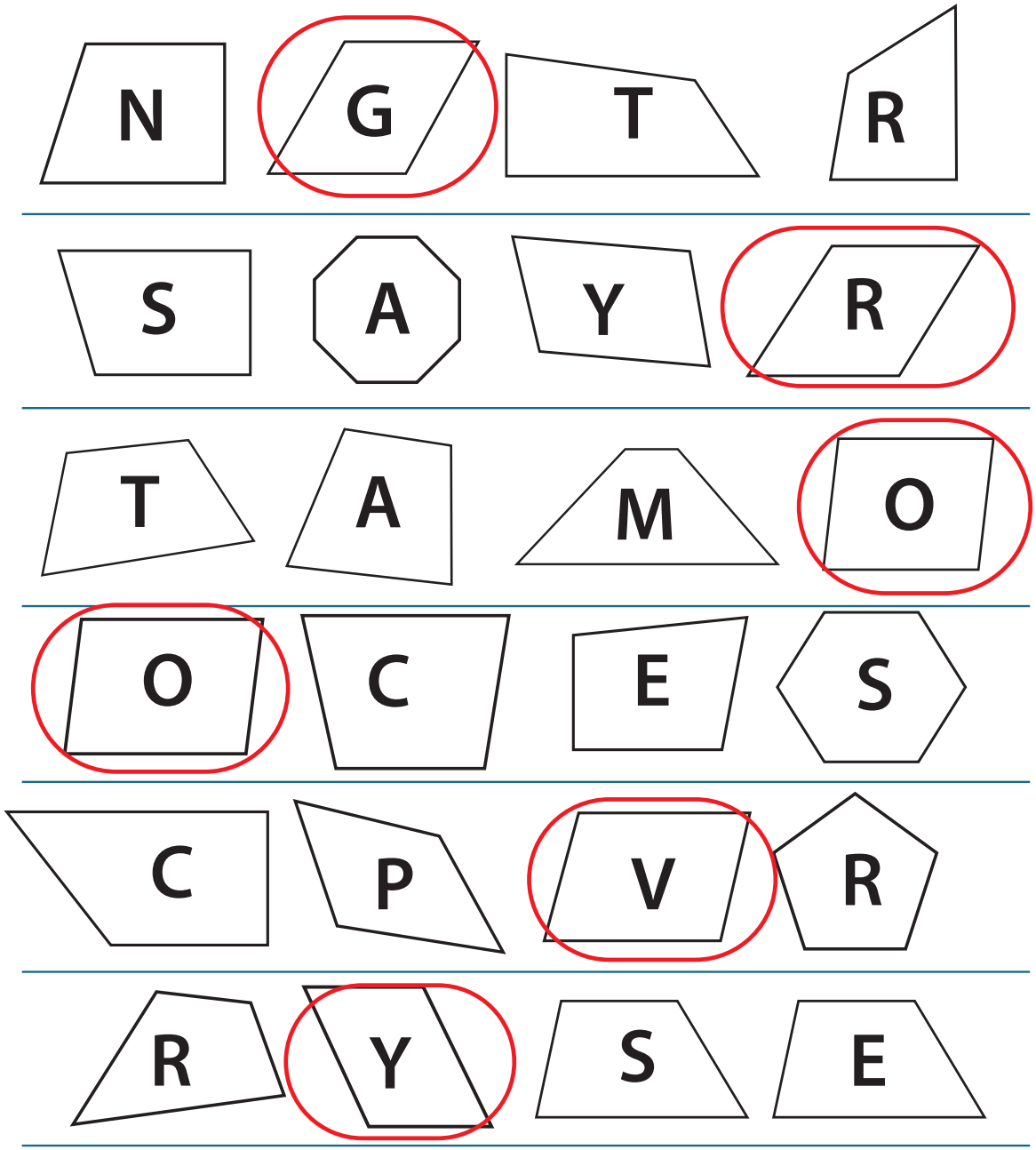

There is one parallelogram in each line. Identify which one it is by coloring it in.
Use a letter in each parallelogram to spell out the hidden word.

The Hidden Word: G R O O V Y

education.com Copyright © 2009-2010 by Education.com