Make Believe

1st GRADE

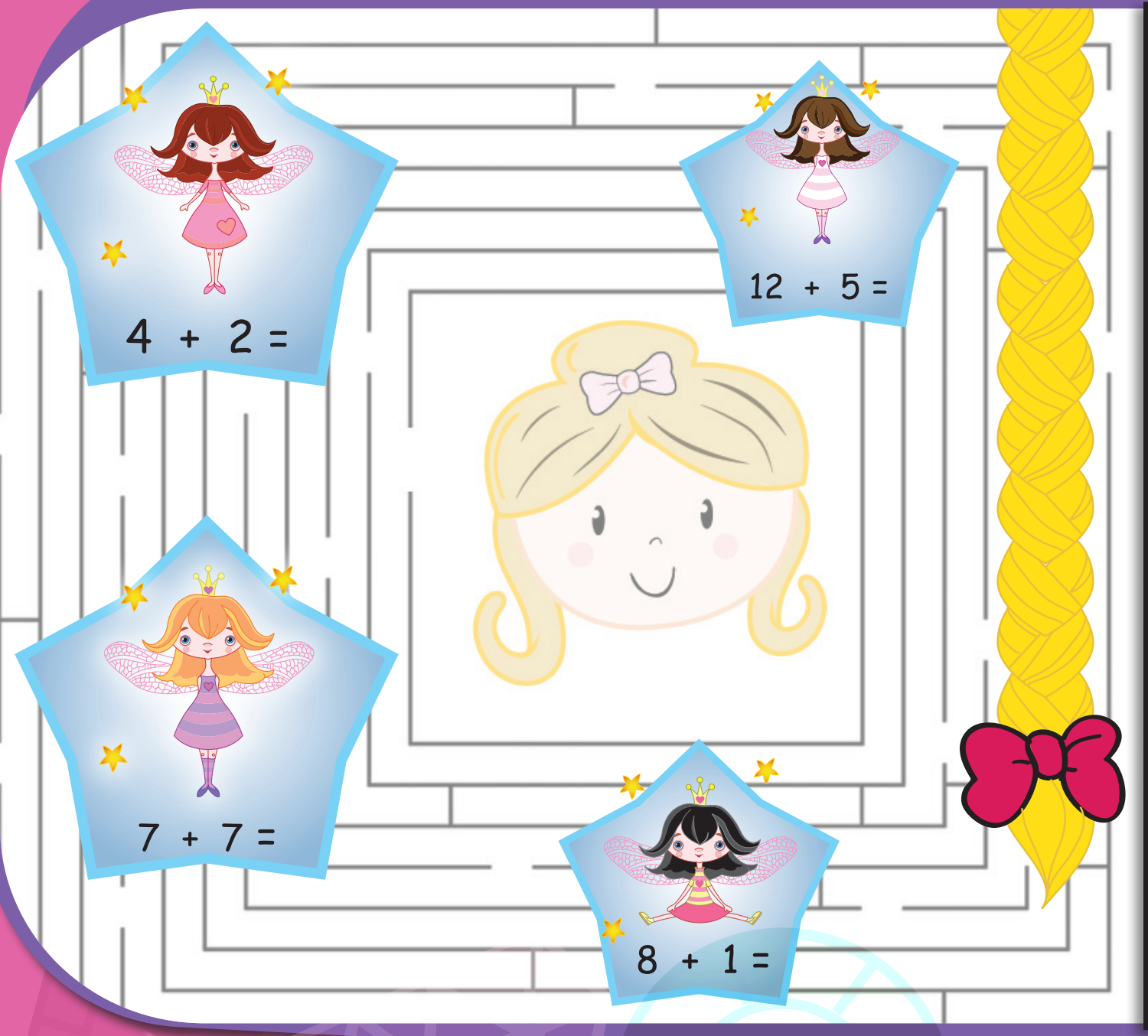

education.com

Table of Contents

Make Believe

Ring Toss
Fairy Addition #1
Fairy Coloring Page #1
Cinderella: Fairy Tale Storyboards
Fairy Addition #2
Fairy Addition #3
Pretty Princess Fairy
Rapunzel's Braid Chart
Fairy Addition #4
Fairy Addition #5
Sports Fairies
Rapunzel Math
Fairy Addition #6
Finish the Drawing: Rapunzel's Hair
Fairy Addition #7
Color By Number: Fairy
Fairy Coloring Page #2
Finish the Drawing: Rapunzel's Tower
Rapunzel's Rescue
Castle Maze
Creative Writing
Floral Jewel Crown

Certificate of Completion

Want more workbooks? Join Education.com Plus to save time and money.
http://www.education.com/education-plus/

Copyright © 2012 Education.com. All Rights Reserved

Ring Toss

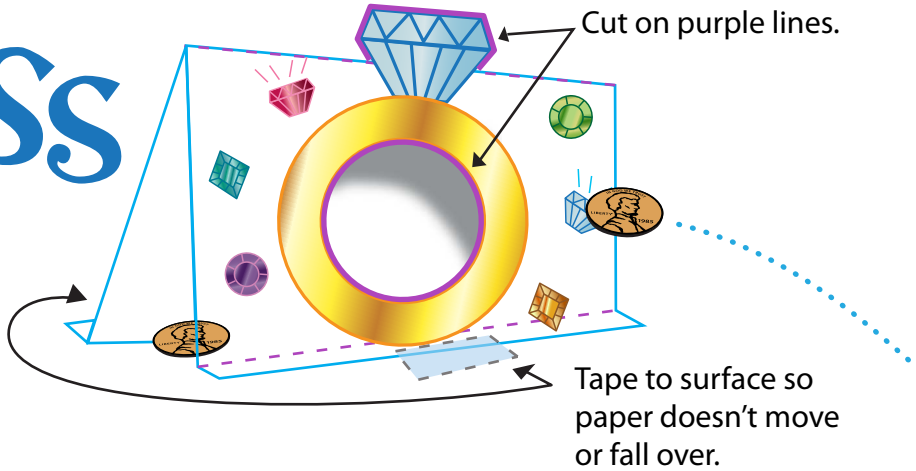

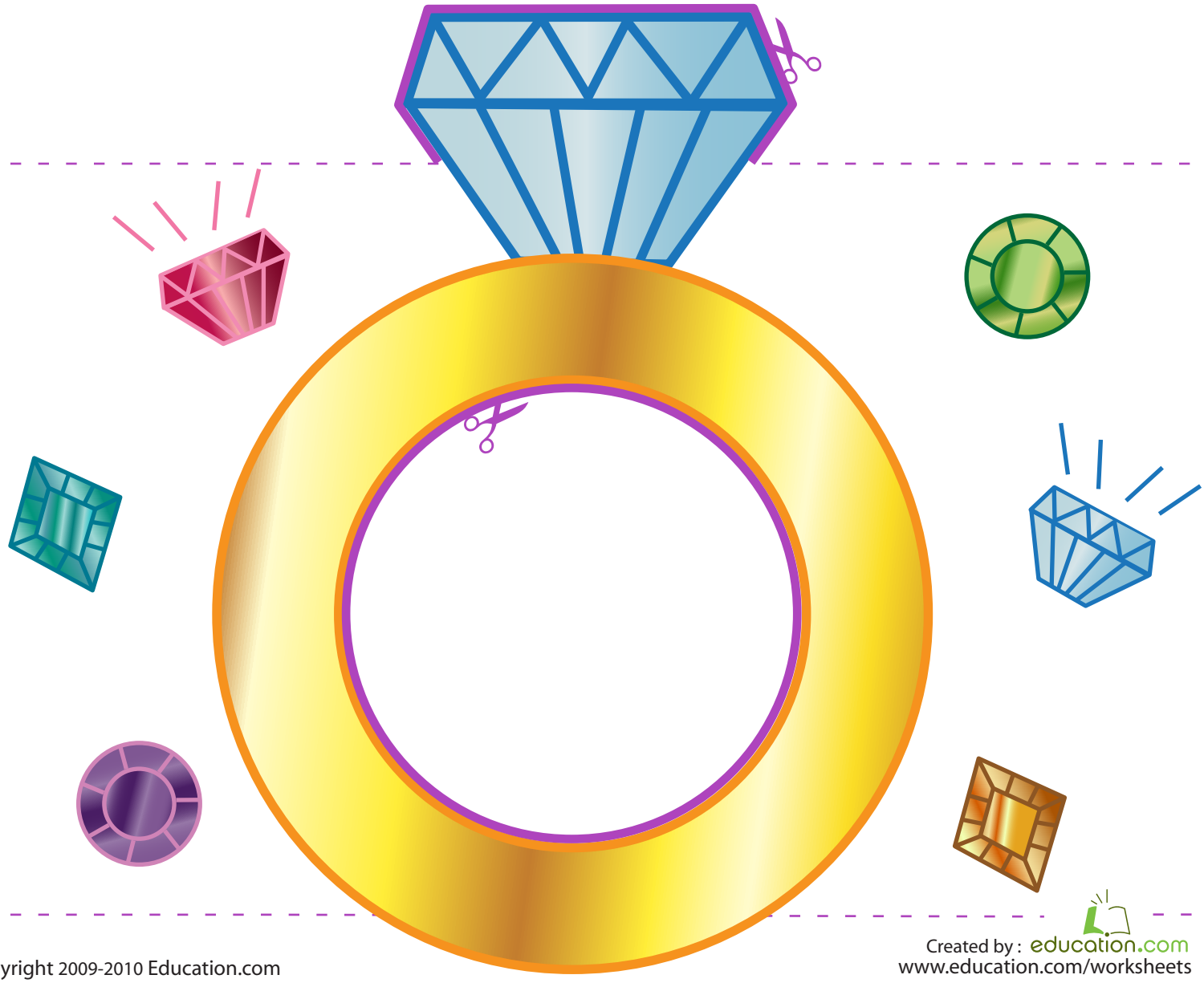

Take turns tossing pennies into the ring. The one who makes the most pennies in, wins!

1. Have a grown-up help cut and fold this game.
2. Cut on purple lines.
3. Fold on dotted lines so paper stands up like a tent. You may have to adjust the folding due to printer results.
4. Tape paper flap to surface so it won't move if a penny hits it.

Copyright 2009-2010 Education.com

Created by : education.com
www.education.com/worksheets

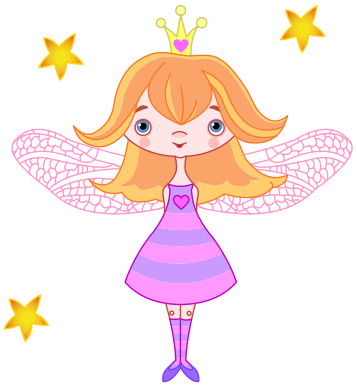

Fairy Addition

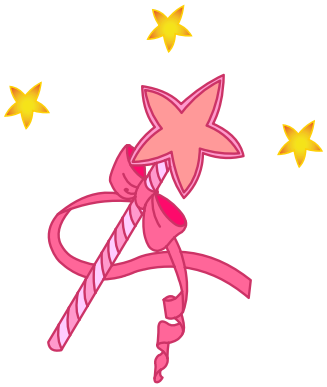

Add together the numbers below
and write down how many there are!

2	3	4	5
+ 2	+ 3	+ 4	+ 5
____	____	____	____

6 + 6 =

7 + 7 =

8 + 8 =

9 + 9 =

10 + 10 =

Color The Fairy!

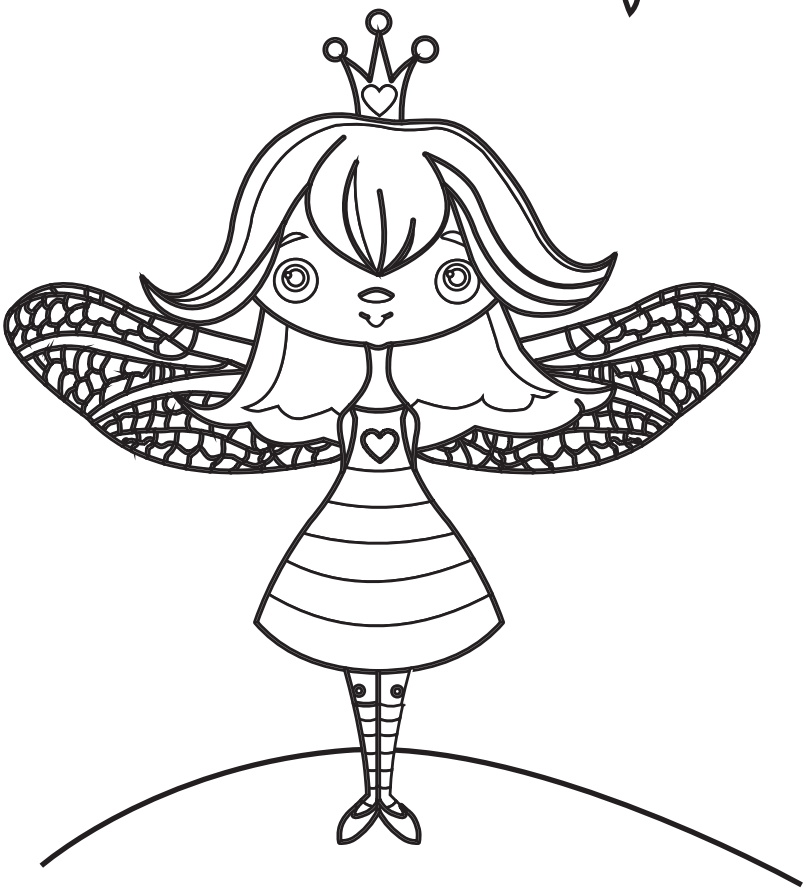

education.com Copyright © 2011-2012 by Education.com

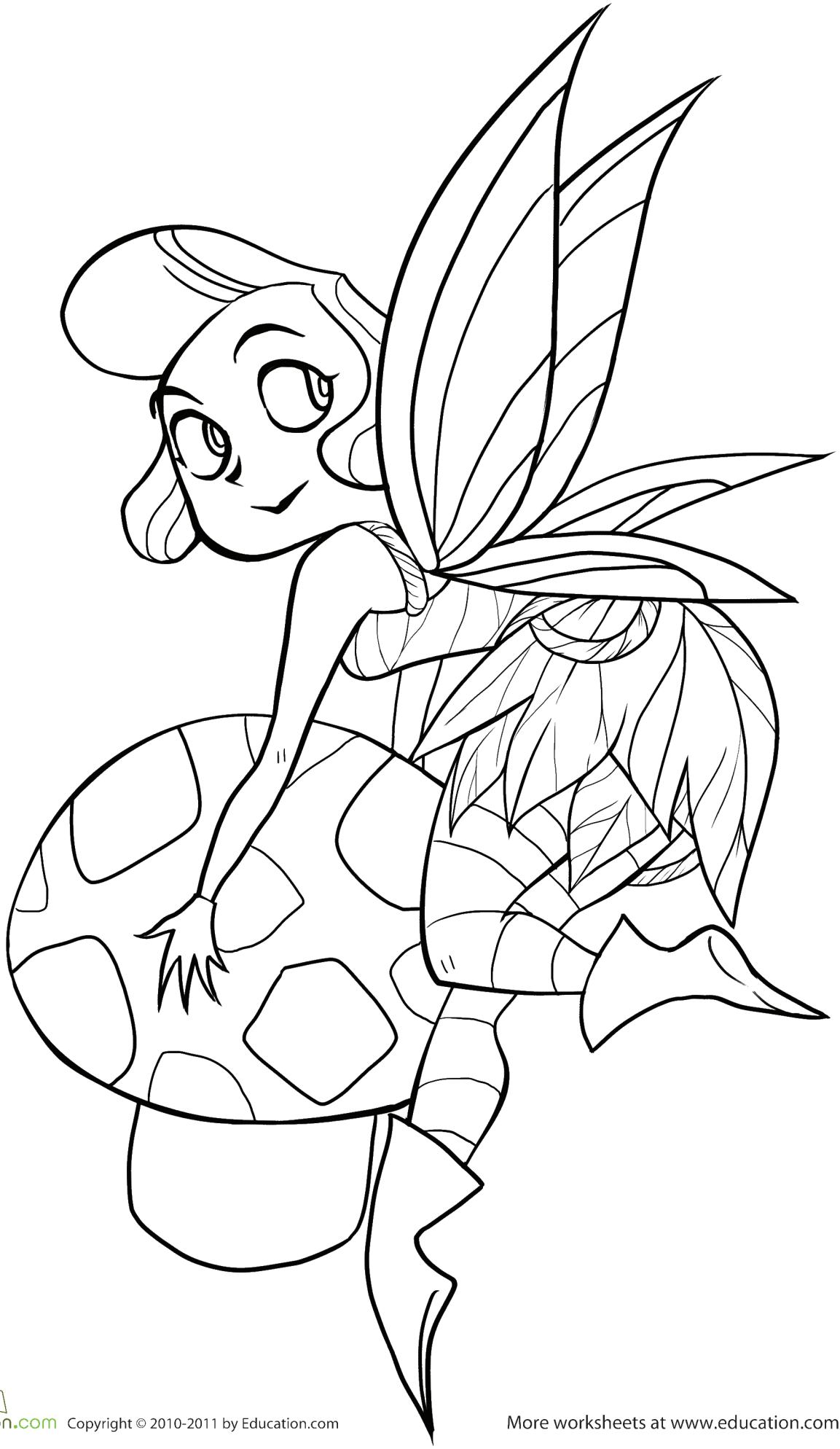

education.com Copyright © 2010-2011 by Education.com

More worksheets at www.education.com/worksheets

CINDERELLA - fairytale storyboards

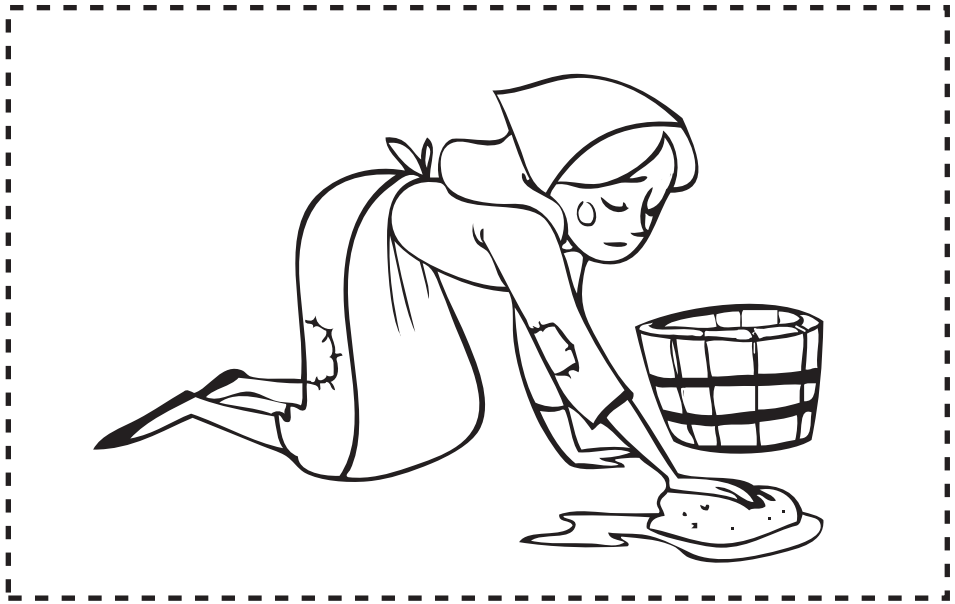

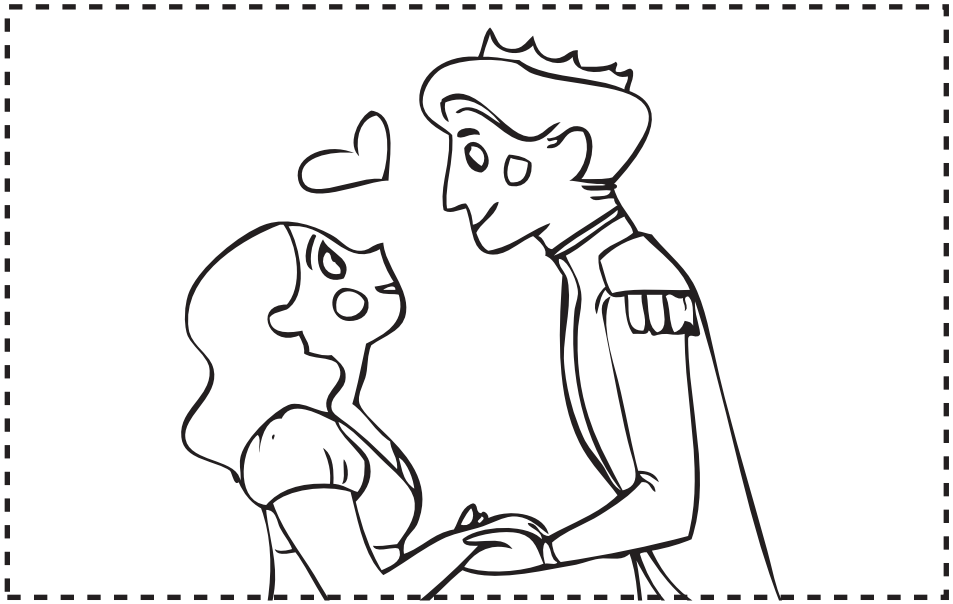

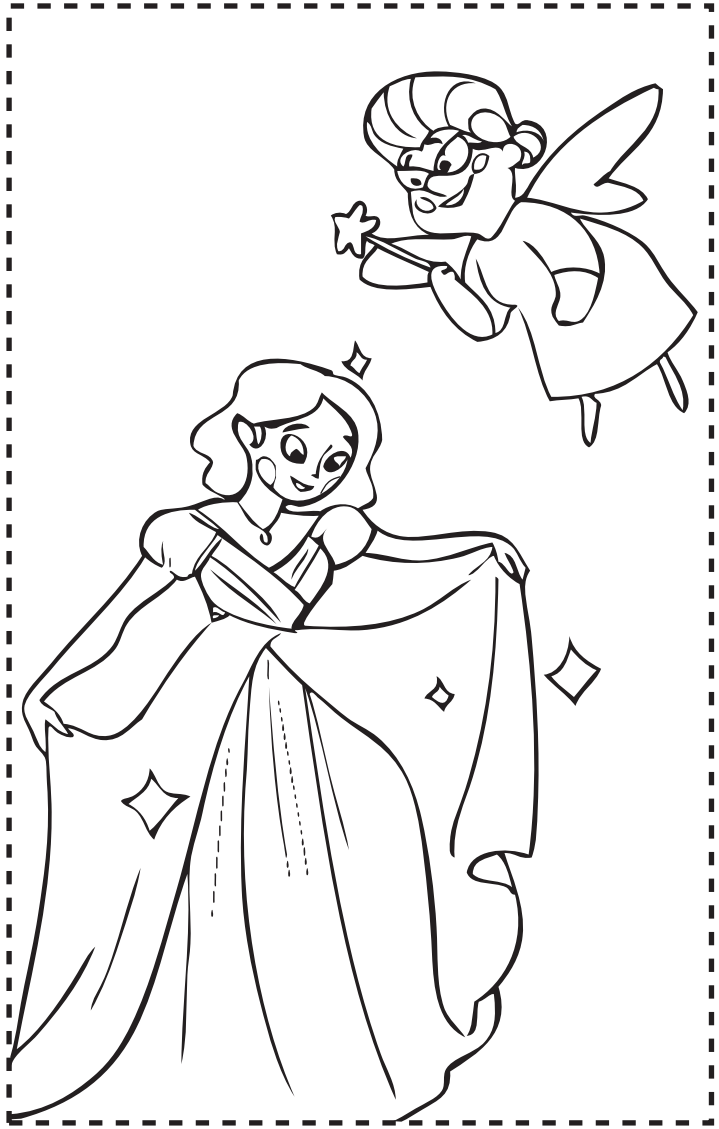

Oh no! This story has gotten all mixed up. Can you put the scenes from this classic fairytale back in the right place? Color and cut out the storyboards and place them in the correct order.

education.com Copyright ©2012-2013 by Education.com

CINDERELLA - fairytale storyboards

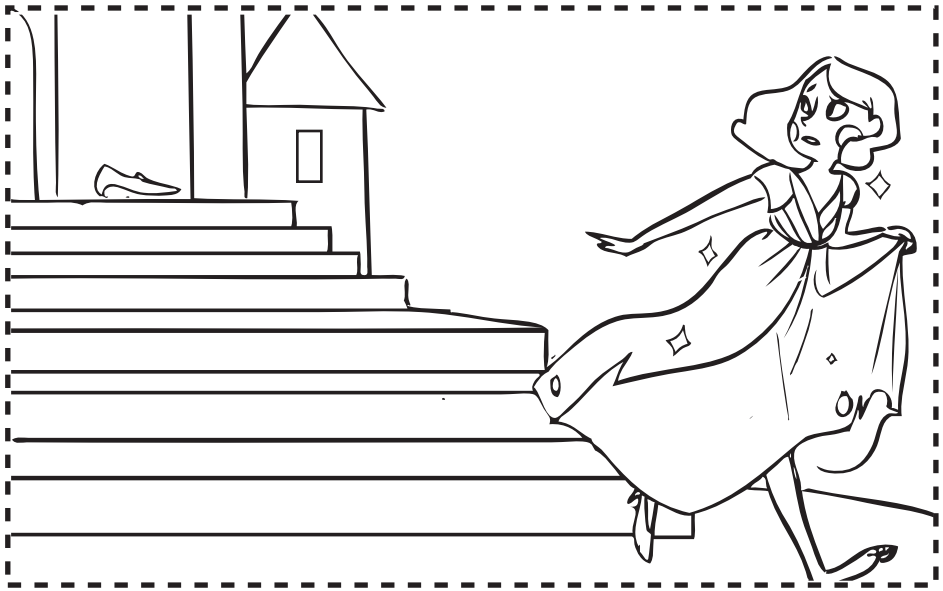

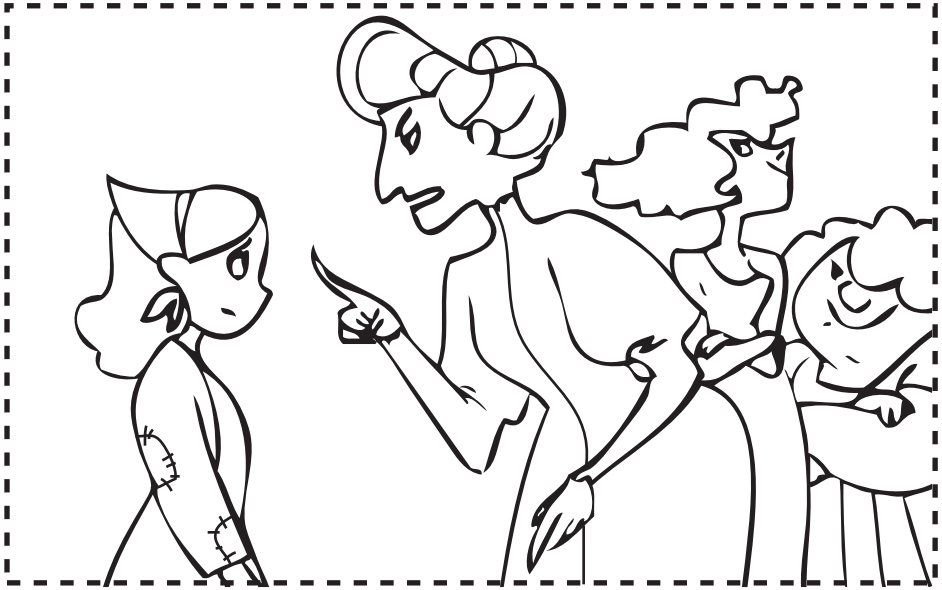

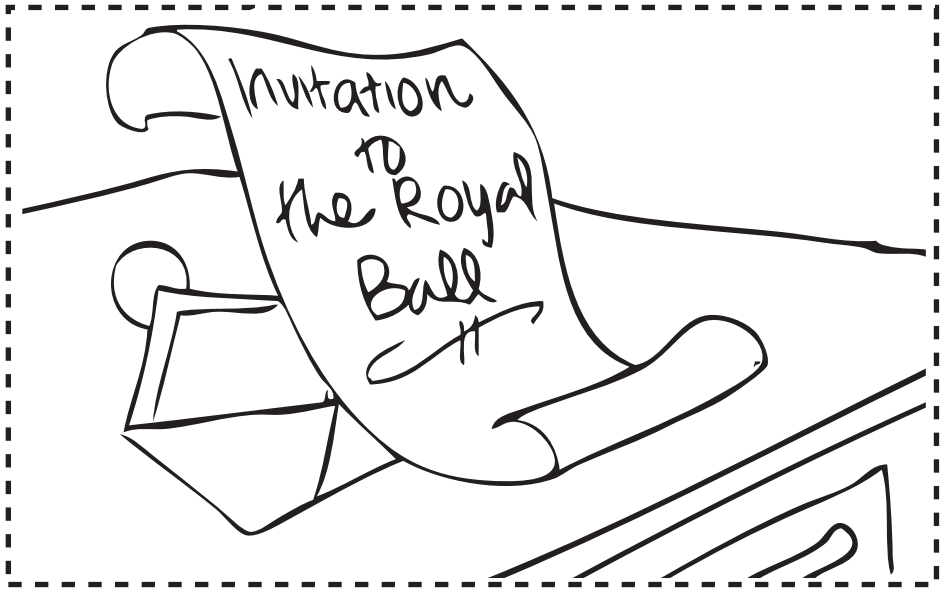

Oh no! This story has gotten all mixed up. Can you put the scenes from this classic fairy tale back in the right place? Color and cut out the storyboards and place them in the correct order.

education.com Copyright ©2012-2013

CINDERELLA - fairytale storyboards

Oh no! This story has gotten all mixed up. Can you put the scenes from this classic fairytale back in the right place? Color and cut out the storyboards and place them in the correct order.

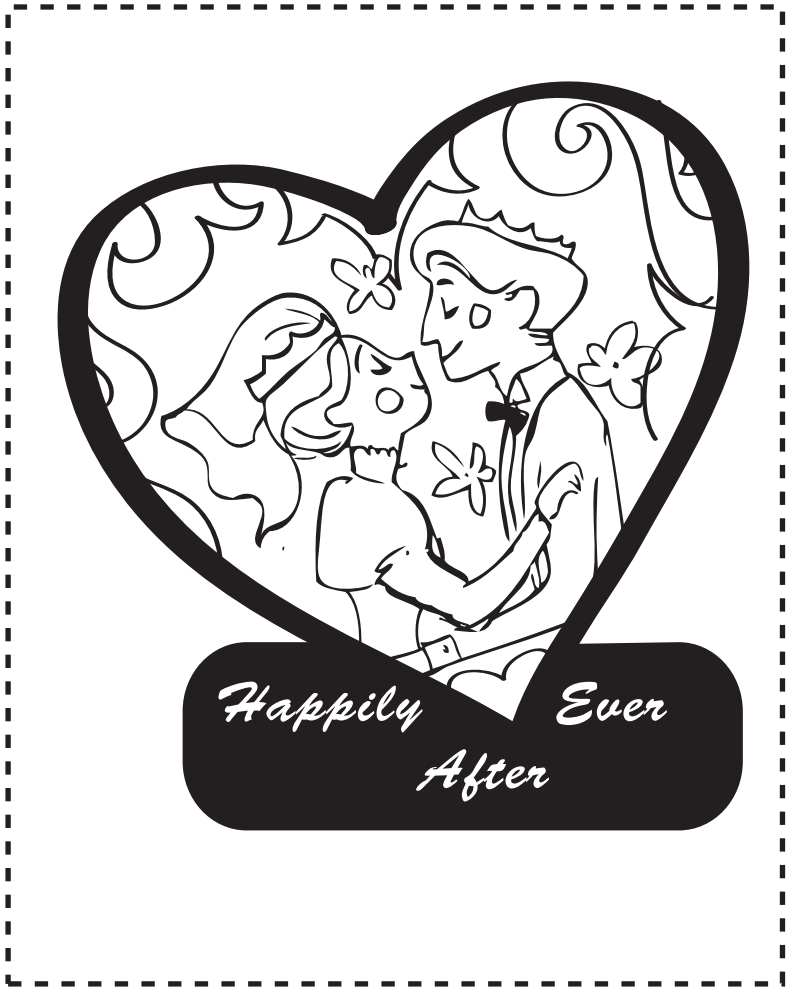

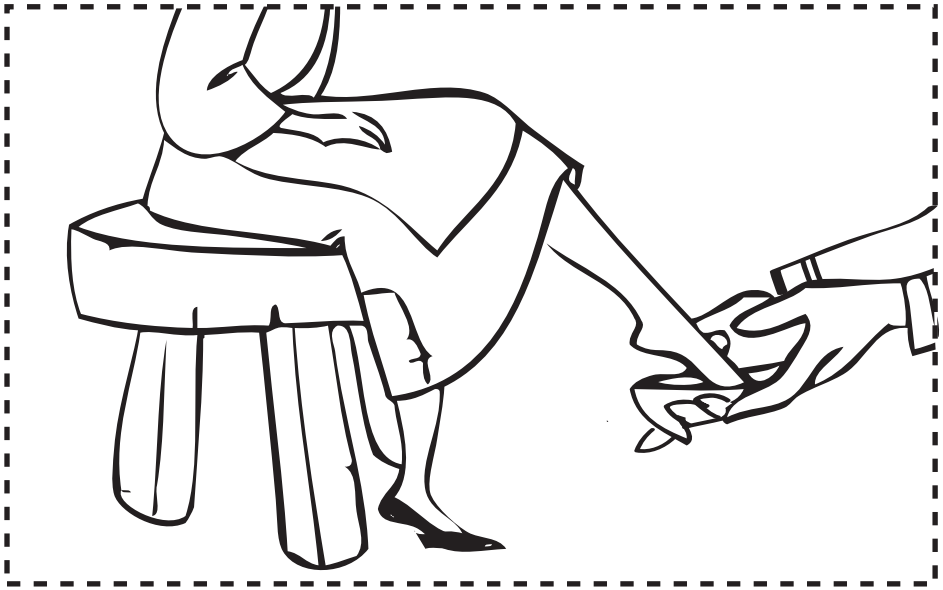

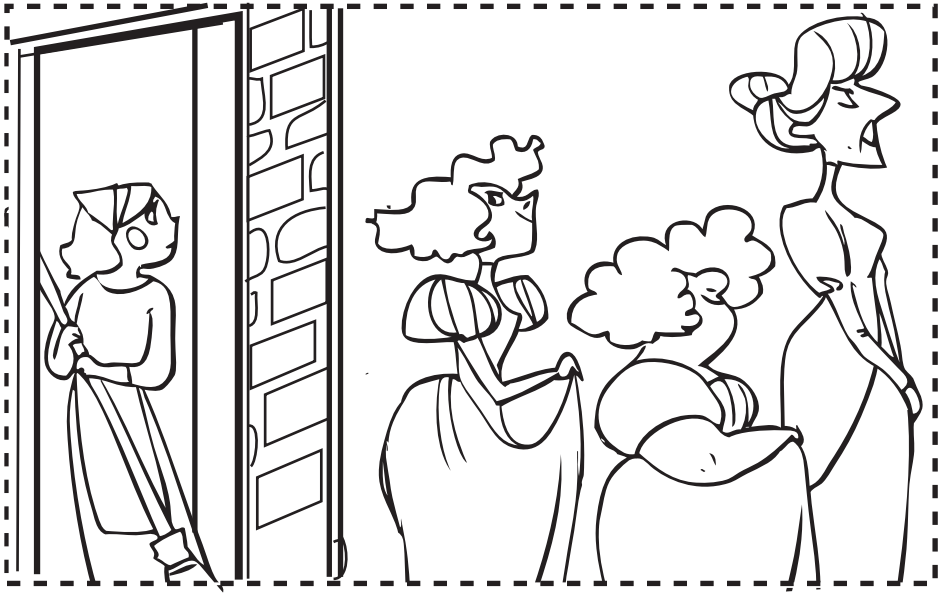

education.com Copyright ©2012-2013 by Education.com

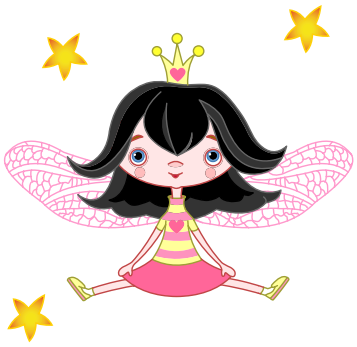

Fairy Addition

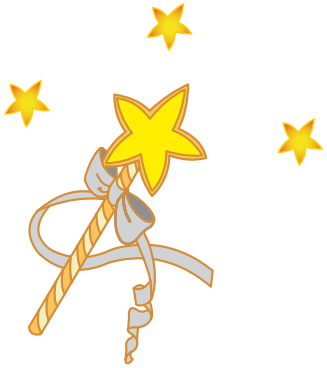

Add together the numbers below
and write down how many there are!

3 + 2 =	4 + 3 =	5 + 4 =	4 + 6 =

5 + 3 =

7 + 2 =

9 + 1 =

5 + 5 =

How many flowers are there all together?

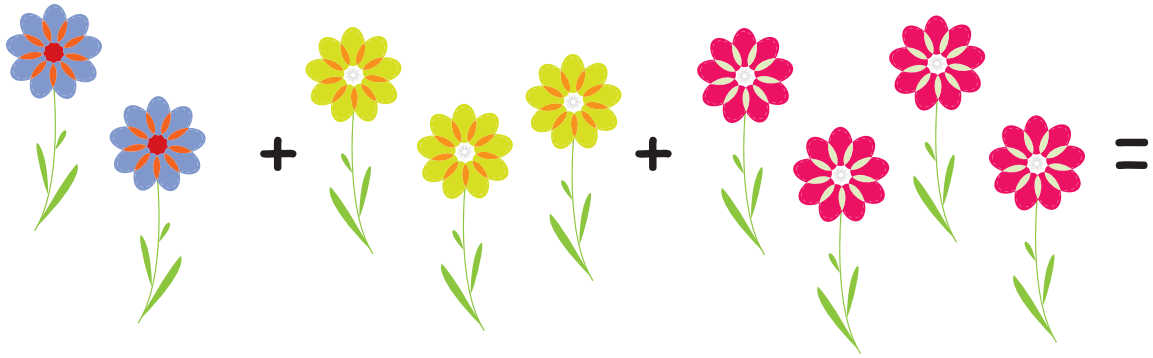

education.com Copyright © 2011-2012 by Education.com

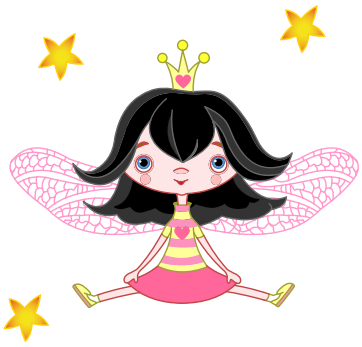

Fairy Addition

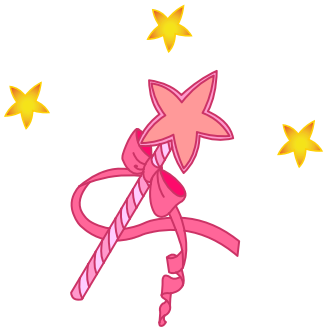

Add together the numbers below
and write down how many there are!

5 + 5 _____	2 +7 _____	9 + 1 _____	3 + 6 _____

7 + 3 =

4 + 5 =

8 + 1 =

3 + 4 =

6 + 2 =

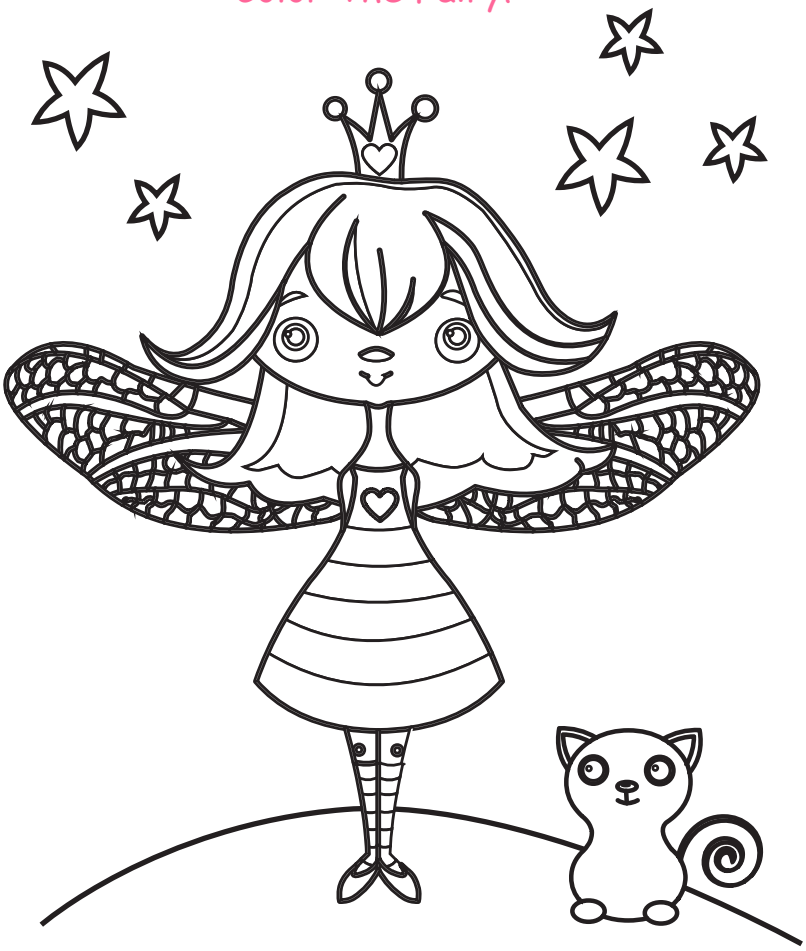

Color The Fairy!

education.com Copyright © 2011-2012 by Education.com

Pretty Princess Fairy

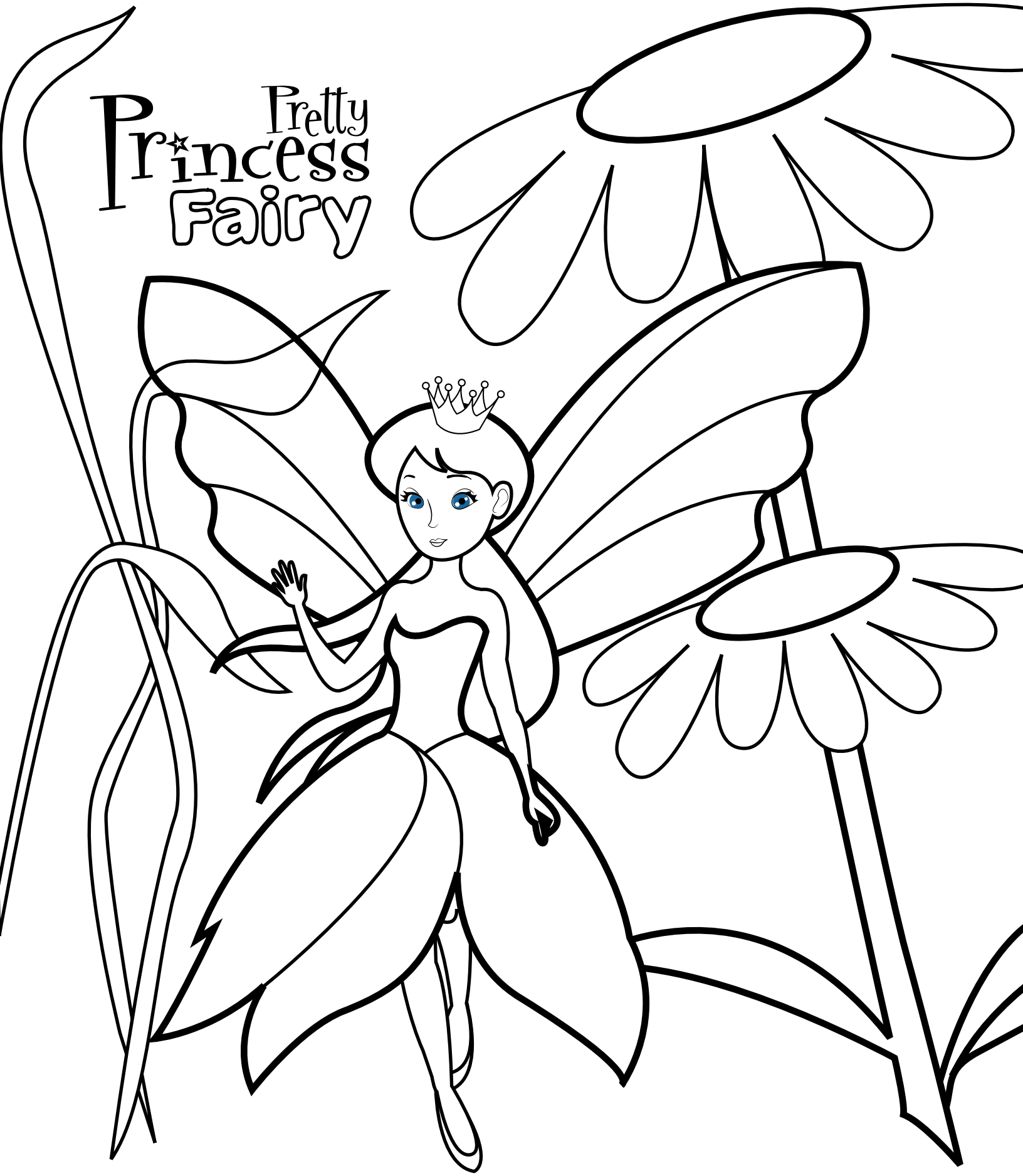

education.com Copyright © 2011-2012 by Education.com

More worksheets at www.education.com/worksheets

RAPUNZEL'S BRAID CHART

Help Rapunzel measure the length of her braid in feet by using the ruler on the side .

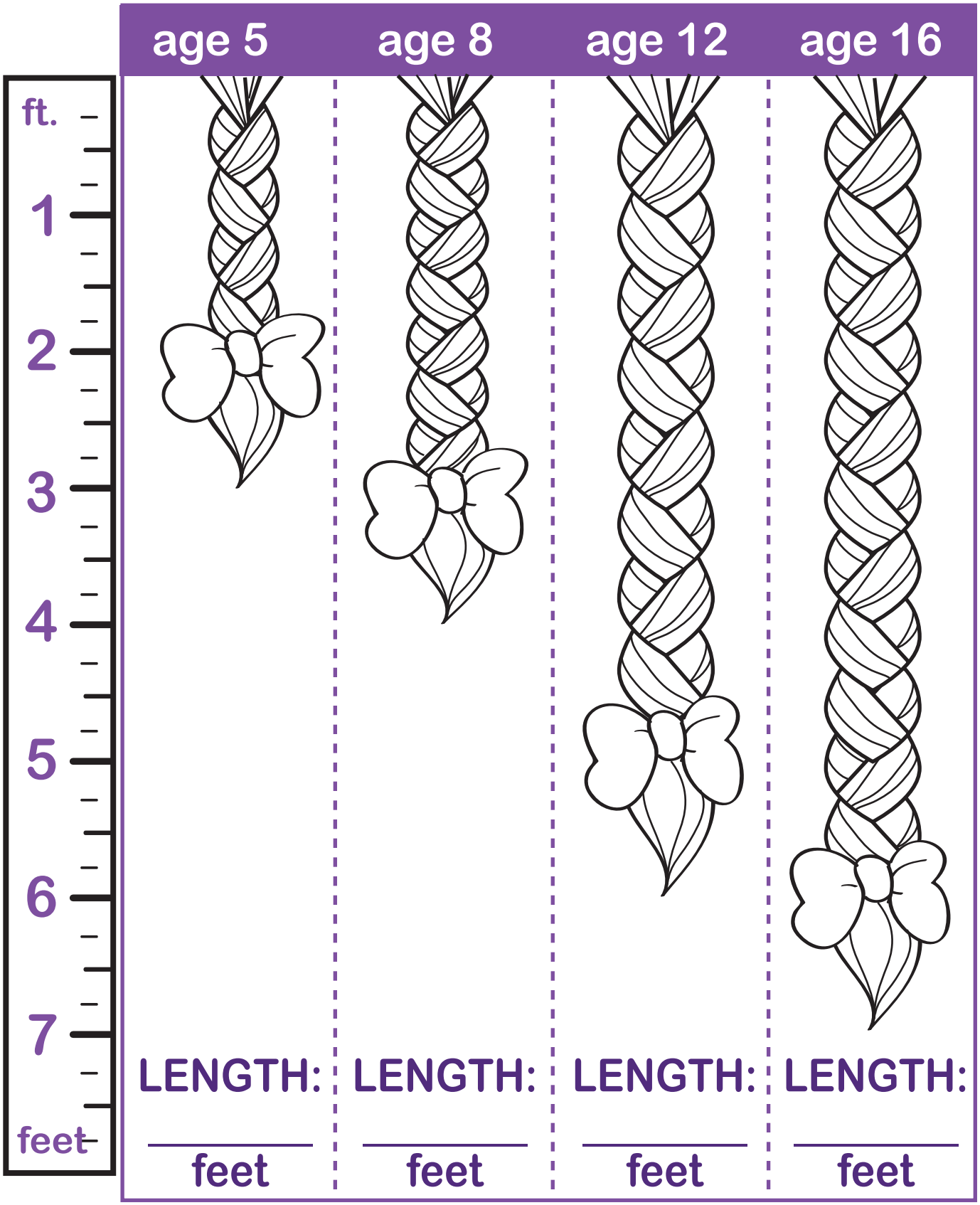

education.com Copyright © 2012-2013 by Education.com

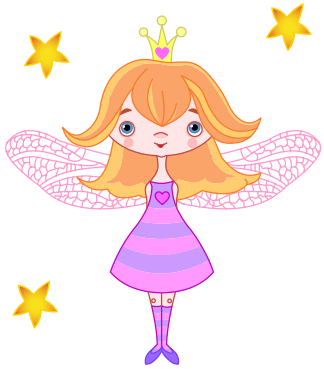

Fairy Addition

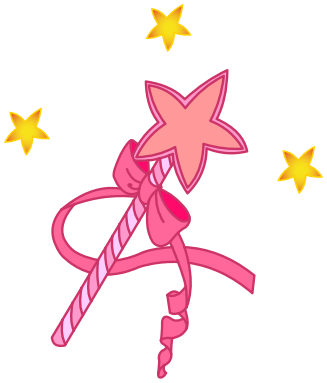

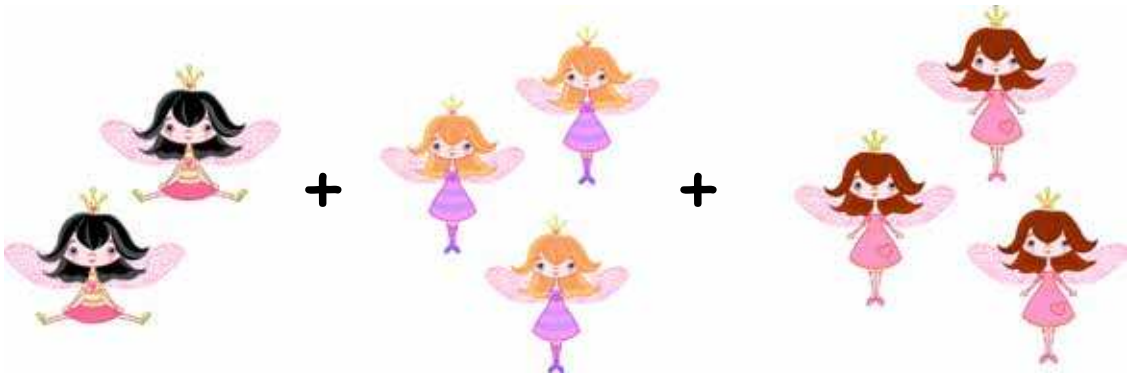

Add together the numbers below and write down how many there are!

$$\begin{array}{r} 2 \\ +\ 2 \\ \hline \end{array} \qquad \begin{array}{r} 2 \\ +\ 3 \\ \hline \end{array} \qquad \begin{array}{r} 3 \\ +\ 4 \\ \hline \end{array} \qquad \begin{array}{r} 4 \\ +\ 1 \\ \hline \end{array}$$

2 + 3 =

3 + 2 =

4 + 1 =

3 + 4 =

How many fairies are there all together?

education.com Copyright © 2011-2012 by Education.com

More worksheets at www.education.com/worksheets

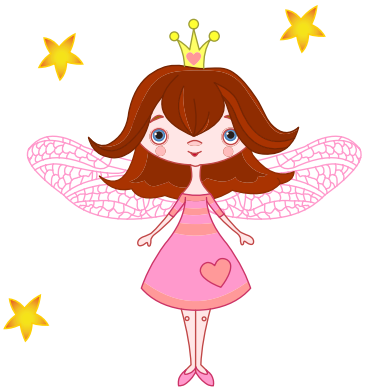

Fairy Addition

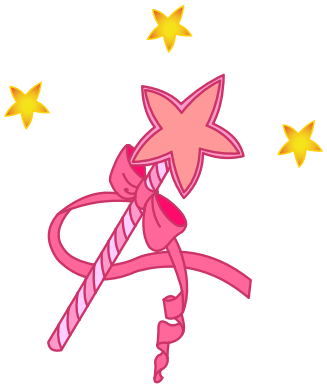

Add together the numbers below and write down how many there are!

$$\begin{array}{r} 3 \\ +\ 4 \\ \hline \end{array} \qquad \begin{array}{r} 6 \\ +\ 2 \\ \hline \end{array} \qquad \begin{array}{r} 7 \\ +\ 3 \\ \hline \end{array} \qquad \begin{array}{r} 5 \\ +\ 4 \\ \hline \end{array}$$

8 + 2 =

3 + 5 =

4 + 2 =

7 + 1 =

6 + 3 =

4 + 4 =

Color the Fairy!

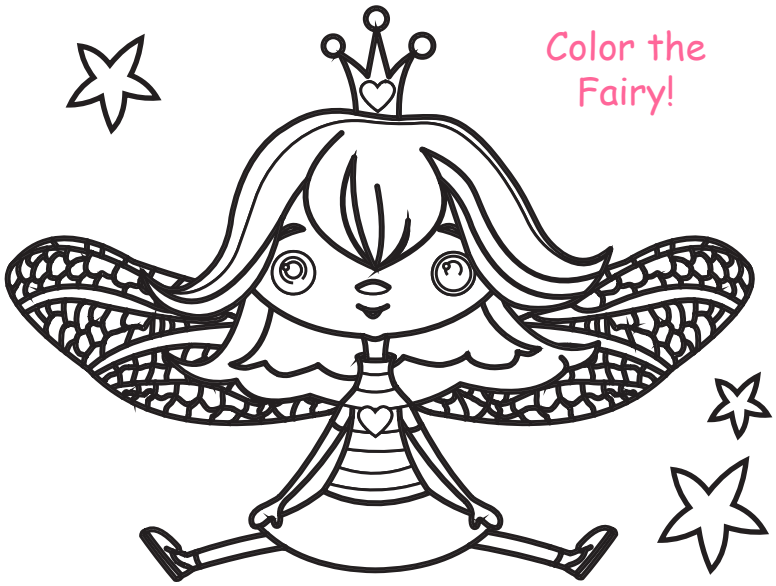

education.com Copyright © 2011-2012 by Education.com

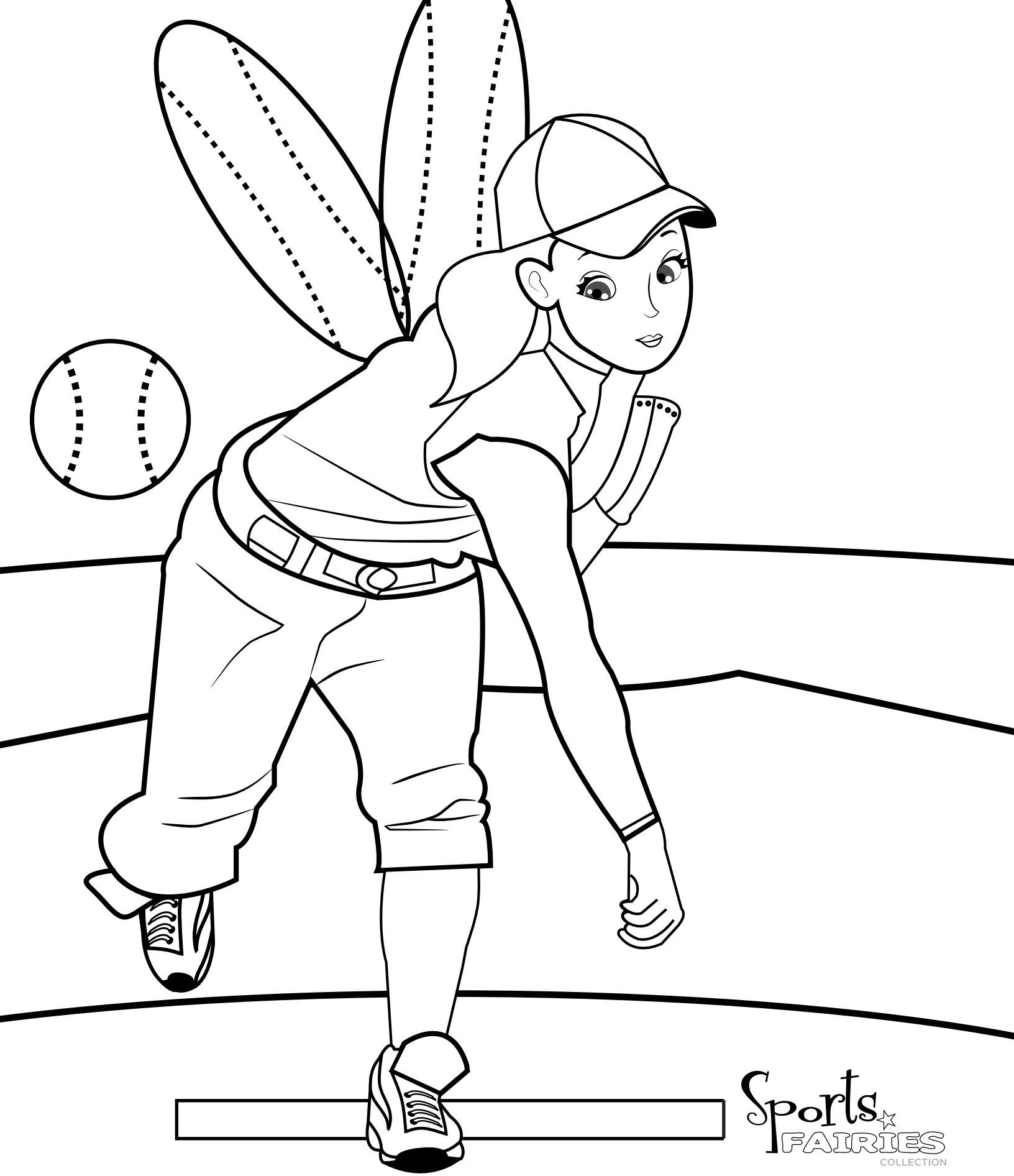

Sports FAIRIES COLLECTION

Dainty on the Diamond

education.com Copyright © 2011-2012 by Education.com

More worksheets at www.education.com/worksheets

Rapunzel Math!

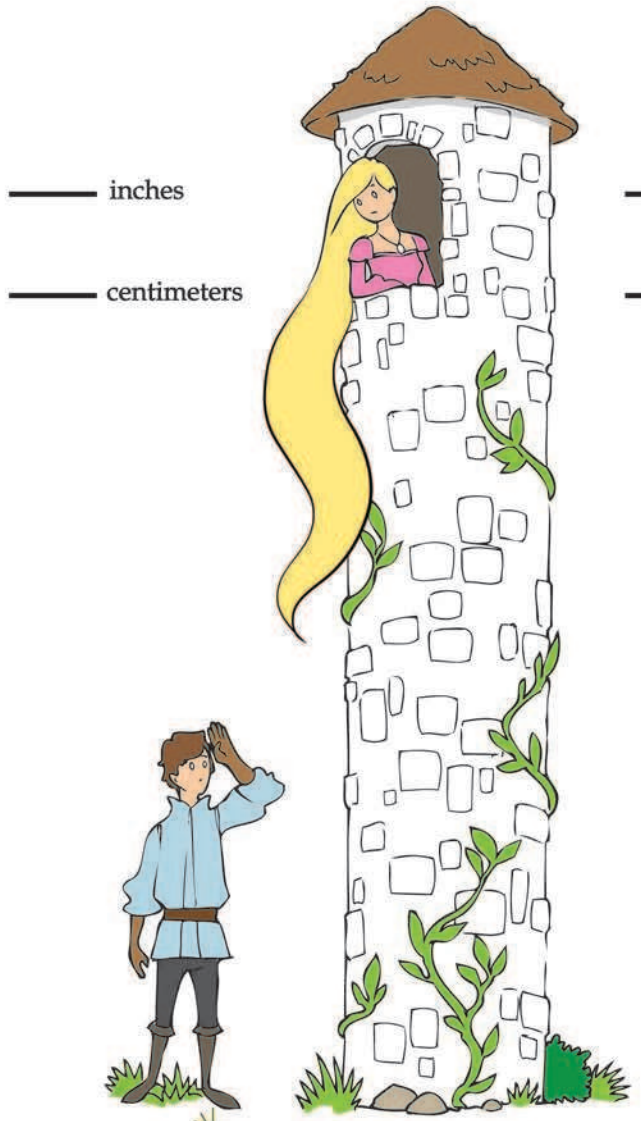

Directions: Rapunzel must let down her hair so the prince can climb up to her window! Use a ruler to measure how long her hair is. Start from the top of her head, to the bottom tip of her hair. Measure the length in both inches and centimeters.

_____ inches

_____ centimeters

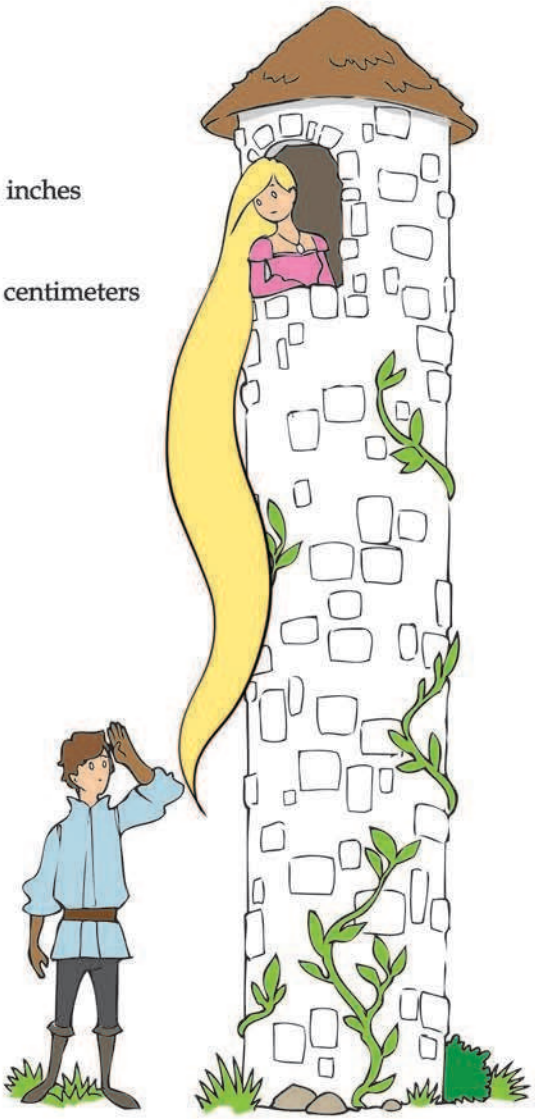

_____ inches

_____ centimeters

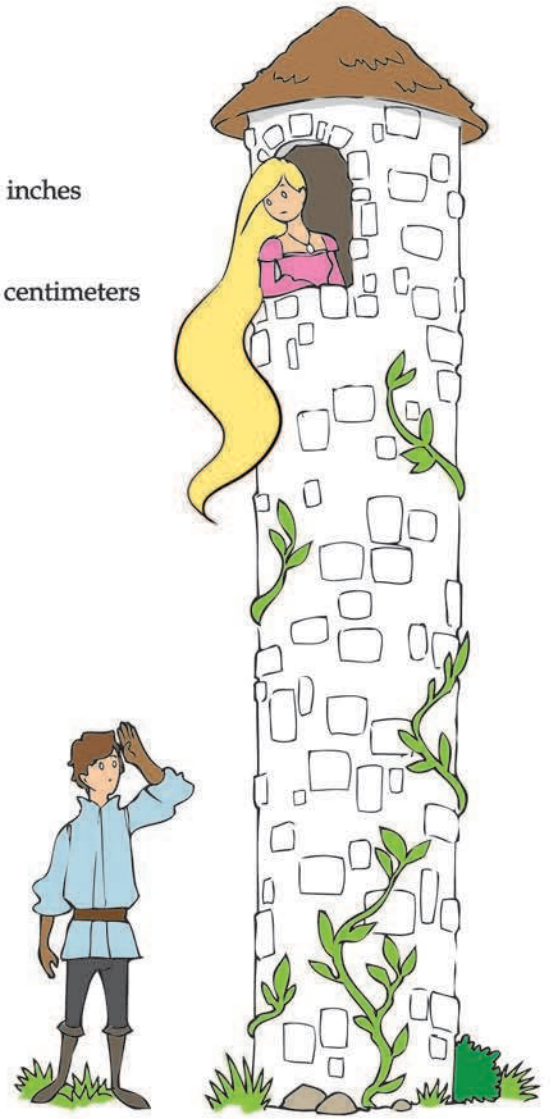

_____ inches

_____ centimeters

Created by: education.com
Copyright © 2012-2013 by Education.com

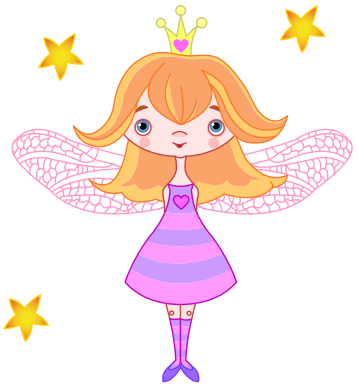

Fairy Addition

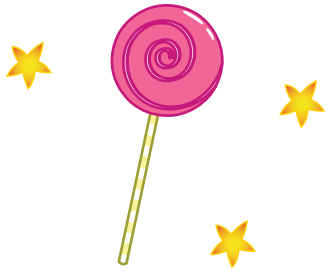

Add together the numbers below
and write down how many there are!

15 + 4 =	13 + 6 =	14 + 5 =	12 + 8 =

9 + 7 =

15 + 5 =

14 + 4 =

12 + 7 =

8 + 8 =

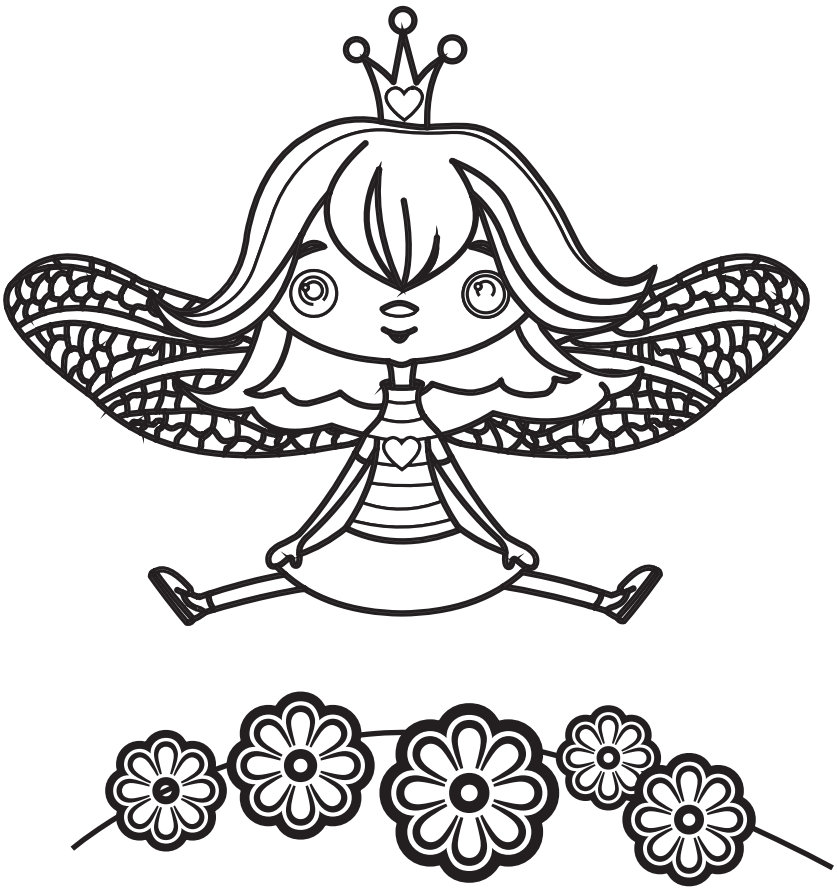

Color The Fairy!

education.com Copyright © 2011-2012 by Education.com

FINISH THE DRAWING:
RAPUNZEL'S HAIR

Help Rapunzel style her hair by finishing the drawing with a crazy hairdo!

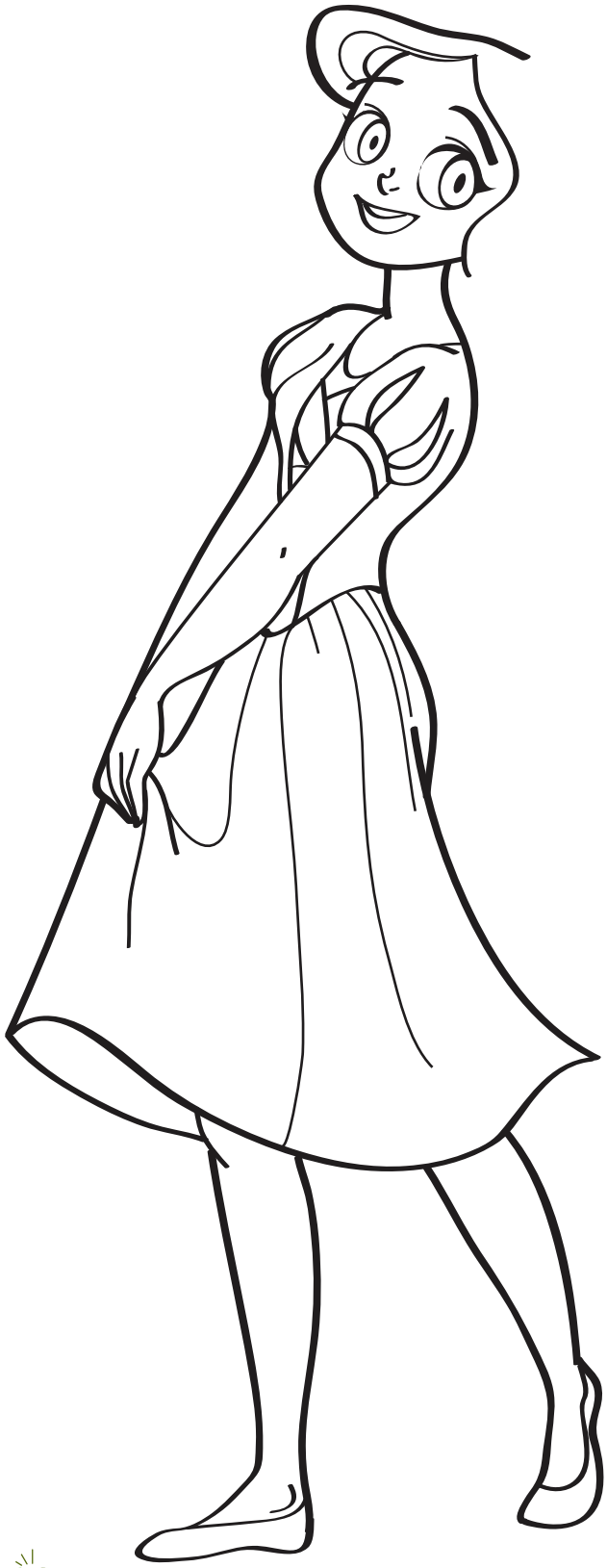

education.com Copyright © 2012-2013 by Education.com

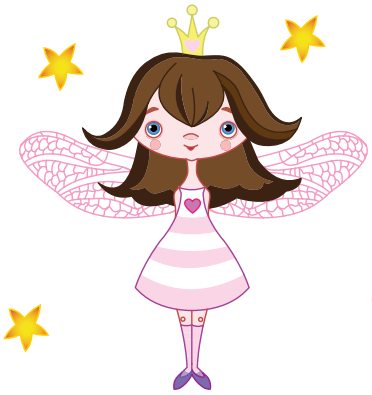

Fairy Addition

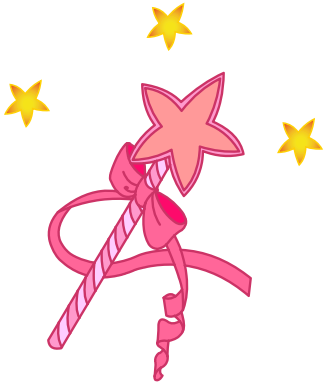

Add together the numbers below
and write down how many there are!

10 + 5 =	11 + 4 =	10 + 9 =	12 + 6 =

12 + 5 =

13 + 3 =

17 + 1 =

14 + 4 =

15 + 2 =

Color The Fairy!

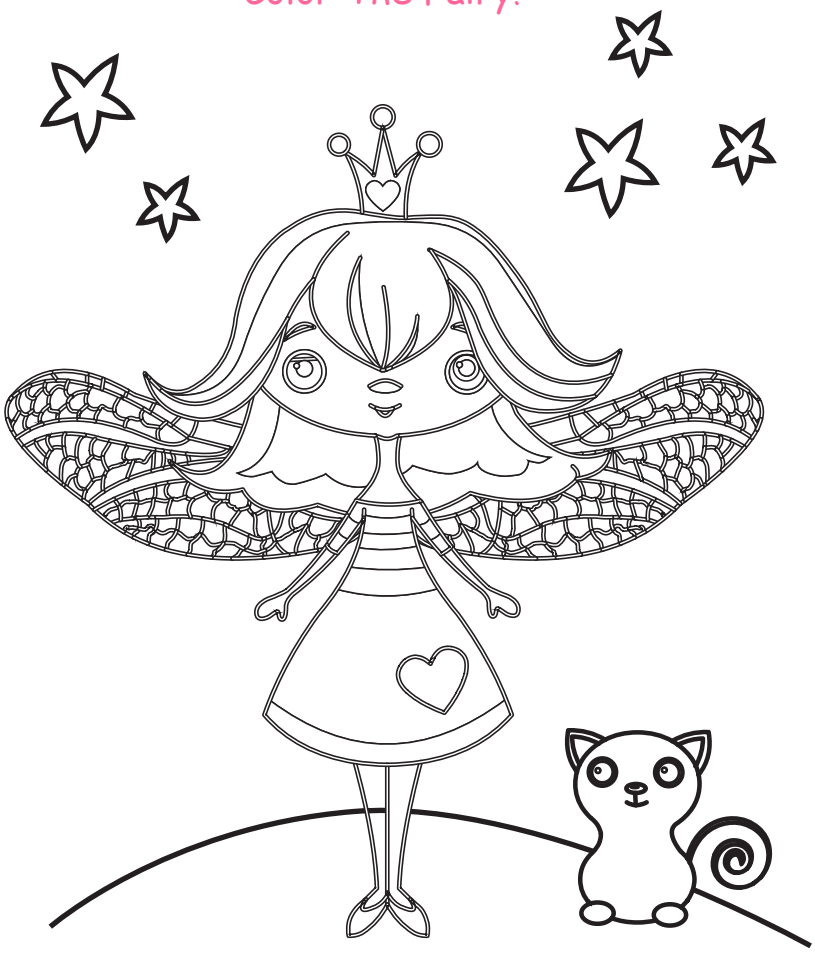

education.com Copyright © 2011-2012 by Education.com

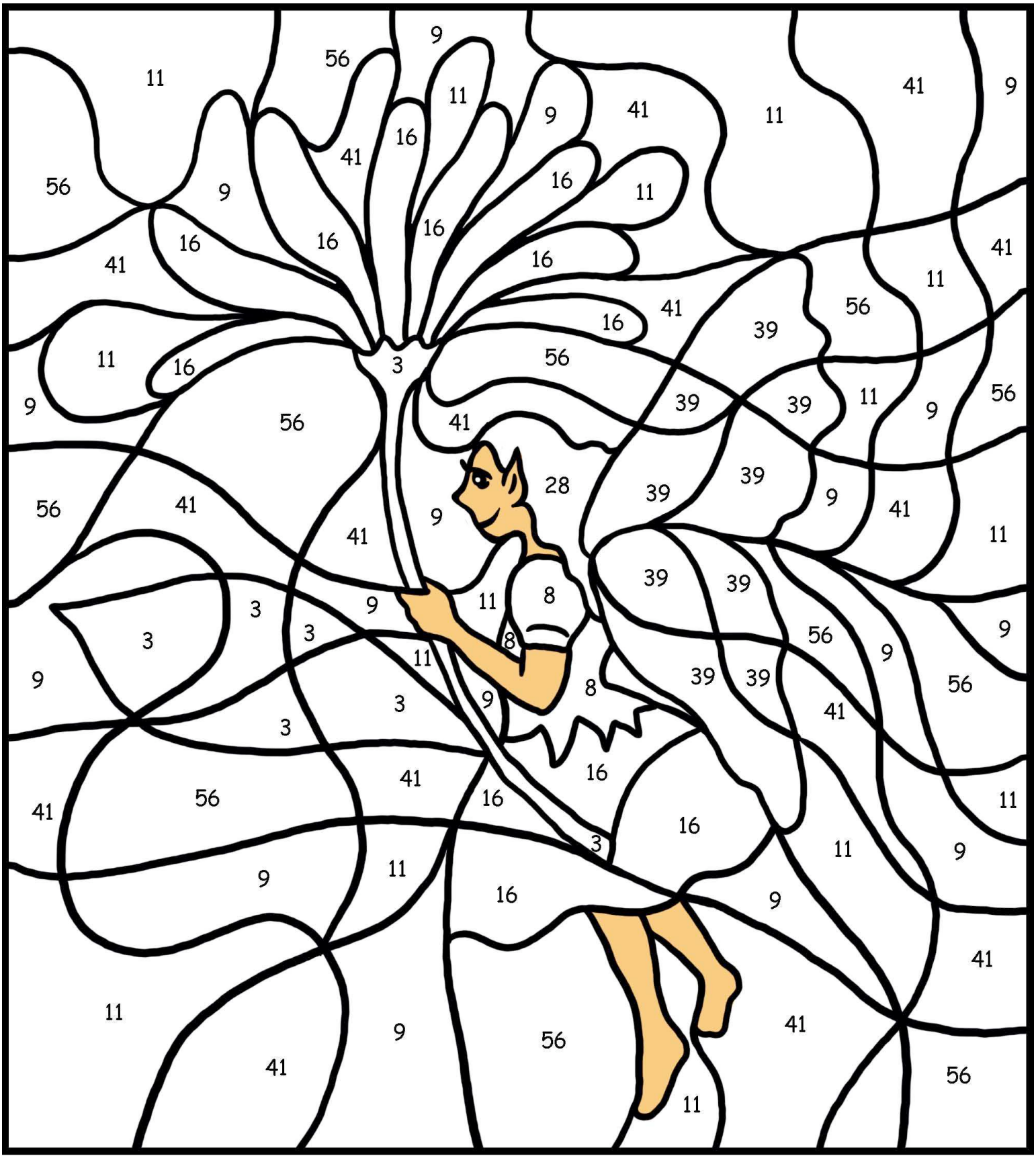

What is hiding in those numbers?

3 - Green, 8 - Pink, 16 - Red, 28 - Yellow, 39 - Light blue

education.com Copyright © 2011-2012 by Education.com

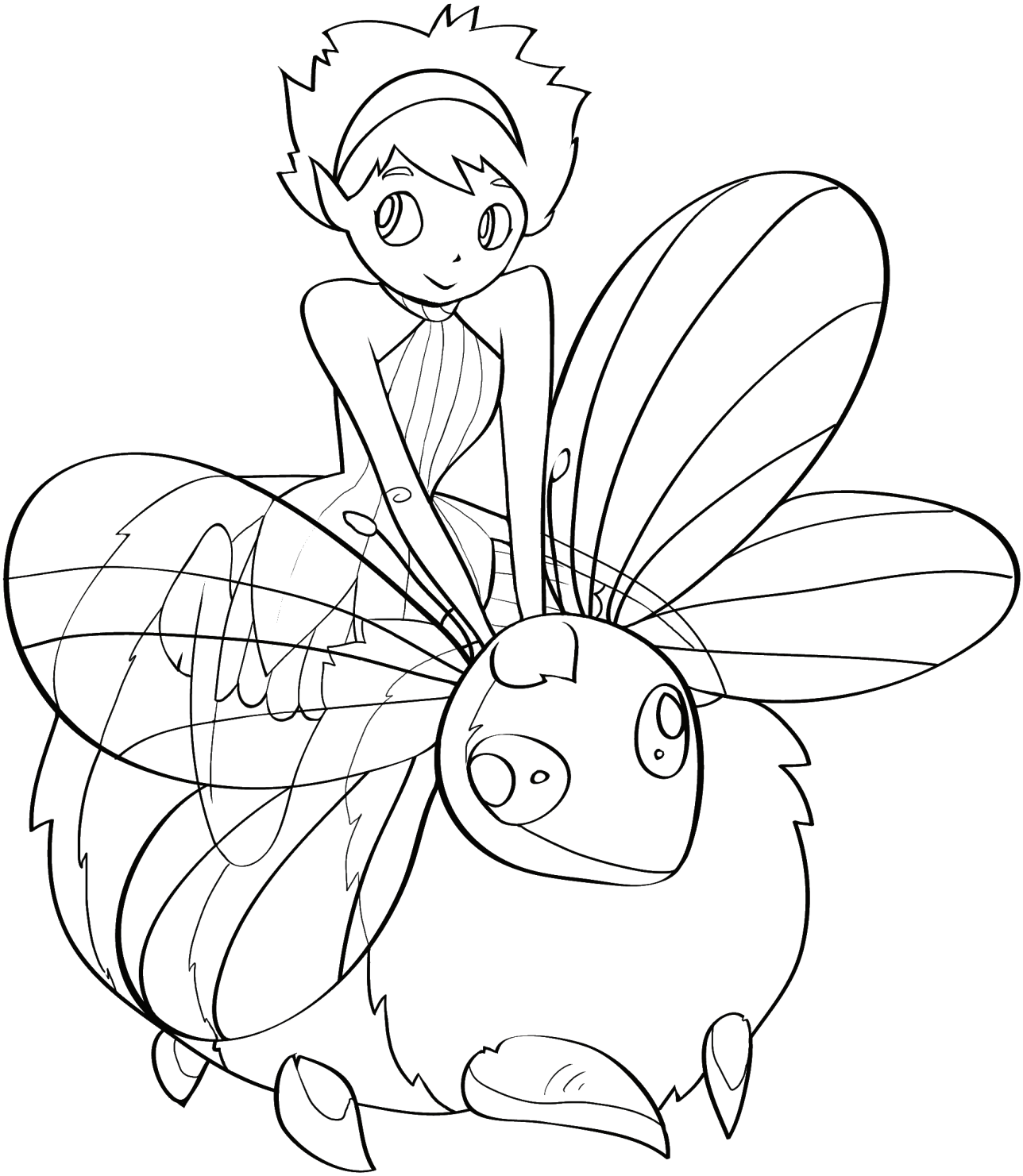

education.com Copyright © 2010-2011 by Education.com

More worksheets at www.education.com/worksheets

FINISH THE DRAWING:

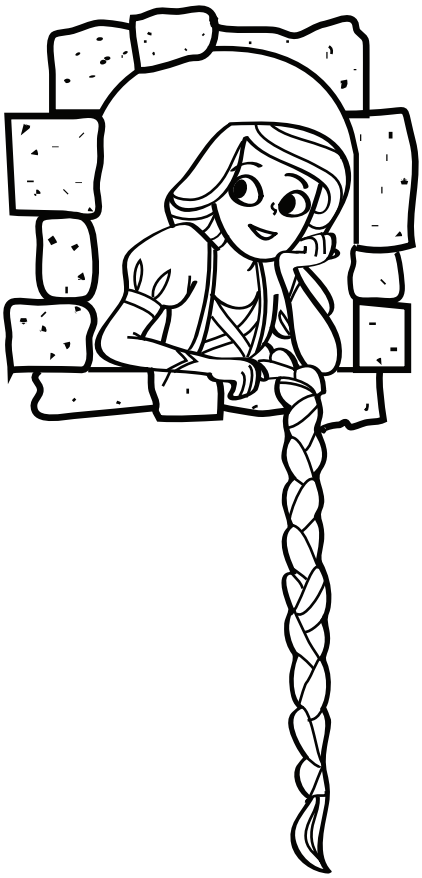

RAPUNZEL'S TOWER

Draw in the rest of Rapunzel's tower.

education.com Copyright © 2012-2013 by Education.com

RAPUNZEL'S RESCUE

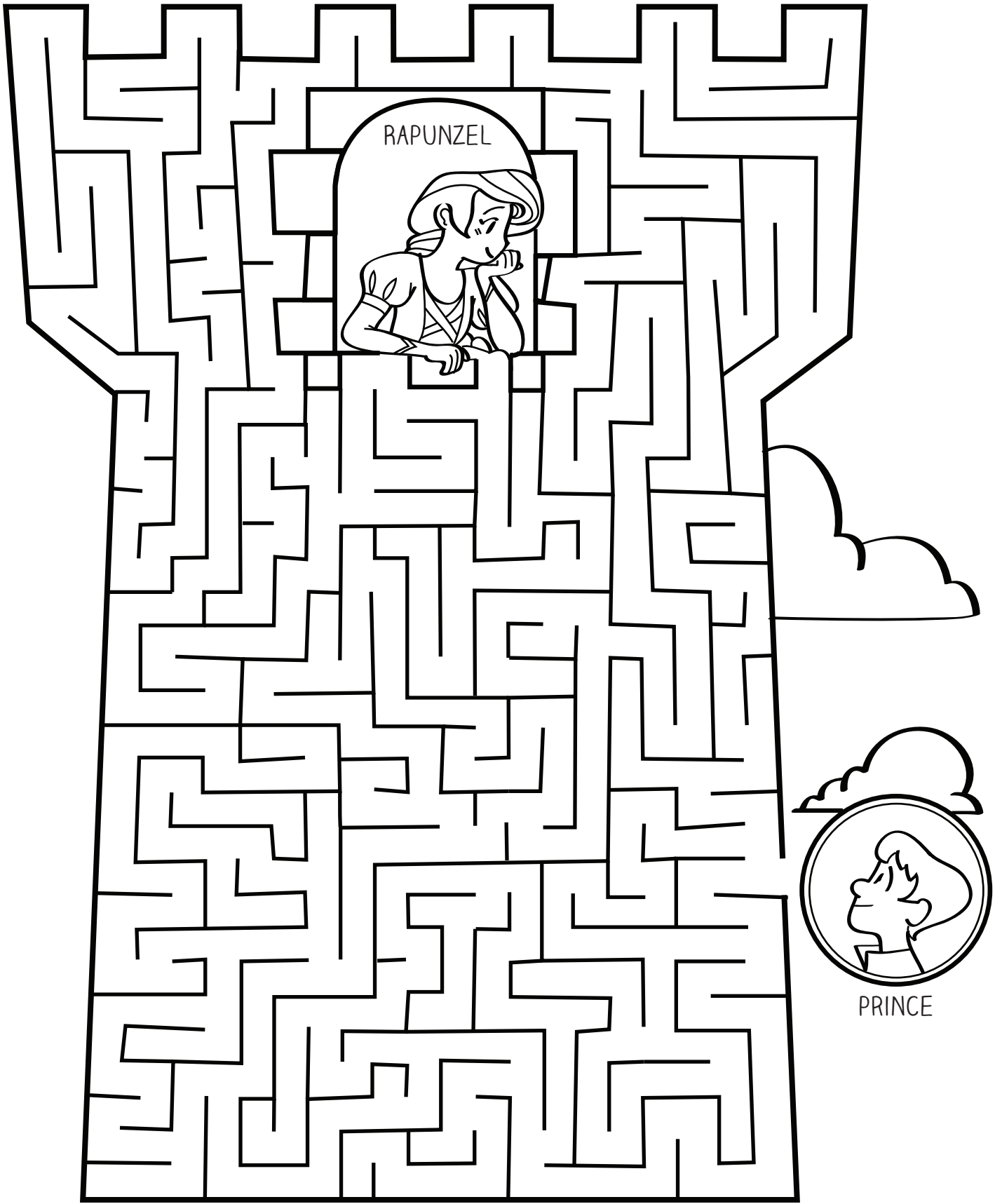

Help Rapunzel's prince through the tower maze to rescue Rapunzel.

education.com Copyright © 2012-2013 by Education.com

Castle Maze

Help the prince through the castle maze to save the princess inside. Good luck!

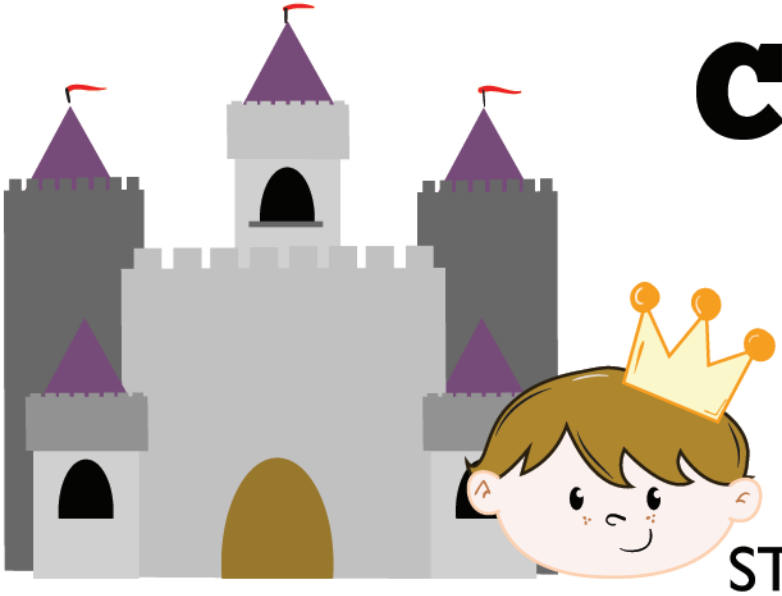

START

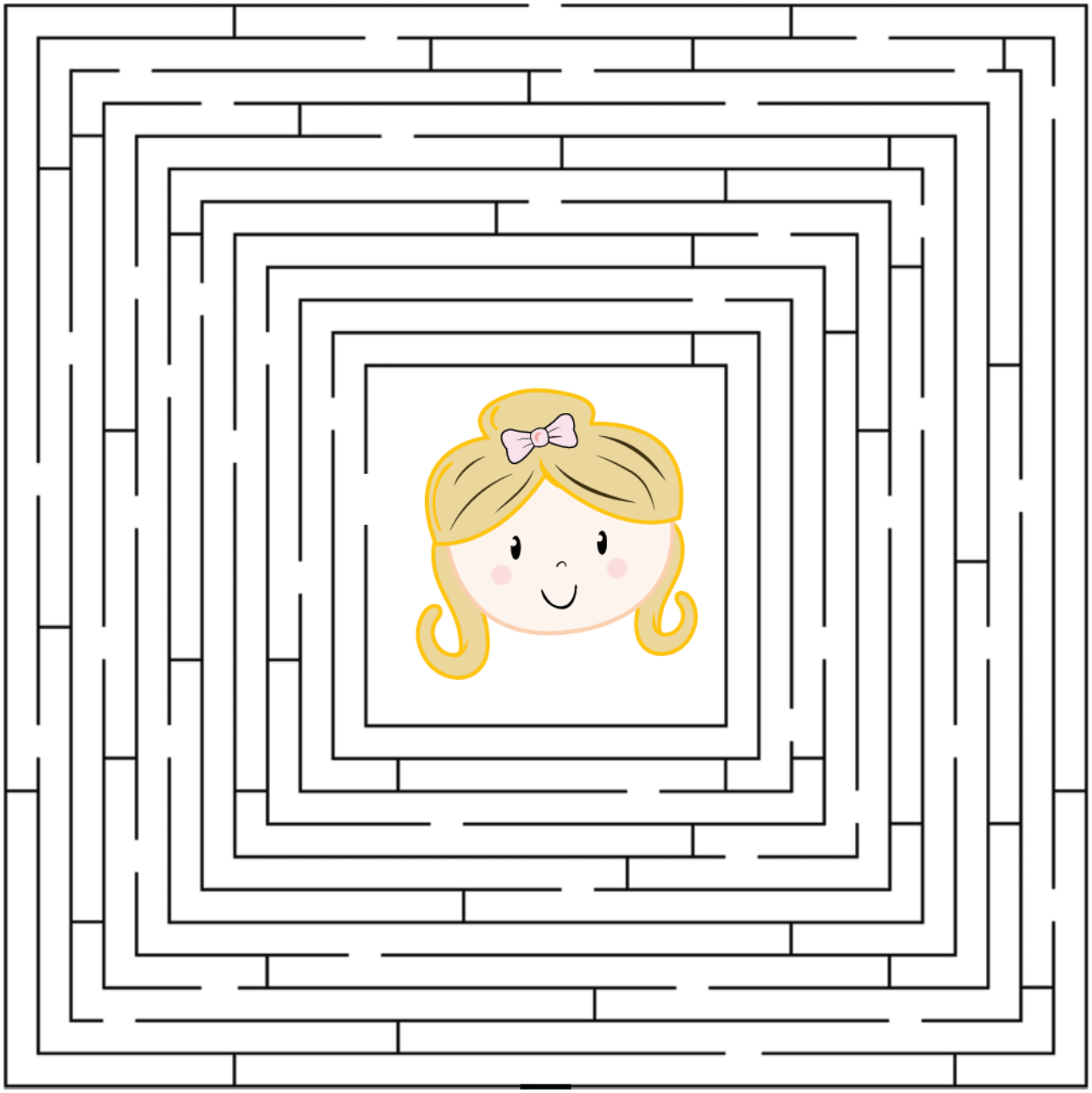

education.com
Copyright © 2012-2013 by Education.com

Creative Writing

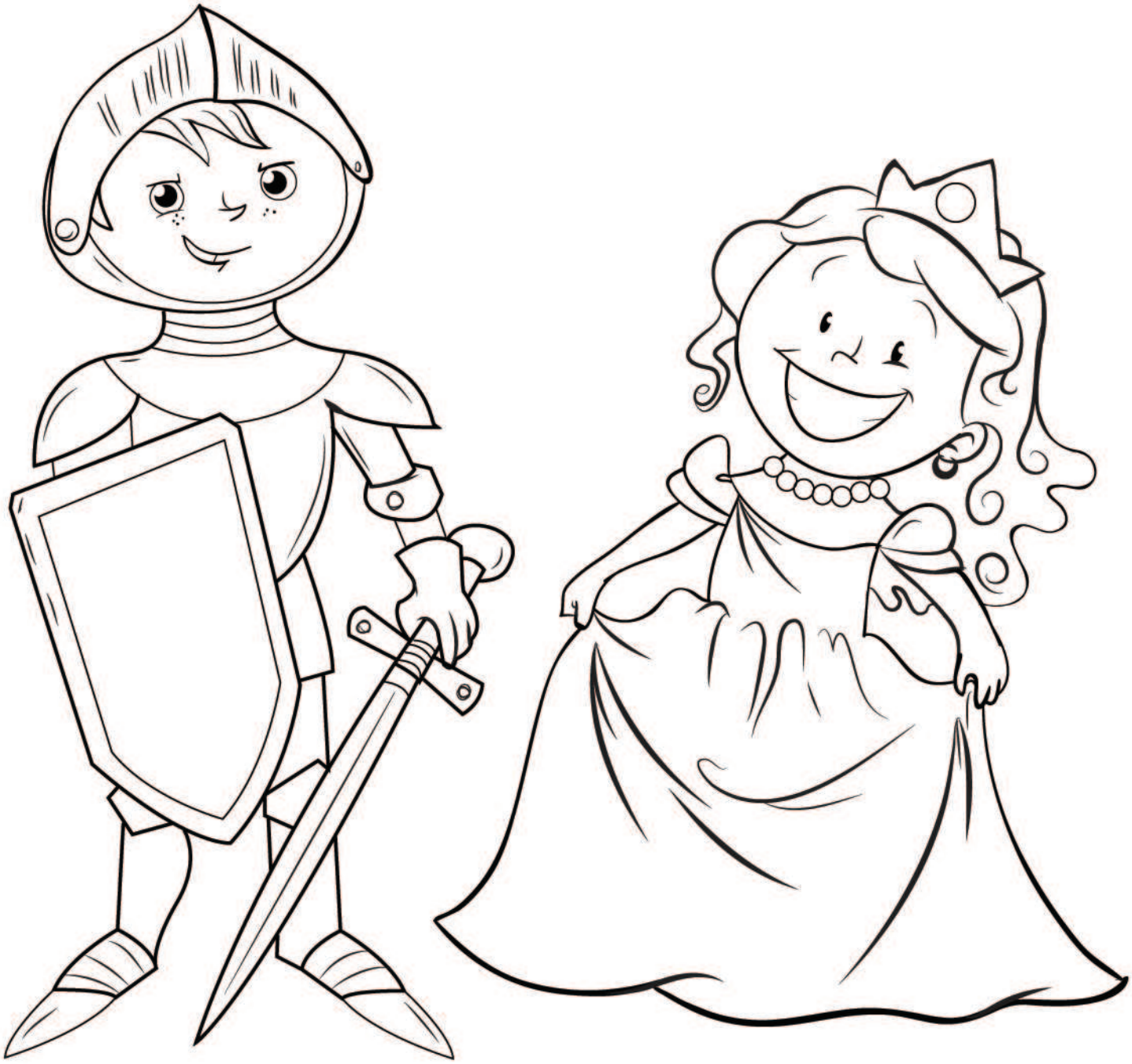

Create a story on the next page about these two characters. Give them names and a background. Your story can be about anything you'd like, but add elements like setting, a problem, and a solution to the problem or an ending. Have fun!

education.com Copyright © 2012-2013 by Education.com

Creative Writing

education.com
Copyright © 2012-2013 by Education.com

Floral Jewel Crown

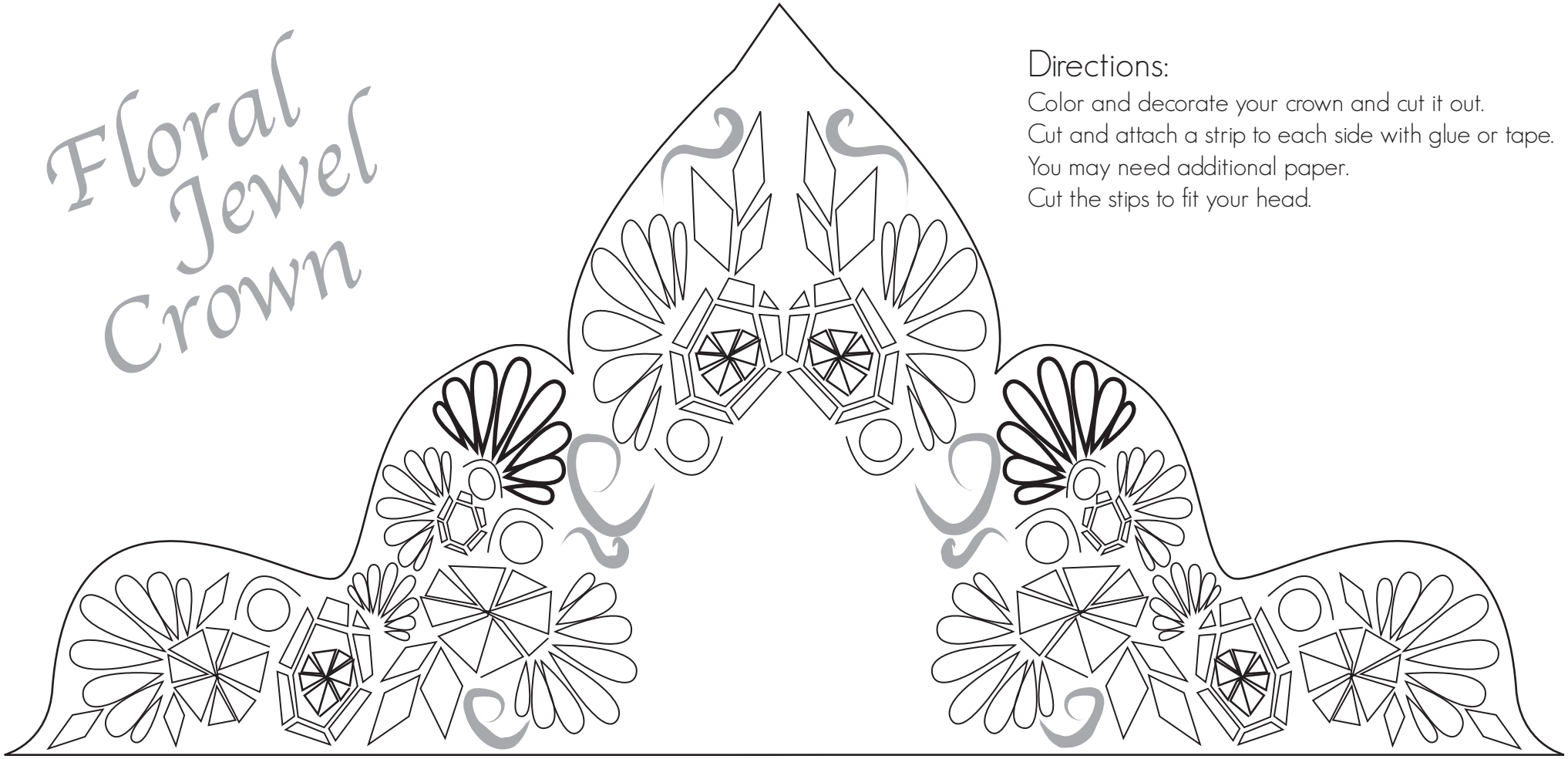

Directions:

Color and decorate your crown and cut it out.
Cut and attach a strip to each side with glue or tape.
You may need additional paper.
Cut the stips to fit your head.

glue
to back of
crown

glue
to back of
crown

education.com Copyright © 2012-2013 by Education.com

Great job!

_____

is an Education.com math superstar

education.com