Master

Multiplication

4th Grade

6 x 4 = ___

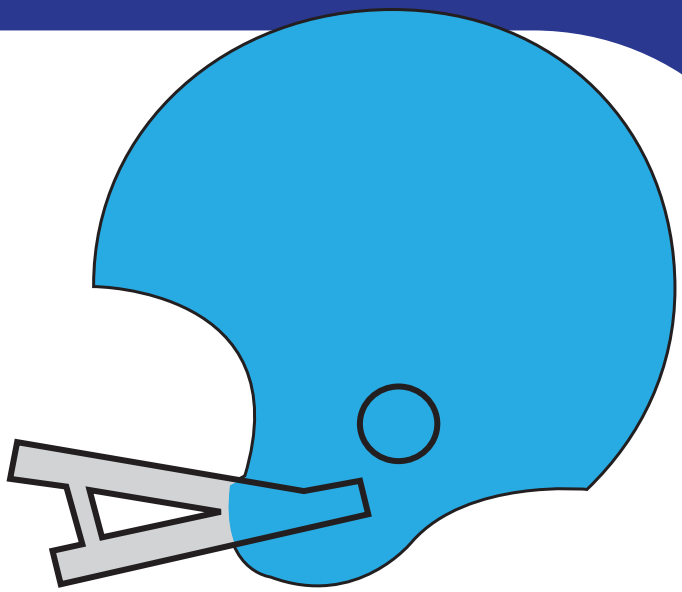

9 x 2 = ___

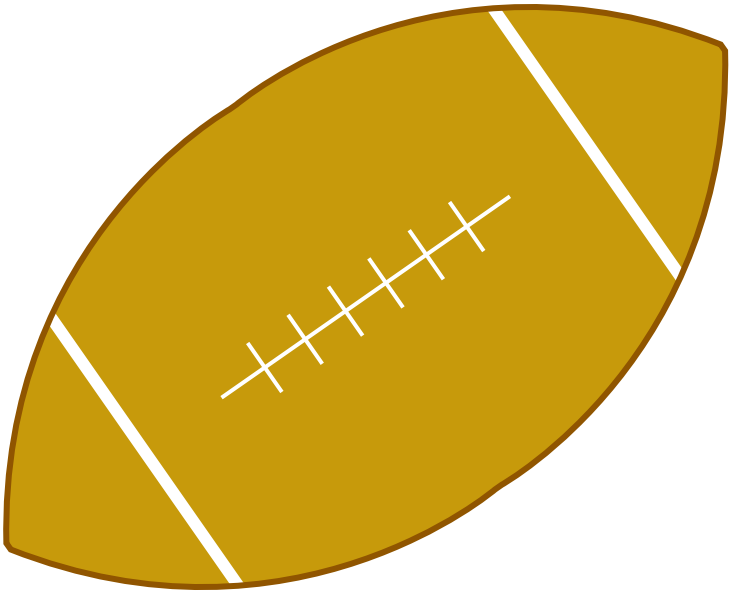

education.com

Table of Contents

Master Multiplication

Addition Facts *
Making Multiplication Sentences *
Football Multiplication #1 *
Football Multiplication #2 *
Football Multiplication #3 *
Football Multiplication #4 *
Football Multiplication #5 *
Find the Multiplication Facts *
Umbrella Math *
Apple Tree Math *
Mammoth Multiplication Problems *
Double Digit Multiplication *
Greater Than or Less Than? #1 *
Greater Than or Less Than? #2 *
Classroom Math: Multiplication Word Problems *
Merchandise Multiplication *
Wild Word Problems: Multiplication *
Family Vacation Multiplication *
Finding Factors *
Multiply Three Numbers *
Math-Go-Round

Certificate of Completion
Answer Sheets

* *Has an Answer Sheet*

Want more workbooks? Join Education.com Plus to save time and money.
http://www.education.com/education-plus/

Copyright © 2012 Education.com. All Rights Reserved

Math
Addition & Multiplication

Addition Facts

Multiplication problems can also be expressed with addition. Write the addition facts that go with each multiplication sentence. The first one is done for you.

3 x 7 = 3 + 3 + 3 + 3 + 3 + 3 + 3

5 x 4 = _____

6 x 2 = _____

10 x 5 = _____

7 x 7 = _____

9 x 4 = _____

Look at the pictures below.

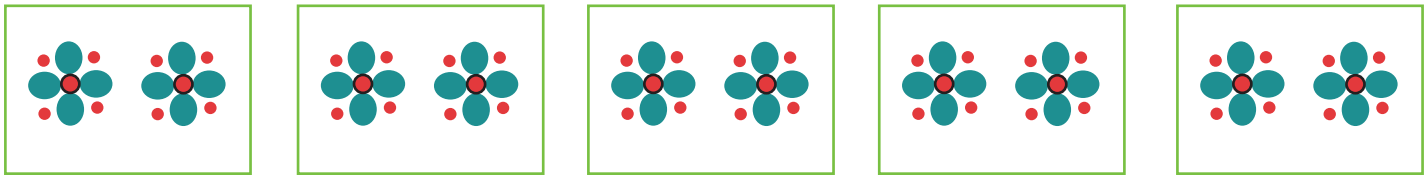

Write the addition fact: _____

Write the multiplication sentence: _____

education.com Copyright © 2010-2011 by Education.com

Math
Multiplication

Making Multiplication Sentences

Look at each picture below. Write both the addition and multiplication facts that illustrate each picture. The first one is done for you.

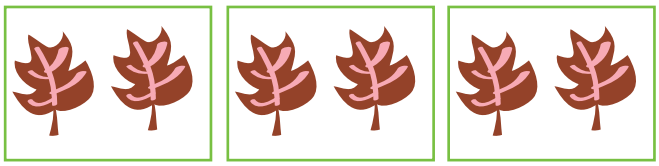

2 + 2 + 2

2 x 3 = 6

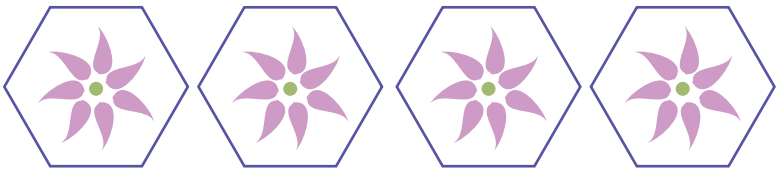

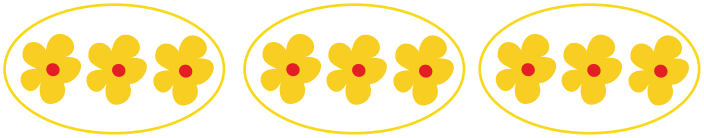

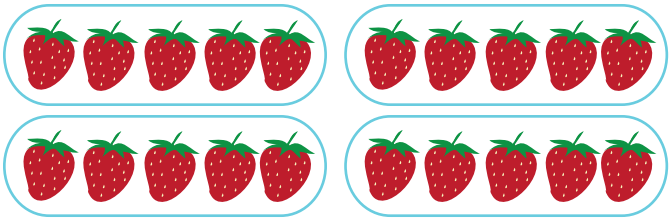

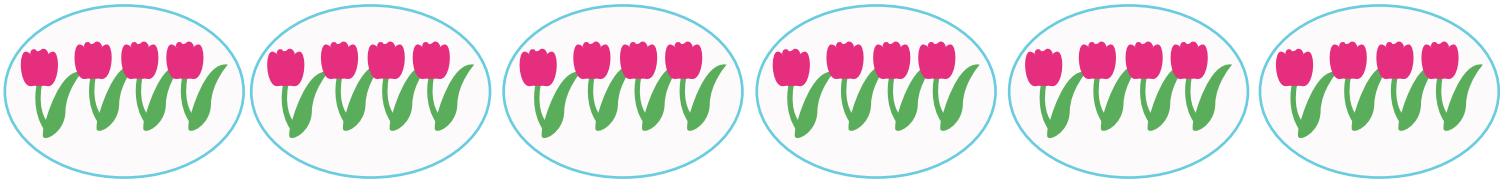

education.com Copyright © 2010-2011 by Education.com

FOOTBALL MULTIPLICATION #1

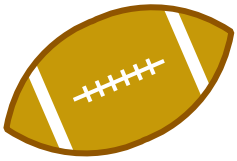

Kick off! Time to take the field and score a touchdown for the home team. Solve the following multiplication problems and you'll be an All-Pro!

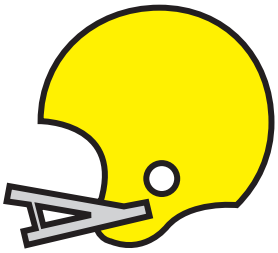

3 x 8 = ___	6 x 4 = ___	3 x 7 = ___	9 x 2 = ___
4 x 3 = ___	5 x 5 = ___	7 x 2 = ___	4 x 4 = ___
5 x 1 = ___	3 x 3 = ___	2 x 4 = ___	5 x 2 = ___

Copyright 2011-2012 Education.com

Created by : education.com
www.education.com/worksheets

FOOTBALL MULTIPLICATION #2

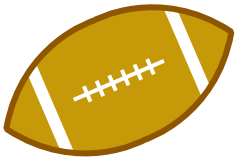

Kick off! Time to take the field and score a touchdown for the home team. Solve the following multiplication problems and you'll be an All-Pro!

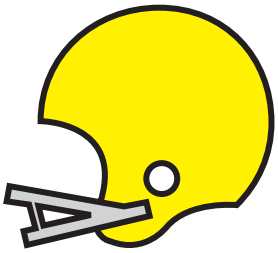

6 x 4 = ___	7 x 2 = ___	3 x 5 = ___	8 x 1 = ___
3 x 3 = ___	2 x 8 = ___	7 x 3 = ___	4 x 2 = ___
8 x 3 = ___	4 x 5 = ___	6 x 2 = ___	9 x 1 = ___

Copyright 2011-2012 Education.com

Created by : education.com
www.education.com/worksheets

FOOTBALL MULTIPLICATION #3

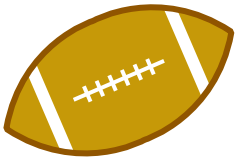

Kick off! Time to take the field and score a touchdown for the home team. Solve the following multiplication problems and you'll be an All-Pro!

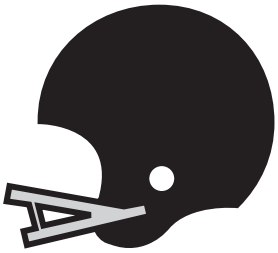

2 x 9 = ___	3 x 3 = ___	5 x 0 = ___	8 x 3 = ___
5 x 2 = ___	7 x 3 = ___	2 x 2 = ___	7 x 1 = ___
4 x 3 = ___	8 x 2 = ___	5 x 5 = ___	6 x 3 = ___

Copyright 2011-2012 Education.com

Created by : education.com
www.education.com/worksheets

FOOTBALL MULTIPLICATION #4

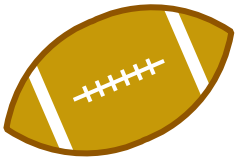

Kick off! Time to take the field and score a touchdown for the home team. Solve the following multiplication problems and you'll be an All-Pro!

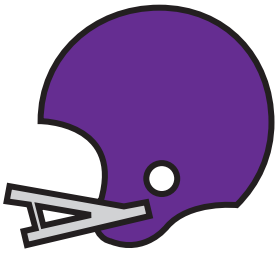

5 x 2 = ___	6 x 3 = ___	2 x 2 = ___	8 x 2 = ___
4 x 5 = ___	2 x 7 = ___	1 x 8 = ___	3 x 4 = ___
6 x 4 = ___	8 x 2 = ___	3 x 5 = ___	6 x 2 = ___

Copyright 2011-2012 Education.com

Created by : education.com
www.education.com/worksheets

FOOTBALL MULTIPLICATION #5

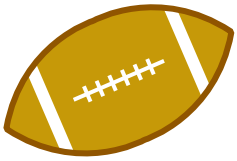

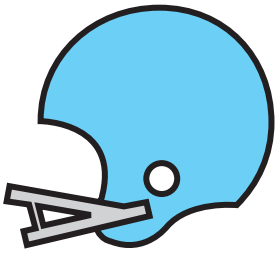

Kick off! Time to take the field and score a touchdown for the home team. Solve the following multiplication problems and you'll be an All-Pro!

5 x 2 = ___	8 x 3 = ___	9 x 2 = ___	0 x 7 = ___
4 x 6 = ___	3 x 3 = ___	6 x 3 = ___	2 x 4 = ___
7 x 3 = ___	6 x 2 = ___	1 x 9 = ___	5 x 5 = ___

Copyright 2011-2012 Education.com

Created by : education.com
www.education.com/worksheets

3rd Grade

Math

Calculation

Find The Multiplication Facts

Multiplication is the reverse of division.

Example: If the division sentence is 12 ÷ 6 = 2,
Then the related multiplication facts are 6 x 2 = 12 and 2 x 6 = 12.

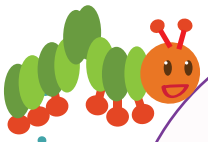

Look at these division sentences, and write down the two related multiplication facts.

10 ÷ 5 = 2

35 ÷ 7 = 5

96 ÷ 8 = 12

120 ÷ 12 = 10

44 ÷ 11 = 4

76 ÷ 2 = 38

81 ÷ 9 = 9

999 ÷ 3 = 333

75 ÷ 25 = 3

education.com Copyright © 2010-2011 by Education.com

Umbrella Math

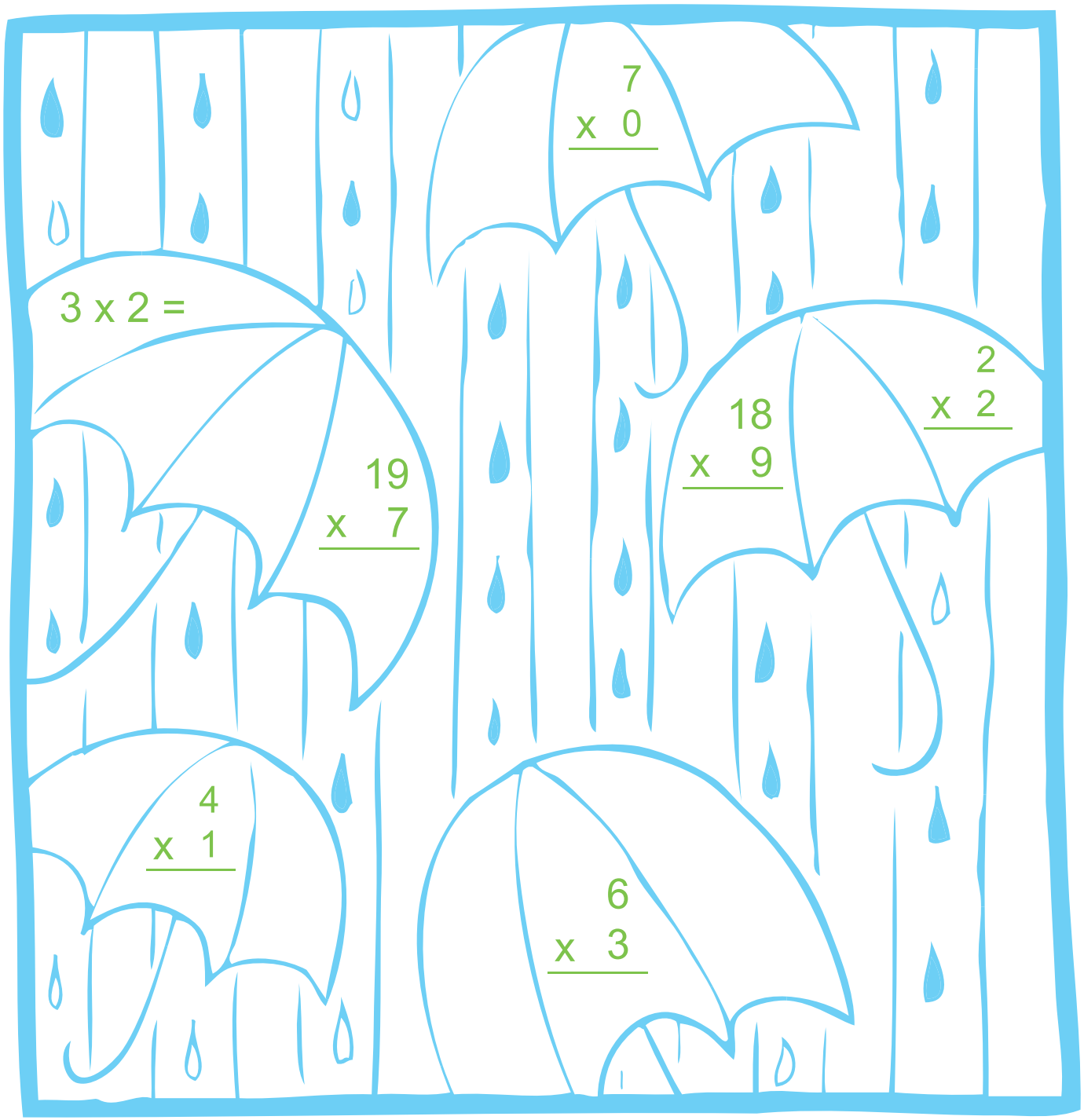

Note: More worksheets at www.education.com/worksheets

Instructions:

Complete each math problem and color the page!

education.com

Copyright @ 2011-2012 by Education.com

Apple Tree Math

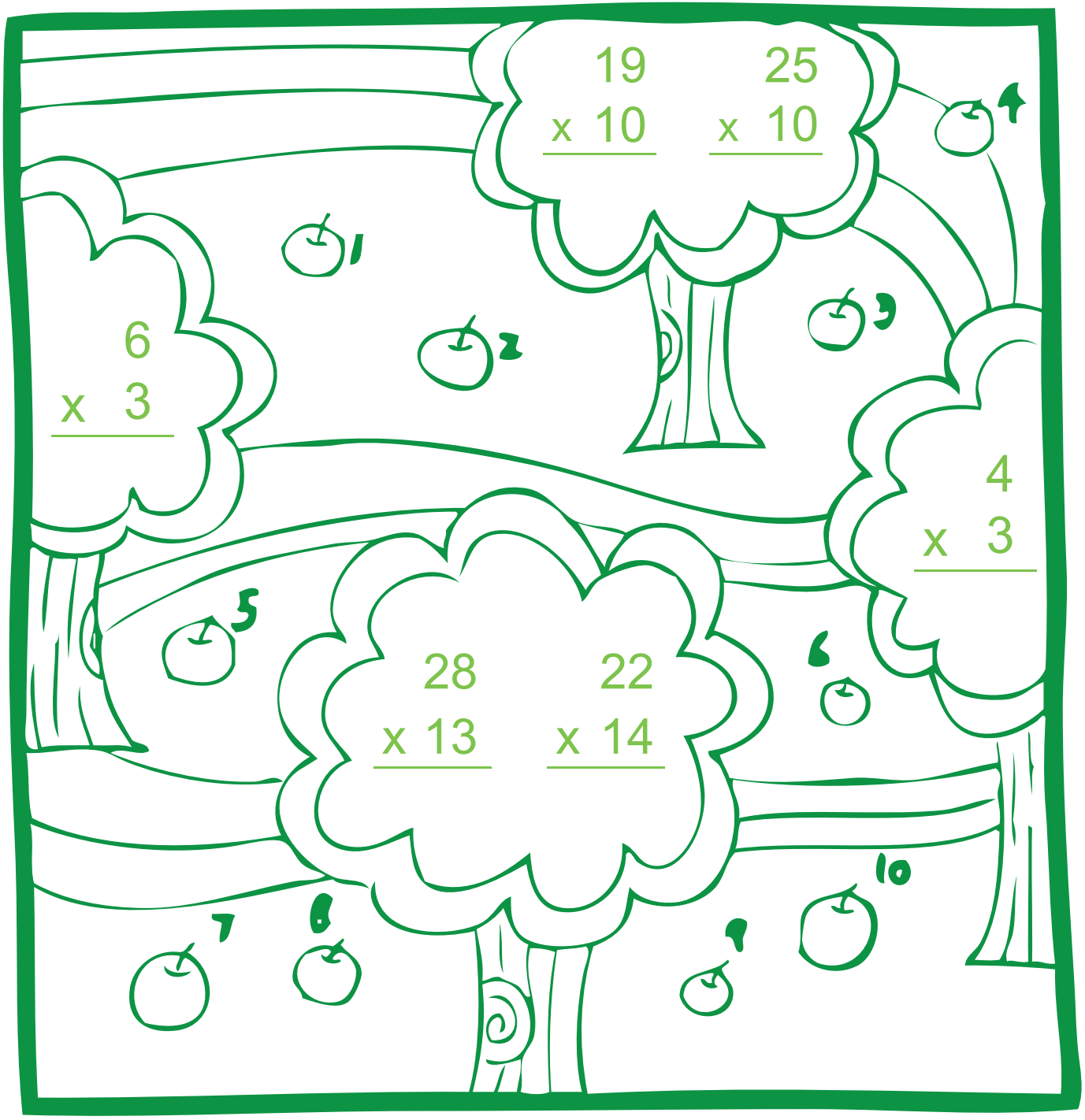

Note: More worksheets at www.education.com/worksheets

Instructions:

Complete each math problem and color the page!

education.com

Copyright @ 2011-2012 by Education.com

Mammoth Multiplication Problems

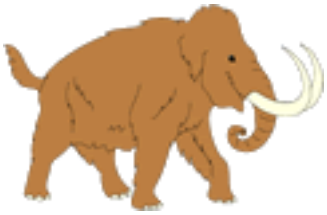

There is no monkeying around with these multiplication problems!

72 x 3	43 x 6	28 x 2	32 x 8
55 x 4	19 x 9	63 x 7	78 x 5
49 x 6	82 x 3	57 x 8	15 x 4
36 x 7	67 x 2	22 x 9	89 x 5

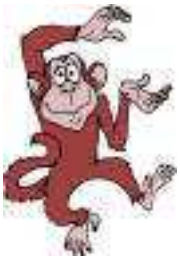
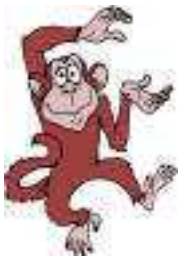
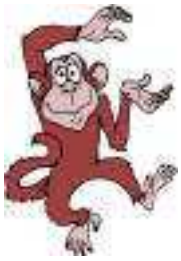
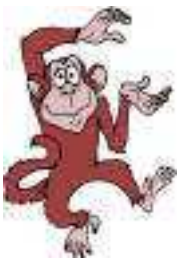
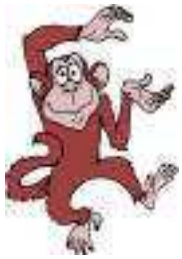

Created by : education.com
Copyright 2011-2012 Education.com
www.education.com/worksheet

Double Digit Multiplication

34 x 45 _____	78 x 42 _____	94 x 12 _____	14 x 33 _____
56 x 77 _____	84 x 24 _____	16 x 51 _____	65 x 11 _____
76 x 20 _____	30 x 62 _____	22 x 99 _____	89 x 47 _____

Created by : education.com
www.education.com/worksheet
Copyright 2011-2012 Education.com

GREATER THAN OR LESS THAN?

> " GREATER THAN" < " LESS THAN" = "EQUAL"

Directions: Solve the equations then write down the symbol that best compares each answer. Then write the answer in word form.

Example:

Ex. (232x32) > (22x150)

7424 3300

Seven thousand, four hundred and twenty-four is greater than three thousand, three hundred.

1. 89 x 63 ☐ 134 x 24

_____

_____

_____

2. 346 x 3 ☐ 45 x 23

_____

_____

_____

3. 142 x 10 ☐ 71 x 20

_____

_____

_____

4. 232 x 85 ☐ 560 x 42

_____

_____

_____

5. 843 x 27 ☐ 235 x 94

_____

_____

_____

education.com Copyright © 2011-2012 by Education.com

GREATER THAN OR LESS THAN?

> " GREATER THAN" < " LESS THAN" = "EQUAL"

Directions: Solve the equations then write down the symbol that best compares each answer. Then write the answer in word form.

Example:

Ex. (232x32) > (22x150)

7424 3300

Seven thousand, four hundred and twenty-four is greater than three thousand, three hundred.

1. 539 x 223 ☐ 133 x 624

2. 439 x173 ☐ 244 x 324

3. 453 x513 ☐ 1223 x 154

4. 745 x 16 ☐ 394 x 85

education.com Copyright © 2011-2012 by Education.com

Classroom Math: Multiplication Word Problems

4th Grade

Math isn't just for math class. It is used to solve problems in every subject. Help Mr. Hammond's class figure out their problems using math. Show your work

Henry wants to see how many different colored crayons are in the crayon box. If there here are 4 rows of 19 crayons, how many different colors are there?

_____

Mikey is typing in the computer lab and typing at 23 words per minute. If he types for 11 minutes, how many words does he type?

_____

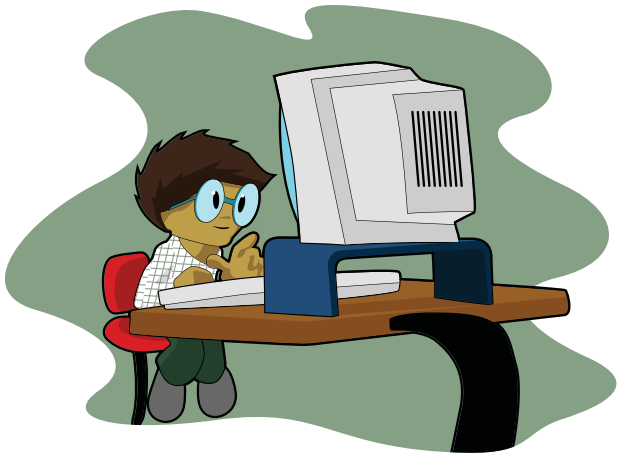

All of the students have a vocabulary assignment every week with 13 new words. If the school year is 40 weeks long, how many new words will they learn?

_____

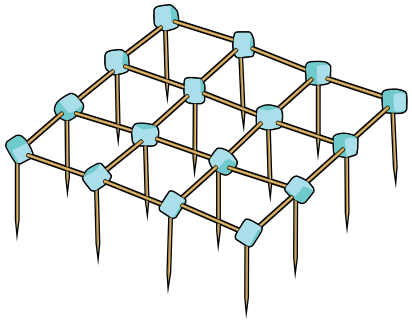

Jeremy is building a toothpick skyscraper. Look at the picture below of the first floor. How many tooth picks will it take to build 12 stories? How many marshmallows will it take to build 12 stories?

_____

It's the day before Valentine's Day and Shelley needs to get Valentine cards for all of her classmates. The desks are arranged in a rectangle 7 rows wide and 5 rows long. If there are 3 desks that are empty, how many students are in the class?

_____

Copyright 2008-2009 Education.com

Merchandise Multiplication

4th Grade

Use multiplication to solve the following problems. Show your work.

The Nguyen family gets movies from MovieMail home video delivery service. They get 3 movies at the beginning of the week and return them at the end of each week. If they continue this pattern, how many movies will they see in one year? (1 year = 52 weeks)

_____

Look at the diagram of a portion of the local grocery store's parking lot. If there are 15 rows of parking spaces in the lot like this one, how many cars can the parking lot fit in total?

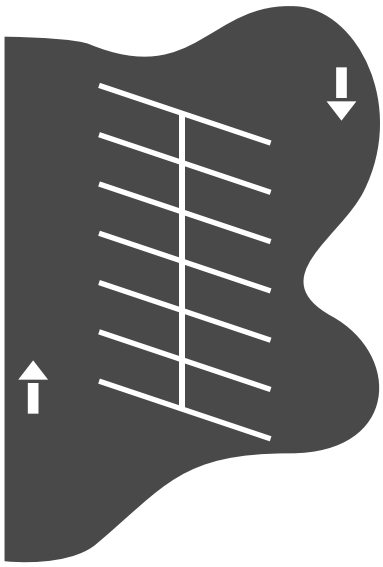

_____

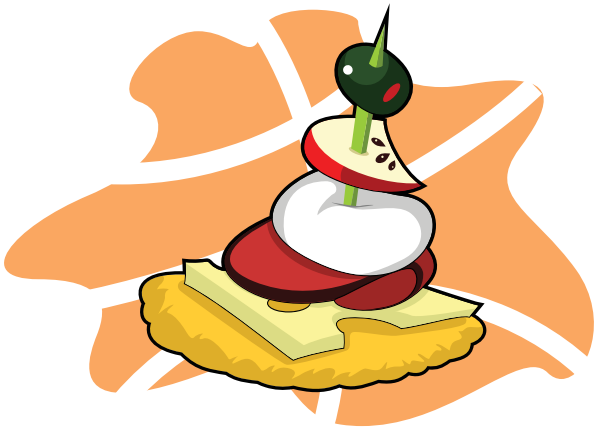

Mr. Hayes is having friends over to watch basketball and needs to buy snacks. He buys 5 boxes of crackers. In each box there are 3 sleeves of 24 crackers. How many crackers did he buy all together? This is a two step problem. Try multiplying the numbers in different orders. Do you get the same answer?

_____

Mr. Chang is comparing television screen sizes. Screen #1 is 18 by 23 inches and screen #2 is 19 by 22 inches. Which television has the larger screen?

_____

Copyright 2008-2009 Education.com

Wild Word Problems: Multiplication

4th Grade

Math in the animal kingdom! Use multiplication to solve the following problems. Add or subtract when necessary. Show your work.

Mario walks his dog every day. The walk path makes a giant loop that is 279 feet long. If Mario and his dog make 3 laps around the loop, how far do they walk?

_____

Racquel buys a small aquarium for her fish collection. The fish tank is 27 inches wide, 13 inches tall, and 13 inches deep. What is the maximum volume of water can the aquarium hold? This is problem requires two multiplication steps, does the order of operations matter?
Remember,
Volume = Length x Width x Height.

_____

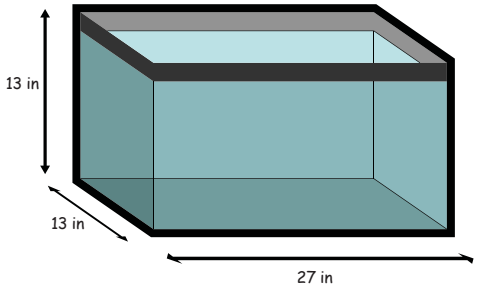

Josefina's cat, Whiskers, climbed into a tree and was too scared to come down. Her dad climbed up a ladder to bring down Whiskers. If Josefina's dad had to climb up 15 ladder steps and the steps are 32 centimeters apart, how high up did Whiskers go?

_____

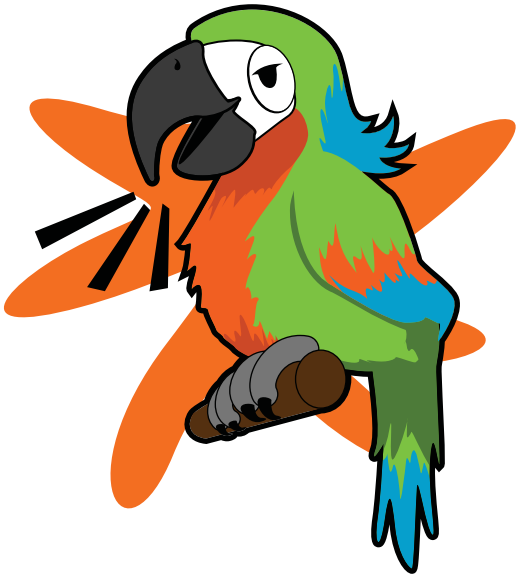

Julie is teaching her parrot, Romeo, how to say new words. If she teaches him 11 words each month. How many words will Romeo learn in a year?

_____

Copyright 2008-2009 Education.com

Family Vacation Multiplication

The Smiths are going on a family vacation. Use multiplication, addition, and subtraction to solve the following problems. Perform other operations as needed to help find the answers. Show your work.

Driving to the airport, the Smiths needed to fill up on gasoline. Gasoline costs 3 dollars for one gallon. If their tank holds 16 gallons, and they already have 3 gallons filled, how much money will it cost to fill the car's tank completely?

_____

The Smiths want to visit a museum and must pay to park. They are going to be gone for 4 hours. The price of parking is as follows:

1 Quarter = 15 minutes
1 Dime = 5 minutes
1 Nickel = 2 minutes

The Smiths have 8 quarters, 12 dimes and 14 nickels. Do they have enough to park for 4 hours? (Remember: 60 minutes = 1 hour)

_____

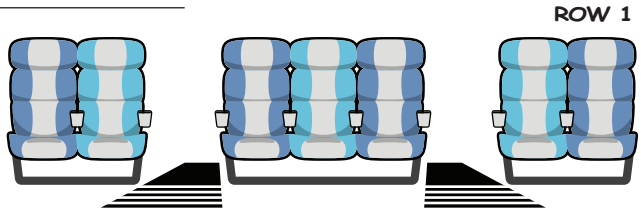

The Smiths board the airplane to head back home. The flight attendant wants to count how many passengers are on board. Every row consists of 2, 3, and 2 seats each (see picture below). If there are 51 horizontal rows, and 13 seats are empty, how many passengers are on board?

_____

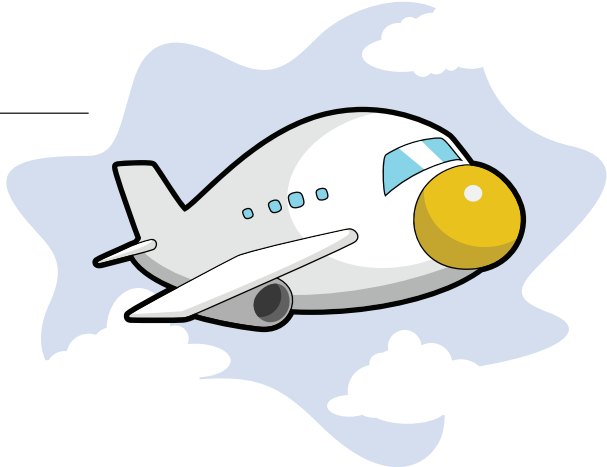

In total, the Smiths were flying in an airplane for 14 hours. If the airplane cruises at approximately 512 miles per hour, about how many miles did they travel all together?

_____

education.com Copyright © 2009-2010 by Education.com

Math
Algebra

Finding Factors

Factors are numbers that you multiply together to get another number.
For example, 2 multiplied by 4 equals 8. So 2 and 4 are the factors of 8.

Find the factors of the numbers below. See the example.

10 = 2 x 5

18 = _____

24 = _____

30 = _____

32 = _____

39 = _____

Find the missing factors.

15 = 3 x ☐

21 = 3 x ☐

45 = 9 x ☐

42 = 7 x ☐

---

36 = 2 x 2 x 3 x ☐

60 = 2 x 3 x 2 x ☐

75 = 5 x 3 x ☐

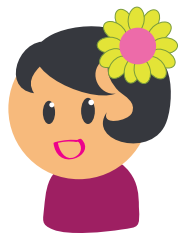

* When the factor is a prime number, it is called a prime factor.

education.com Copyright © 2010-2011 by Education.com

Math
Multiplication

Multiply Three Numbers

Here's a trick! First, multiply the first number by the second one. Then multiply the product of the first two numbers by the third number. Find the product of these multiplication sentences. The first one is done for you.

3 x 6 x 2
18 x 2
36

5 x 4 x 3
____ x 3

2 x 4 x 6
____ x 6

3 x 5 x 3
____ x 3

4 x 3 x 2 x 2
____ x 2 x 2
____ x 2

6 x 5 x 4 x 3
____ x 4 x 3
____ x 3

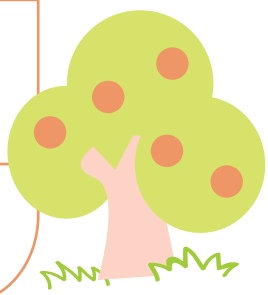

education.com Copyright © 2010-2011 by Education.com

Math-Go-Round

Multiplication | Difficulty: ★★★★

Find a friend and practice your multiplication skills. Find two coins or game pieces and place them on the square labeled **START**. Choose one of the problems to solve and move your game piece clockwise around the board to that problem's answer.

Keep track of the number of corners you go around on each move. For each one, give yourself a point. The player with the most points at the end is the winner.

Keep score with the table below.

	Player 1	Player 2
Round 1		
Round 2		
Round 3		
Round 4		
Round 5		
Round 6		
Round 7		
Round 8		
Total	____	____

START +1 Point

	7,957	3,861	4,462	6,384	
1,694	143 x 27	152 x 42	141 x 33	137 x 63	1,610
2,916	172 x 51	194 x 23	115 x 14	104 x 85	3,021
4,653	154 x 11	170 x 58	139 x 24	158 x 59	8,840
9,860	129 x 11	109 x 73	108 x 27	159 x 19	8,772
	3,336	8,631	9,332	1,419	

+1 Point

+1 Point

+1 Point

Copyright 2010-2011 Education.com

Great job!

_____

is an Education.com math superstar

education.com

Answer Sheets

Master Multiplication

Addition Facts
Making Multiplication Sentences
Football Multiplication #1
Football Multiplication #2
Football Multiplication #3
Football Multiplication #4
Football Multiplication #5
Find the Multiplication Facts
Umbrella Math
Apple Tree Math
Mammoth Multiplication Problems
Double Digit Multiplication
Greater Than or Less Than? #1
Greater Than or Less Than? #2
Classroom Math: Multiplication Word Problems
Merchandise Multiplication
Wild Word Problems: Multiplication
Family Vacation Multiplication
Finding Factors
Multiply Three Numbers

Want more workbooks? Join Education.com Plus to save time and money.
http://www.education.com/education-plus/

Copyright © 2012 Education.com. All Rights Reserved

Answer Sheet

ANSWER SHEET

Math
Addition & Multiplication

Addition Facts

Multiplication problems can also be expressed with addition. Write the addition facts that go with each multiplication sentence. The first one is done for you.

3 x 7 = 3 + 3 + 3 + 3 + 3 + 3 + 3

5 x 4 = 5 + 5 + 5 + 5

6 x 2 = 6 + 6

10 x 5 = 10 + 10 + 10 + 10 + 10

7 x 7 = 7 + 7 + 7+ 7 + 7 + 7+ 7

9 x 4 = 9 + 9 + 9+ 9

Look at the pictures below.

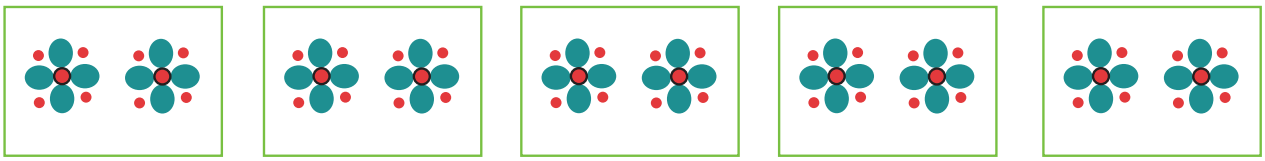

Write the addition fact: 2 + 2 + 2 + 2 + 2

Write the multiplication sentence: 2 x 5

education.com Copyright © 2010-2011 by Education.com

Answer Sheet

ANSWER SHEET

Math
Multiplication

Making Multiplication Sentences

Look at each picture below. Write both the addition and multiplication facts that illustrate each picture. The first one is done for you.

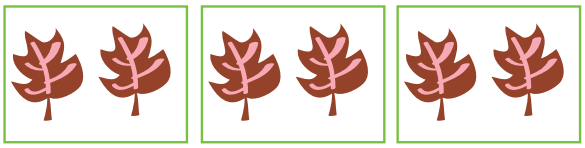

2 + 2 + 2

2 x 3 = 6

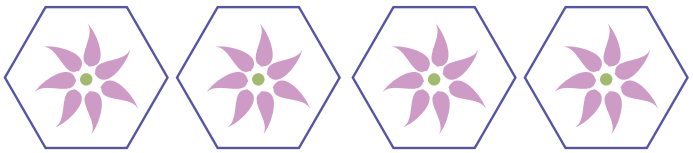

1 + 1 +1 +1

1 x 4 = 4

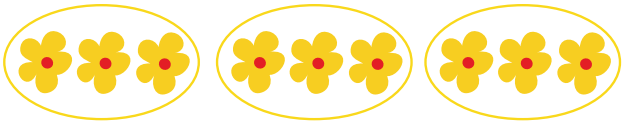

3 + 3 +3

3 x 3 = 9

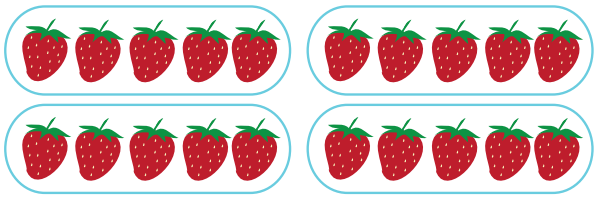

5 + 5 + 5 + 5

5 x 4 = 20

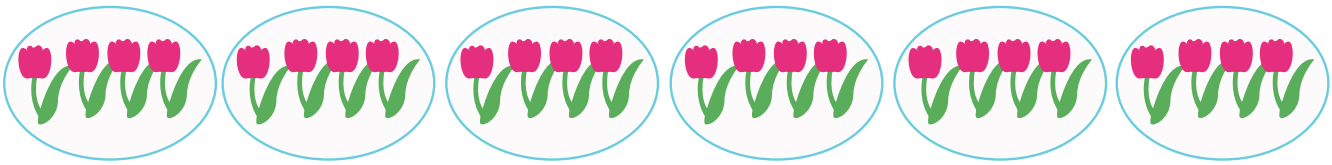

4 + 4 + 4 + 4 + 4 + 4

4 x 6 = 24

education.com Copyright © 2010-2011 by Education.com

Answer Sheet

ANSWER SHEET

FOOTBALL MULTIPLICATION #1

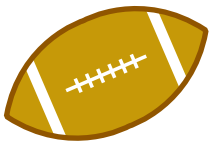

Kick off! Time to take the field and score a touchdown for the home team. Solve the following multiplication problems and you'll be an All-Pro!

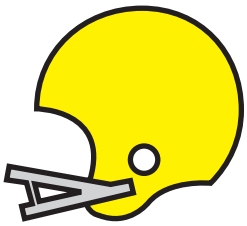

3 x 8 = 24	6 x 4 = 24	3 x 7 = 21	9 x 2 = 18
4 x 3 = 12	5 x 5 = 25	7 x 2 = 14	4 x 4 = 16
5 x 1 = 5	3 x 3 = 9	2 x 4 = 8	5 x 2 = 10

Copyright 2011-2012 Education.com

Created by : education.com
www.education.com/worksheets

Answer Sheet

ANSWER SHEET

FOOTBALL MULTIPLICATION #2

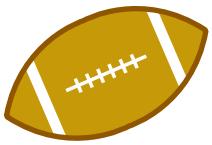

Kick off! Time to take the field and score a touchdown for the home team. Solve the following multiplication problems and you'll be an All-Pro!

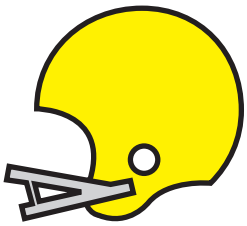

6 x 4 = 24	7 x 2 = 14	3 x 5 = 15	8 x 1 = 8
3 x 3 = 9	2 x 8 = 16	7 x 3 = 21	4 x 2 = 8
8 x 3 = 24	4 x 5 = 20	6 x 2 = 12	9 x 1 = 9

Copyright 2011-2012 Education.com

Created by : education.com
www.education.com/worksheets

Answer Sheet

ANSWER SHEET

FOOTBALL MULTIPLICATION #3

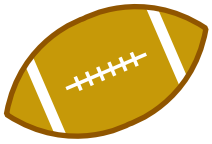

Kick off! Time to take the field and score a touchdown for the home team. Solve the following multiplication problems and you'll be an All-Pro!

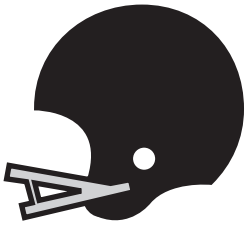

2 x 9 = 18	3 x 3 = 9	5 x 0 = 5	8 x 3 = 24
5 x 2 = 10	7 x 3 = 21	2 x 2 = 4	7 x 1 = 7
4 x 3 = 12	8 x 2 = 16	5 x 5 = 25	6 x 3 = 18

Copyright 2011-2012 Education.com

Created by : education.com
www.education.com/worksheets

Answer Sheet

ANSWER SHEET

FOOTBALL MULTIPLICATION #4

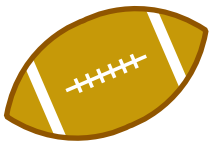

Kick off! Time to take the field and score a touchdown for the home team. Solve the following multiplication problems and you'll be an All-Pro!

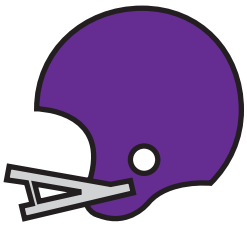

5 x 2 = 10	6 x 3 = 18	2 x 2 = 4	8 x 2 = 16
4 x 5 = 20	2 x 7 = 14	1 x 8 = 8	3 x 4 = 12
6 x 4 = 24	8 x 2 = 16	3 x 5 = 15	6 x 2 = 12

Copyright 2011-2012 Education.com

Created by : education.com
www.education.com/worksheets

Answer Sheet

ANSWER SHEET

FOOTBALL MULTIPLICATION #5

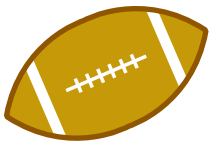

Kick off! Time to take the field and score a touchdown for the home team. Solve the following multiplication problems and you'll be an All-Pro!

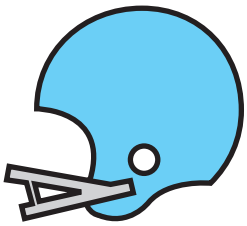

5 x 2 = 10	8 x 3 = 24	9 x 2 = 18	0 x 7 = 0
4 x 6 = 24	3 x 3 = 9	6 x 3 = 18	2 x 4 = 8
7 x 3 = 21	6 x 2 = 12	1 x 9 = 9	5 x 5 = 25

Copyright 2011-2012 Education.com

Created by : education.com
www.education.com/worksheets

Answer Sheet

ANSWER SHEET

3rd Grade
Math
Calculation

Find The Multiplication Facts

Multiplication is the reverse of division.

Example: If the division sentence is 12 ÷ 6 = 2,
Then the related multiplication facts are 6 x 2 = 12 and 2 x 6 = 12.

Look at these division sentences, and write down the two related multiplication facts.

10 ÷ 5 = 2
5 x 2 = 10
2 x 5 = 10

35 ÷ 7 = 5
7 x 5 = 35
5 x 7 = 35

96 ÷ 8 = 12
12 x 8 = 96
8 x 12 = 96

120 ÷ 12 = 10
12 x 10 = 120
10 x 12 = 120

44 ÷ 11 = 4
11 x 4 = 44
4 x 11 = 44

76 ÷ 2 = 38
38 x 2 = 76
2 x 38 = 76

81 ÷ 9 = 9
9 x 9 = 81
9 x 9 = 81

75 ÷ 25 = 3
25 x 3 = 75
3 x 25 = 75

999 ÷ 3 = 333
3 x 333 = 999
333 x 3 = 999

education.com Copyright © 2010-2011 by Education.com

Answer Sheet

ANSWER SHEET

Umbrella Math

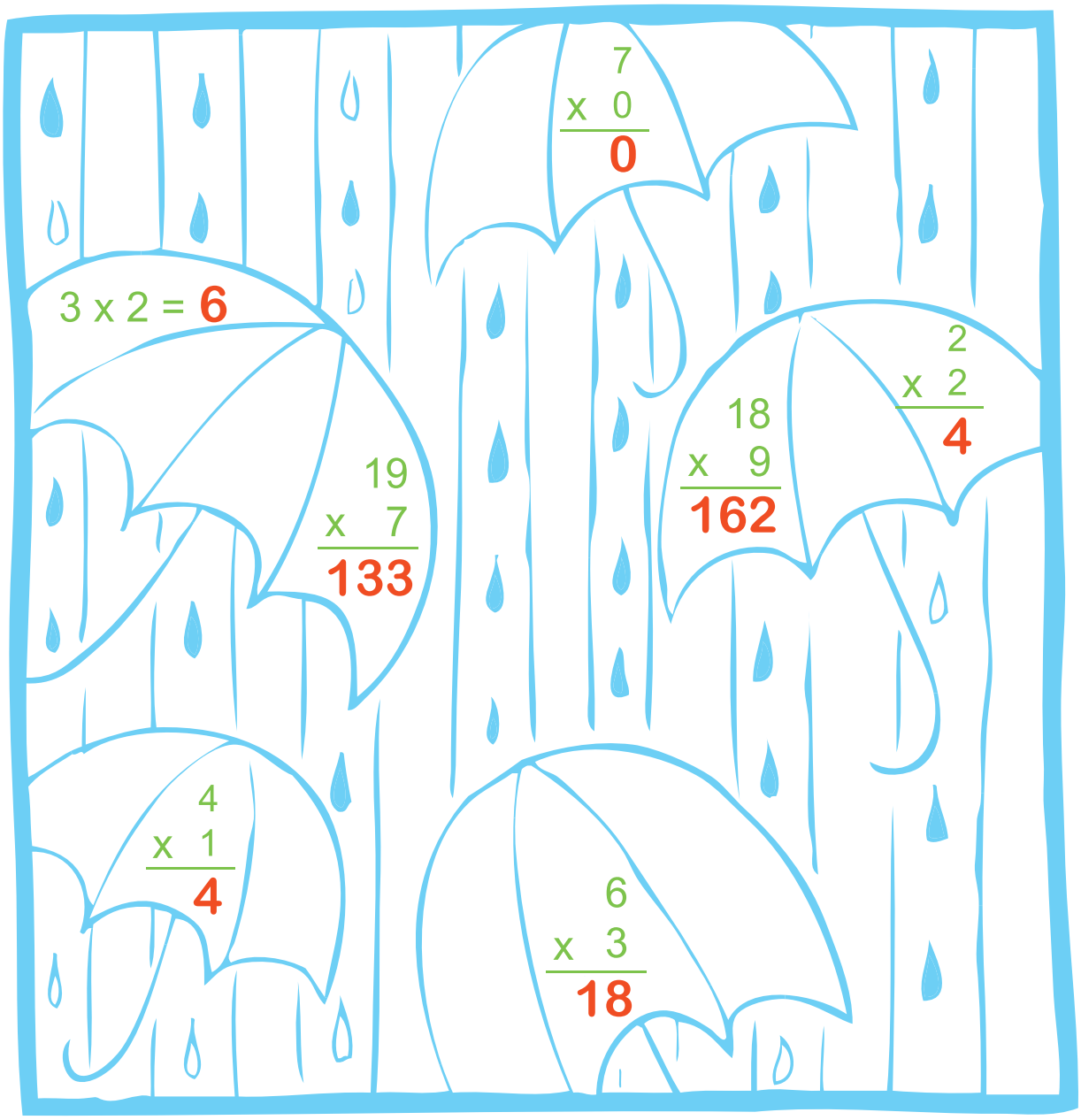

Note: More worksheets at www.education.com/worksheets

Instructions:

Complete each math problem and color the page!

Copyright 2011-2012 Education.com

created by: education.com
www.education.com/worksheets

Answer Sheet

ANSWER SHEET

Apple Tree Math

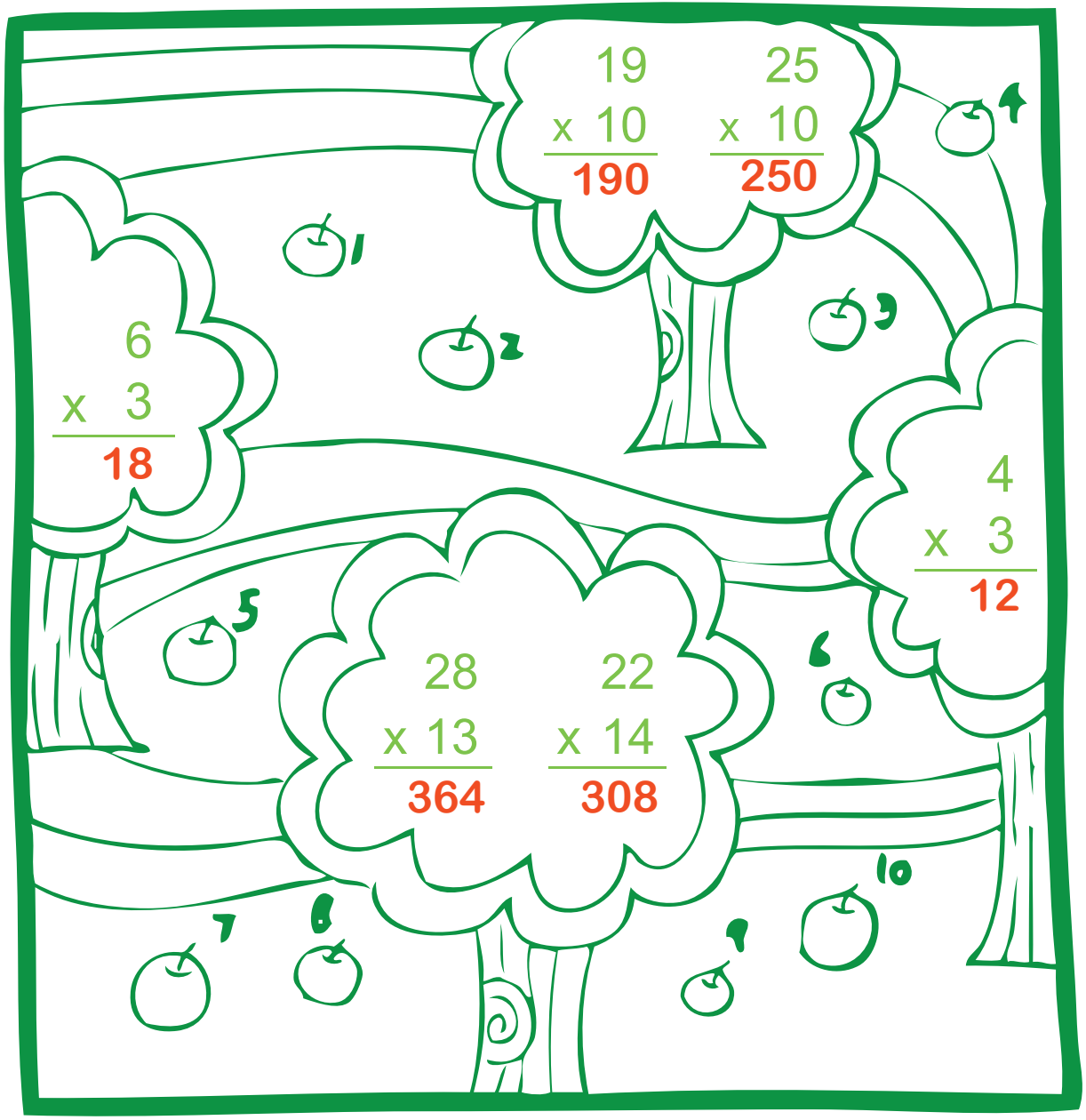

Note: More worksheets at www.education.com/worksheets

Instructions:

Complete each math problem and color the page!

Copyright 2011-2012 Education.com

created by: education.com
www.education.com/worksheets

Answer Sheet

ANSWER SHEET

Mammoth Multiplication Problems

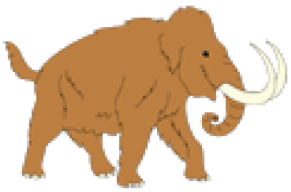

There is no monkeying around with these multiplication problems!

72 x 3 = 216	43 x 6 = 258	28 x 2 = 56	32 x 8 = 256
55 x 4 = 220	19 x 9 = 171	63 x 7 = 441	78 x 5 = 390
49 x 6 = 294	82 x 3 = 246	57 x 8 = 456	15 x 4 = 60
36 x 7 = 252	67 x 2 = 134	22 x 9 = 198	89 x 5 = 445

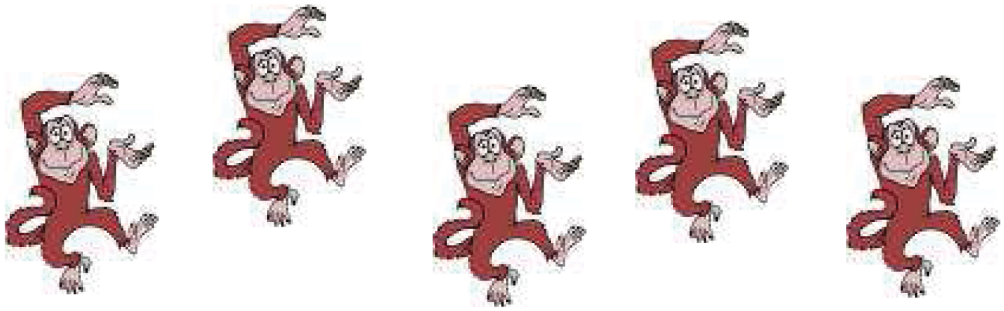

Copyright 2011-2012 Education.com

created by: education.com
www.education.com/worksheets

Answer Sheet

Double Digit Multiplication
(answer sheet)

34	78	94	14
x 45	x 42	x 12	x 33
170	156	188	42
136	312	94	42
1530	3276	1128	462

56	84	16	65
x 77	x 24	x 51	x 11
392	336	16	65
392	168	80	65
4312	2016	816	715

76	30	22	89
x 20	x 62	x 99	x 47
00	60	198	623
152	180	198	356
1520	1860	2178	4183

Created by : education.com
Copyright 2011-2012 Education.com
www.education.com/worksheet

Answer Sheet

GREATER THAN OR LESS THAN?

> " GREATER THAN" < " LESS THAN" = "EQUAL"

Directions: Solve the equations then write down the symbol that best compares each answer. Then write the answer in word form.

Example:

Ex. (232x32) > (22x150)
7424 3300

Seven thousand, four hundred and twenty-four is greater than three thousand, three hundred.

1. 89 x 63 = 5607 > 134 x 24 = 3216

Five thousand, six hundred and seven is greater than three thousand, two hundred and sixteen.

2. 346 x 3 = 1038 > 45 x 23 = 1035

One thousand and thirty-eight is greater than one thousand and thirty-five.

3. 142 x 10 = 1420 = 71 x 20 = 1420

One thousand, four hundred and twenty is equal to one thousand, four hundred and twenty.

4. 232 x 85 = 19720 < 560 x 42 = 23520

Nineteen thousand, seven hundred and twenty is less than twenty-three thousand, five hundred and twenty.

5. 843 x 27 = 22761 > 235 x 94 = 22090

Twenty-two thousand, seven hundred and sixty-one is greater than twenty two thousand and ninety.

education.com Copyright © 2011-2012 by Education.com

Answer Sheet

GREATER THAN OR LESS THAN?

> " GREATER THAN" < " LESS THAN" = "EQUAL"

Directions: Solve the equations then write down the symbol that best compares each answer. Then write the answer in word form.

Example:

Ex. (232x32) > (22x150)
7424 3300

Seven thousand, four hundred and twenty-four is greater than three thousand, three hundred.

1. 539 x 223 > 133 x 624
120,197 82,992

One hundred twenty thousand, one hundred and ninety-seven is greater than eighty-two thousand, nine hundred and ninety-two.

2. 439 x173 < 244 x 324
75,947 79,056

Seventy-five thousand, nine hundred forty-seven is less than seventy-nine thousand, and fifty-six.

3. 453 x513 > 1223 x 154
232,389 188,342

Two hundred, thirty-two thousand, three hundred and eighty-nine is greater than one hundred eighty-eight thousand, three hundred and forty-two.

4. 745 x 16 < 394 x 85
11,920 33,490

Eleven thousand, nine hundred and twenty is less than thirty-three thousand, four hundred and ninety.

education.com Copyright © 2011-2012 by Education.com

Answer Sheet

Classroom Math: Multiplication Word Problems

Answer Sheet

4th Grade

Math isn't just for math class. It is used to solve problems in every subject. Help Mr. Hammond's class figure out their problems using math. Show your work

Henry wants to see how many different colored crayons are in the crayon box. If there here are 4 rows of 19 crayons, how many different colors are there?

$$\begin{array}{r} 19 \\ \times\ 4 \\ \hline 76 \end{array}$$

76 crayons

Mikey is typing in the computer lab and typing at 23 words per minute. If he types for 11 minutes, how many words does he type?

$$\begin{array}{r} 23 \\ \times\ 11 \\ \hline 23 \\ +\ 230 \\ \hline 253 \end{array}$$

253 words

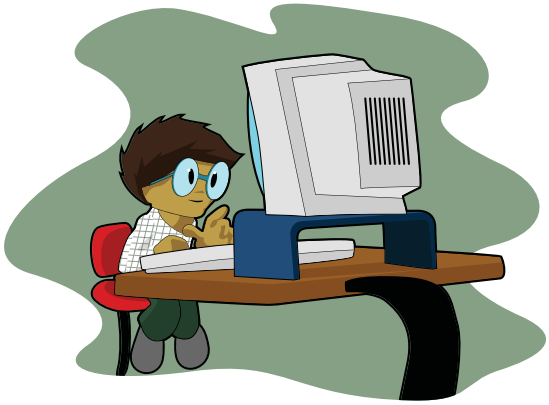

All of the students have a vocabulary assignment every week with 13 new words. If the school year is 40 weeks long, how many new words will they learn?

$$\begin{array}{r} 40 \\ \times\ 13 \\ \hline 120 \\ +\ 400 \\ \hline 520 \end{array}$$

520 words

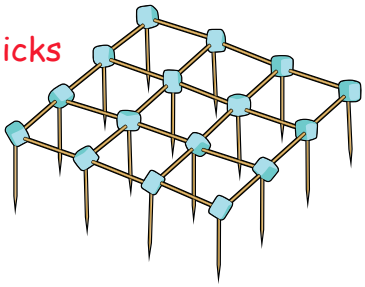

Jeremy is building a toothpick skyscraper. Look at the picture below of the first floor. How many tooth picks will it take to build 12 stories? How many marshmallows will it take to build 12 stories?

$$\begin{array}{r} 40 \\ \times\ 12 \\ \hline 80 \\ +\ 400 \\ \hline 480 \end{array}$$

480 toothpicks

$$\begin{array}{r} 16 \\ \times\ 12 \\ \hline 32 \\ +\ 160 \\ \hline 192 \end{array}$$

192 marshmallows

It's the day before Valentine's Day and Shelley needs to get Valentine cards for all of her classmates. The desks are arranged in a rectangle 7 rows wide and 5 rows long. If there are 3 desks that are empty, how many students are in the class?

$$\begin{array}{r} 7 \\ \times\ 5 \\ \hline 35 \end{array}$$

35 - 3 = 32

32 students

Copyright 2008-2009 Education.com

created by: education.com
www.education.com/worksheets

Answer Sheet

Merchandise Multiplication

Answer Sheet

4th Grade

Use multiplication to solve the following problems. Show your work.

The Nguyen family gets movies from MovieMail home video delivery service. They get 3 movies at the beginning of the week and return them at the end of each week. If they continue this pattern, how many movies will they see in one year? (1 year = 52 weeks)

3 x 52 = 156

156 movies

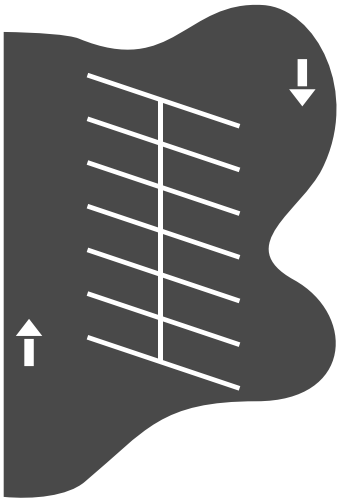

Look at the diagram of a portion of the local grocery store's parking lot. If there are 15 rows of parking spaces in the lot like this one, how many cars can the parking lot fit in total?

$$\begin{array}{r} 12 \\ \times\ 15 \\ \hline 60 \\ +\ 120 \\ \hline 180 \end{array}$$

180 cars

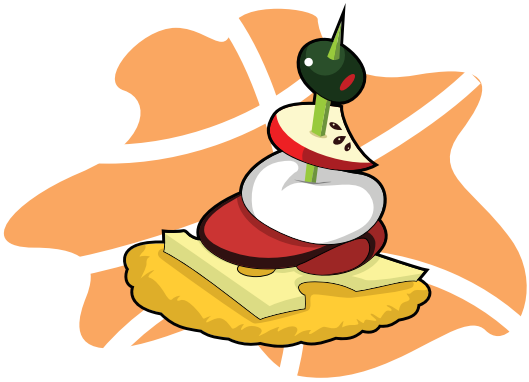

Mr. Hayes is having friends over to watch basketball and needs to buy snacks. He buys 5 boxes of crackers. In each box there are 3 sleeves of 24 crackers. How many crackers did he buy all together? This is a two step problem. Try multiplying the numbers in different orders. Do you get the same answer? * You can find this answer by multiplying the numbers in any order.

24 x 3 = 72
72 x 5 = 360

360 crackers

Mr. Chang is comparing television screen sizes. Screen #1 is 18 by 23 inches and screen #2 is 19 by 22 inches. Which television has the larger screen?

$$\begin{array}{r} 18 \\ \times\ 23 \\ \hline 54 \\ +\ 360 \\ \hline 414 \end{array} \qquad \begin{array}{r} 19 \\ \times\ 22 \\ \hline 38 \\ +\ 380 \\ \hline 418 \end{array}$$

Screen #2

Copyright 2008-2009 Education.com

Answer Sheet

ANSWER SHEET

Wild Word Problems: Multiplication

4th Grade

Math in the animal kingdom! Use multiplication to solve the following problems. Add or subtract when necessary. Show your work.

Mario walks his dog every day. The walk path makes a giant loop that is 279 feet long. If Mario and his dog make 3 laps around the loop, how far do they walk?

279 x 3 = 837
They walk 837 feet long.

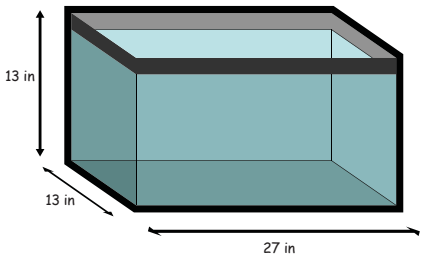

Racquel buys a small aquarium for her fish collection. The fish tank is 27 inches wide, 13 inches tall, and 13 inches deep. What is the maximum volume of water can the aquarium hold? This is problem requires two multiplication steps, does the order of operations matter?
Remember,
Volume = Length x Width x Height.

Volume = 27 x 13 x 13
= 4,563 cubic inches

Order of operation does not matter.

Josefina's cat, Whiskers, climbed into a tree and was too scared to come down. Her dad climbed up a ladder to bring down Whiskers. If Josefina's dad had to climb up 15 ladder steps and the steps are 32 centimeters apart, how high up did Whiskers go?

15 x 32 = 480
Whiskers went up 480 cms.

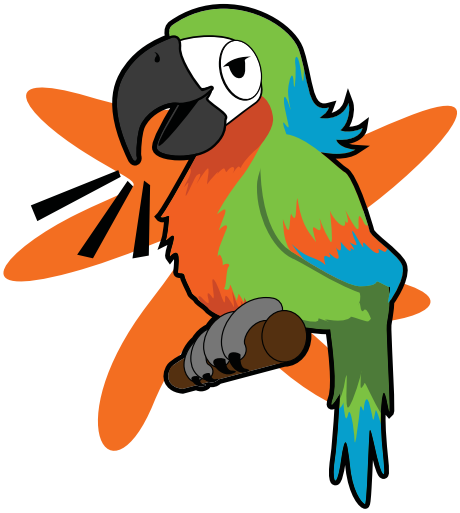

Julie is teaching her parrot, Romeo, how to say new words. If she teaches him 11 words each month. How many words will Romeo learn in a year?

11 x 12 = 132
Romeo will learn 132 words in a year.

Copyright 2008-2009 Education.com

created by: education.com
www.education.com/worksheets

Answer Sheet

Family Vacation Multiplication

The Smiths are going on a family vacation. Use multiplication, addition, and subtraction to solve the following problems. Perform other operations as needed to help find the answers. Show your work.

Driving to the airport, the Smiths needed to fill up on gasoline. Gasoline costs 3 dollars for one gallon. If their tank holds 16 gallons, and they already have 3 gallons filled, how much money will it cost to fill the car's tank completely?

(16 gallons - 3 gallons) = 13 gallons
13 x $3 per gallon = $39

It cost $39 to fill the tank completely.

The Smiths want to visit a museum and must pay to park. They are going to be gone for 4 hours. The price of parking is as follows:

1 Quarter = 15 minutes
1 Dime = 5 minutes
1 Nickel = 2 minutes

The Smiths have 8 quarters, 12 dimes and 14 nickels. Do they have enough to park for 4 hours? (Remember: 60 minutes = 1 hour)

15 min. x 8 quarters = 120 min.
5 min. x 12 dimes = 60 min.
2 min. x 14 nickels = 28 min.
120 + 60 + 128 = 3 hours & 28 min.

The Smiths do not have enough money to park for 4 hours.

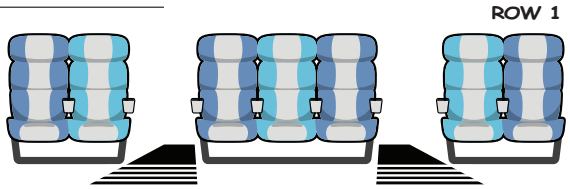

The Smiths board the airplane to head back home. The flight attendant wants to count how many passengers are on board. Every row consists of 2, 3, and 2 seats each (see picture below). If there are 51 horizontal rows, and 13 seats are empty, how many passengers are on board?

51 rows x 7 seats = 357 seats total
357 - 13 = 344

There are 344 passengers on board.

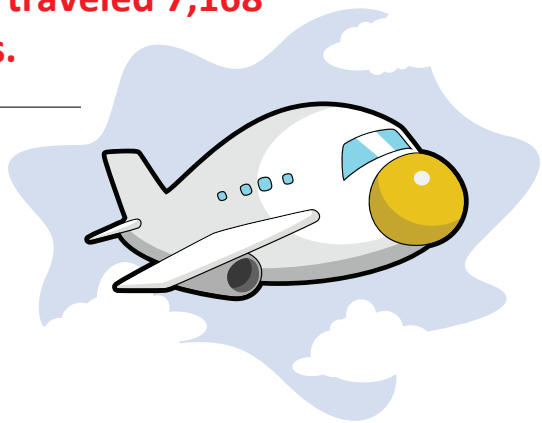

In total, the Smiths were flying in an airplane for 14 hours. If the airplane cruises at approximately 512 miles per hour, about how many miles did they travel all together?

14 hours x 512 miles = 7,168

They traveled 7,168 miles.

education.com Copyright © 2009-2010 by Education.com

Answer Sheet

Math
Algebra

Finding Factors

Answer Sheet

Factors are numbers that you multiply together to get another number.
For example, 2 multiplied by 4 equals 8. So 2 and 4 are the factors of 8.

Find the factors of the numbers below. See the example.

10 = 2 x 5

18 = 3 x 6

24 = 4 x 6

30 = 5 x 6

32 = 4 x 8

39 = 3 x 13

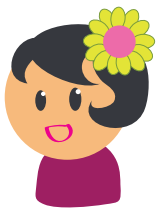

Find the missing factors.

15 = 3 x 5

21 = 3 x 7

45 = 9 x 5

42 = 7 x 6

36 = 2 x 2 x 3 x 3

60 = 2 x 3 x 2 x 5

75 = 5 x 3 x 5

* When the factor is a prime number, it is called a prime factor.

education.com Copyright © 2010-2011 by Education.com

Answer Sheet

Math
Multiplication

Multiply Three Numbers

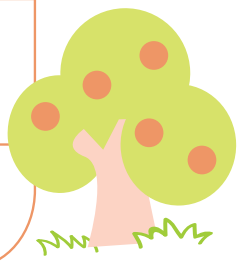

Here's a trick! First, multiply the first number by the second one. Then multiply the product of the first two numbers by the third number. Find the product of these multiplication sentences. The first one is done for you.

3 x 6 x 2	5 x 4 x 3
18 x 2	20 x 3
36	60
2 x 4 x 6	3 x 5 x 3
8 x 6	15 x 3
48	45
4 x 3 x 2 x 2	6 x 5 x 4 x 3
12 x 2 x 2	30 x 4 x 3
24 x 2	120 x 3
48	360

education.com Copyright © 2010-2011 by Education.com