St. Patty's

MATH MASHUP

K

Kindergarten

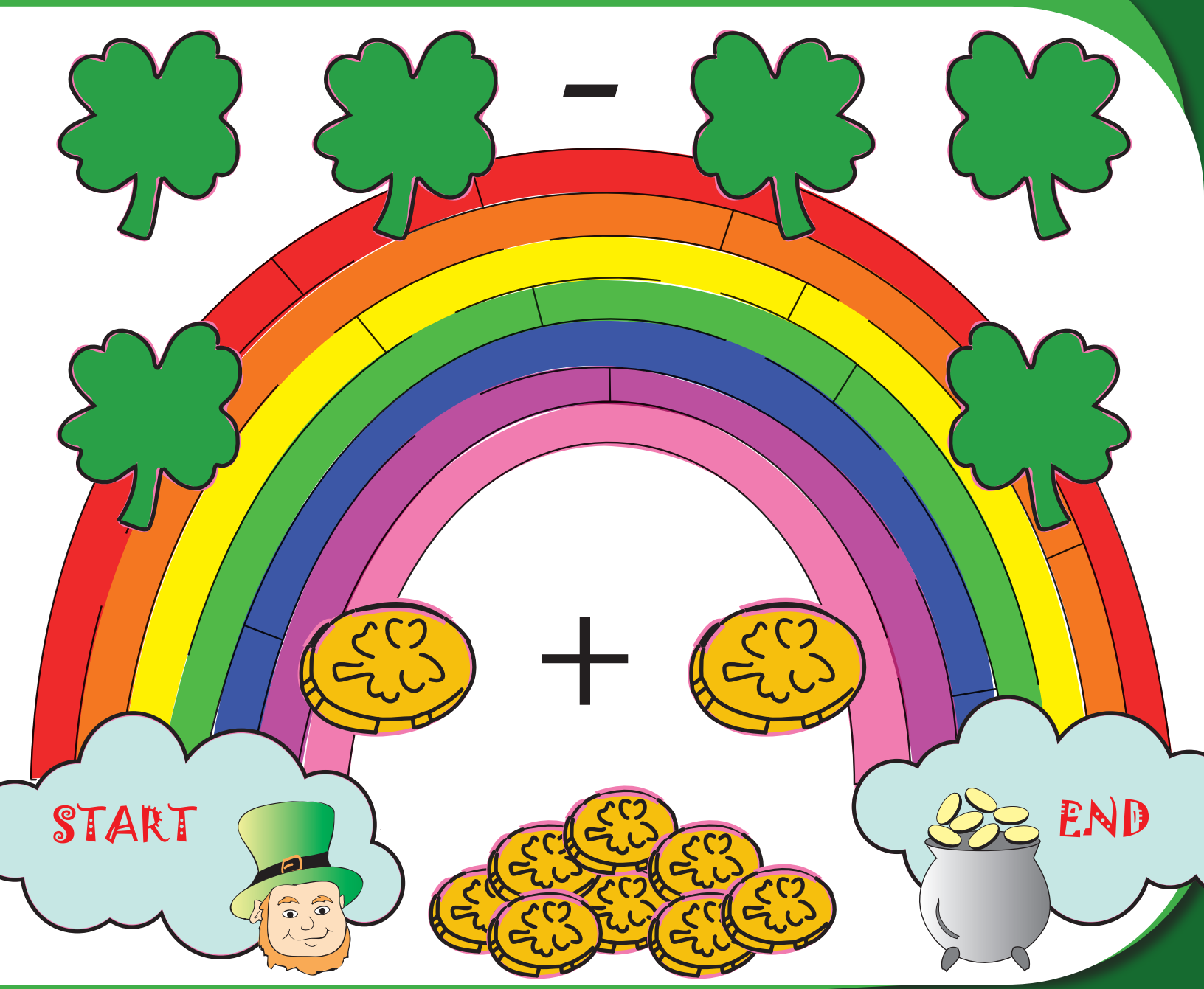

education.com

Table of Contents

St. Patty's Math Mashup

St. Patrick's Day Counting #1
St. Patrick's Day Count and Write
Happy St. Patrick's Day
St. Patrick's Day Counting #2
St. Patrick's Day Pot of Gold Math
St. Patrick's Day Counting #3
St. Patrick's Day Addition #1
St. Patrick's Day Rainbow Maze
St. Patrick's Day Addition #2
St. Patrick's Day Maze: Help the Leprechaun!
St. Patrick's Day Addition #3
St. Patrick's Day Subtraction #1
St. Patrick's Day Count and Write: Numbers One Through Five
St. Patrick's Day Subtraction #2
St. Patrick's Day Count and Write: Numbers Six Through Ten
St. Patrick's Day Subtraction #3
Leprechaun Coin Toss
Pots of Gold

Certificate of Completion

Want more workbooks? Join Education.com Plus to save time and money.
http://www.education.com/education-plus/

Copyright © 2012 Education.com. All Rights Reserved

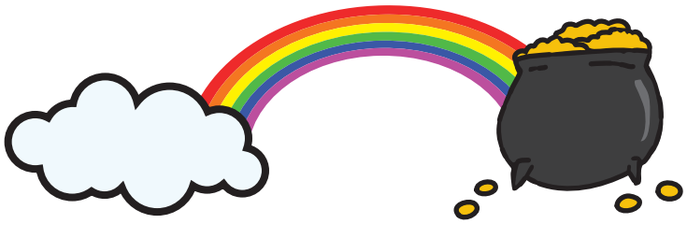

St. Patrick's Day Counting

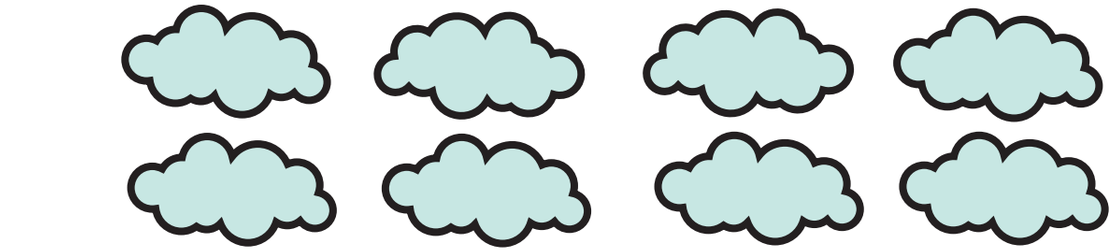

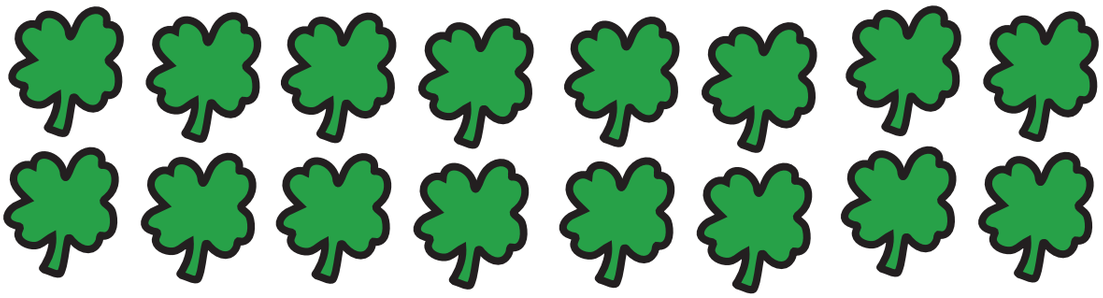

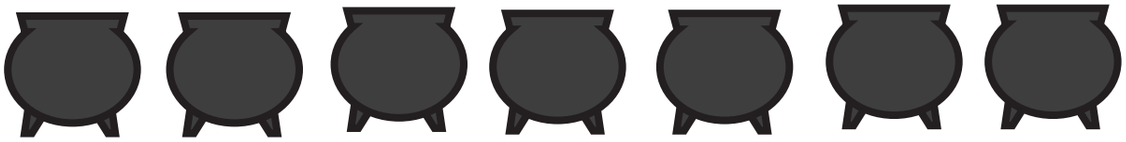

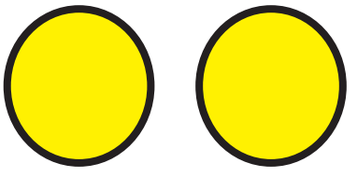

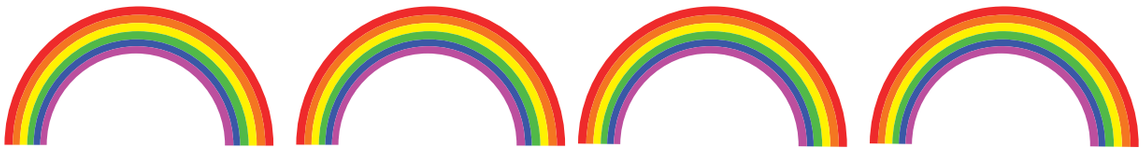

Count the shapes. How many are there?
Write the total in the box.

education.com Copyright © 2013-2014 by Education.com

St.Patrick's Day Count and Write

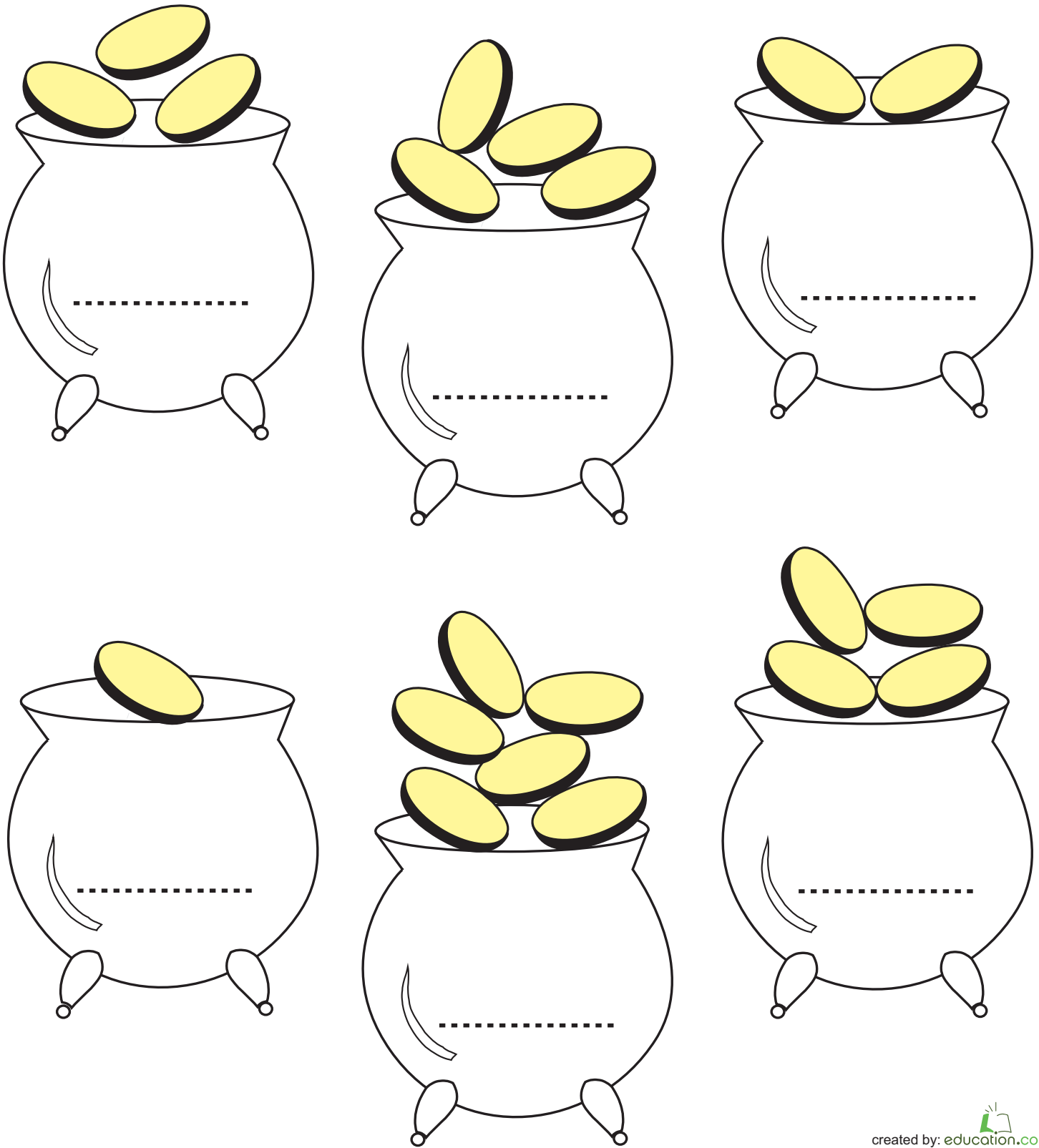

Count the gold coins in each pot and write that number inside the pot.

Copyright 2011-2012 Education.com

created by: education.com
www.education.com/worksheets

Color Key
1 = Green
2 = Black
3 = Gold

HAPPY ST. PATRICK'S DAY!

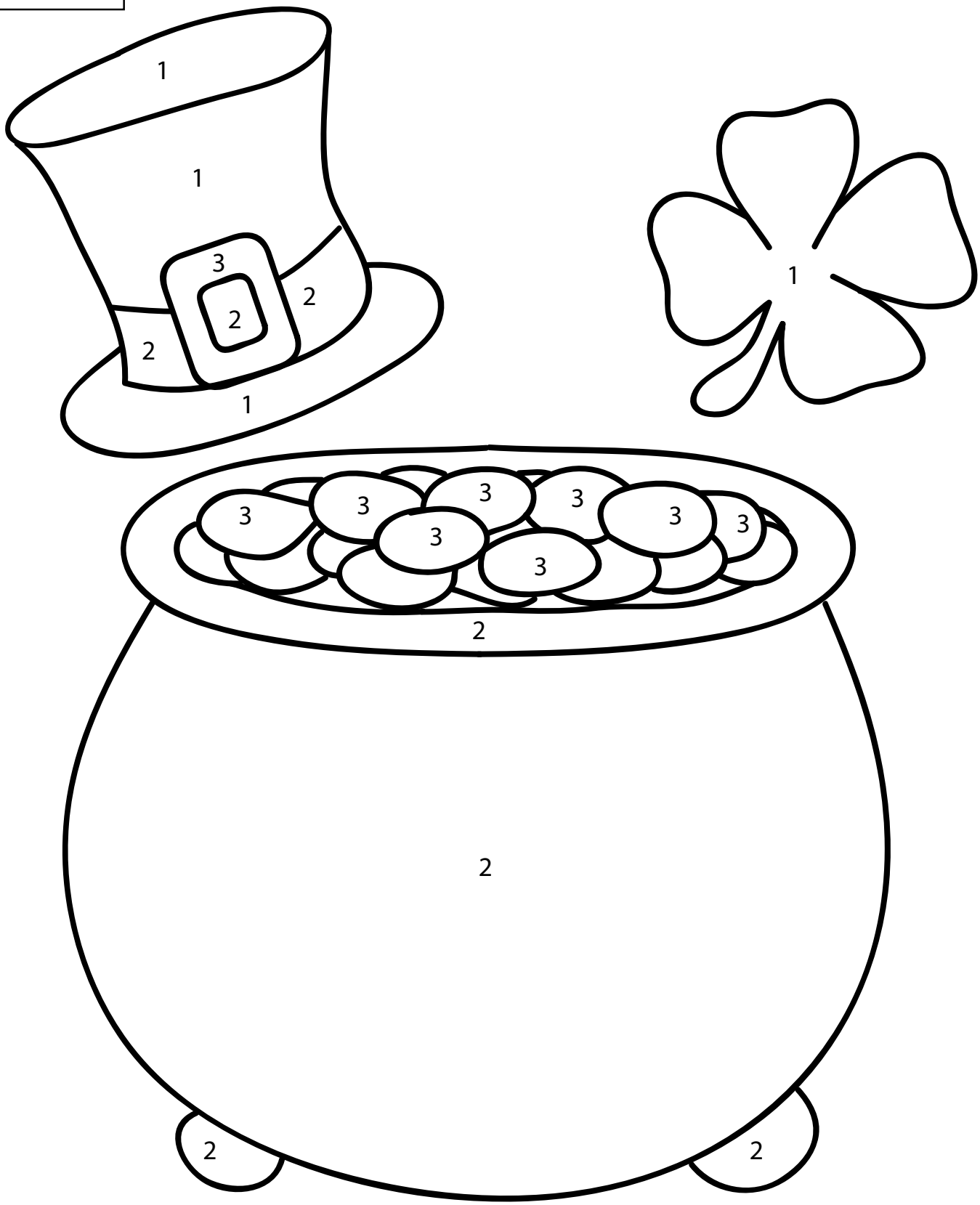

education.com Copyright © 2012-2013 by Education.com

St. Patrick's Day Counting

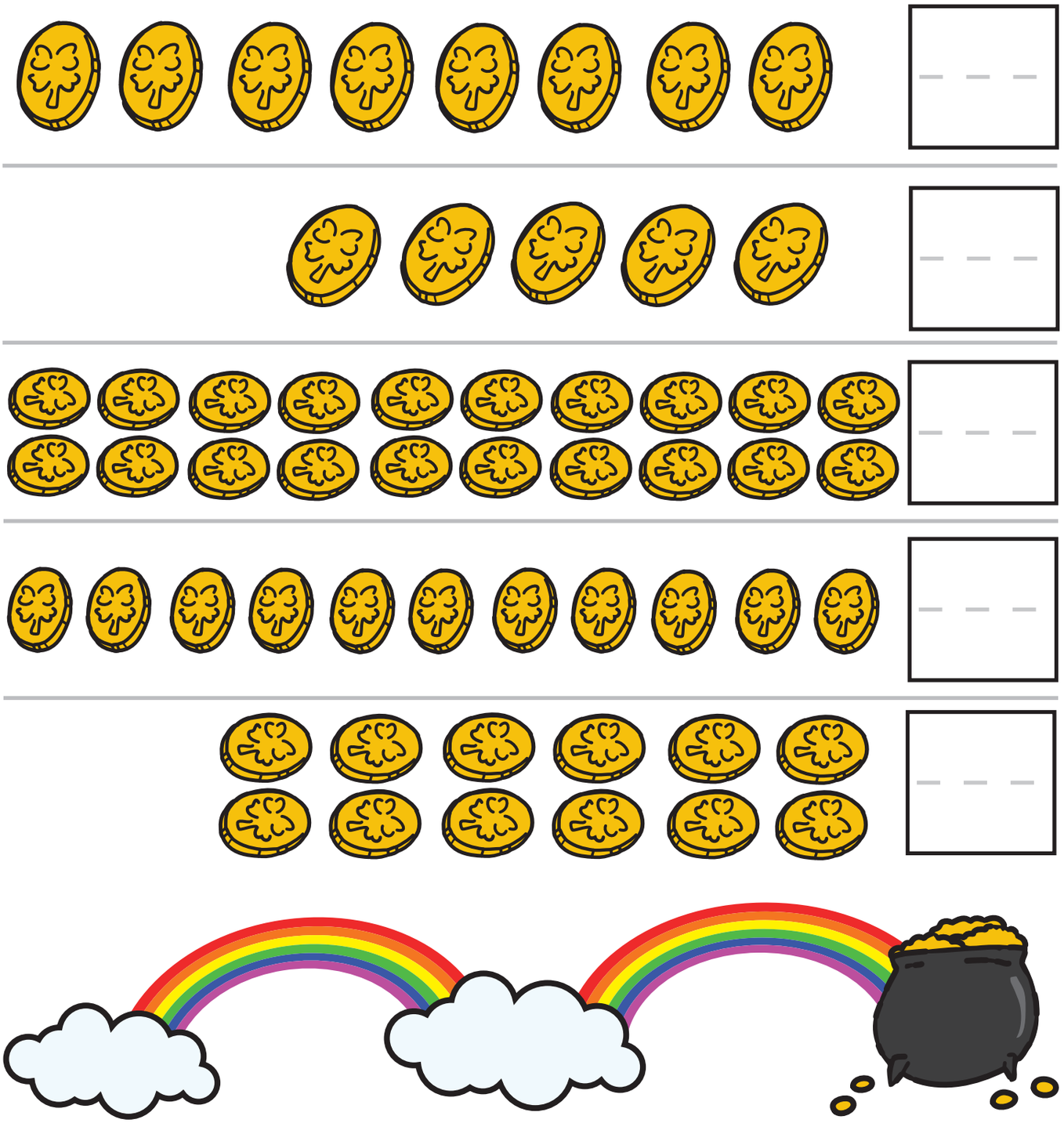

Count the gold coins. How many are there?
Write the total in the box.

education.com Copyright © 2013-2014 by Education.com

St.Patrick's Day Pot of Gold Math

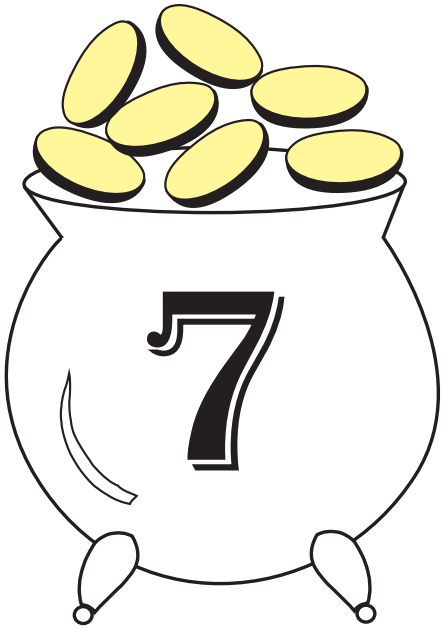

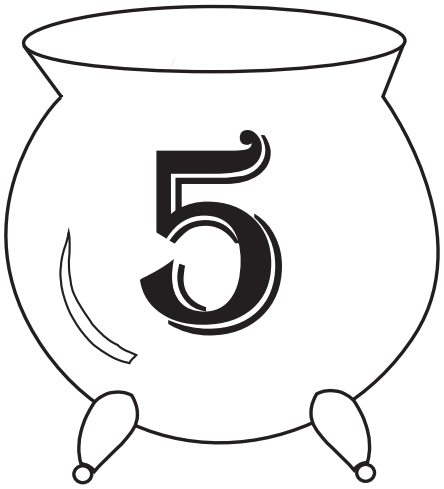

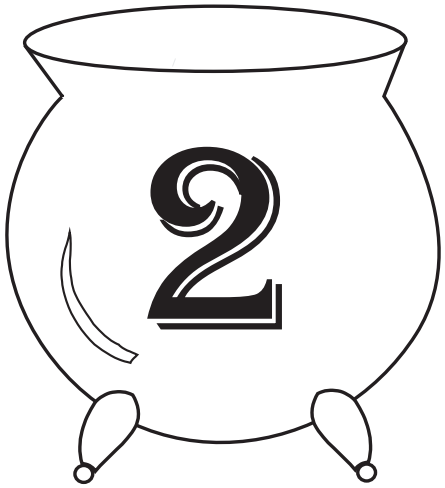

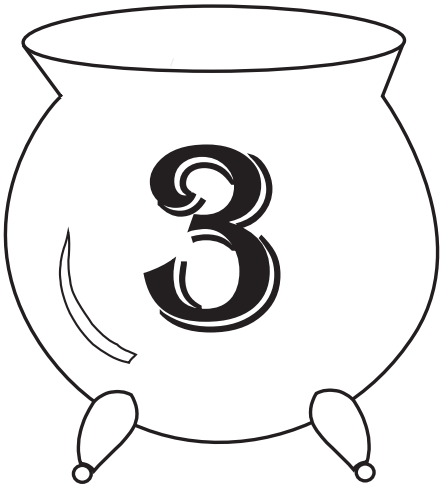

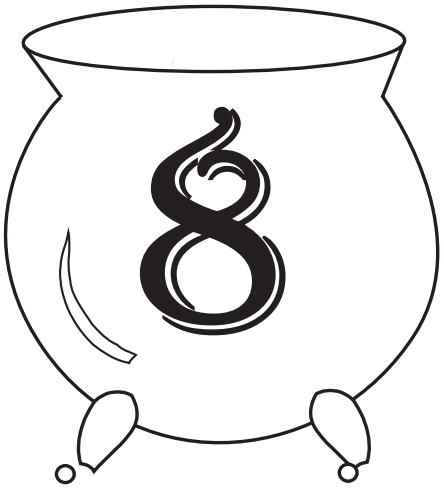

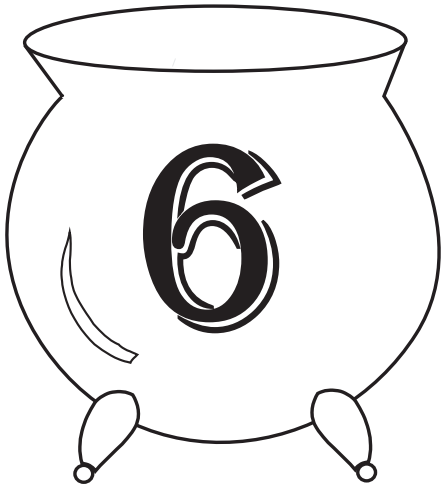

Help the leprechaun fill these pots with gold coins!
Read each number on the pot, and draw that many gold coins.

Copyright 2011-2012 Education.com

created by: education.com
www.education.com/worksheets

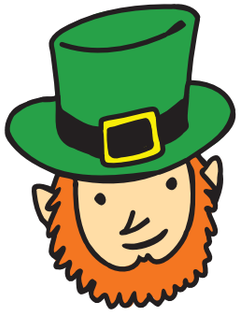

St. Patrick's Day Counting

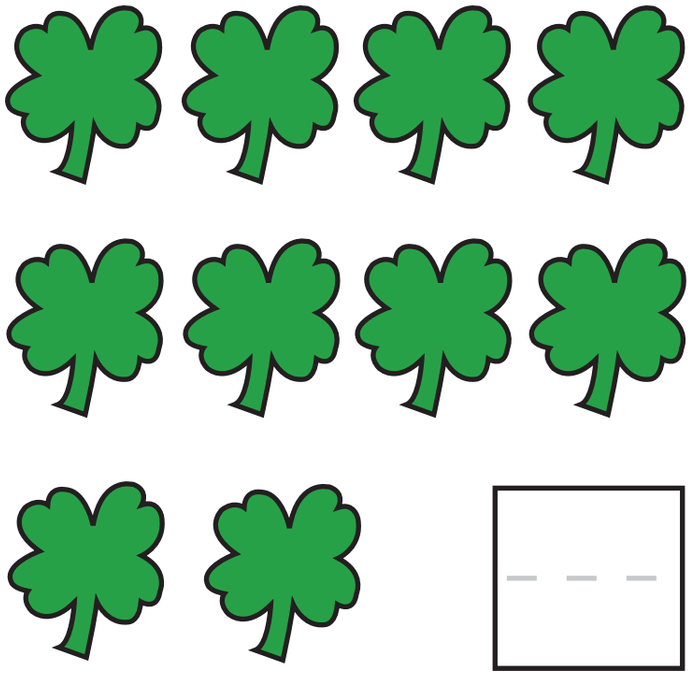

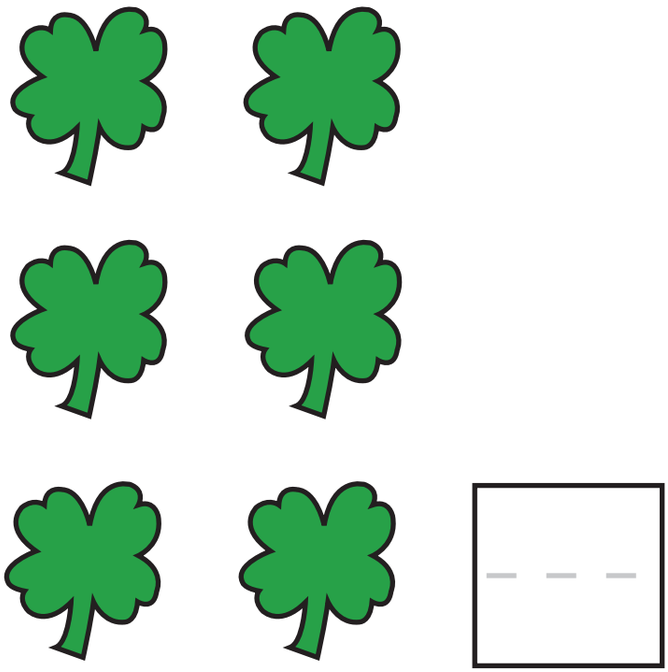

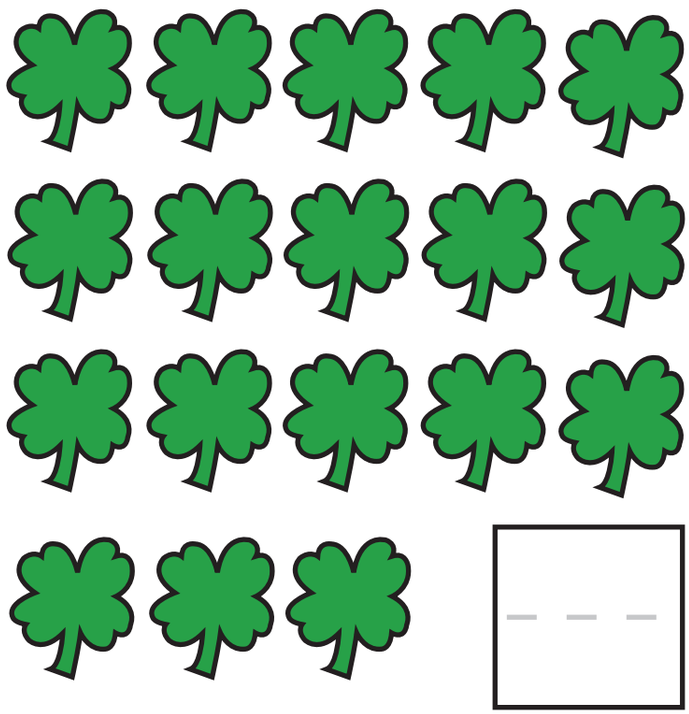

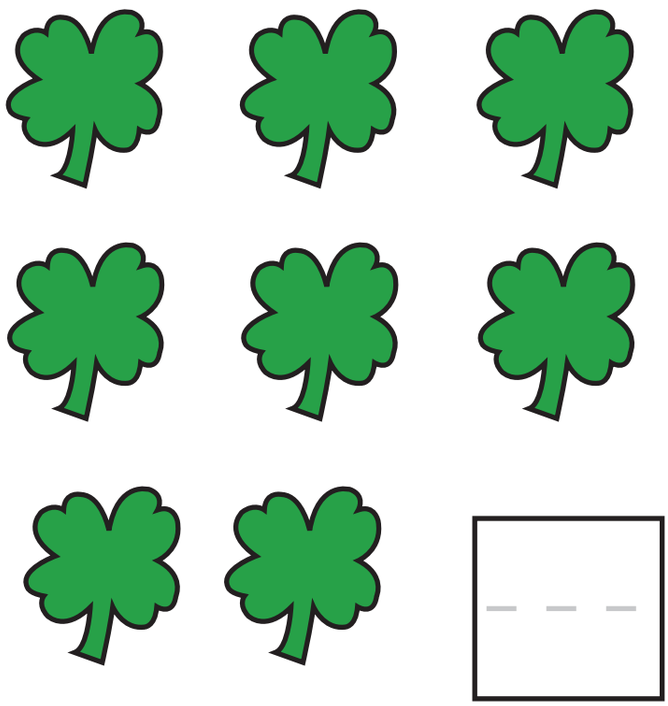

Count the four leaf clovers. How many are there?
Write the total in the box.

education.com Copyright © 2013-2014 by Education.com

St. Patrick's Day Addition

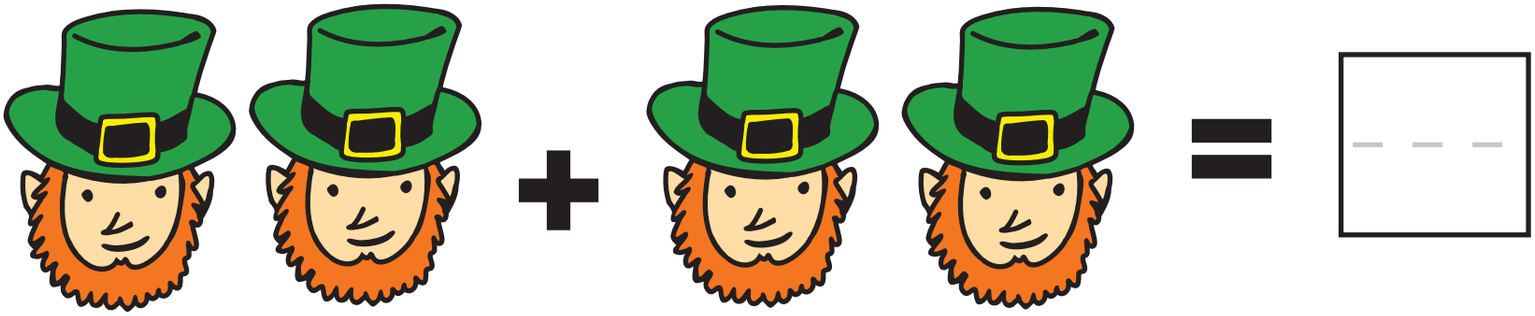

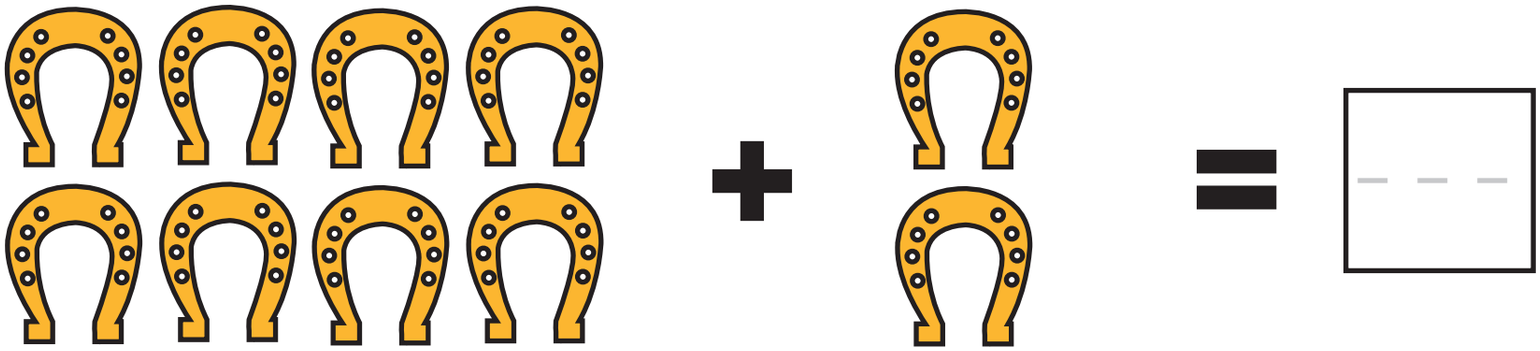

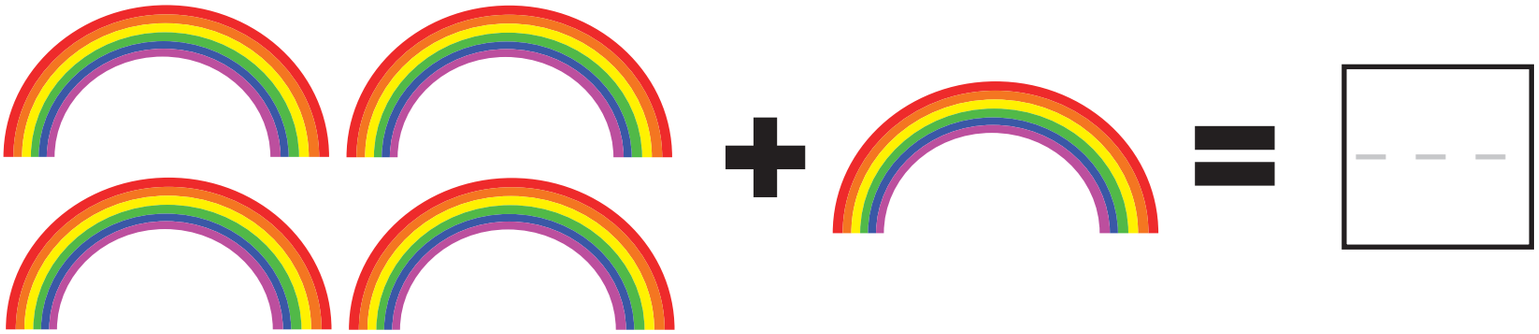

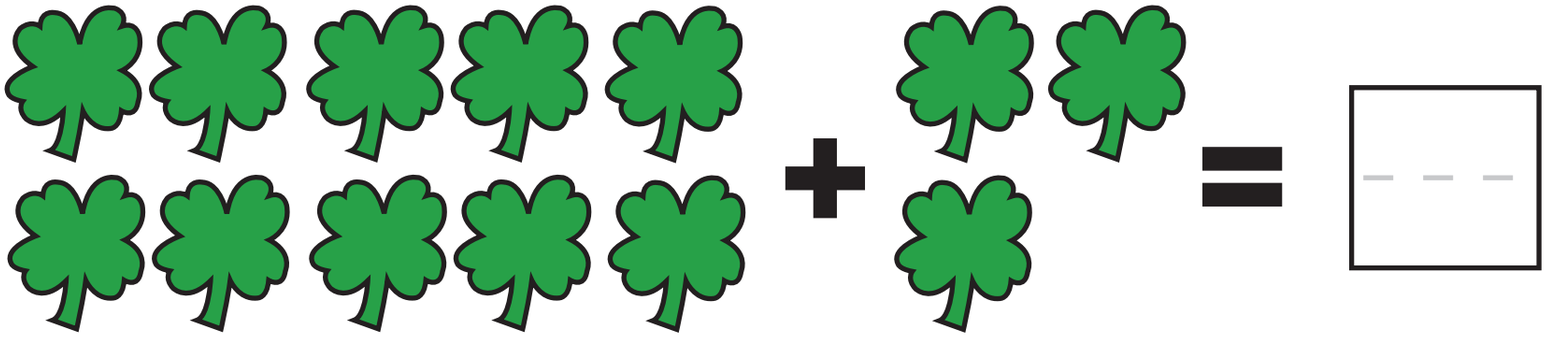

Add the St. Patrick's Day items below. How many are there? Write the total in the box.

education.com Copyright © 2013-2014 by Education.com

St.Patrick's Day Rainbow Maze

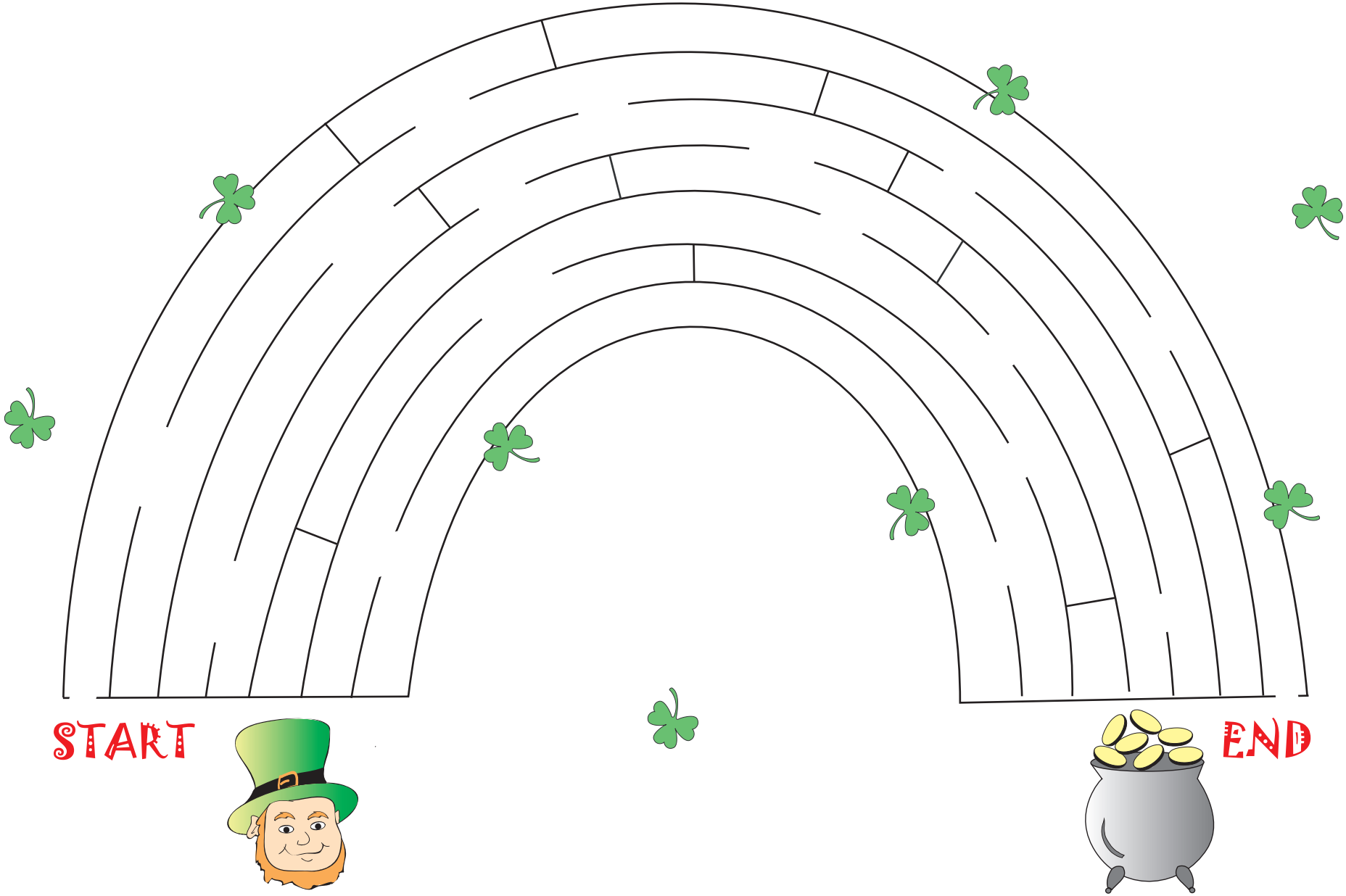

Can you help the leprechaun find his way to the pot of gold !

Copyright 2011-2012 Education.com

created by: education.com
www.education.com/worksheets

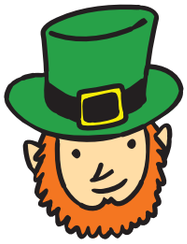

St. Patrick's Day Addition

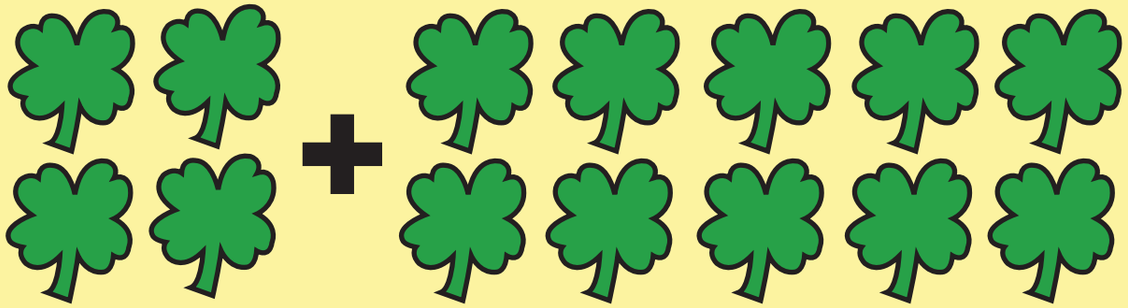

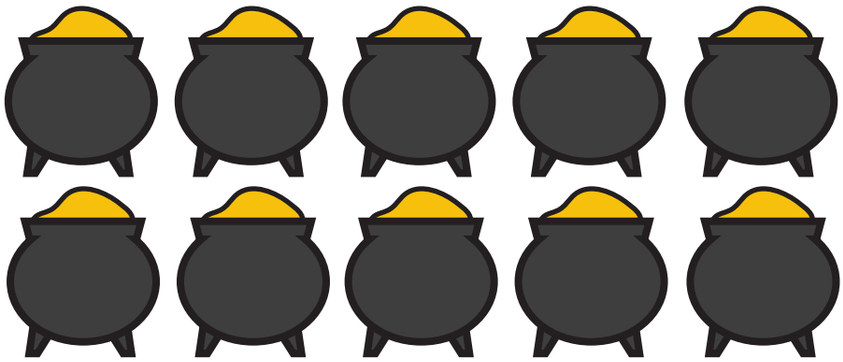

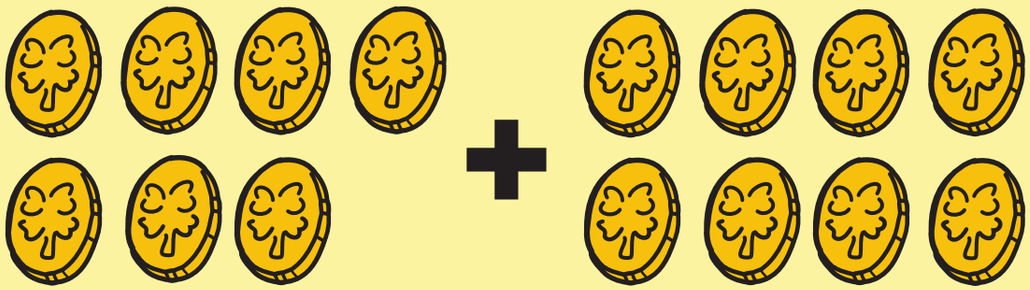

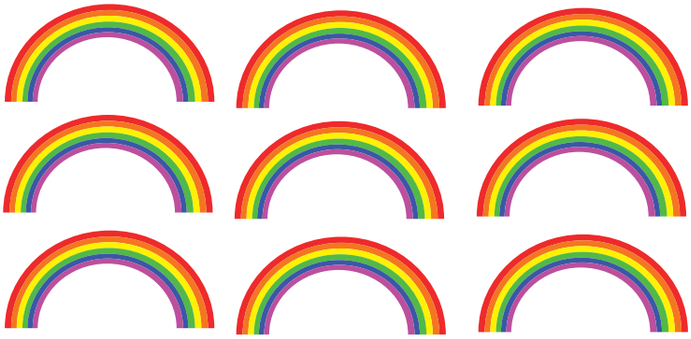

Add the St. Patrick's Day items below. How many are there? Write the total in the box.

education.com Copyright © 2013-2014 by Education.com

Help the Leprechaun!

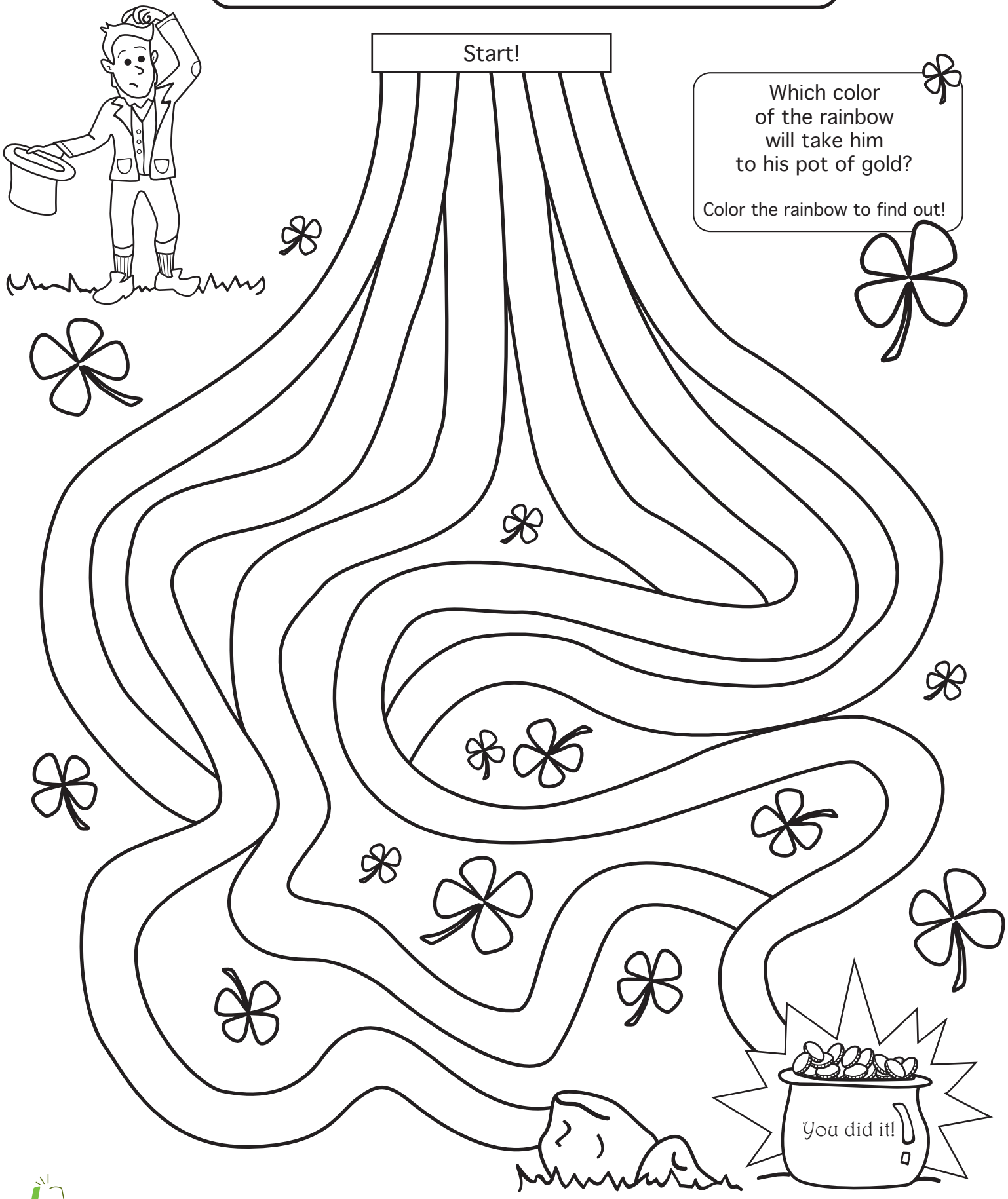

education.com Copyright © 2011-2012 by Education.com

St. Patrick's Day
Addition

Add the St. Patrick's Day items below. How many are there? Write the total in the box.

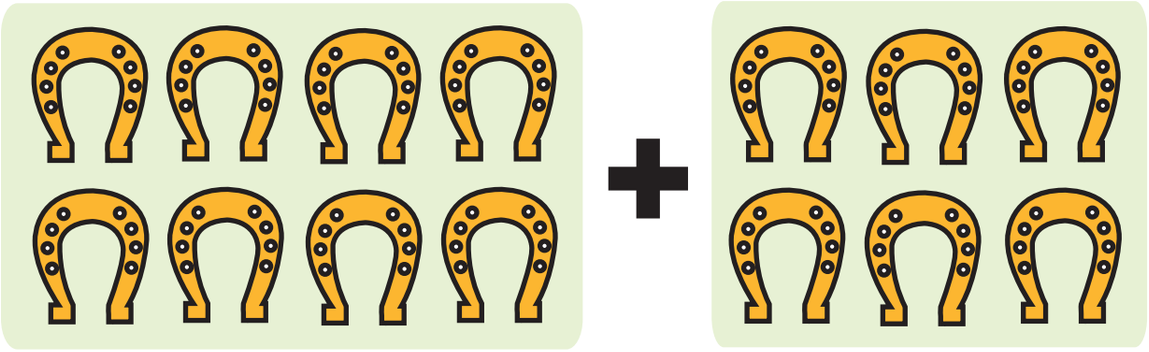

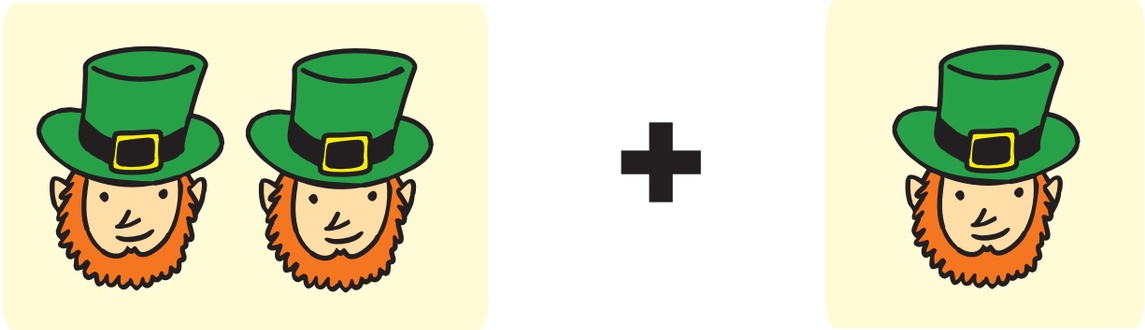

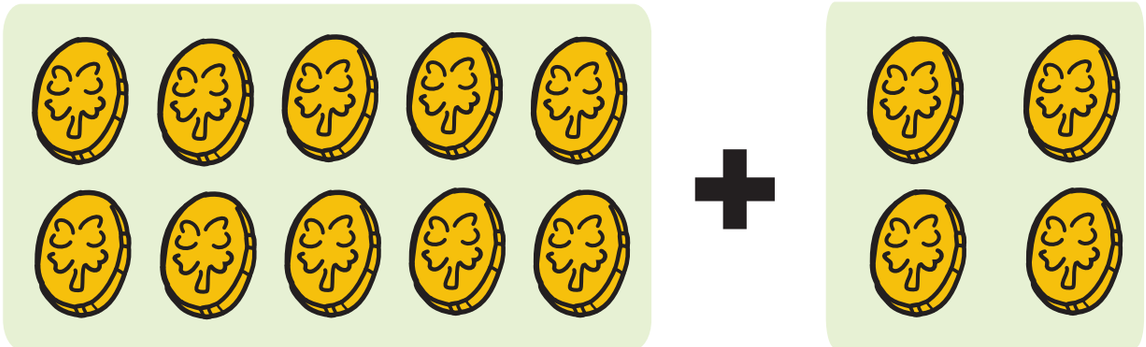

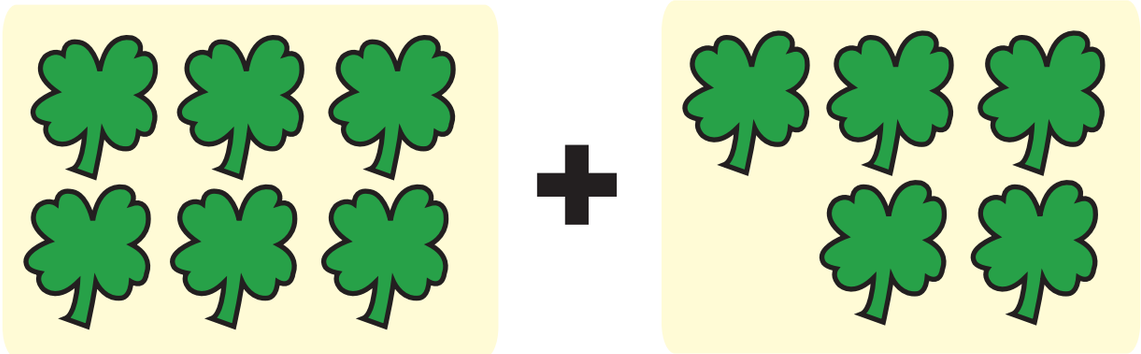

education.com Copyright © 2013-2014 by Education.com

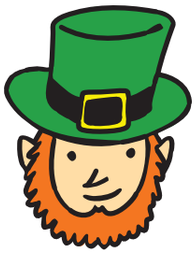

St. Patrick's Day Subtraction

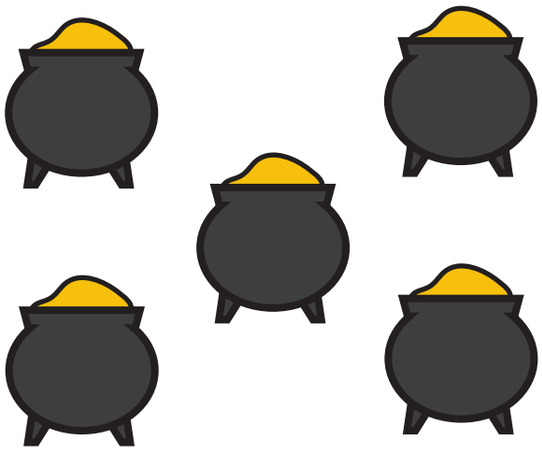

Count the St. Patrick's Day items below. Then cross out the number of items to subtract them. How many are there? Write the total in the box.

5 - 4 = ___

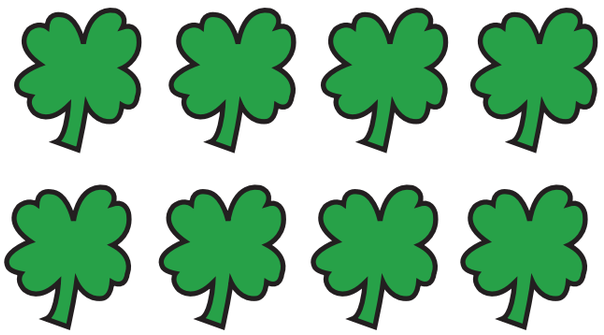

8 - 5 = ___

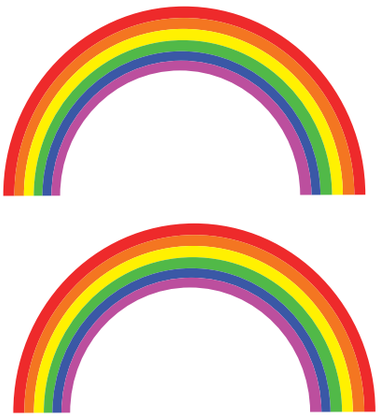

2 - 1 = ___

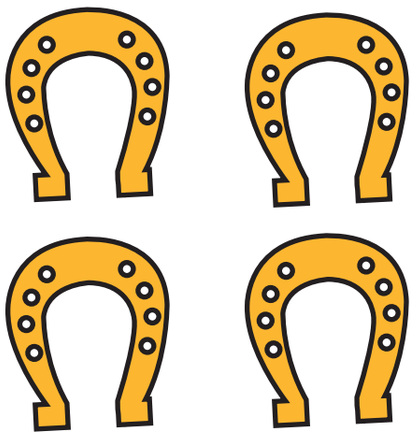

4 - 2 = ___

education.com Copyright © 2013-2014 by Education.com

St. Patrick's Day Count and Write

Numbers One through Five

Count the shamrocks in each square and write the number next to it.

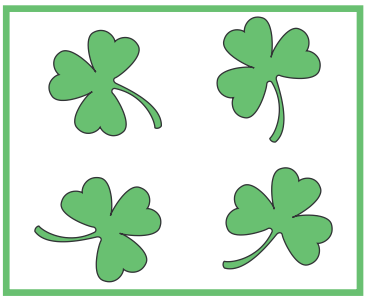

Four

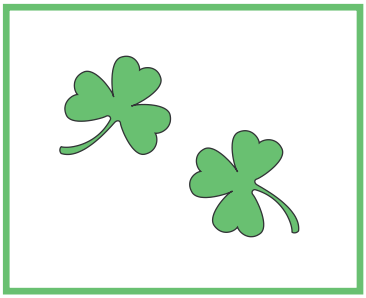

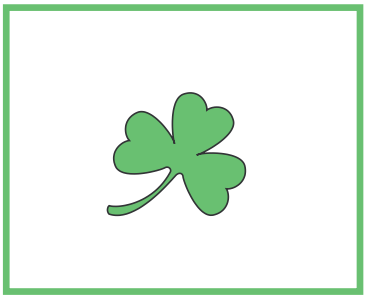

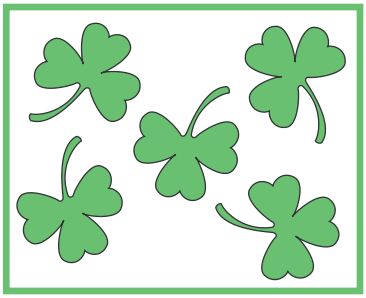

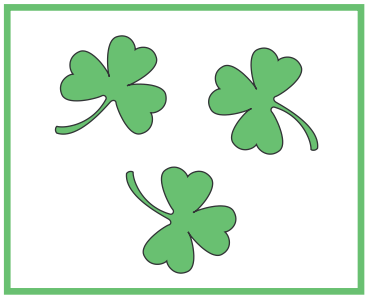

Copyright 2011-2012 Education.com

created by: education.com
www.education.com/worksheets

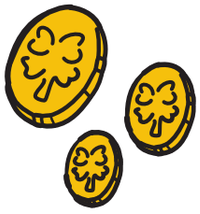

St. Patrick's Day Subtraction

Count the St. Patrick's Day items below. Then cross out the number of items to subtract them. How many are there? Write the total in the box.

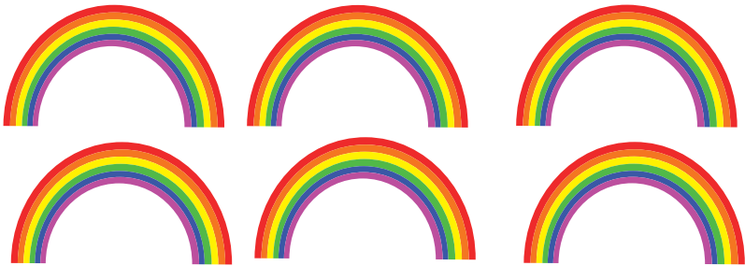

6 - 1 = ___

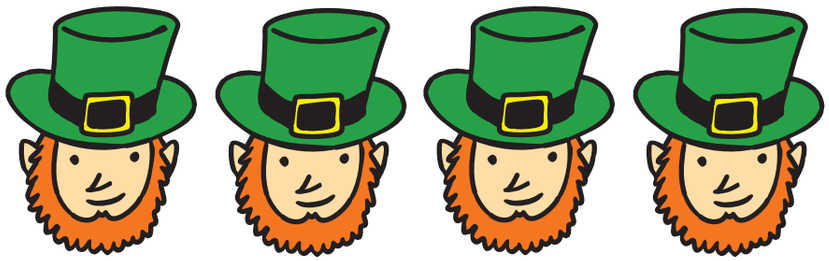

4 - 3 = ___

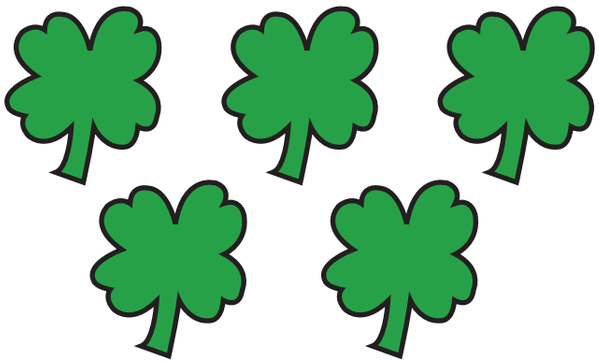

5 - 2 = ___

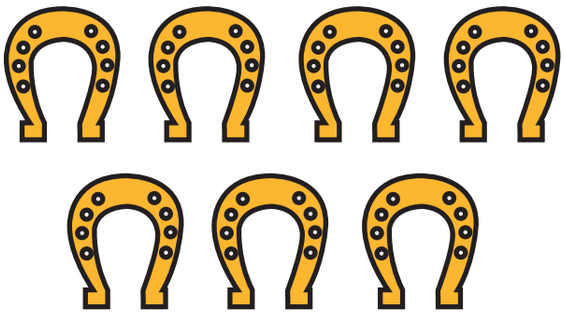

7 - 4 = ___

education.com Copyright © 2013-2014 by Education.com

St. Patrick's Day Count and Write

Numbers Six through Ten

Count the leaves in each square and write the number next to it.

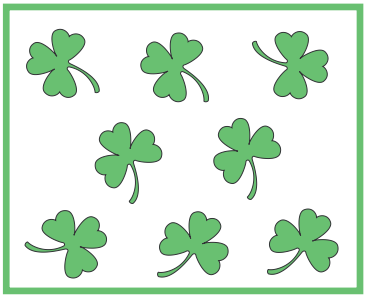

Eight

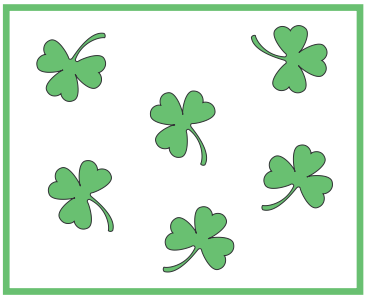

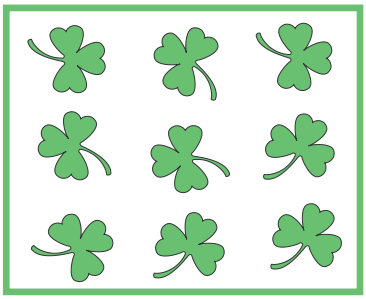

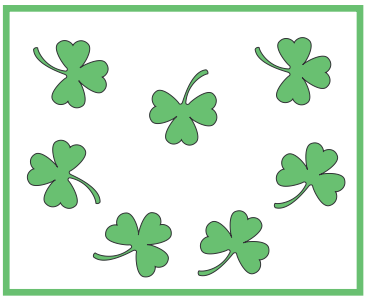

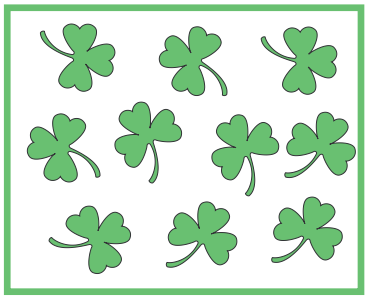

Copyright 2011-2012 Education.com

created by: education.com
www.education.com/worksheets

St. Patrick's Day
Subtraction

Count the St. Patrick's Day items below. Then cross out the number of items to subtract them. How many are there? Write the total in the box.

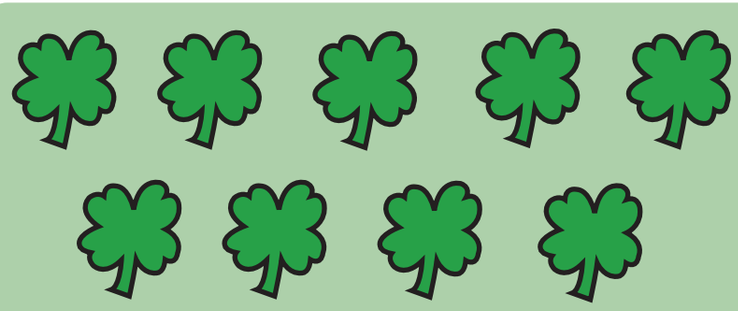

9 - 4 = ___

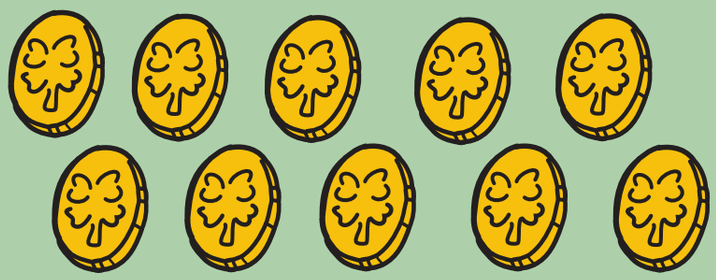

10 - 8 = ___

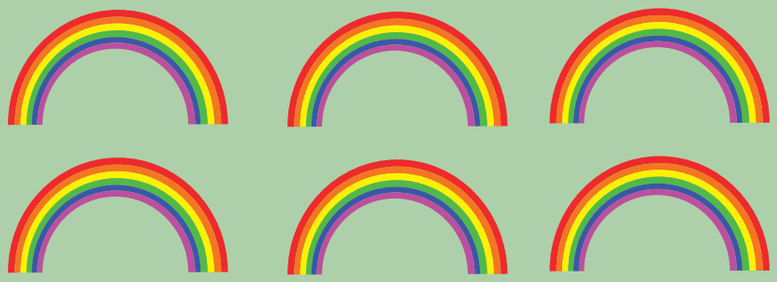

6 - 5 = ___

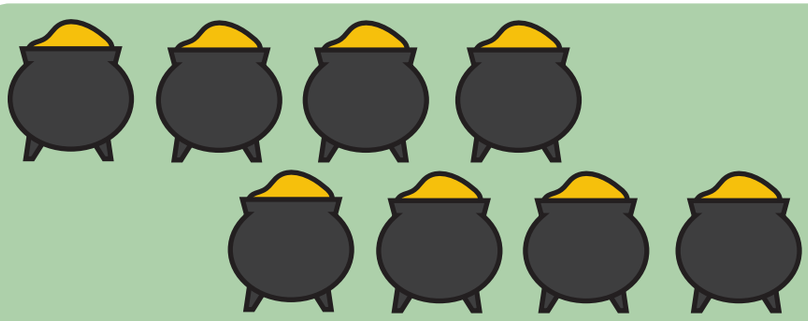

8 - 3 = ___

education.com Copyright © 2013-2014 by Education.com

Help me get me gold back in me pot!

fold

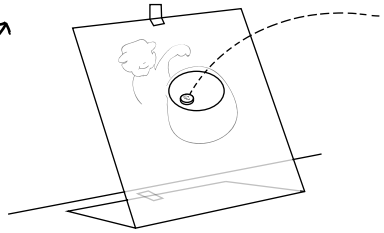

Directions

1. Have children color page
2. Cut out the hole for the opening in the pot of gold
3. Fold paper along line close to the bottom
4. Tape top of paper to wall and bottom of paper to floor

To play game, have children stand a few feet back and give them 30 seconds to see how many pennies or other coins they can toss through the hole.

education.com Copyright © 2011-2012 by Education.com

More worksheets at www.education.com/worksheets

POTS OF GOLD

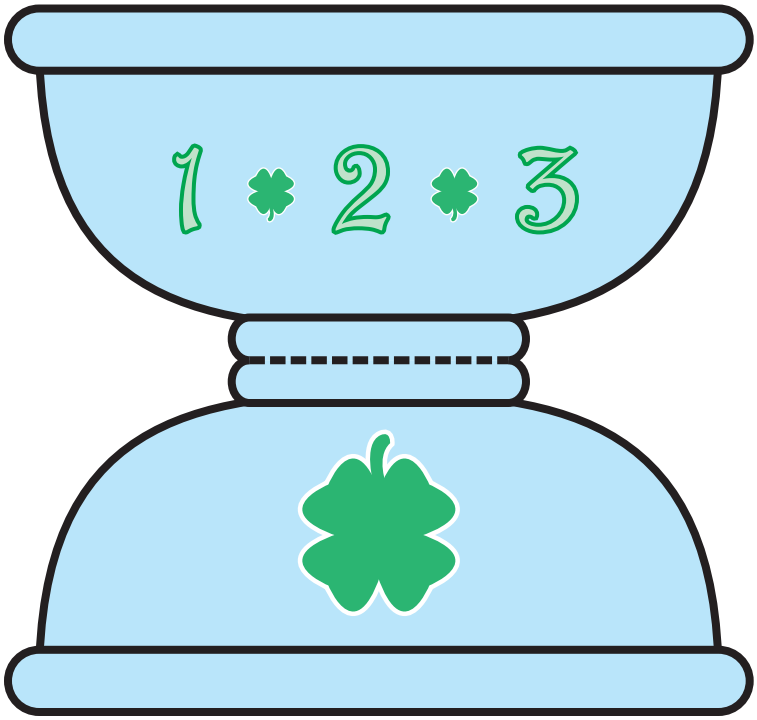

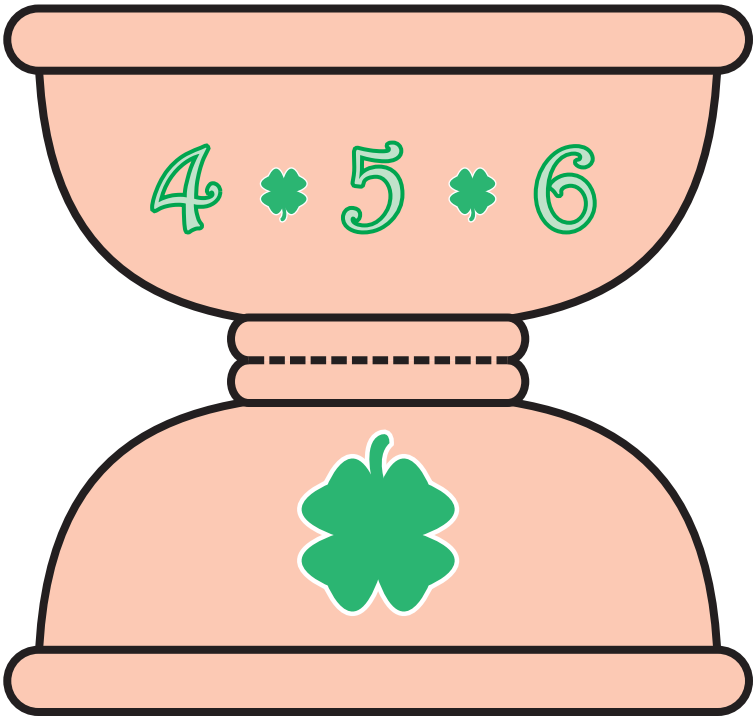

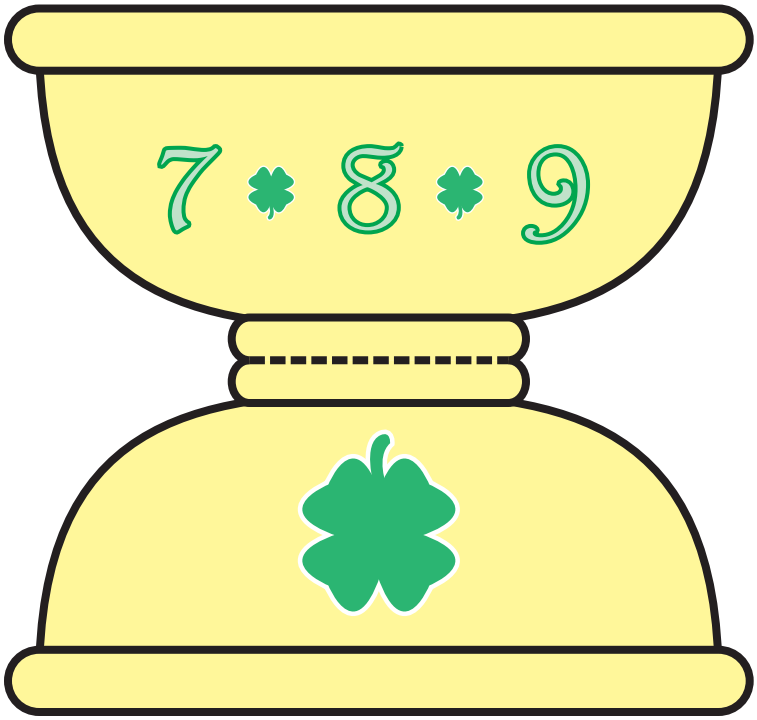

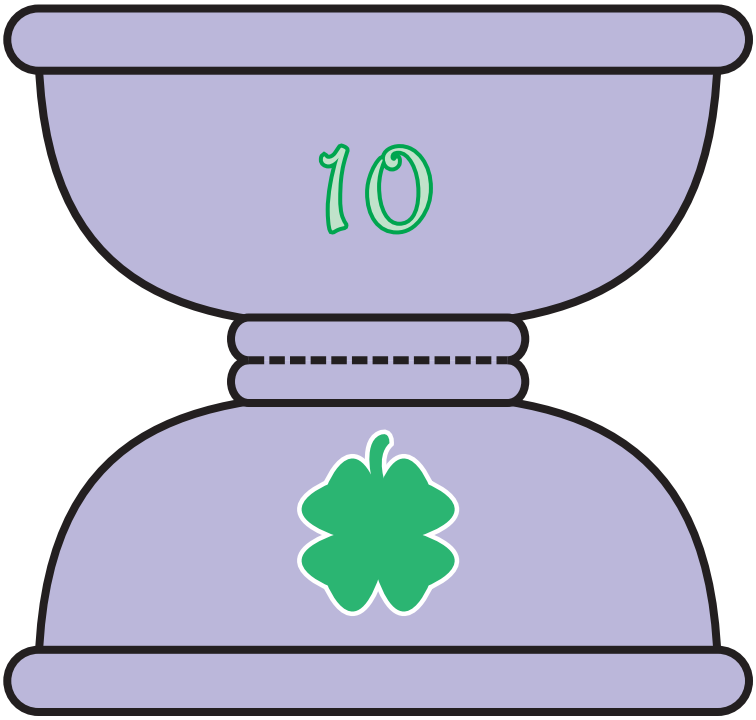

To make your pots of gold, begin by cutting around the edges.
Then fold at the dotted line and use staples to connect both sides.

Copyright 2012-2013 Education.com

Created by : education.com
www.education.com/worksheets

POTS OF GOLD
Coins #1

Solve the problems. Then cut out each of the gold coins below. There are two blank coins to write your own problems with answers between one and ten.

3 + 4	5 + 1	8 - 4	5 - 3
6 + 4	7 + 2	7 - 6	9 - 4
4 + 4			6 - 3

When you're done, mix up all the coins and put them in the pot of gold with the correct answer.

Copyright 2012-2013 Education.com

Created by : education.com
www.education.com/worksheets

POTS OF GOLD
Coins #2

Solve the problems. Then cut out each of the gold coins below. There are two blank coins to write your own problems with answers between one and ten.

5 + 5	2 + 6	10 - 1	3 - 2
1 + 3	3 + 0	8 - 3	9 - 2
3 + 3			6 - 4

When you're done, mix up all the coins and put them in the pot of gold with the correct answer.

Copyright 2012-2013 Education.com

Created by : education.com
www.education.com/worksheets

POTS OF GOLD
Coins #3

Solve the problems. Then cut out each of the gold coins below. There are two blank coins to write your own problems with answers between one and ten.

2 + 2	4 + 5	5 - 2	8 - 6
5 + 3	6 + 1	5 - 4	10 - 5
3 + 7			8 - 2

When you're done, mix up all the coins and put them in the pot of gold with the correct answer.

Copyright 2012-2013 Education.com

Created by : education.com
www.education.com/worksheets

POTS OF GOLD
Coins #4

Solve the problems. Then cut out each of the gold coins below. There are two blank coins to write your own problems with answers between one and ten.

2 + 5	8 + 1	7 - 2	10 - 4
0 + 4	6 + 2	9 - 6	4 - 3
1 + 1			10 - 0

When you're done, mix up all the coins and put them in the pot of gold with the correct answer.

Copyright 2012-2013 Education.com

Created by : education.com
www.education.com/worksheets

Great job!

_____

is an Education.com math superstar

education.com